HOEKE

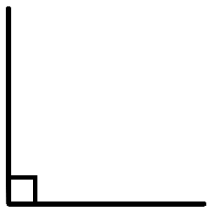	regte hoek	90°
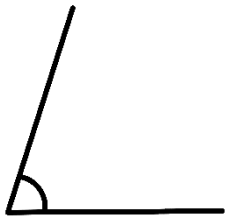	skerphoek	tussen 0 en 90°
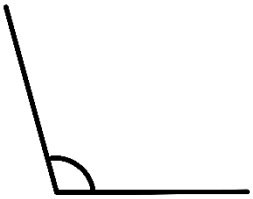	stomphoek	tussen 90° en 180°
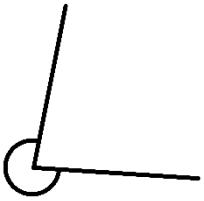	inspringende hoek	tussen 180° en 360°
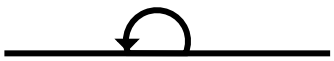	gestrekte hoek	180°
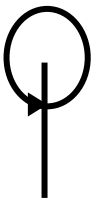	omwenteling	360°

HOEKE

Voltooi die tabel.

	Naam van die hoek	Grootte van die hoek
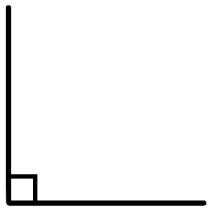		
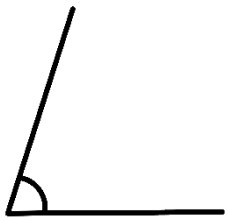		
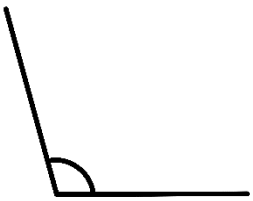		
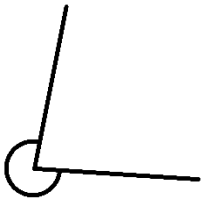		
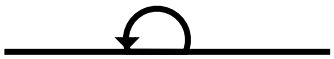		
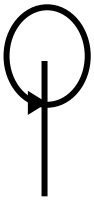		

HOEKE

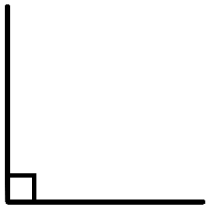

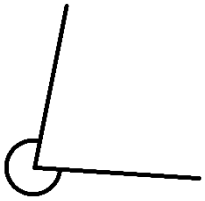

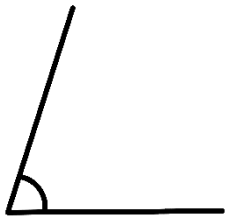

Benoem die volgende hoeke.

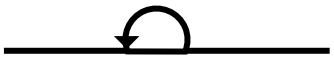

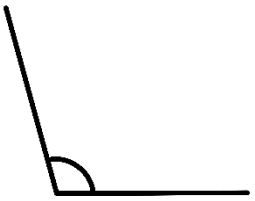

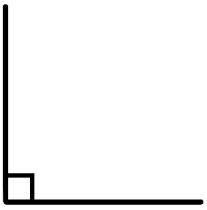

Wat is die grootte van die volgende hoeke?

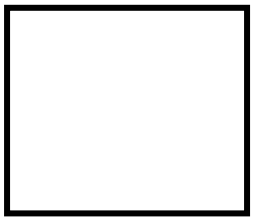

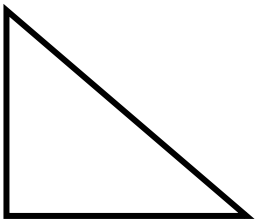

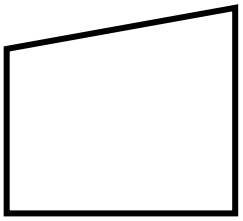

Hoeveel regte hoeke het die volgende vorms?