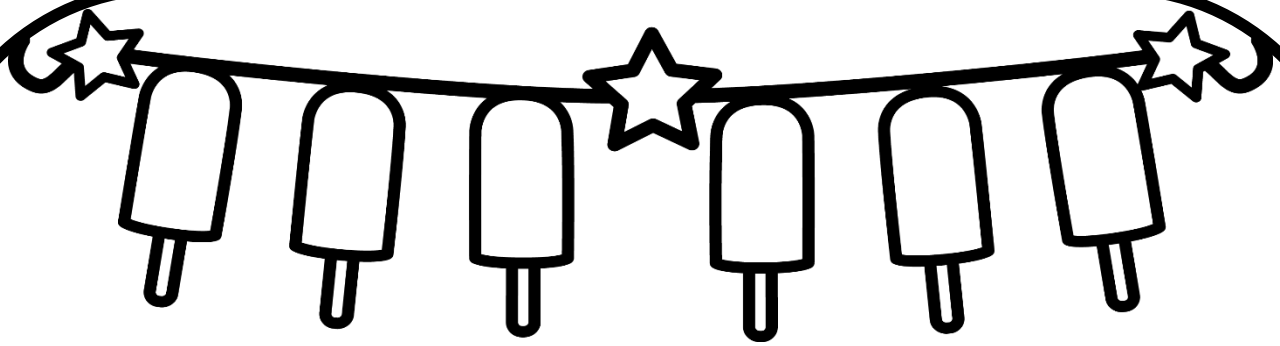

Number of the day

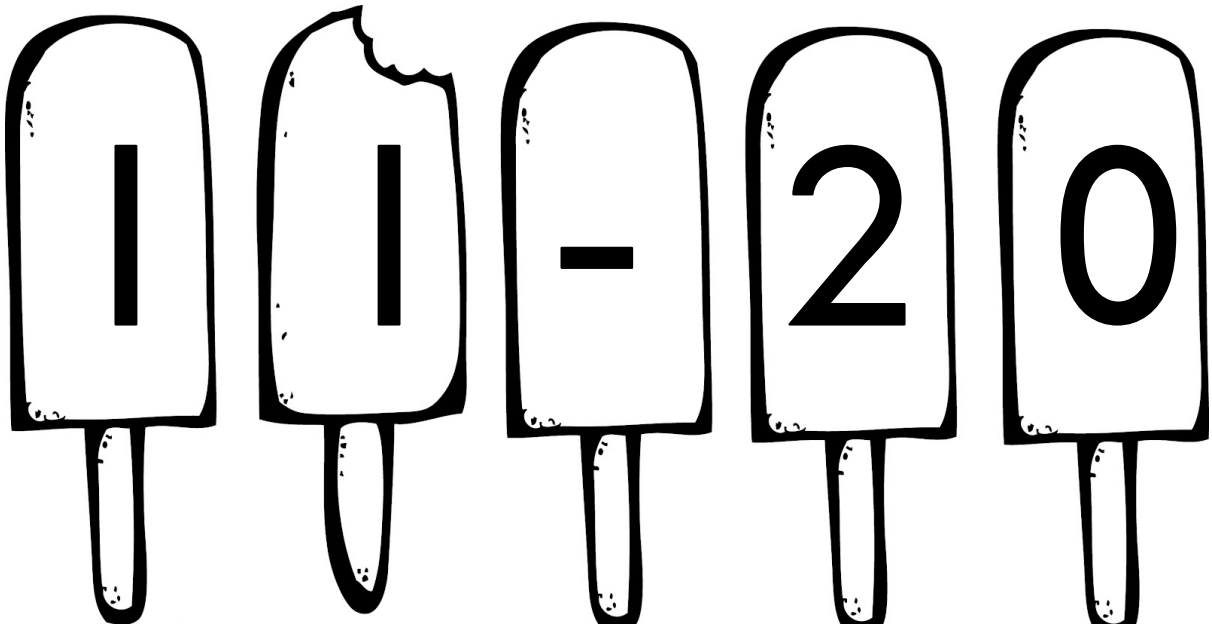

Name:

_____

Number of the day

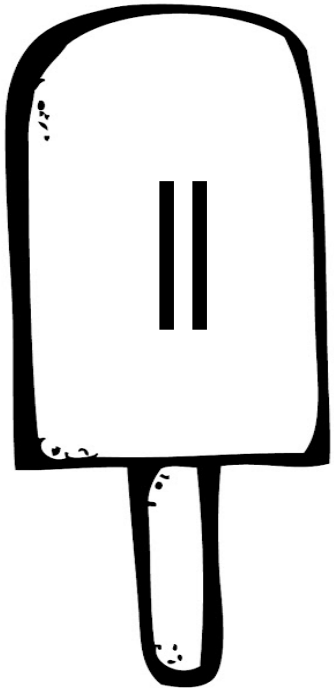

10 more than 11	
10 less than 11	
5 more than 11	
1 less than 11	

even number
uneven number

Expanded notation

------ = ------ + ------

Write the number name

---

before	between	after
___ 11	10 ___ 12	11 ___

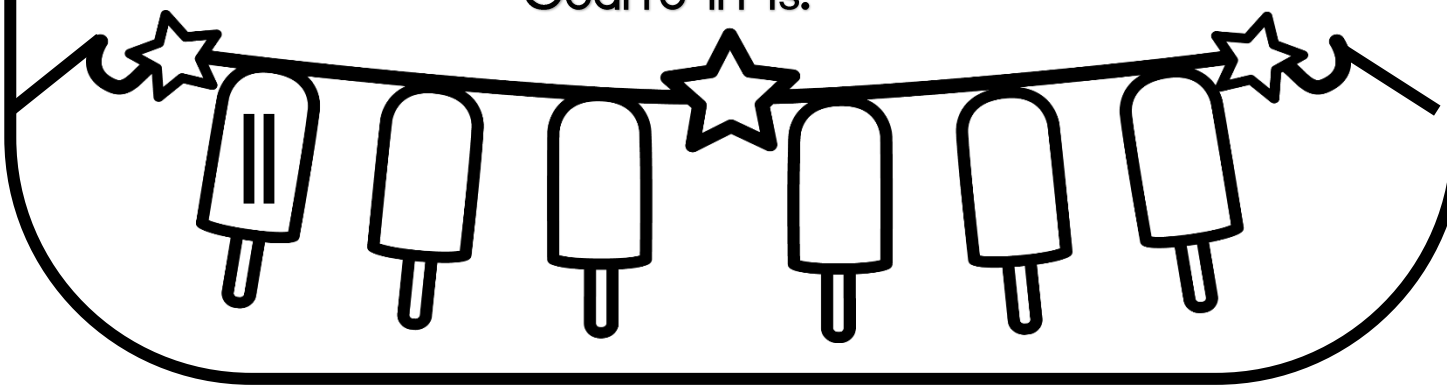

Colour 11 blocks.

Count in 1s.

Number of the day

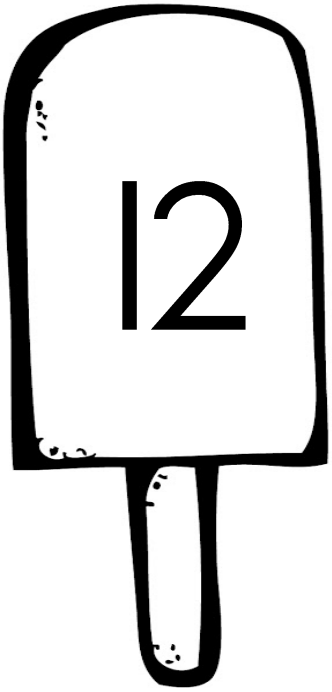

10 more than 12	
10 less than 12	
5 more than 12	
2 less than 12	

even number
uneven number

Expanded notation

------ = ------ + ------

Write the number name

---

before	between	after
___ 12	11 ___ 13	12 ___

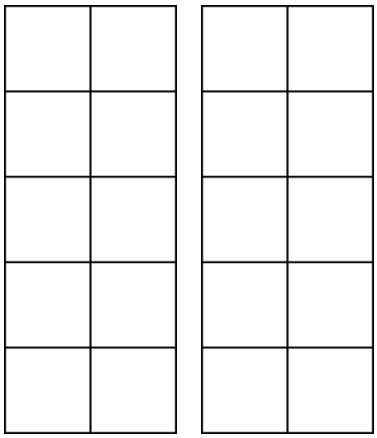

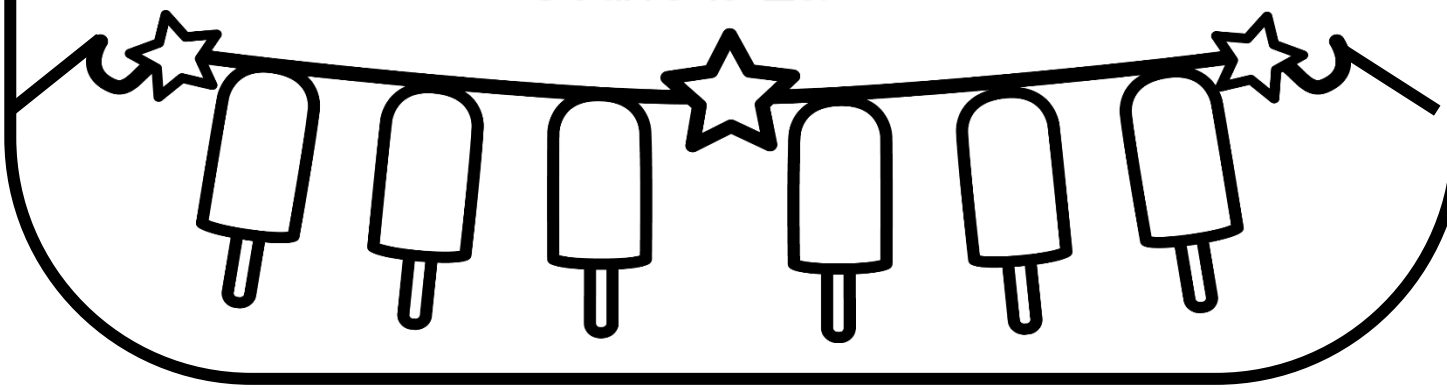

Count is 2s.

Colour 12 blocks.

Number of the day

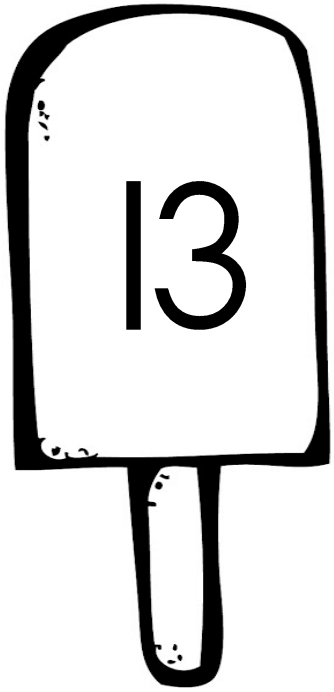

10 more than 13	
10 less than 13	
3 more than 13	
3 less than 13	

even number
uneven number

Expanded notation

------ = ------ + ------

Write the number name

---

before	between	after
___ 13	12 ___ 14	13 ___

Colour 13 blocks.

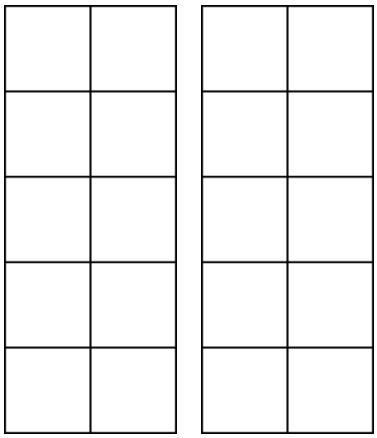

Count in 3s.

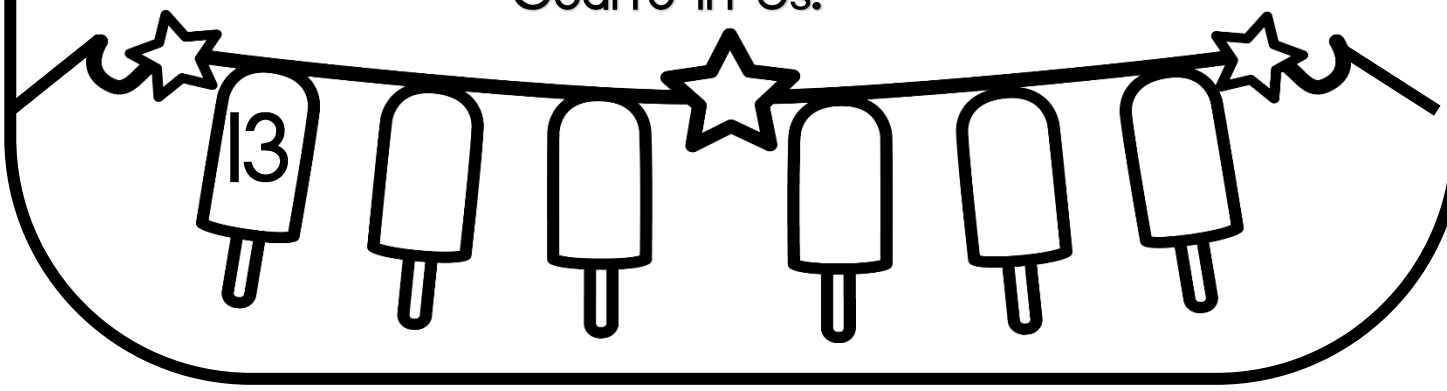

Number of the day

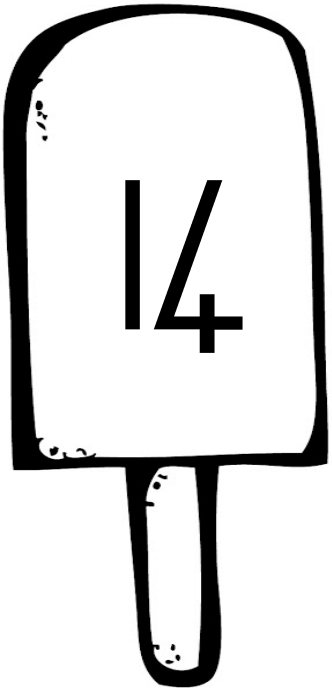

10 more than 14	
10 less than 14	
4 more than 14	
4 less than 14	

even number
uneven number

Expanded notation

------ = ------ + ------

Write the number name

---

before	between	after
___ 14	13 ___ 15	14 ___

Colour 14 blocks.

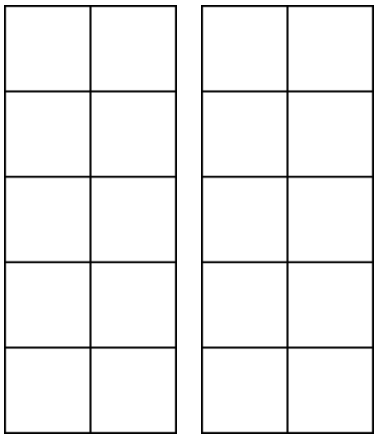

Count in 2s.

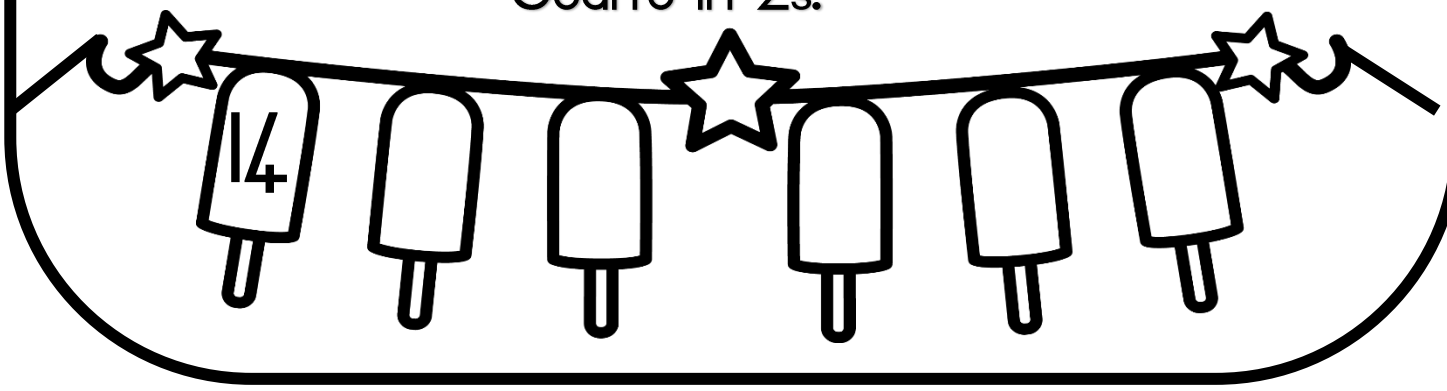

Number of the day

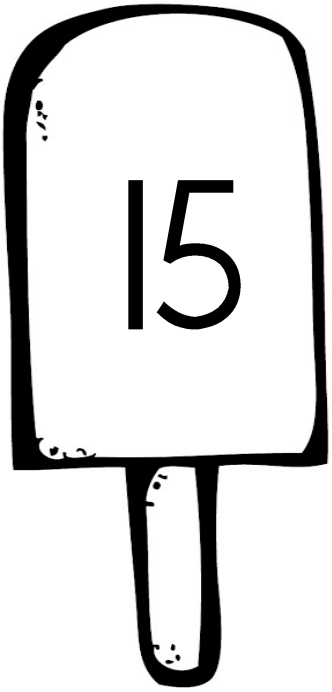

10 more than 15	
5 less than 15	
5 more than 15	
3 less than 15	

even number
uneven number

Expanded notation

------ = ------ + ------

Write the number name

---

before	between	after
___ 15	14 ___ 16	15 ___

Colour 15 blocks.

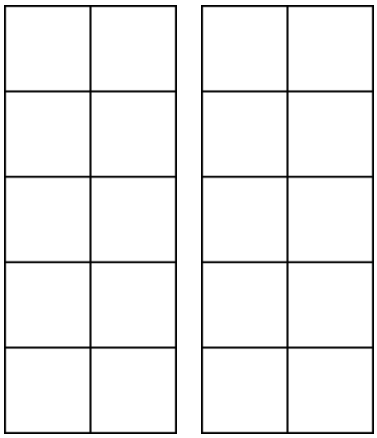

Count in 5s.

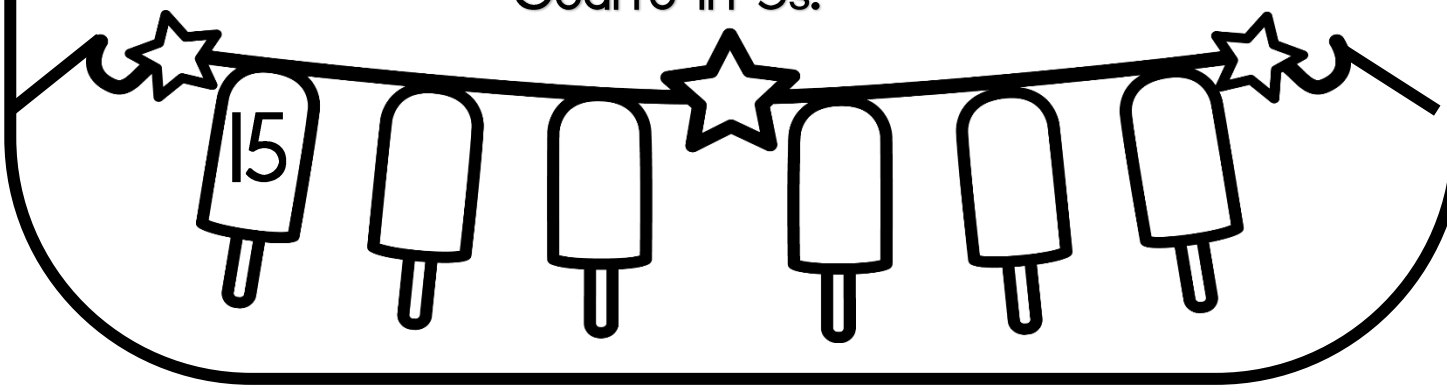

Number of the day

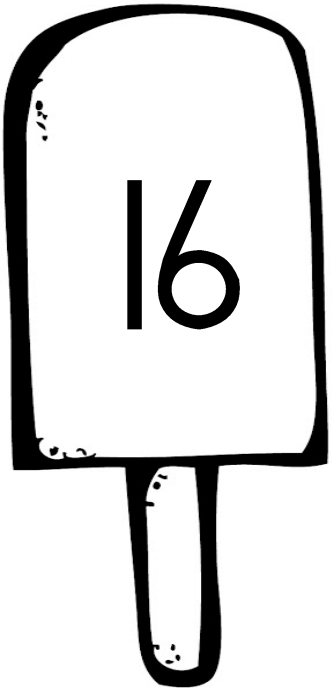

2 more than 16	
6 less than 16	
4 more than 16	
3 less than 16	

even number
uneven number

Expanded notation

------ = ------ + ------

Write the number name

---

before	between	after
___ 16	15 ___ 17	16 ___

Colour 16 blocks.

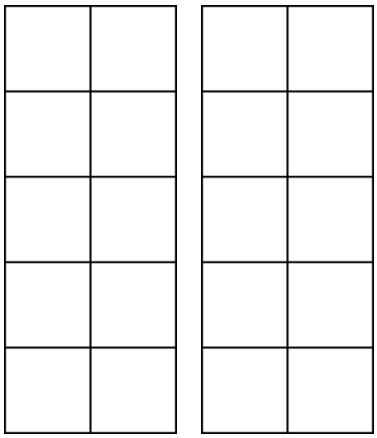

Count back in 2s.

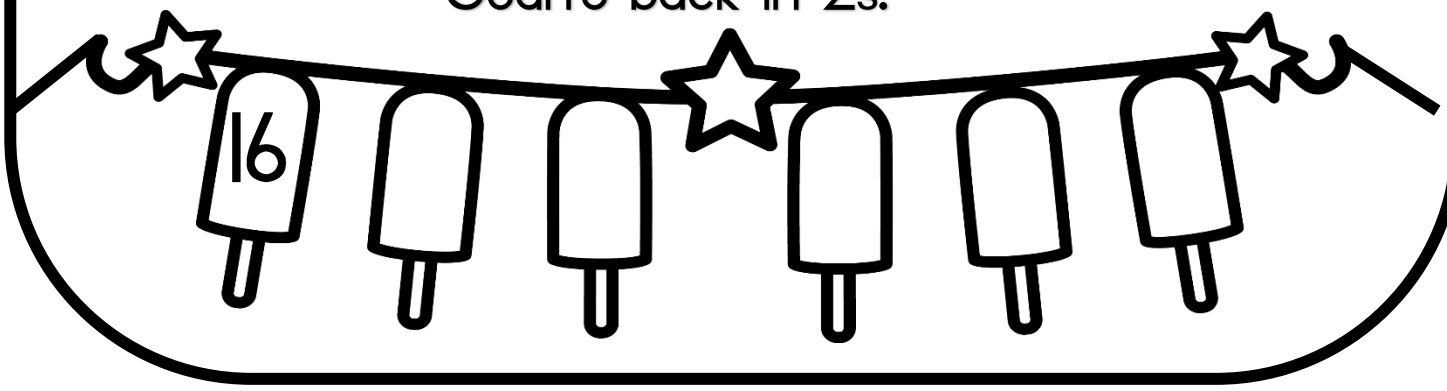

Number of the day

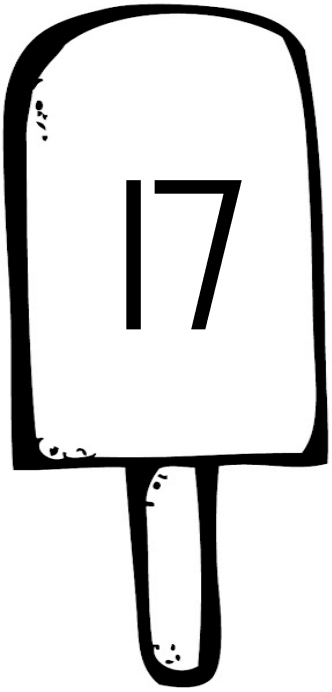

3 more than 17	
5 less than 17	
7 less than 17	
10 less than	

even number
uneven number

Expanded notation

------ = ------ + ------

Write the number name

---

before	between	after
___ 17	16 ___ 18	17 ___

Colour 17 blocks.

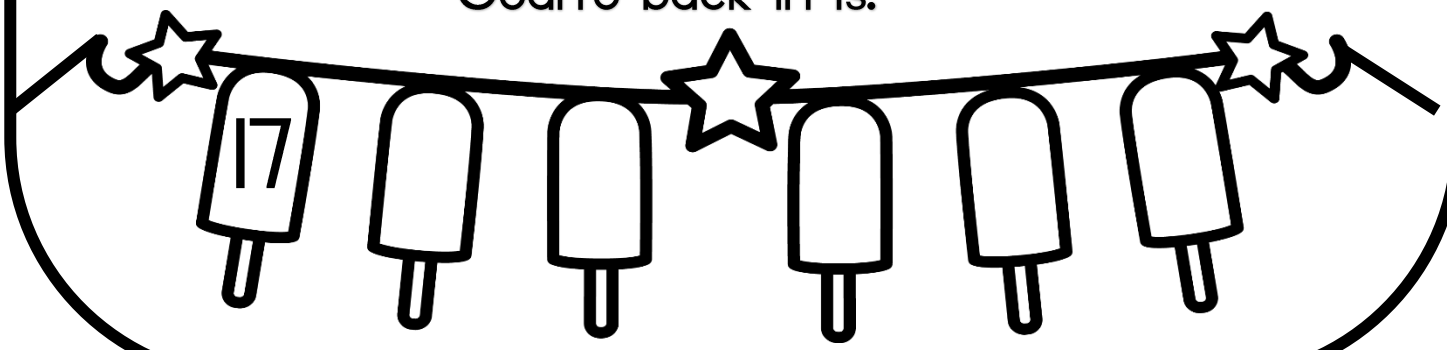

Count back in 1s.

Number of the day

2 more than 18	
10 less than 18	
9 less than 18	
5 less than 18	

even number
uneven number

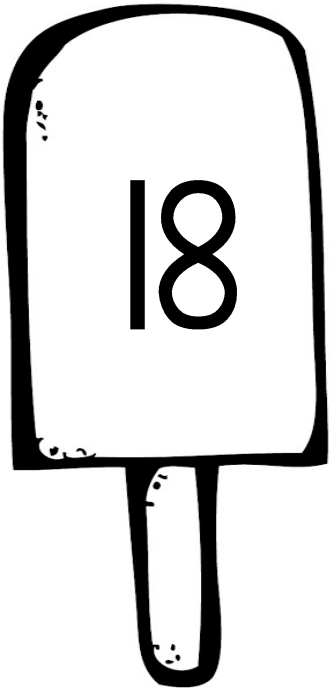

Expanded notation

------ = ------ + ------

Write the number name

---

before	between	after
___ 18	17 ___ 19	18 ___

Colour 18 blocks.

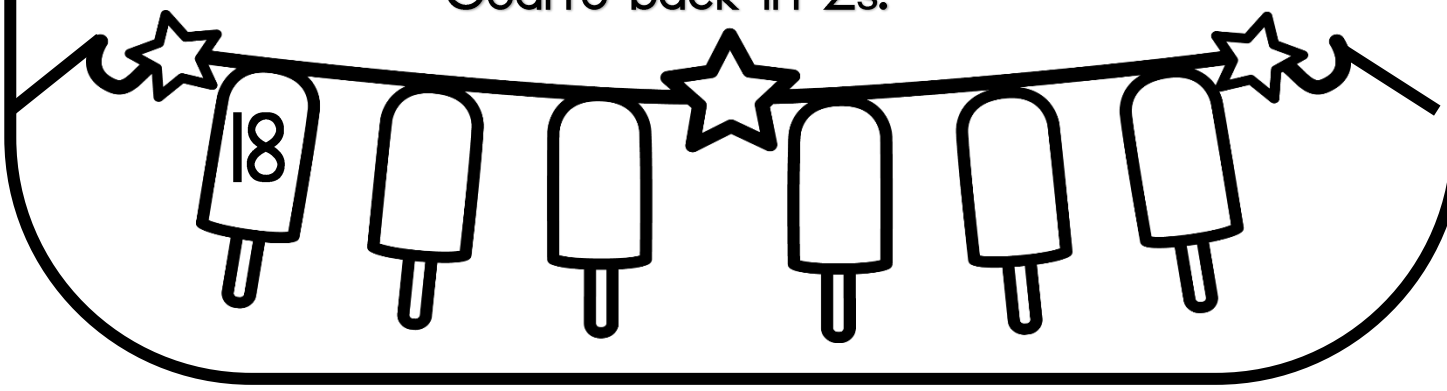

Count back in 2s.

Number of the day

1 more than 19	
9 less than 19	
6 less than 19	
3 less than 19	

even number
uneven number

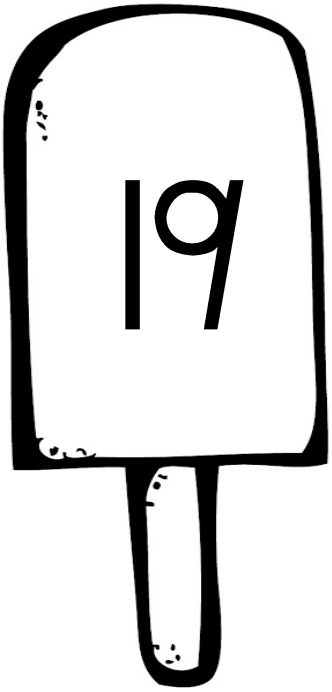

Expanded notation

------ = ------ + ------

Write the number name

---

before	between	after
___ 19	18 ___ 20	19 ___

Colour 19 blocks

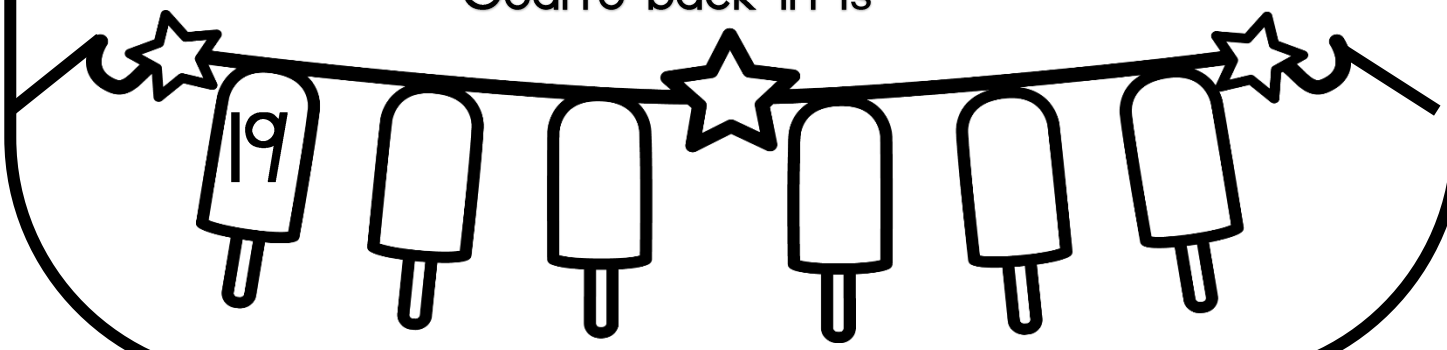

Count back in 1s

Number of the day

9 less than 20	
5 less than 20	
5 more than 20	
3 less than 20	

even number
uneven number

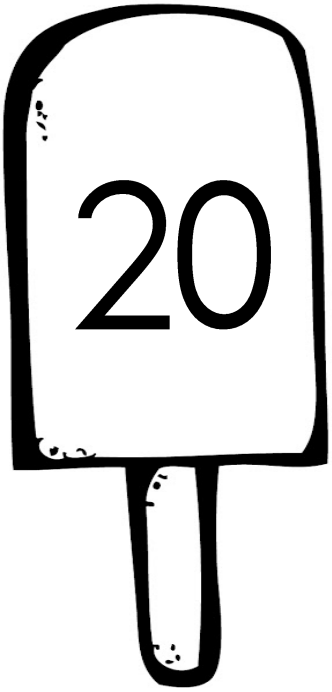

Expanded notation

------ = ------ + ------

Write the number name

---

before	between	after
___ 20	19 ___ 21	20 ___

Colour 20 blocks.

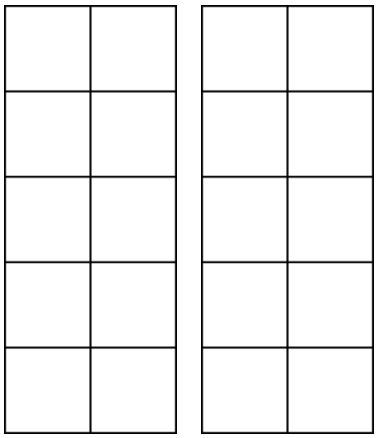

Count back in 2s.

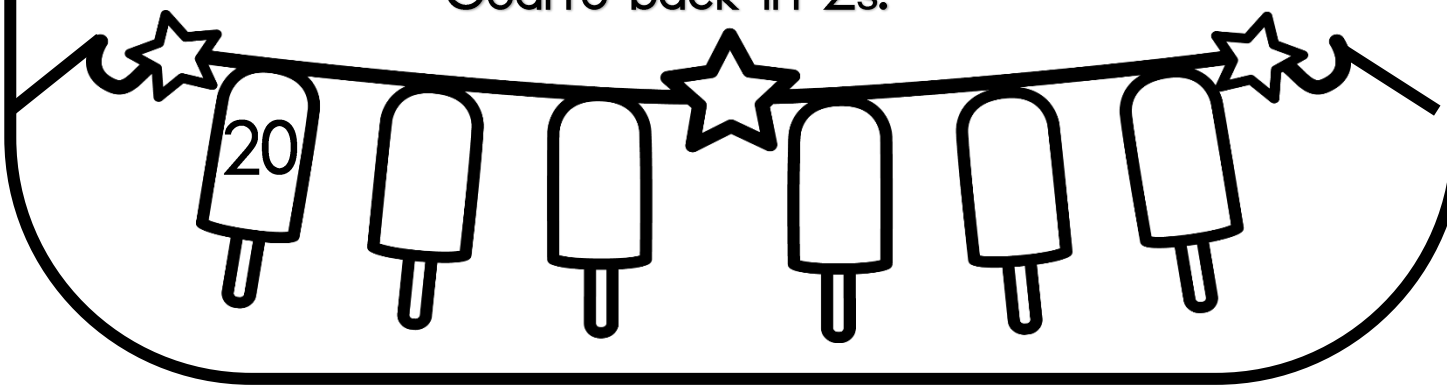