Digital time

a.m.

Any time in the morning between midnight and midday. Example:

01: 00	02: 00
03: 00	04: 00
05: 00	06: 00
07: 00	08: 00
09: 00	10: 00
11: 00	12: 00

p.m.

Any time in the afternoon or evening that is between midday and midnight. Example:

13: 00	14: 00
15: 00	16: 00
17: 00	18: 00
19: 00	20: 00
21: 00	22: 00
23: 00	24: 00

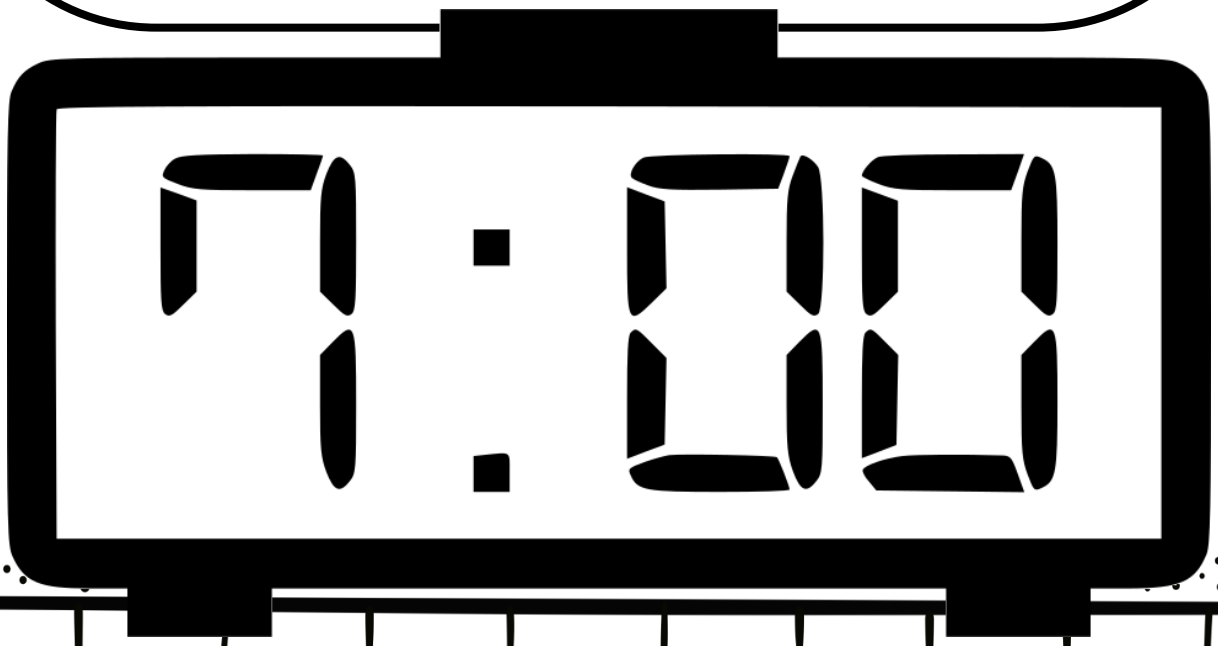

Digital time - PM

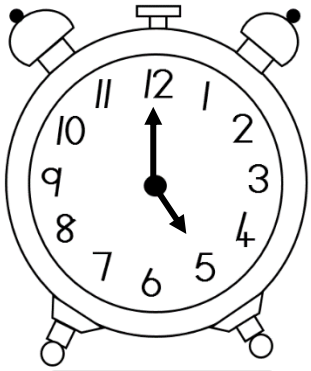

Complete the worksheet by writing the correct digital time for each clock.

:

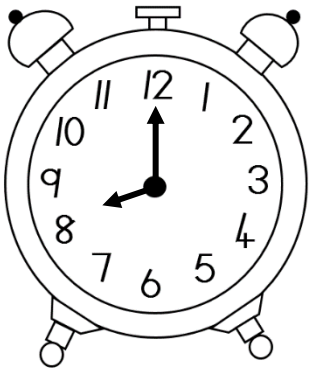

:

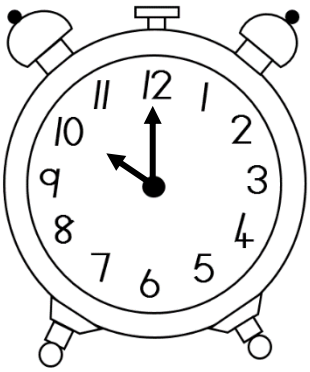

:

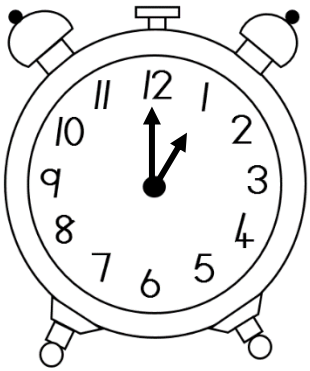

:

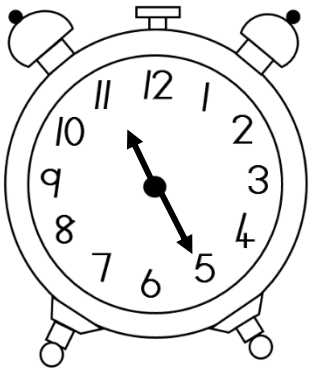

:

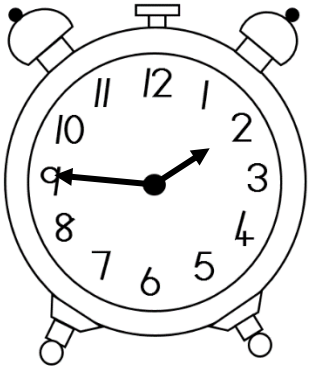

:

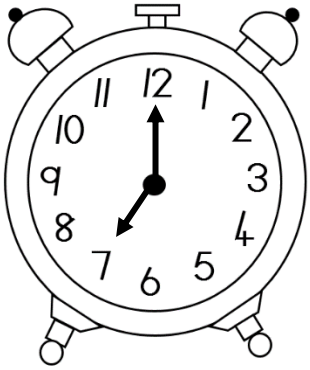

:

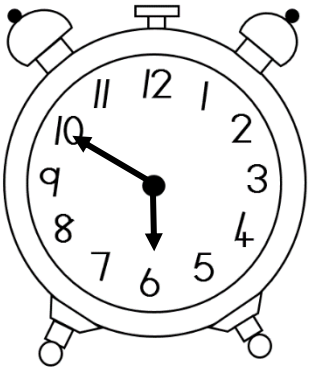

:

Digital time - PM

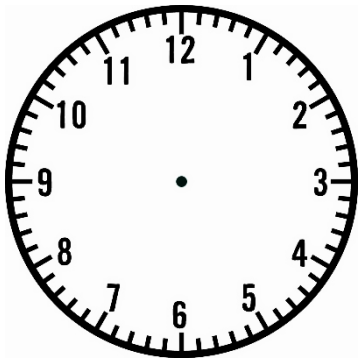

Draw the clocks hands for each time in p.m.

16:38

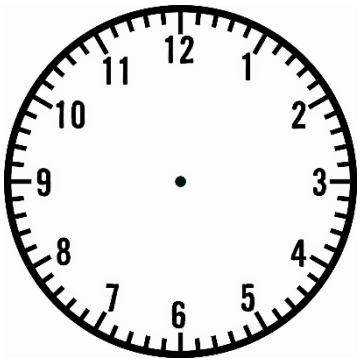

17:50

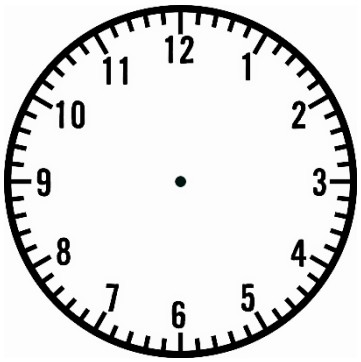

13: 25

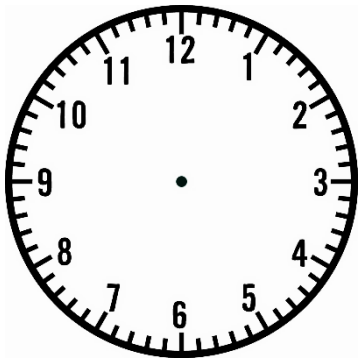

20:19

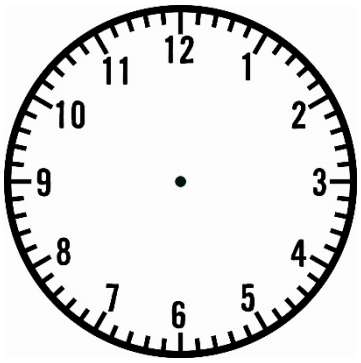

18:41

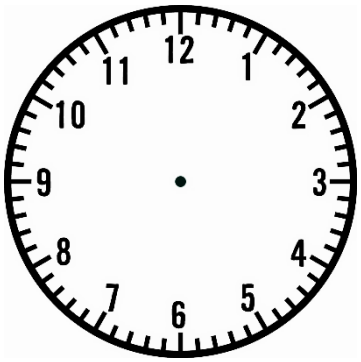

23:37

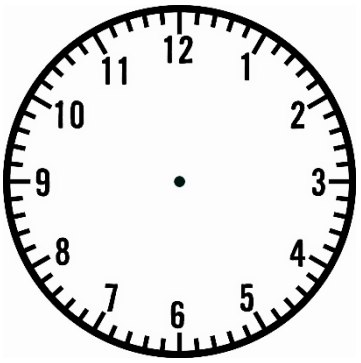

22:29

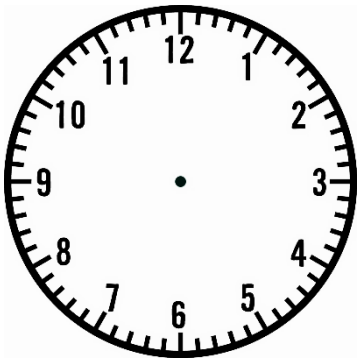

16:23

Digital time - AM

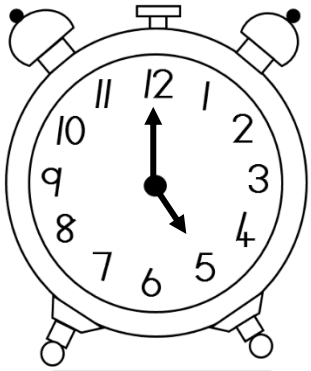

Complete the worksheet by writing the correct digital time for each clock.

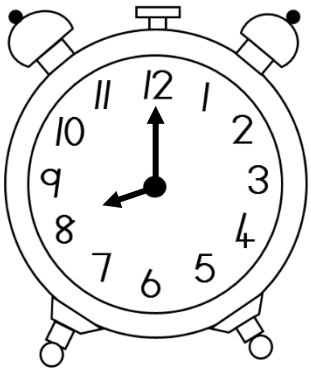

:

:

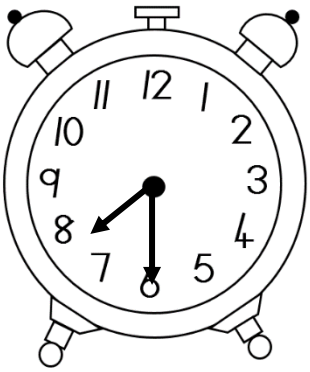

:

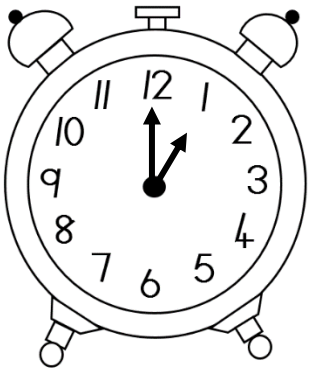

:

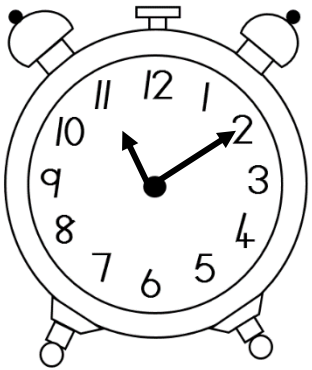

:

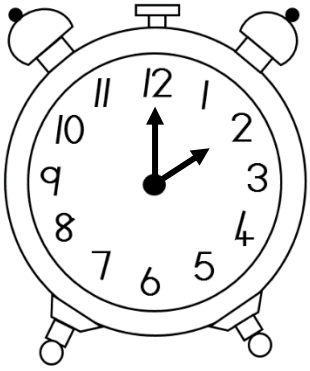

:

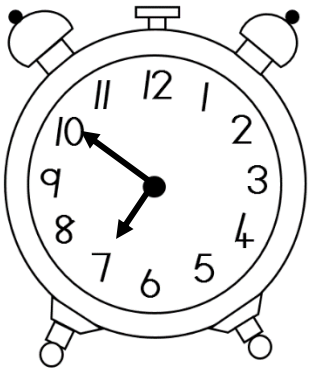

:

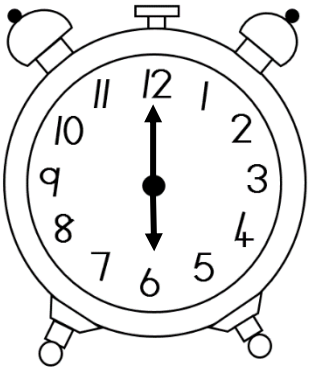

:

Digital time - AM

Study the clocks and circle the correct answers.

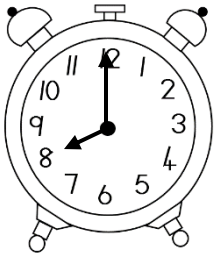	7:00 8:00 9:00	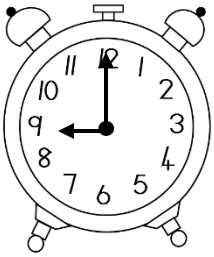	10:00 9:00 7:00
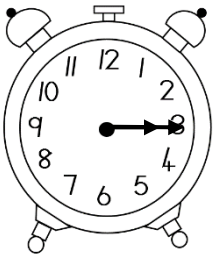	4:15 2:15 3:15	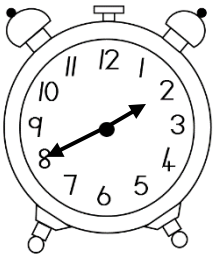	2:40 1:40 3:40
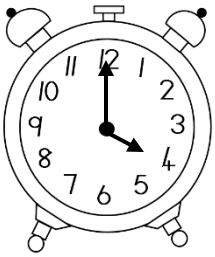	4:00 5:00 3:00	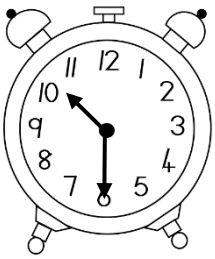	1:20 11:30 10:30
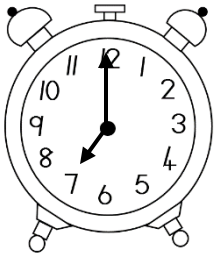	7:00 8:00 6:00	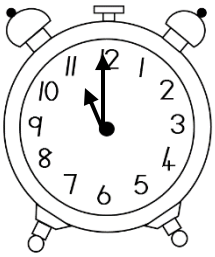	1:00 11:00 10:00
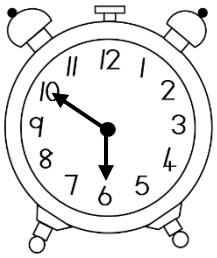	7:50 5:50 6:50	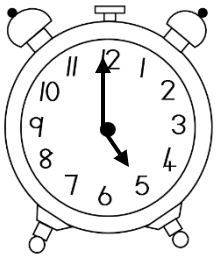	4:00 5:00 6:00

Digital time - AM

Draw the clocks hands for each time in a.m.

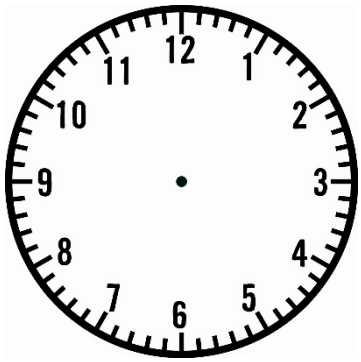

01:38

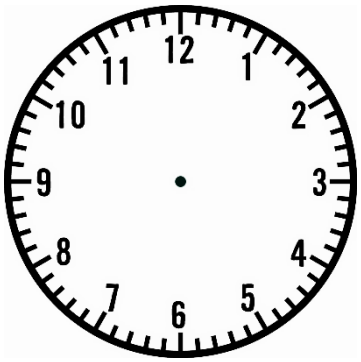

05:50

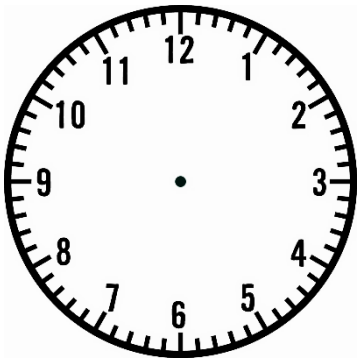

03: 25

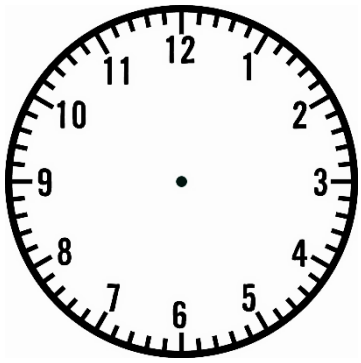

08:19

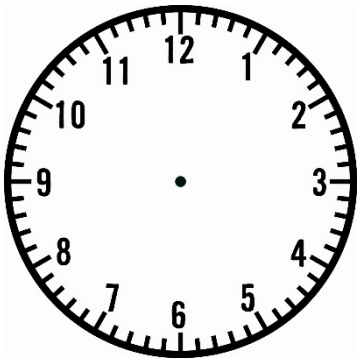

06:41

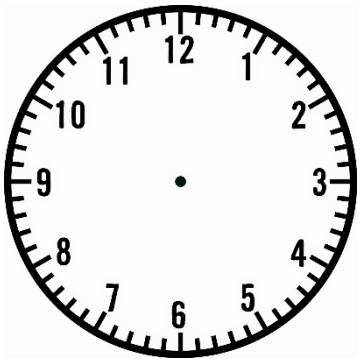

11:37

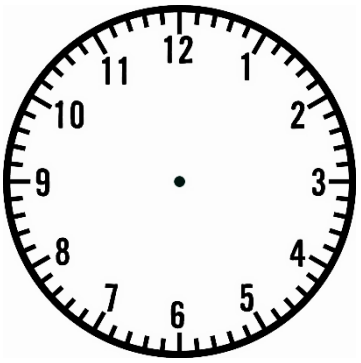

10:29

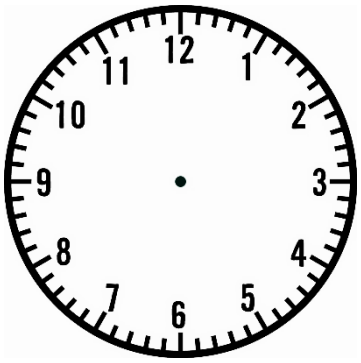

04:23

Digital time - PM

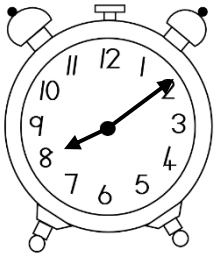

Study the clocks and circle the correct answers.

21:10
20:10
22:10

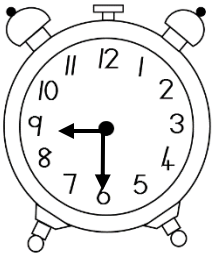

21:30
20:30
22:30

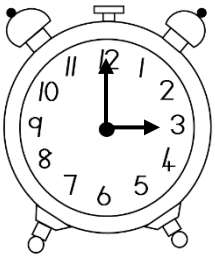

14:00
15:00
13:00

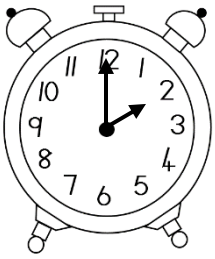

15:00
14:00
13:00

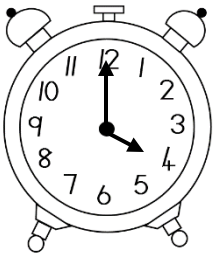

14:00
15:00
16:00

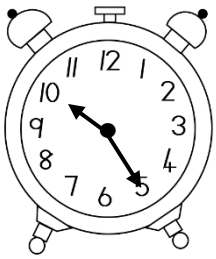

21:25
22:25
23:25

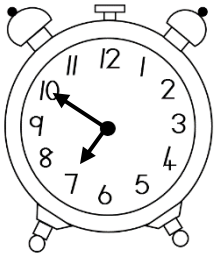

17:50
18:50
19:50

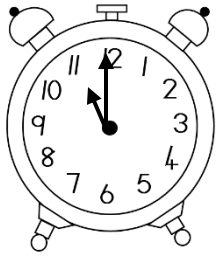

21:00
22:00
23:00

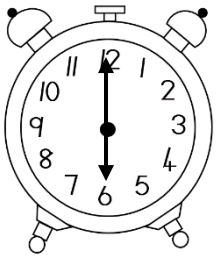

17:00
18:00
16:00

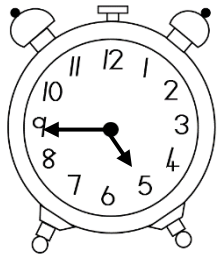

18:45
17:45
16:45

Digital time - AM and PM

Study the times in the blocks on the left, then write the time out in words. The first one is done as an example.

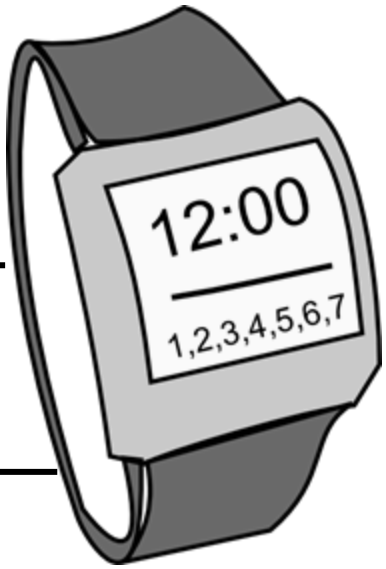

6:00	six o'clock
17:00	_____
16:00	_____
1:15	_____
23:00	_____
12:30	_____
18:45	_____

Digital time - AM

These clocks need some hands! Study the times in the blocks below and draw the clocks hands.

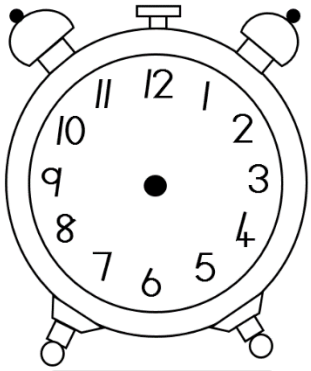

7:00

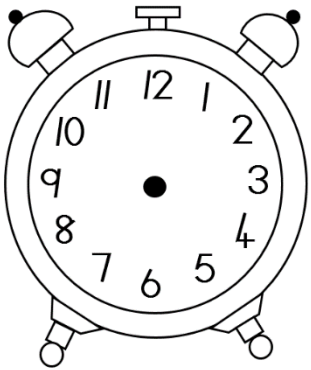

1:15

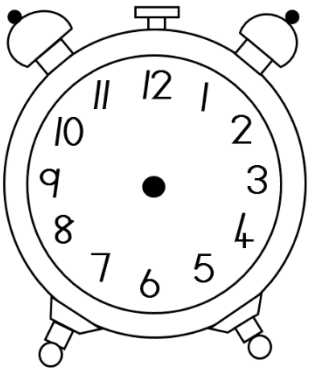

11:00

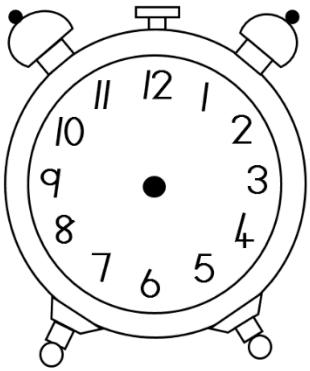

5:15

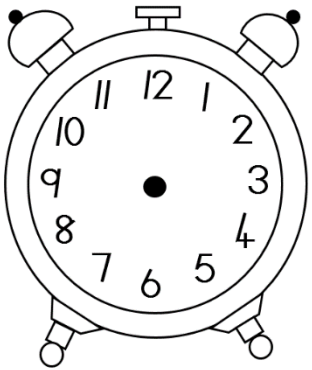

12:20

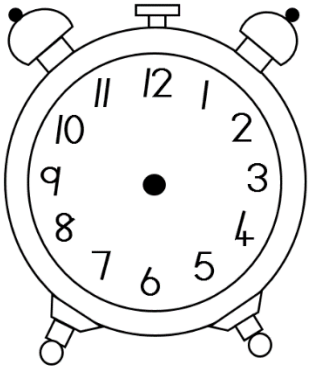

10:45

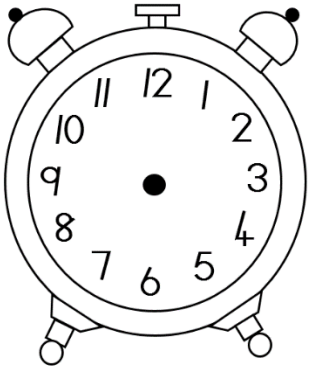

3:00

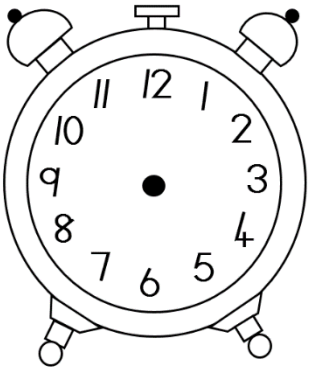

9:00

Digital time - AM and PM

These clocks need some hands! Study the times in the blocks below and draw the clocks hands.

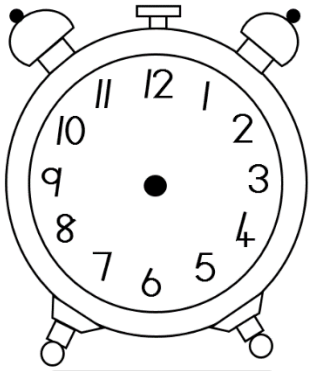

24:00

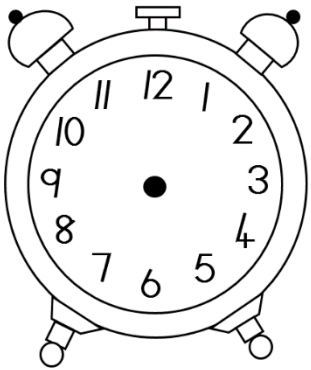

13:30

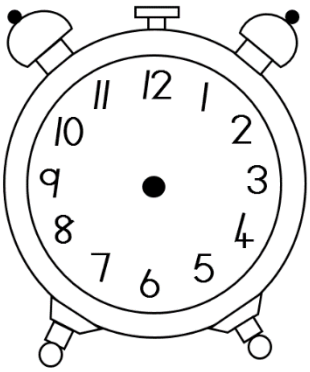

11:00

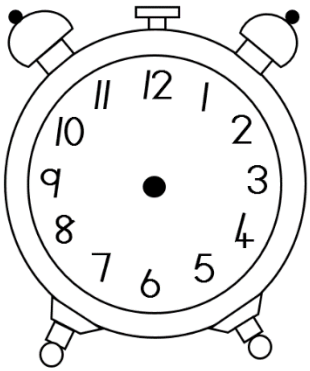

6:10

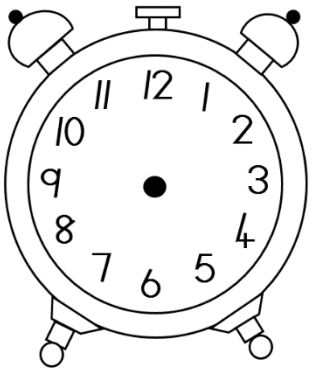

12:20

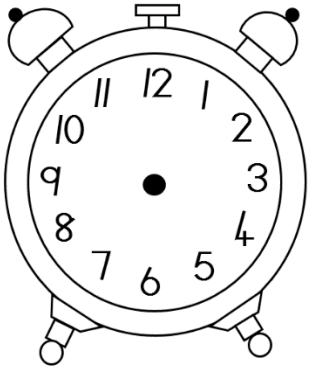

18:30

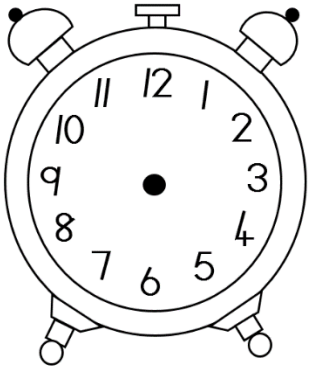

23:00

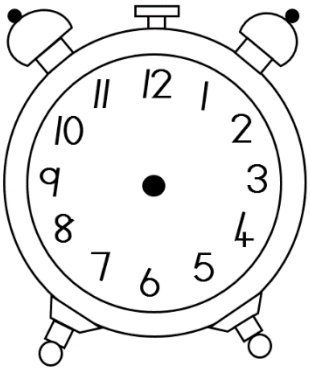

9:00

Digital time - AM and PM

Study the clocks and decide if the time is AM or PM. Colour the correct block.

4:00 AM PM	23:00 AM PM
9:00 AM PM	16:00 AM PM
21:00 AM PM	12:00 AM PM