3D SHAPES

1. Write the words in the block at the correct 3D shape.

cube	sphere	cylinder	rectangular prism	cone	Pyramid

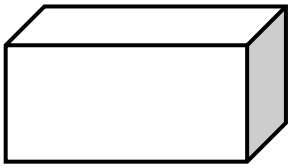

_____

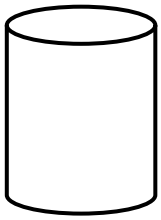

_____

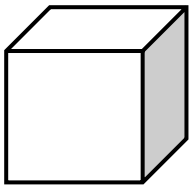

_____

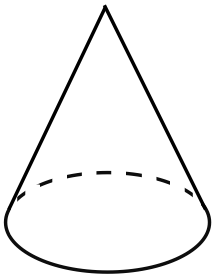

_____

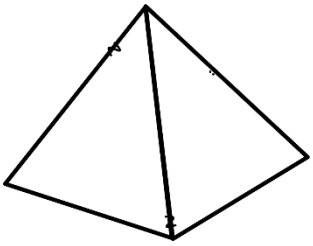

_____

2. Properties of shapes – Complete the table.

Shape	Number of edges	Number of faces	Shape of the faces
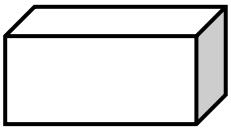			
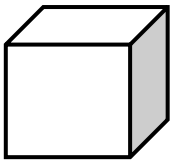			

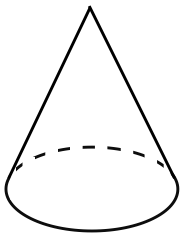			
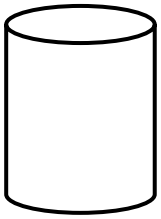			

3. Draw the following 3D shapes.

Cube	Cylinder	Pyramid

4. How many corners does each shape have?

Shape	Number of corners
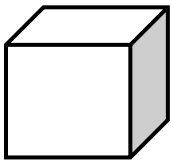	
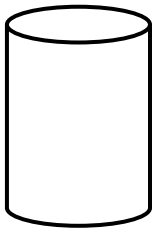	

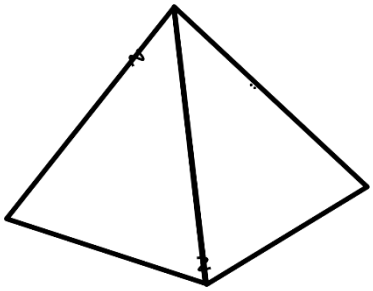	
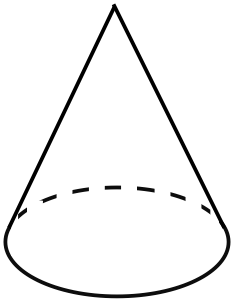	
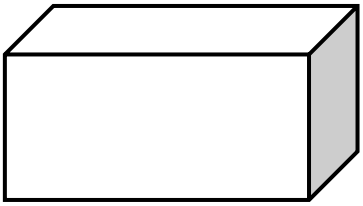	

MEMO

1. Write the words in the block at the correct 3D shape.

cube	sphere	cylinder	rectangular prism	cone	Pyramid

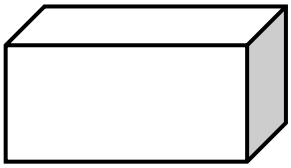

rectangular prism

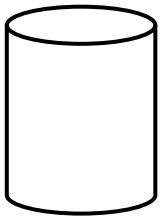

cylinder

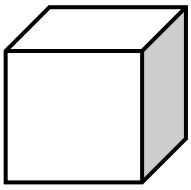

cube

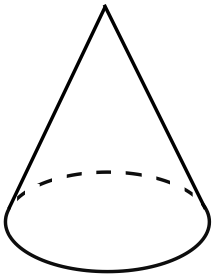

cone

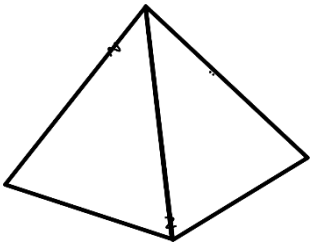

pyramid

2. Properties of shapes – Complete the table.

Shape	Number of edges	Number of faces	Shape of faces
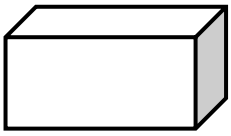	12	6	• Square • Rectangular prism
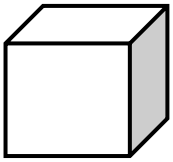	12	6	• Squares

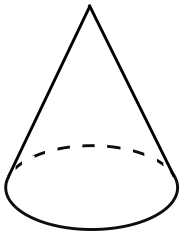	1	2	• Circle
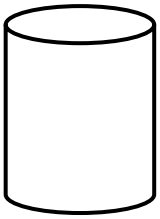	2	3	• Circles • Rectangular prism.

3.

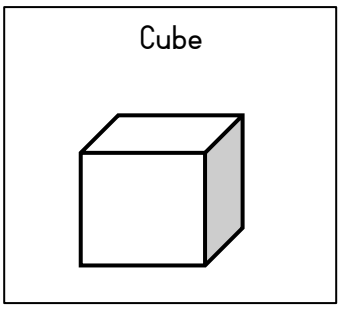

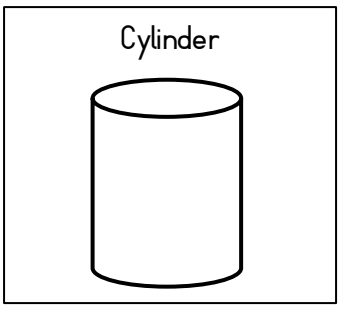

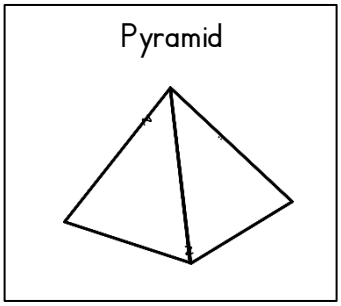

Draw the following 3D shapes.

4. How many corners does each shape have?

Shape	Amount of corners
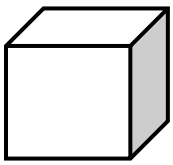	8
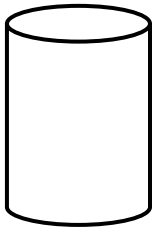	0

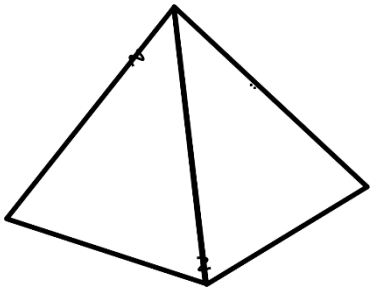	5
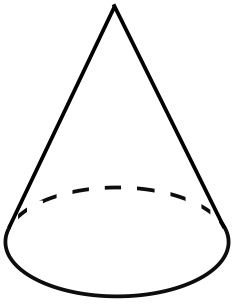	1
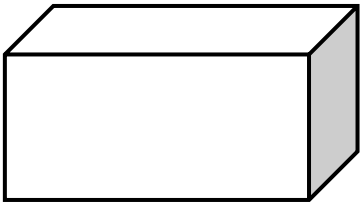	8