Mathematics

GRADE 2

Term 4

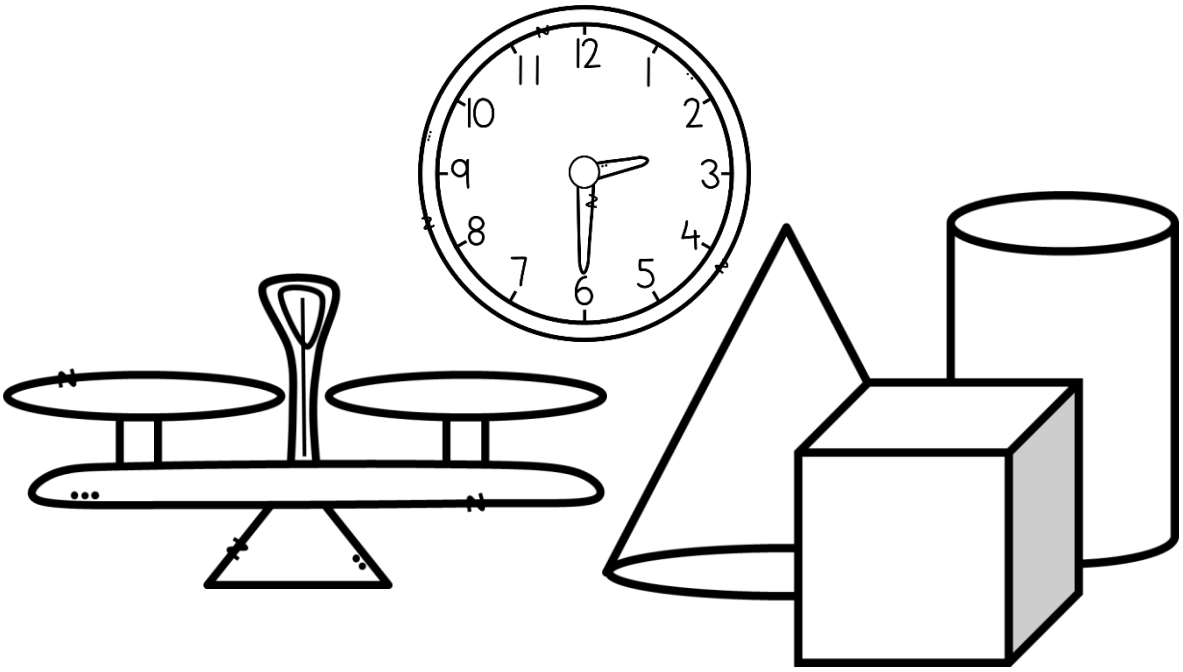

Name:

Bubblegum counting

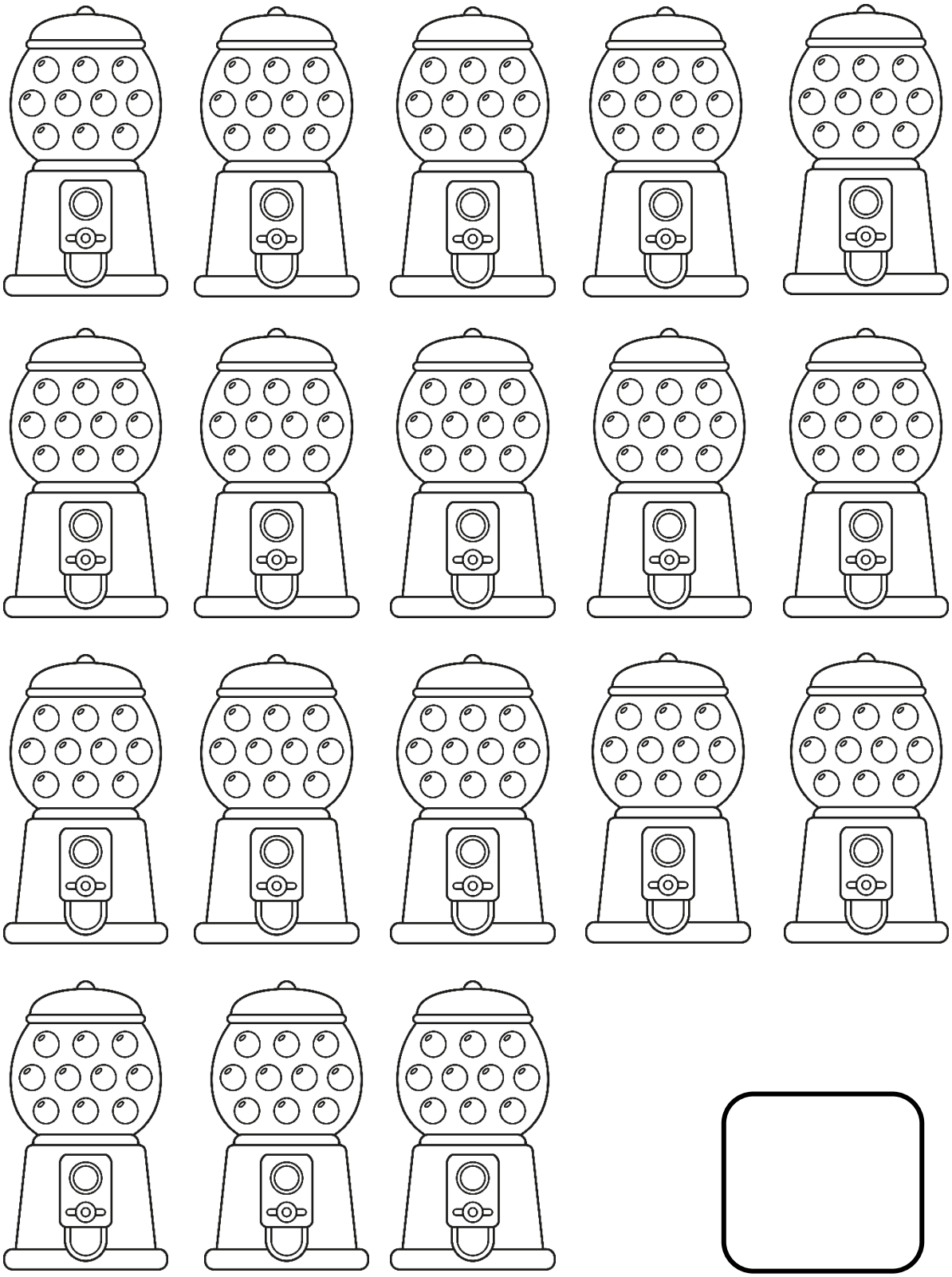

Count the pieces of bubblegum by counting in groups.

Counting in groups

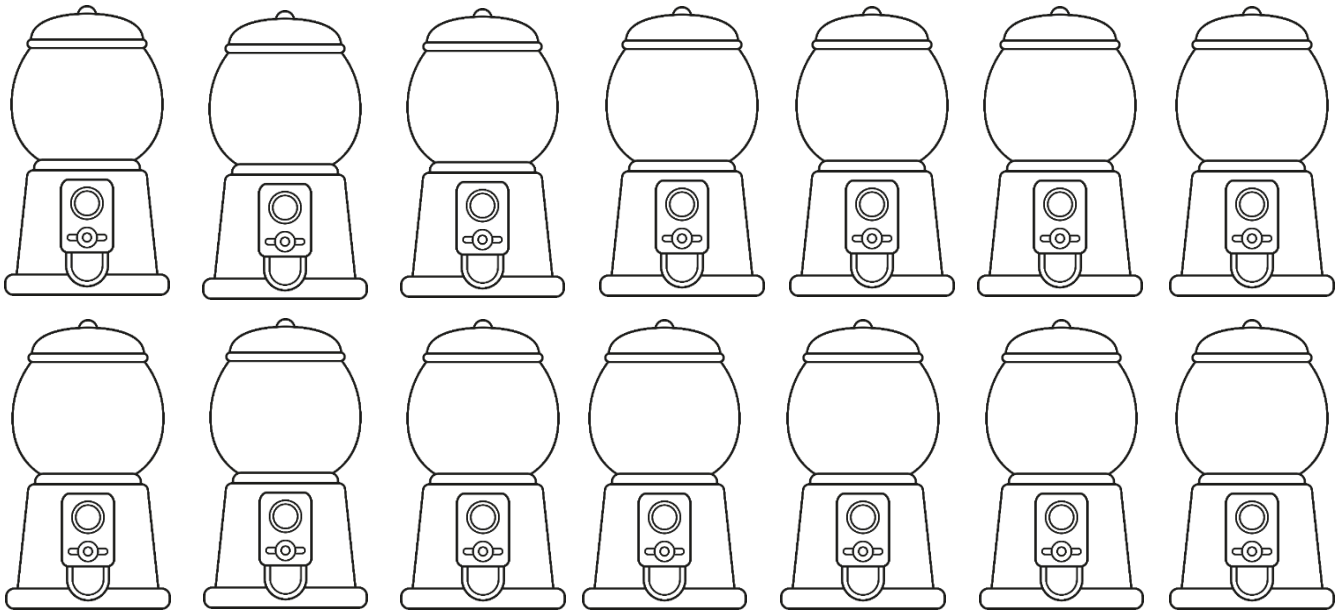

Mary would like to buy 36 pieces of bubblegum. Help Mary to count to 36 by counting in groups. (You must draw 3 bubblegum in each machine till you get to 36.)

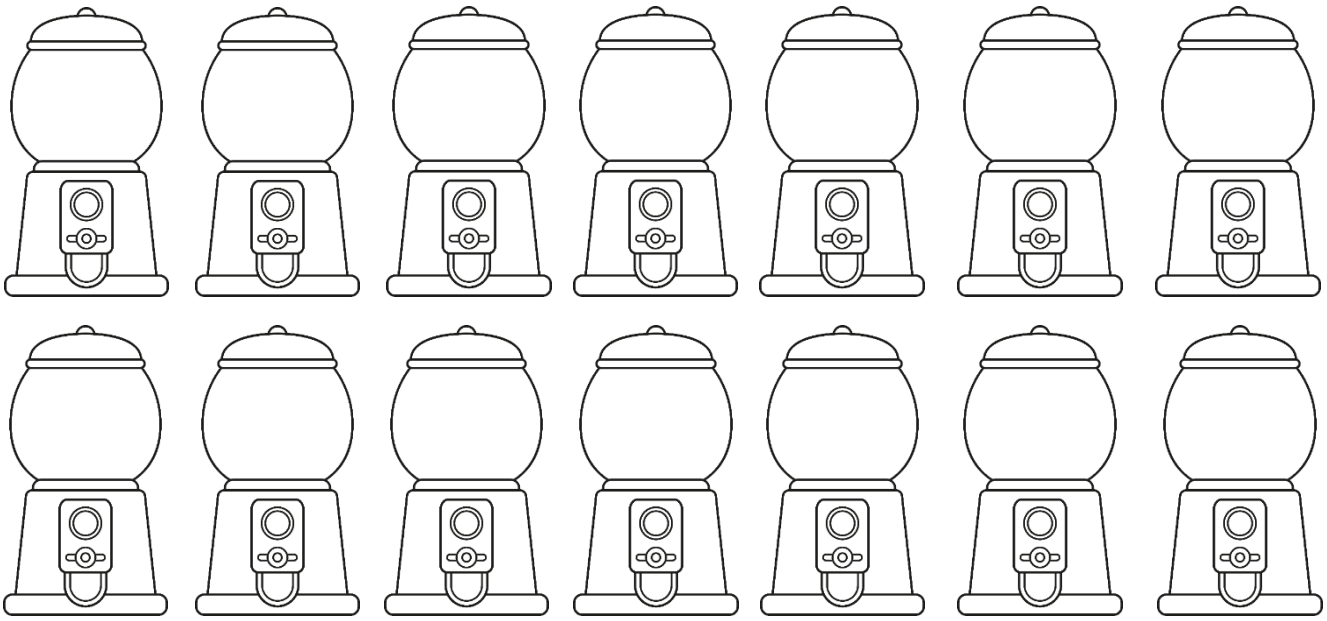

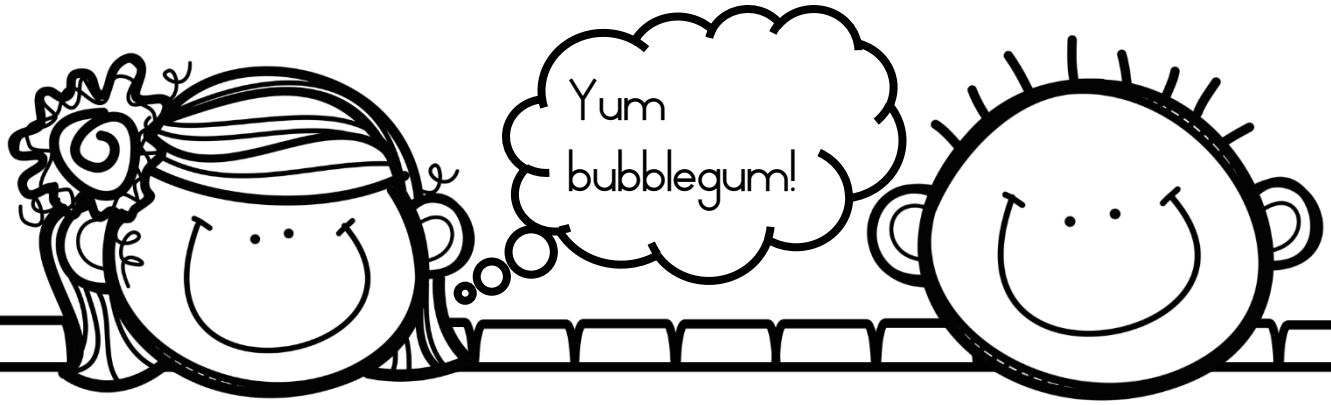

David would like to buy 48 pieces of bubblegum. Help David to count to 48 by counting in groups. (You must draw 4 bubblegum in each machine till you get to 48.)

Backwards and forwards

Count forwards in tens from 130 to 200.

130 → ☐ → ☐ → ☐ → ☐ → ☐ → ☐ → ☐ → 200

Count forwards in fives from 115 to 150.

115 → ☐ → ☐ → ☐ → ☐ → ☐ → ☐ → ☐ → 150

Count backwards in fives from 135 to 100.

135 → ☐ → ☐ → ☐ → ☐ → ☐ → ☐ → ☐ → 100

Count backwards in tens from 190 to 120.

190 → ☐ → ☐ → ☐ → ☐ → ☐ → ☐ → ☐ → 120

Count forwards in threes from 66 to 87.

66 → ☐ → ☐ → ☐ → ☐ → ☐ → ☐ → ☐ → 87

Count backwards in in threes from 190 to 169.

190 → ☐ → ☐ → ☐ → ☐ → ☐ → ☐ → ☐ → 169

Number names and number symbols

Write the number symbol underneath each number name.

One hundred and twenty two

_____

Two hundred

_____

Fifty nine

_____

One hundred and twenty five

_____

One hundred and fifty

_____

Seventy two

_____

Sixty three

_____

One hundred

_____

Forty four

_____

Number names and number symbols

Write the number symbol for each number name.

1. Twenty three - _____
2. Fifty seven - _____
3. Eighty two - _____
4. One hundred and nine- _____
5. One hundred and eleven - _____
6. One hundred and twenty seven - _____

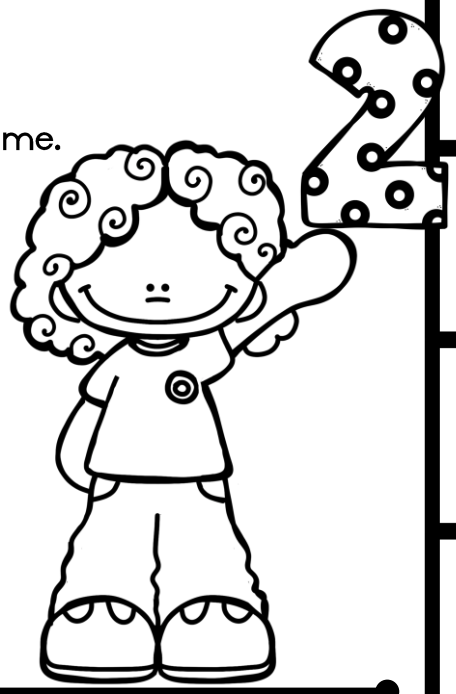

Match the number symbol with the number name by drawing a line.

66		One hundred and forty two
8		forty
172		Thirty eight
109		Fifty three
91		Eight
40		One hundred and nine
53		One hundred and seventy two
38		Ninety one
142		Sixty six

More than, less than or equal

Look at the numbers in the apples. Are the numbers in the apples more than, less than or equal to the other numbers?

89 ◯ 98

58 ◯ 63

41 ◯ 41

33 ◯ 18

47 ◯ 17

13 ◯ 18

86 ◯ 95

23 ◯ 23

62 ◯ 26

48 ◯ 84

Order

Order the numbers from the biggest to the smallest.

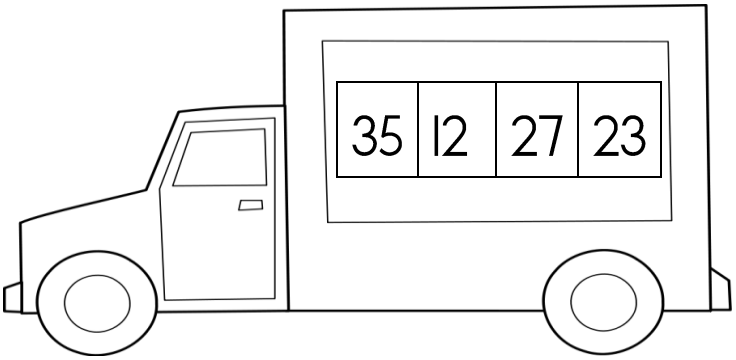

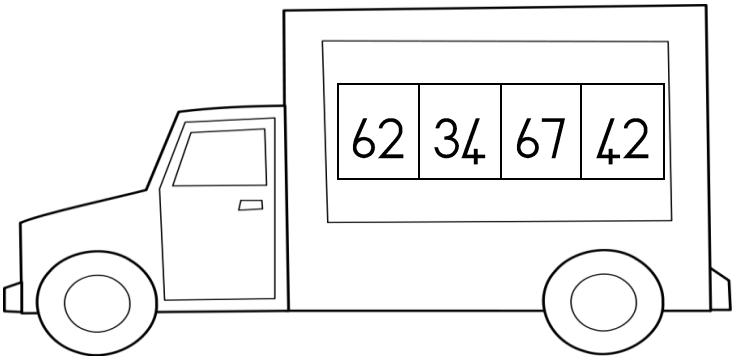

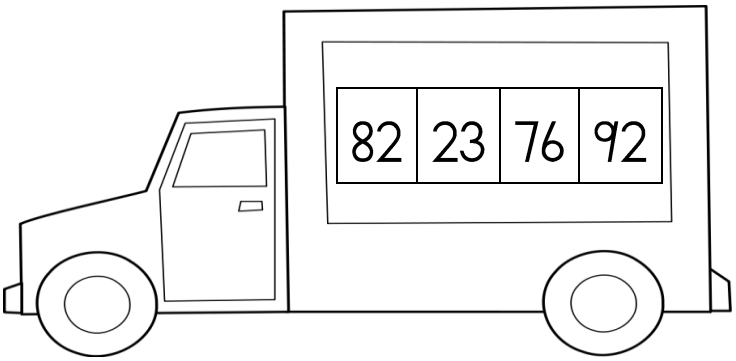

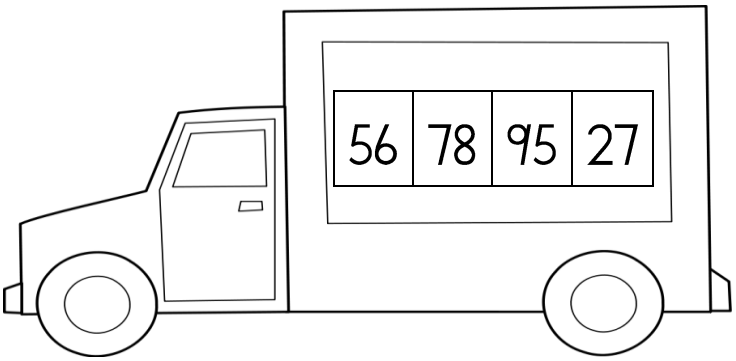

Order

Order the numbers from the smallest to the biggest.

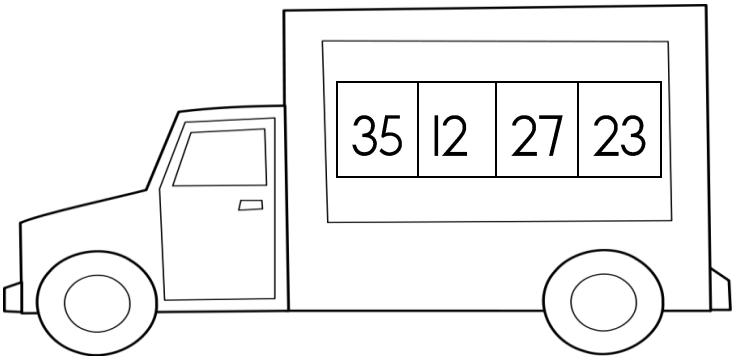

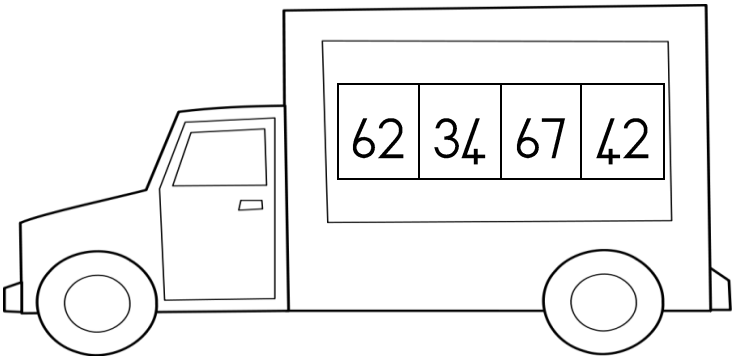

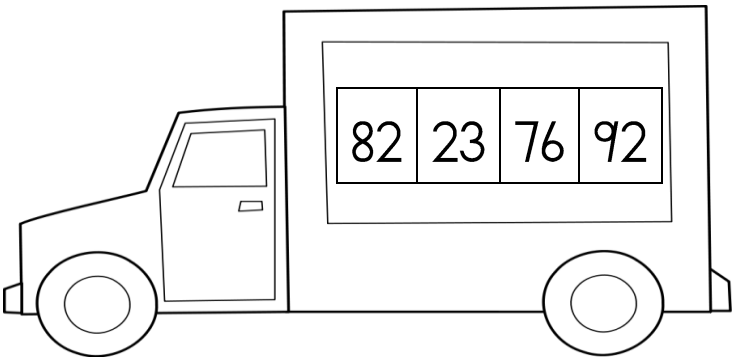

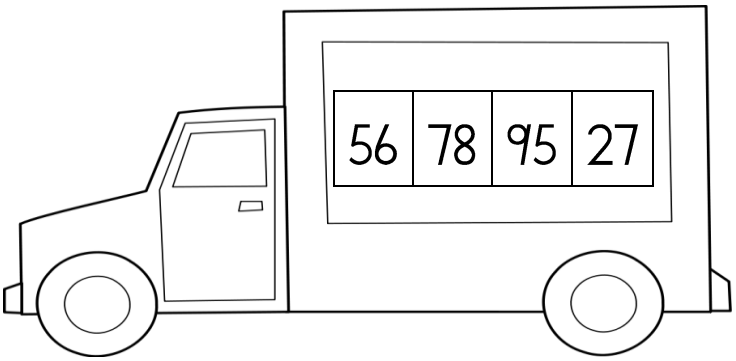

Order the numbers

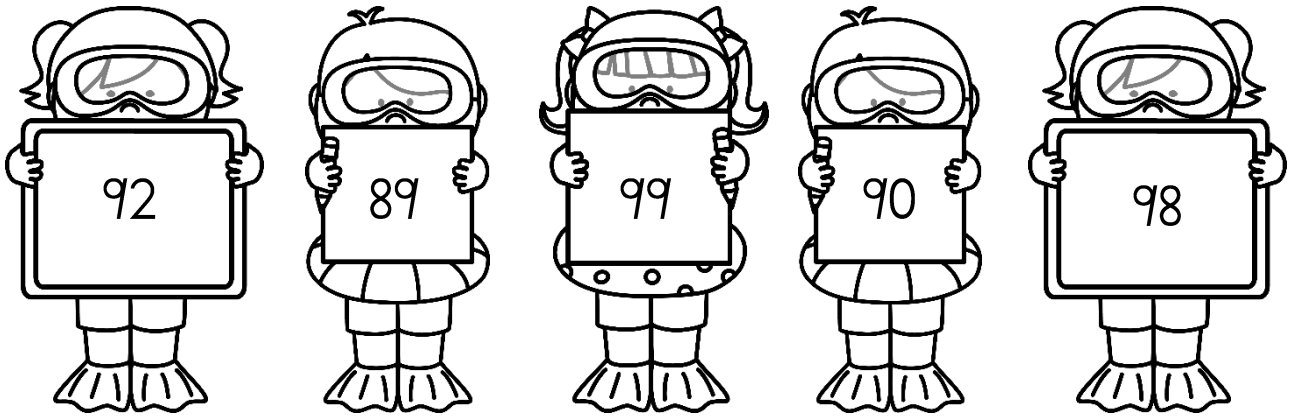

Order the numbers above from the biggest to the smallest.

_____

Order the numbers above from the smallest to the biggest.

_____

More than, less than or equal

Colour in the machine with the most bubblegum.

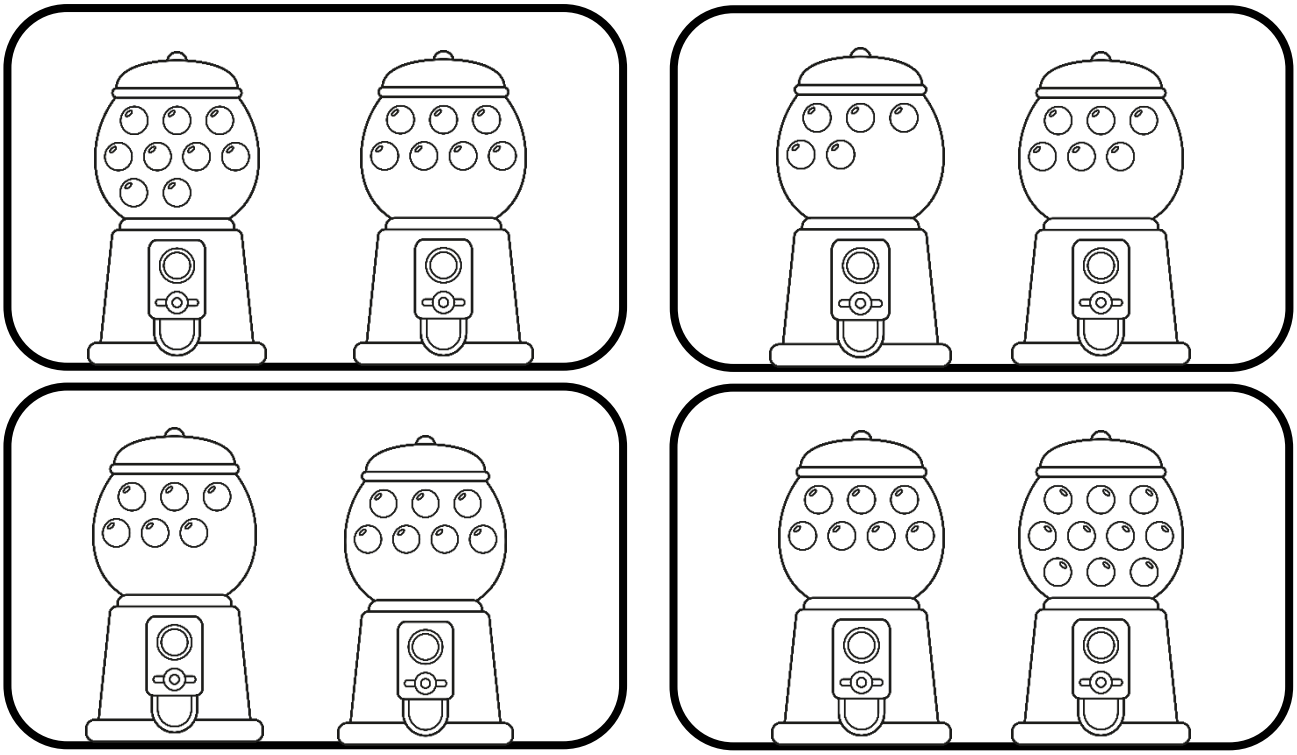

Fill in the missing numbers.

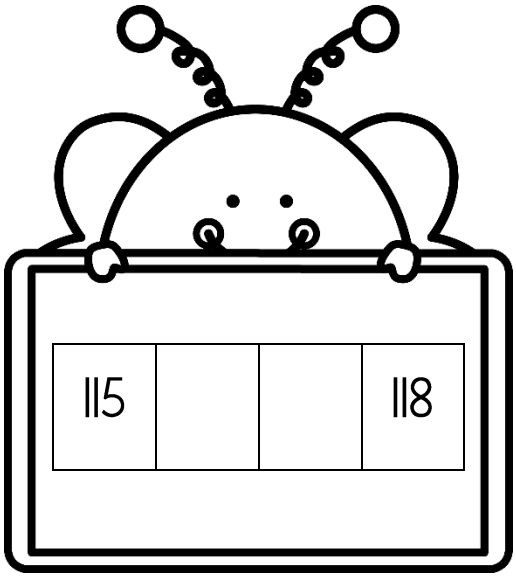

115			118

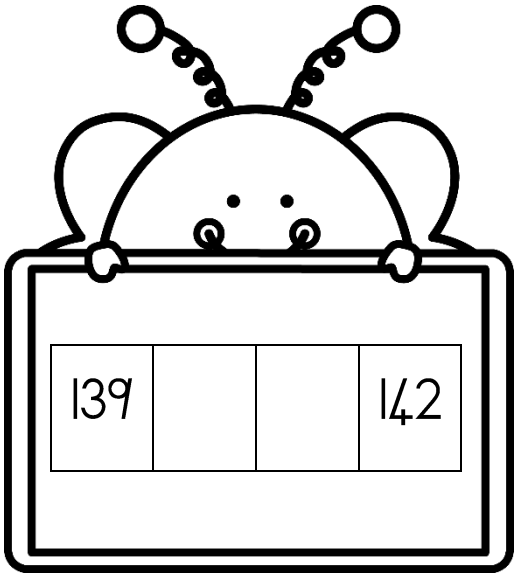

139			142

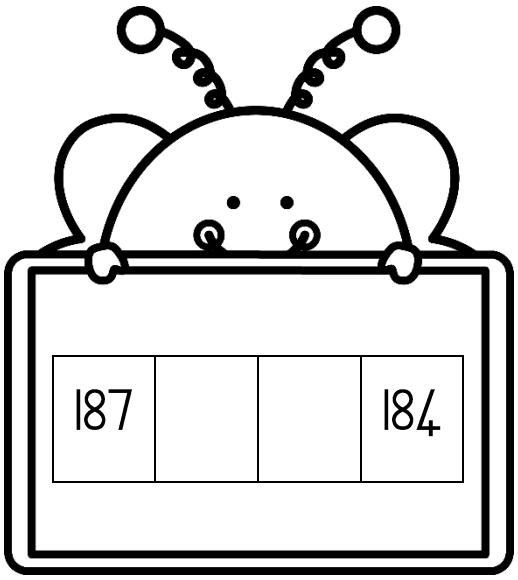

187			184

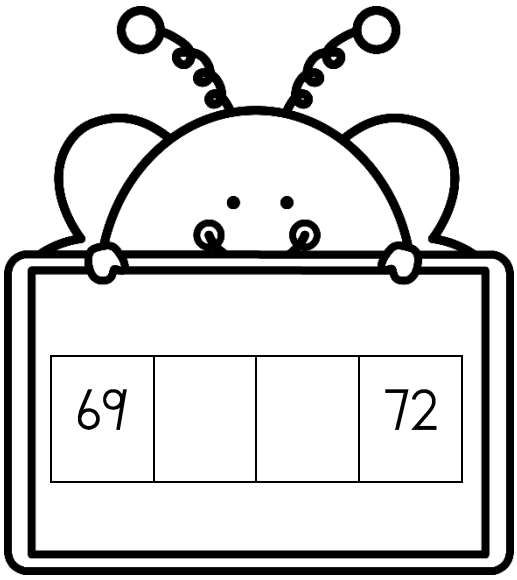

69			72

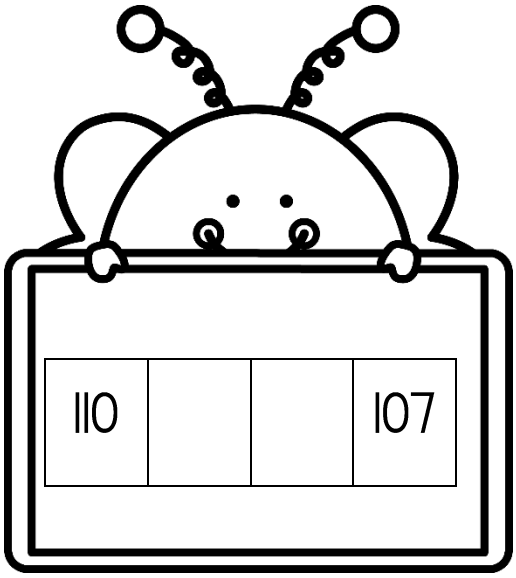

110			107

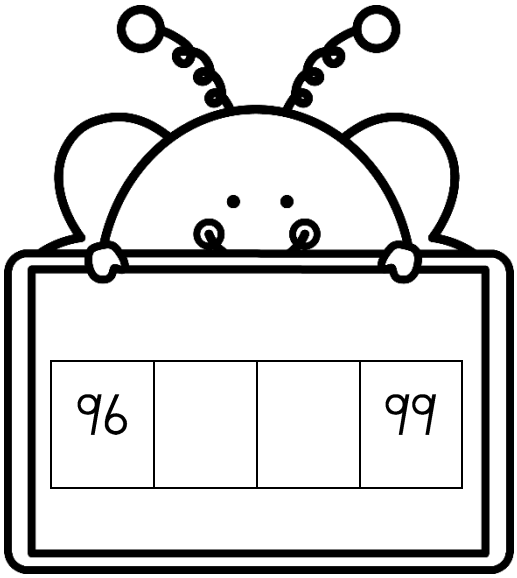

96			99

Place value

Place value is when you break up a number into tens and ones.

Example:

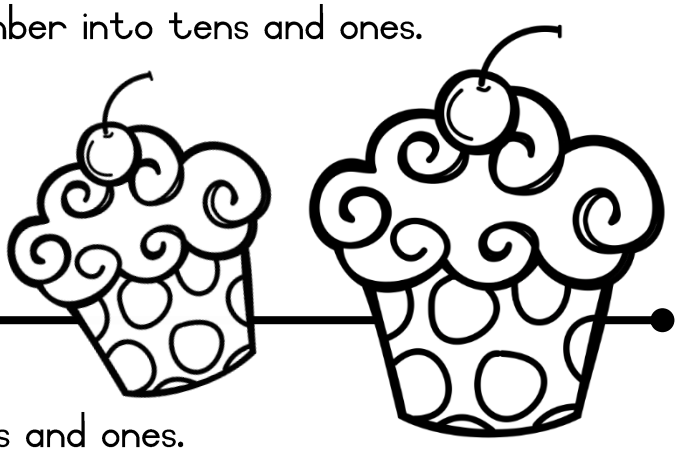

62 = 6 tens and 2 ones

Break the following numbers into tens and ones.

62	89	36	53
45	61	74	37
26	16	37	92

MONEY

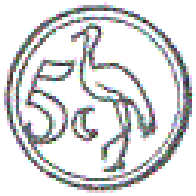

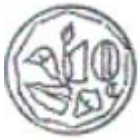

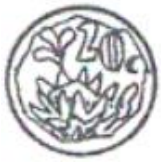

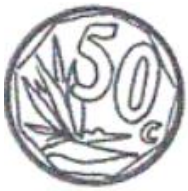

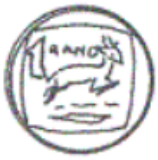

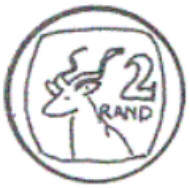

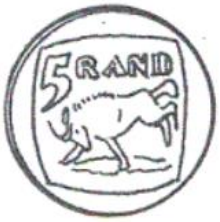

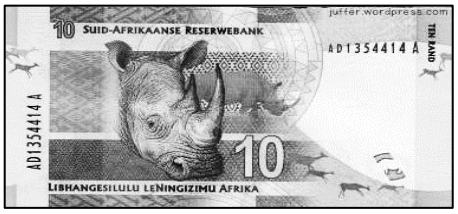

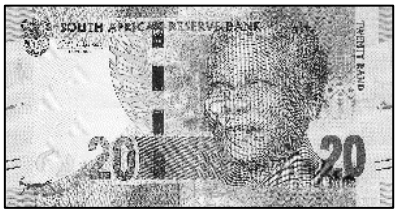

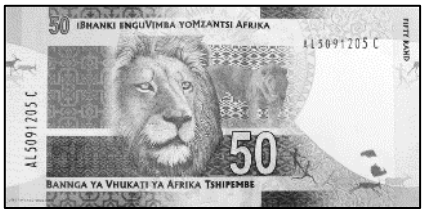

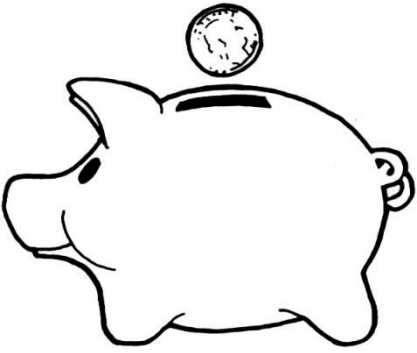

Write down the names of the coins and notes.

Money

Colour in the correct amount:

1.

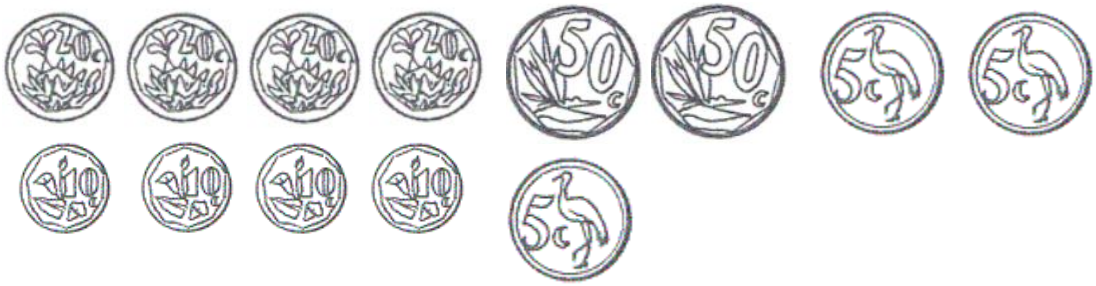

Colour in the coins that make 95c.

2.

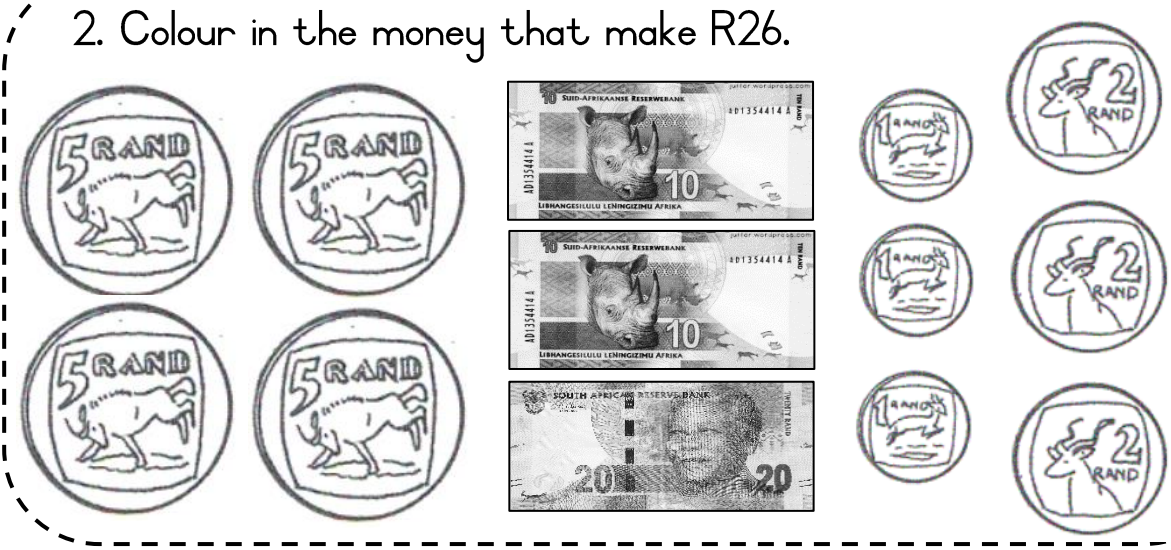

Colour in the money that make R26.

3. Colour in the money that make R99.

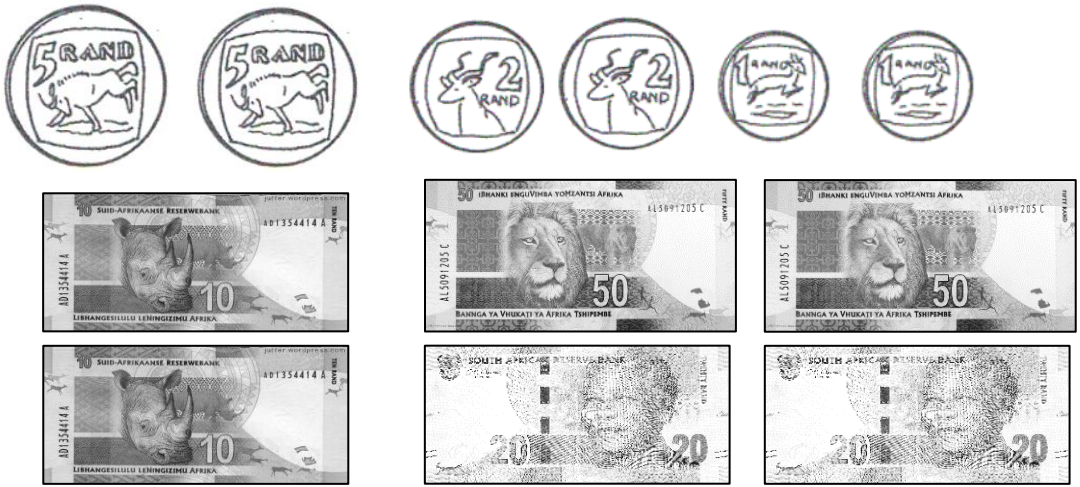

Count the money in each row and write the total amount in the block.

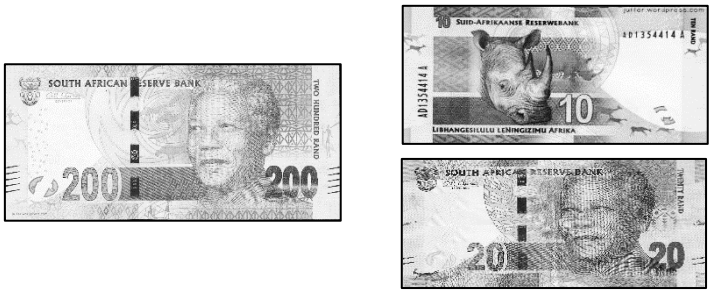

=

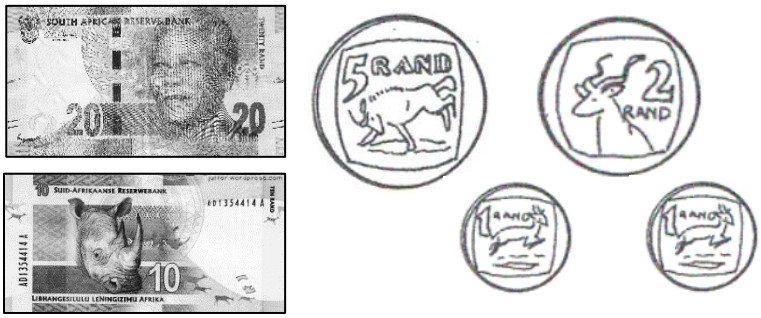

=

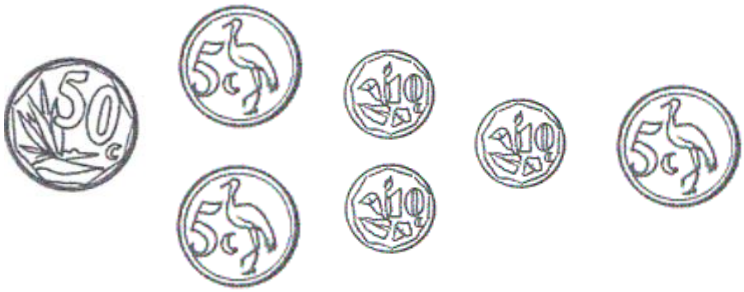

=

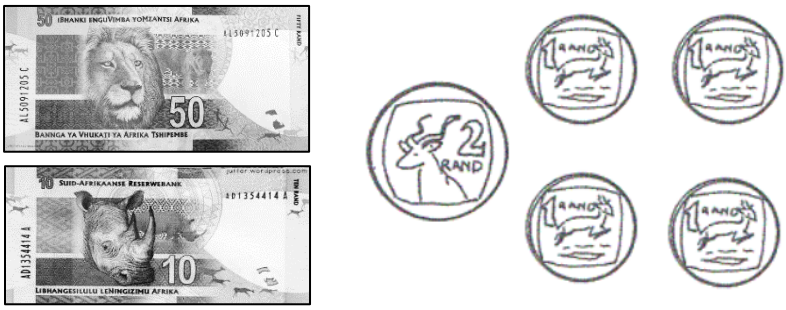

=

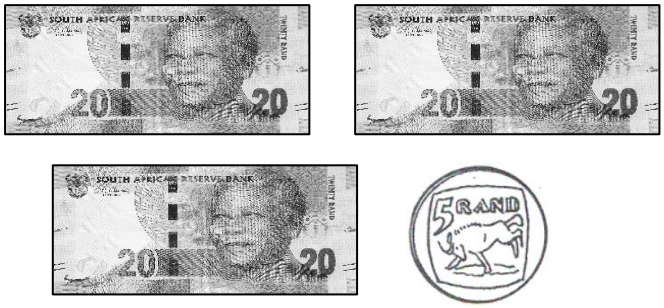

=

Money word problems

1. Anne sells hotdogs at R4 each. Make a table to help her find the amount for large orders.

Number of hotdogs	1	2	3	4	5	6	7	8	9	10
Cost in R	4	8								

2. Complete the table if Anne asks R5 a hotdog.

Number of hotdogs	1	2	3	4	5	6	7	8	9	10
Cost in R	5	10								

3. David babysits children for R5 and hour. Complete the table.

Number of hours	1	2	3	4	5	6	7	8	9	10
Cost in R	5	10								

4. David decides to double his tariff. Complete the table.

Number of hours	1	2	3	4	5	6	7	8	9	10
Cost in R	10	20								

SUPER addition

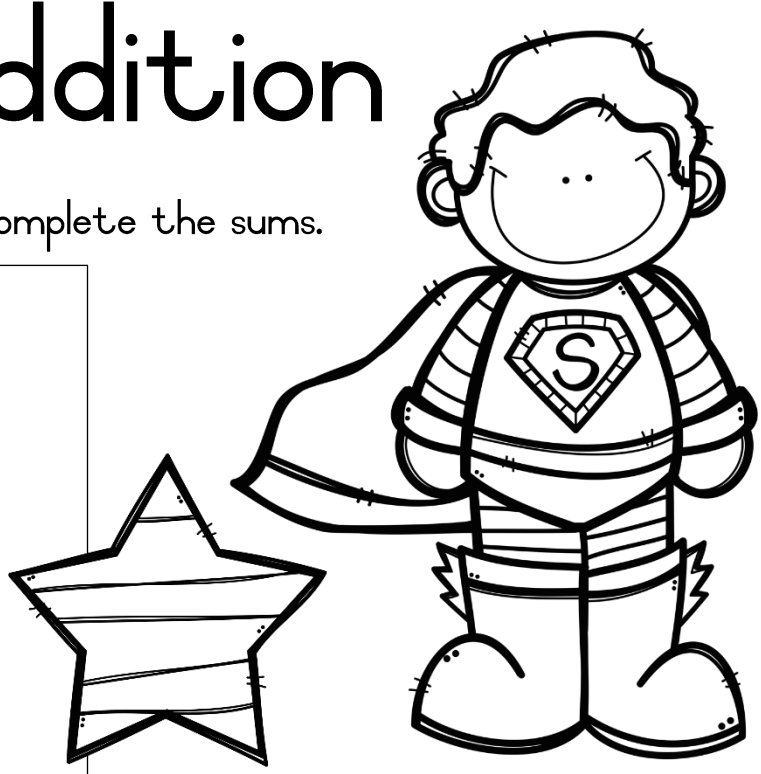

Help the SUPERHERO to complete the sums.

58 + 35

63 + 14

43 + 36

73 + 17

51 + 35

SUPER subtraction

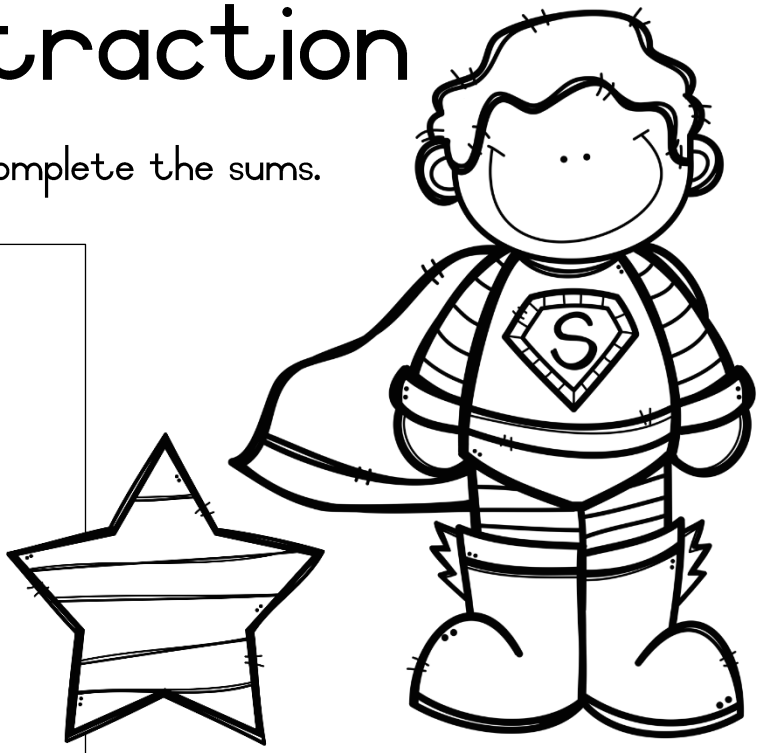

Help the SUPERHERO to complete the sums.

87 - 56

92 - 48

58 - 35

34 - 26

81 - 36

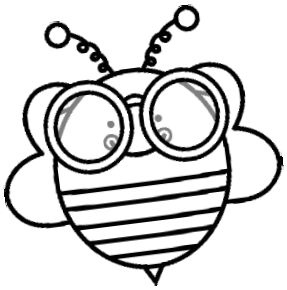

Addition

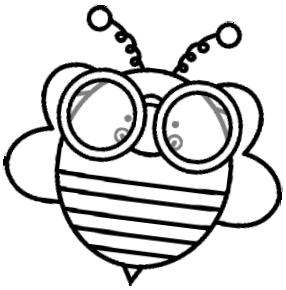

Add up the following sums:

60 + 4 = □

30 + 2 = □

60 + 6 = □

70 + 5 = □

40 + 4 = □

100 + 20 + 3 = □

100 + 40 + 9 = □

100 + 70 + 8 = □

100 + 60 + 1 = □

100 + 50 + 5 = □

Fill in the missing numbers.

60 + □ = 67

30 + □ = 34

50 + □ = 51

90 + □ = 98

40 + □ = 45

100 + □ + 3 = 133

100 + □ + 9 = 169

□ + 10 + 9 = □

□ + 20 + 6 = □

100 + 50 + □ = 155

PIZZA FRACTIONS

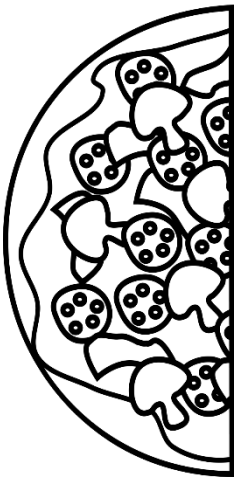

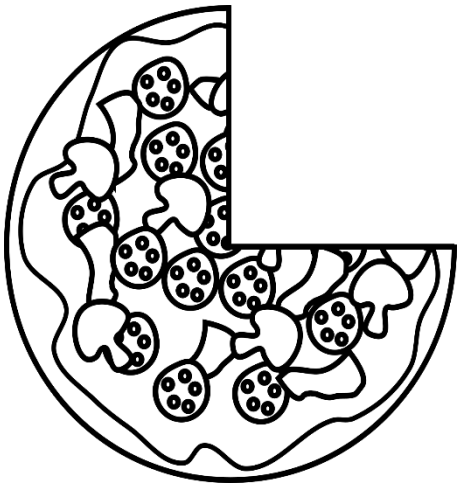

What fraction of the pizza is eaten? Write your answer in the block.

Complete the sentences

1. Two halves are the same as _____ whole.
2. Three thirds are the same as _____ whole.
3. Four quarters are the same as _____ whole.

Divide the pizza in the following ways:

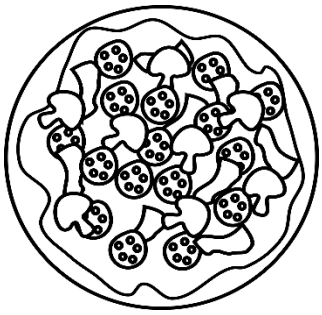

half

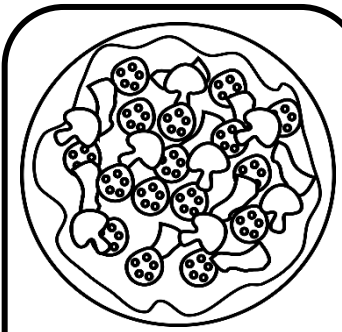

quarters

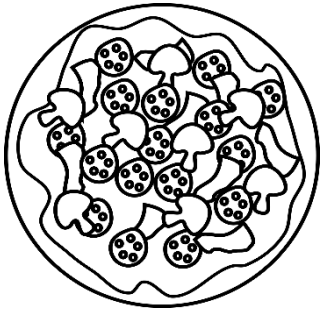

thirds

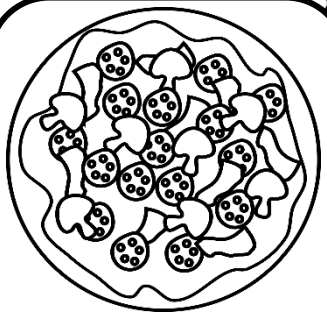

fifths

Geometric patterns

1. Repeat the following pattern once.

a. 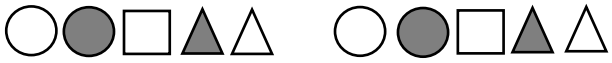 _____

b. 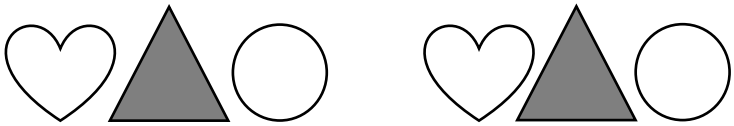 _____

2. Complete the patterns in the table.

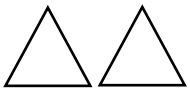	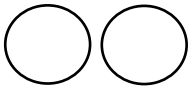	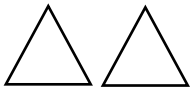			
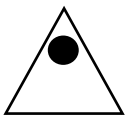	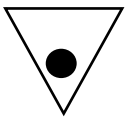	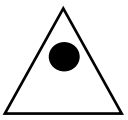			
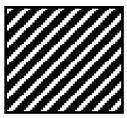	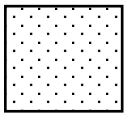	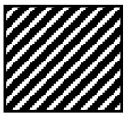			
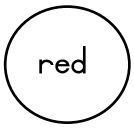	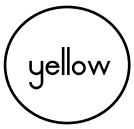	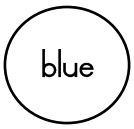			
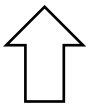	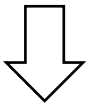	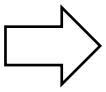			

Number patterns

1.

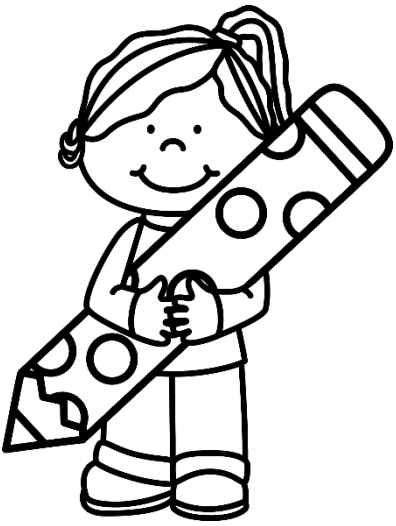

Complete the following number patterns.

a. 215, 220, ____, ____, ____, 240.

b. 190, 180, 170, ____, ____, ____, 130.

c. 50, 52, 54, ____, ____, 60, ____.

d. 2, 12, 22, ____, ____, ____, 62.

2. Describe the following number patterns.

a. 188, 177, 166, 155, 144.

Rule: _____

b. 55, 60, 65, 70, 75.

Rule: _____

3D shapes

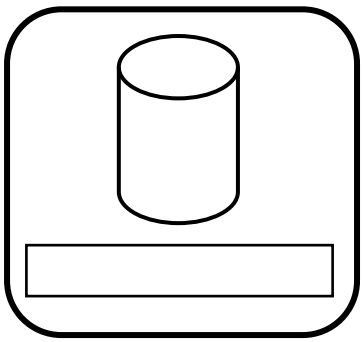

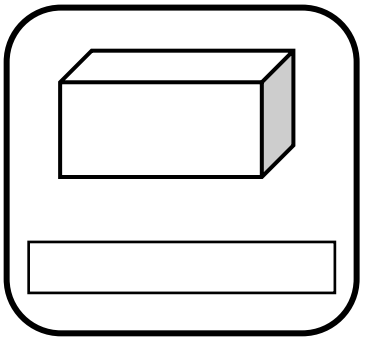

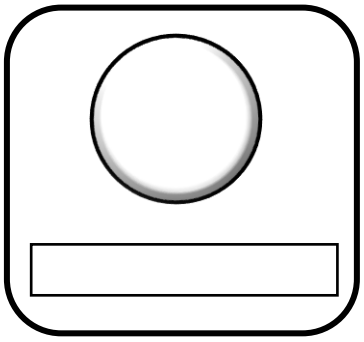

Name the following 3D shapes by writing sphere, prism or cylinder.

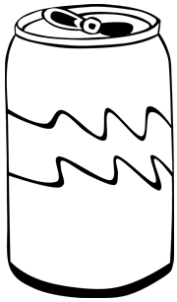

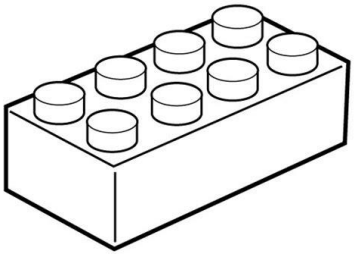

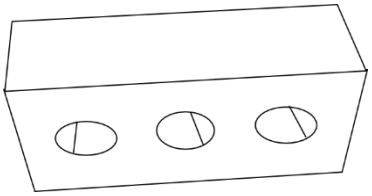

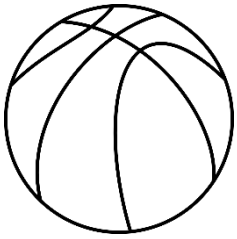

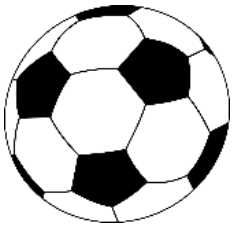

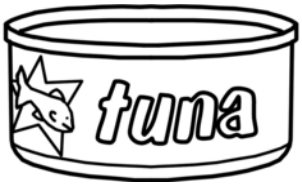

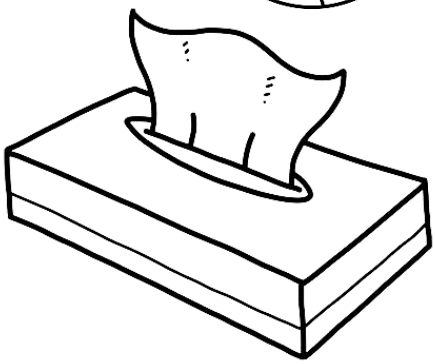

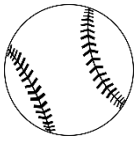

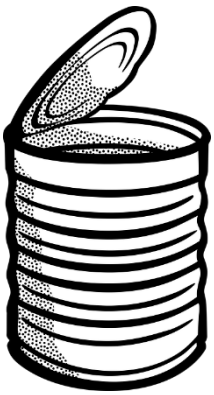

Colour the pictures in the following ways:

1. Colour in all of the spheres with YELLOW.
1. Colour in all of the prisms with BLUE.
2. Colour in all of the cylinders with GREEN.

3D SHAPES

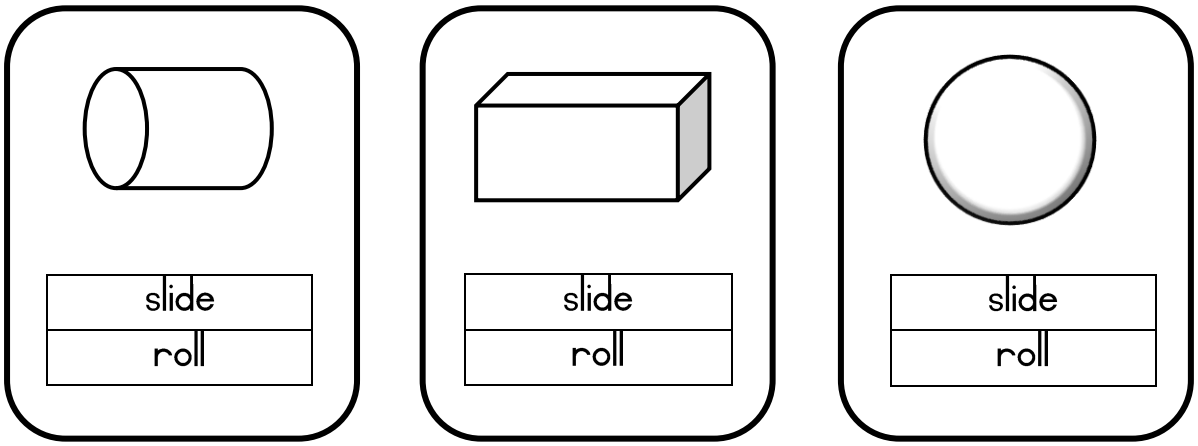

Will the following 3D shapes roll or glide? Colour in the correct

Colour in the pictures according to the following colours.

cylinder 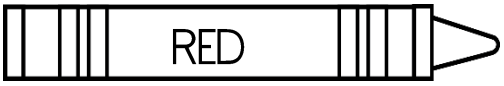

sphere 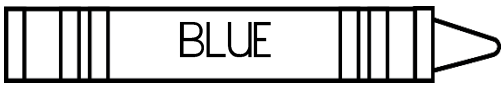

prism 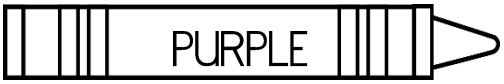

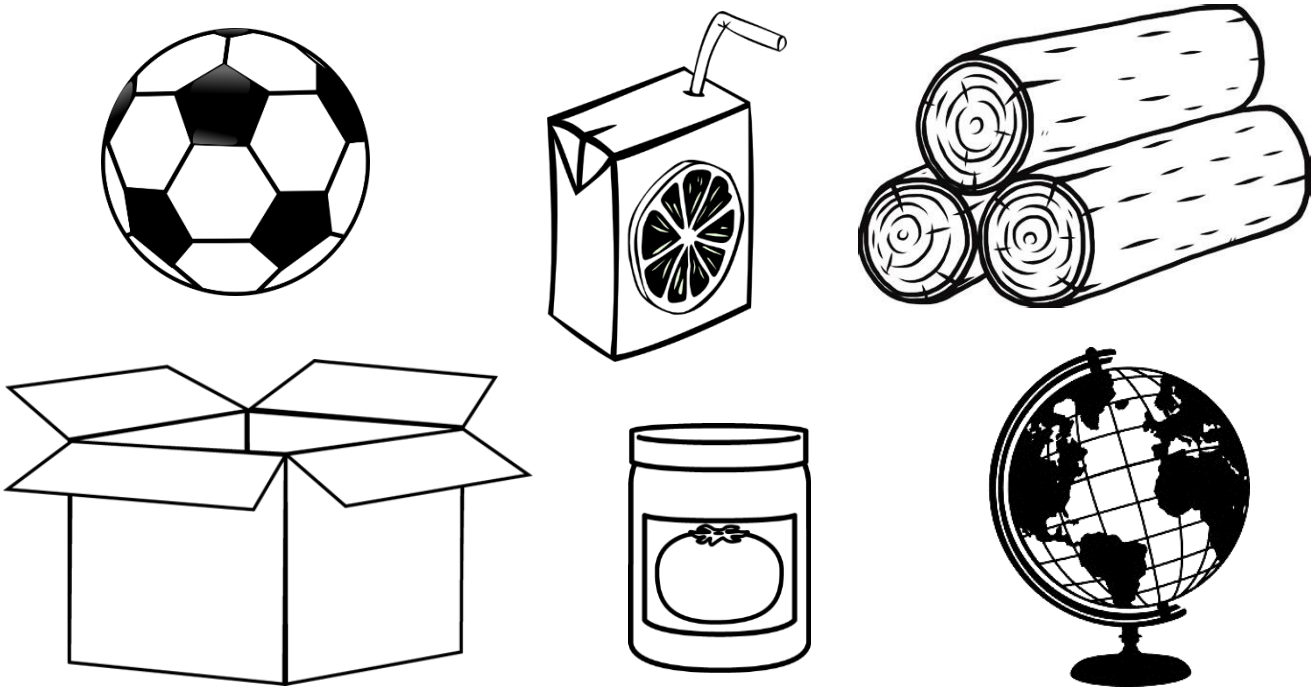

ICE CREAM - 2D SHAPES

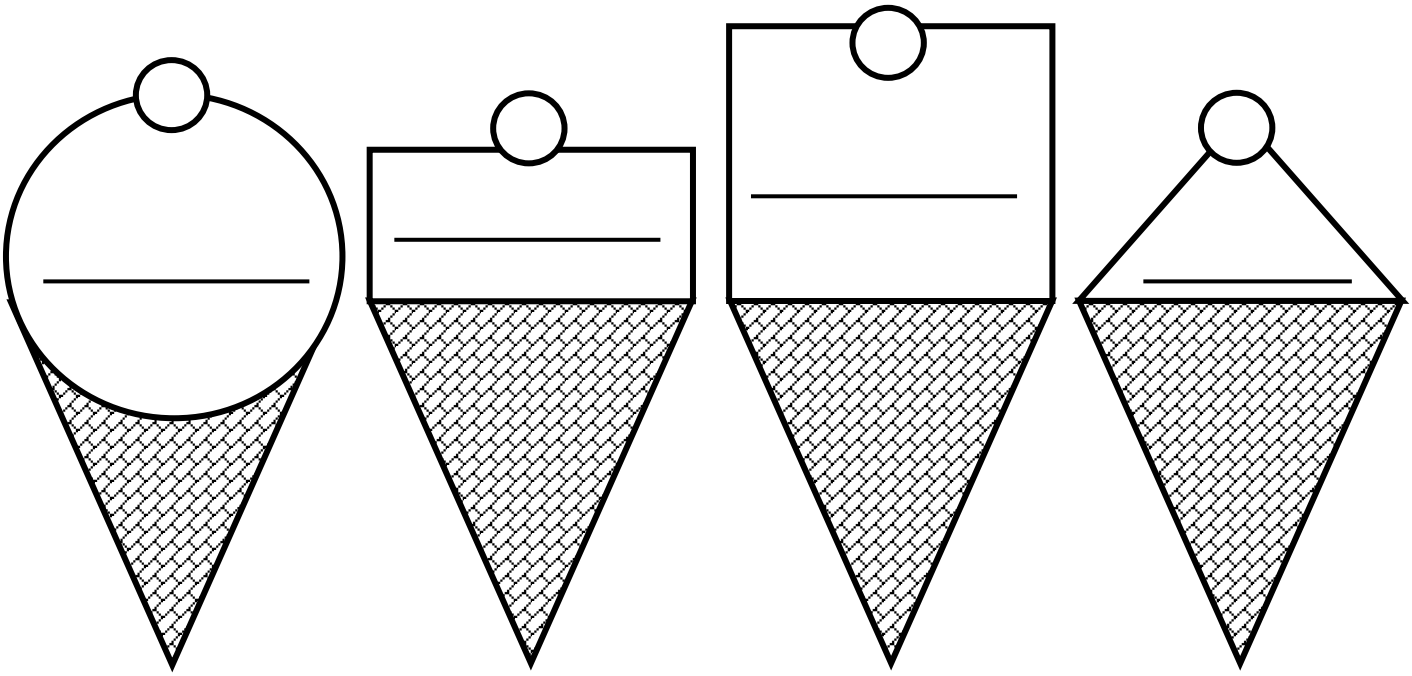

Write the name of each shape that is on the ice cream cones.

Do the following shapes have straight or curved sides? Colour in the correct answer.

.

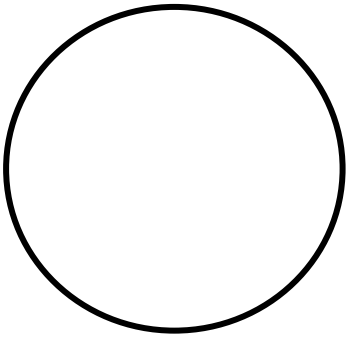

straight
curved

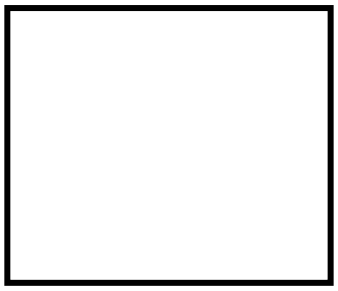

straight
curved

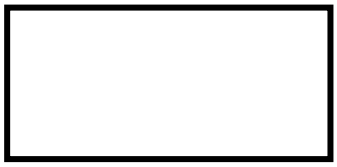

straight
curved

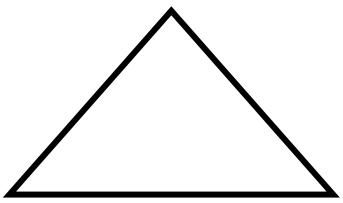

straight
curved

Symmetry

Divide the shapes by drawing a line in the middle

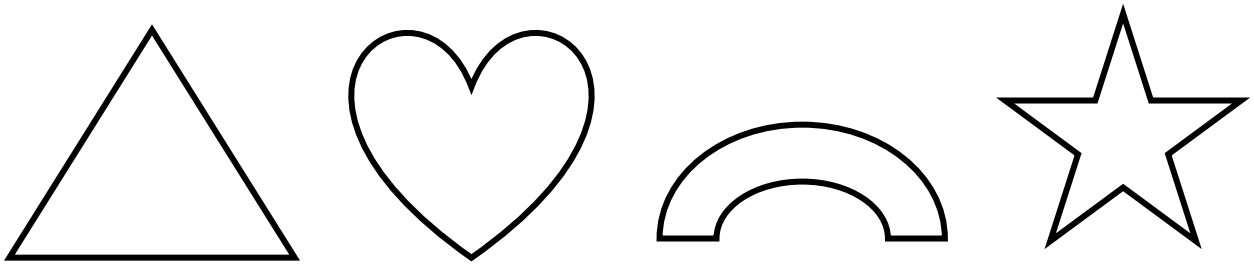

Divide the pictures in half by drawing a line in the middle.

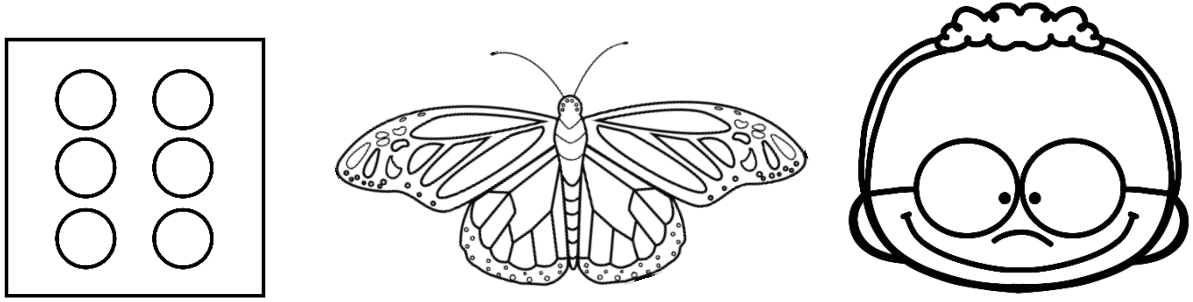

Draw the other half of the picture.

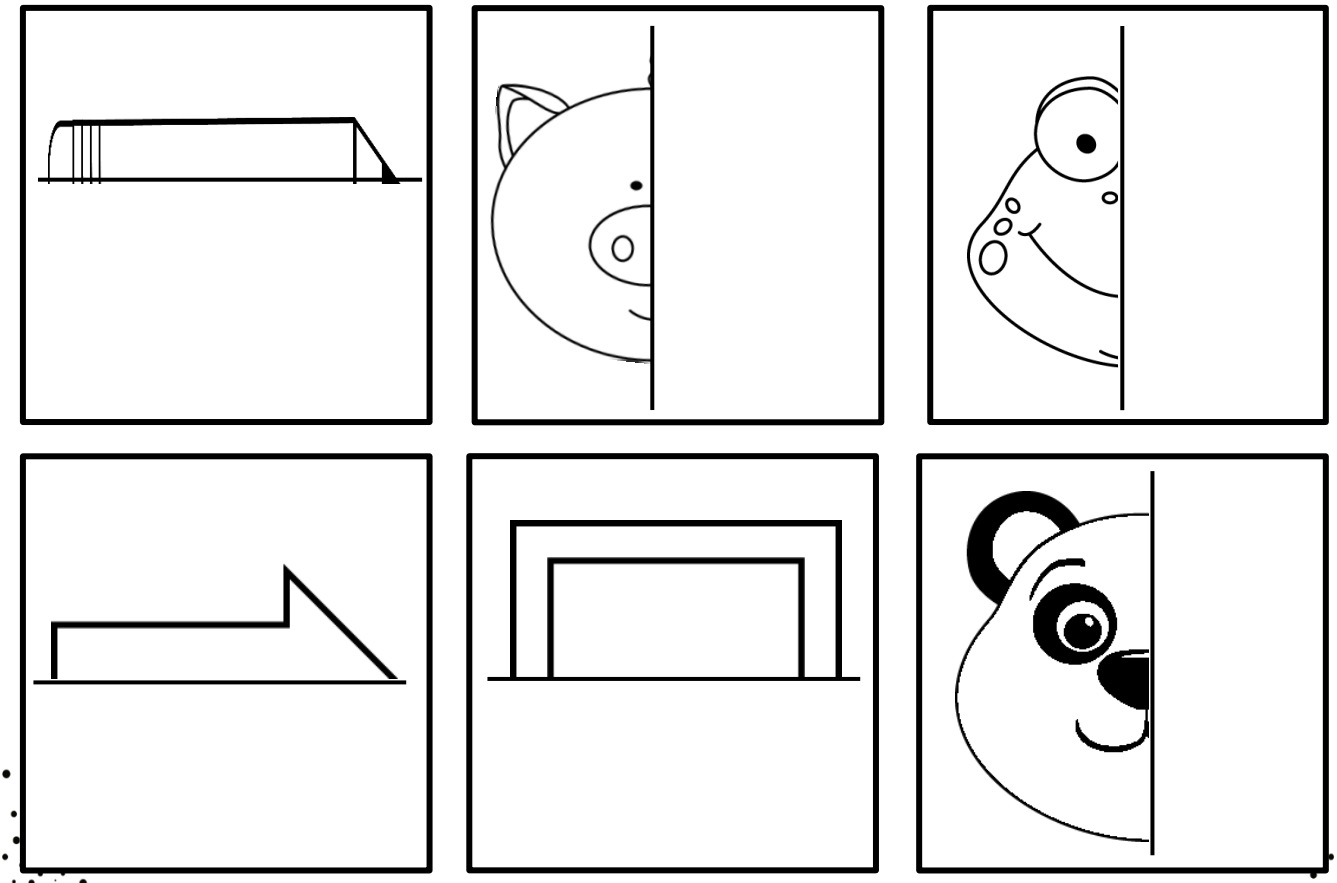

TIME

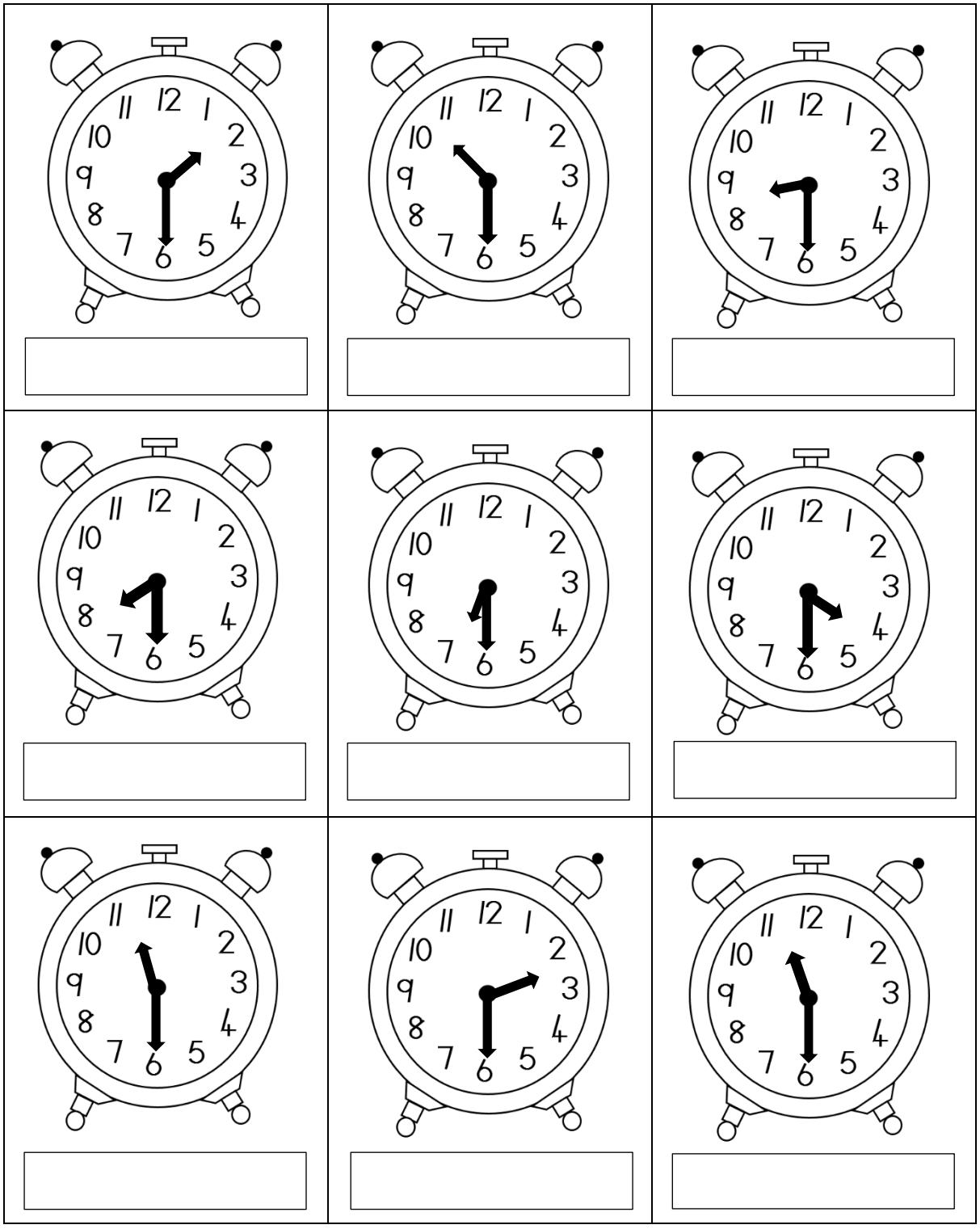

Write the time of each clock in the block

TIME

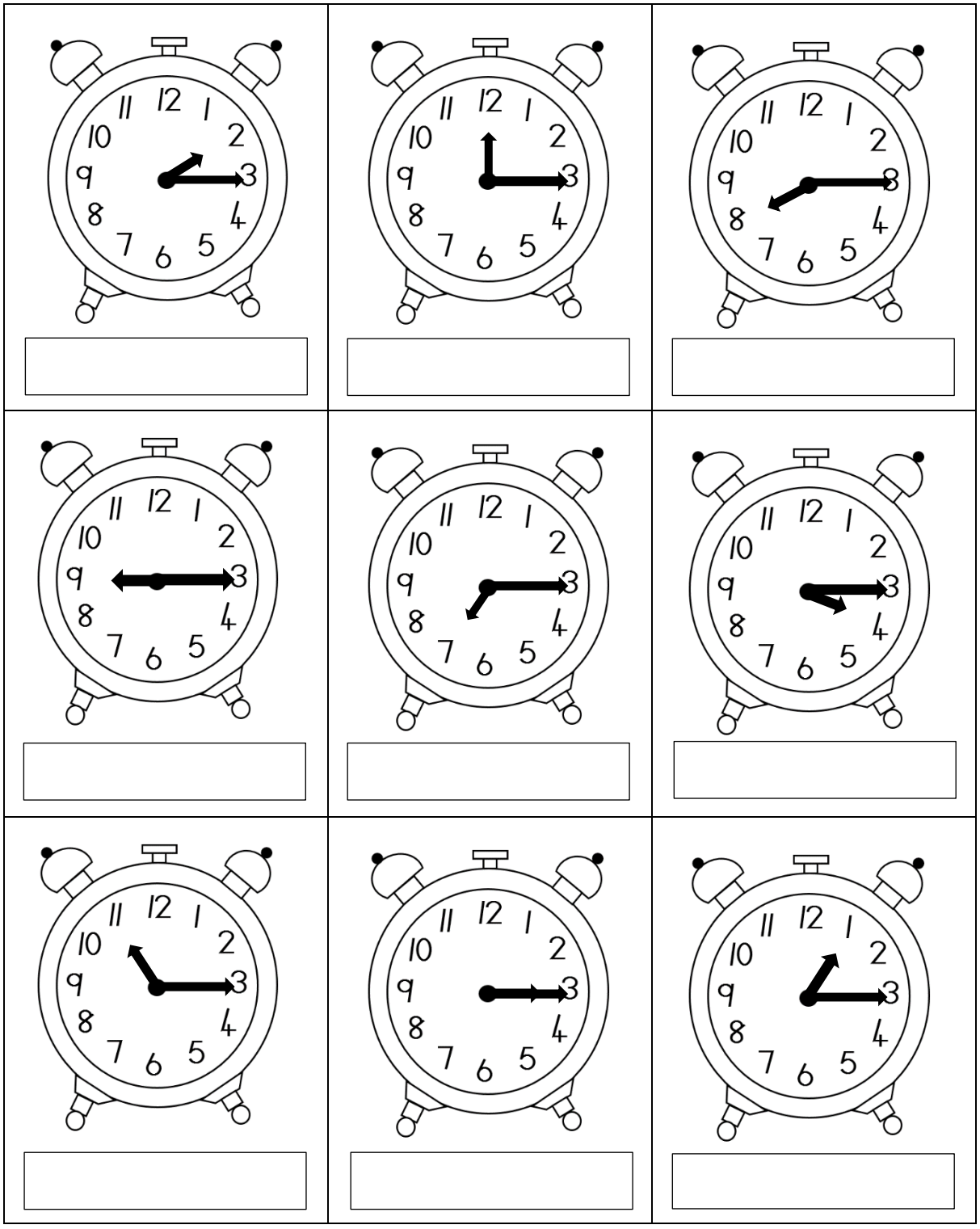

Write the time of each clock in the block

LENGHT

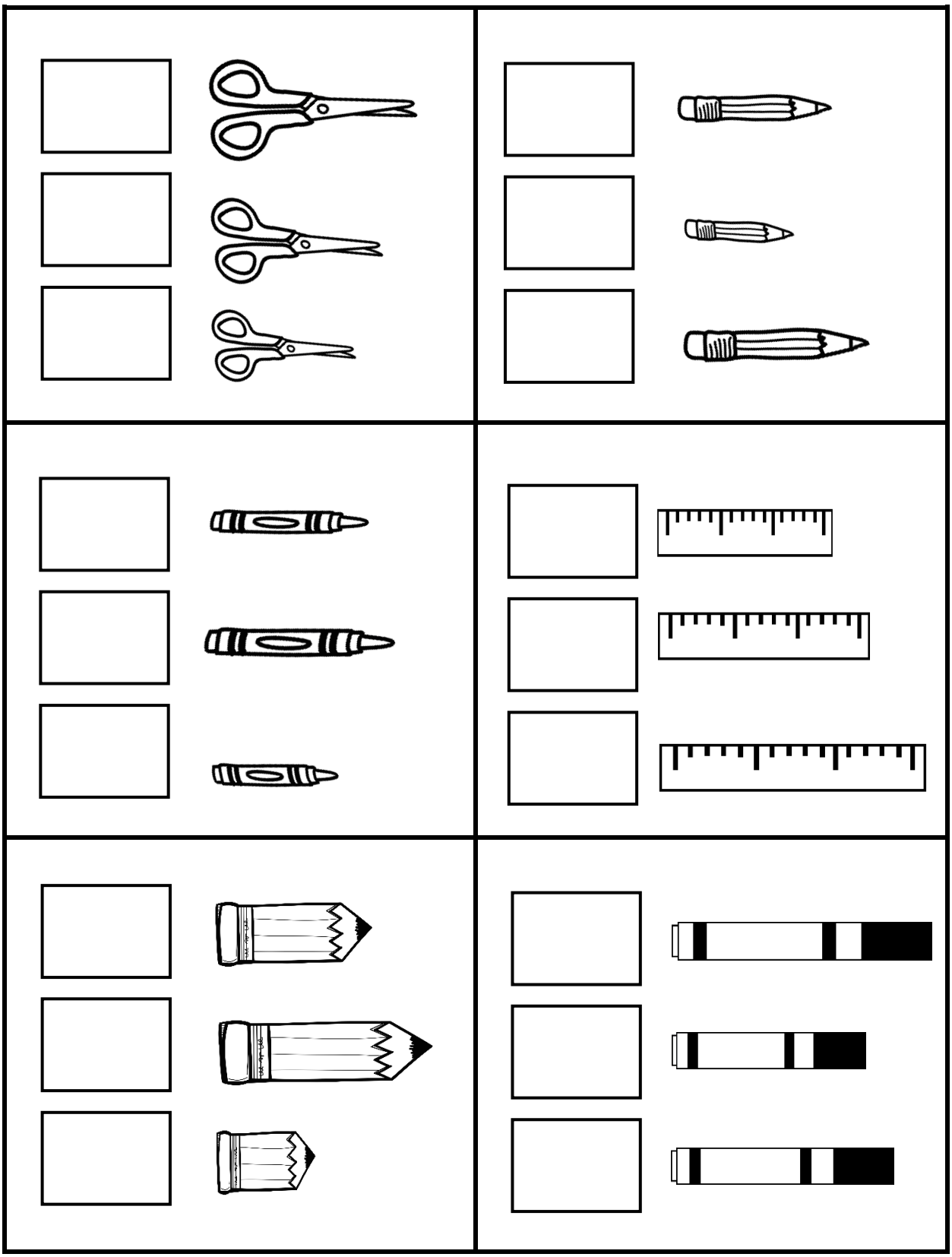

Arrange the following pictures from shortest to longest by writing 1, 2 or 3 in the blocks.

LENGTH

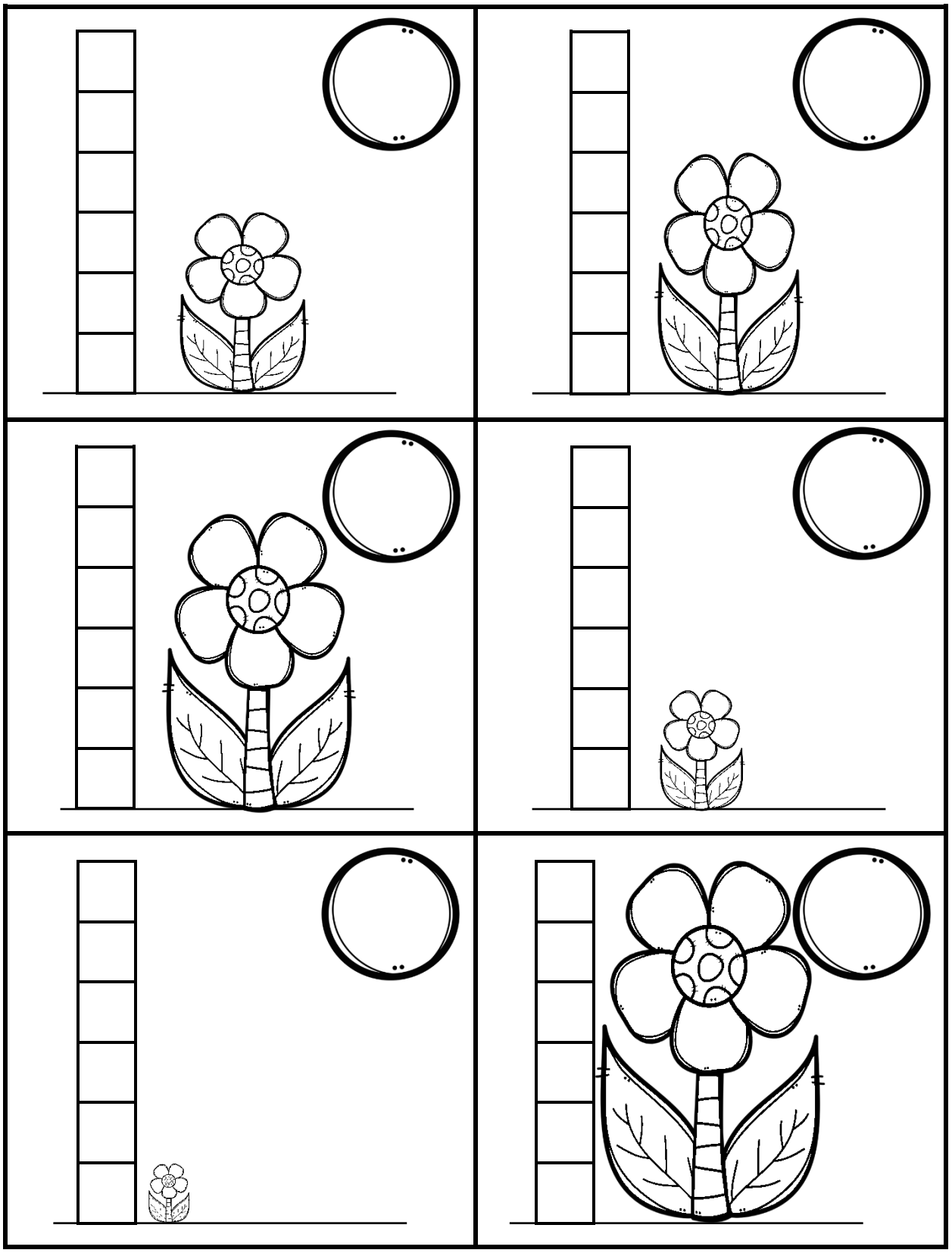

Every block is 1cm high. Colour in the blocks to show how high the flowers are. Then write the answer in the circle

Which one is the HEAVIEST?

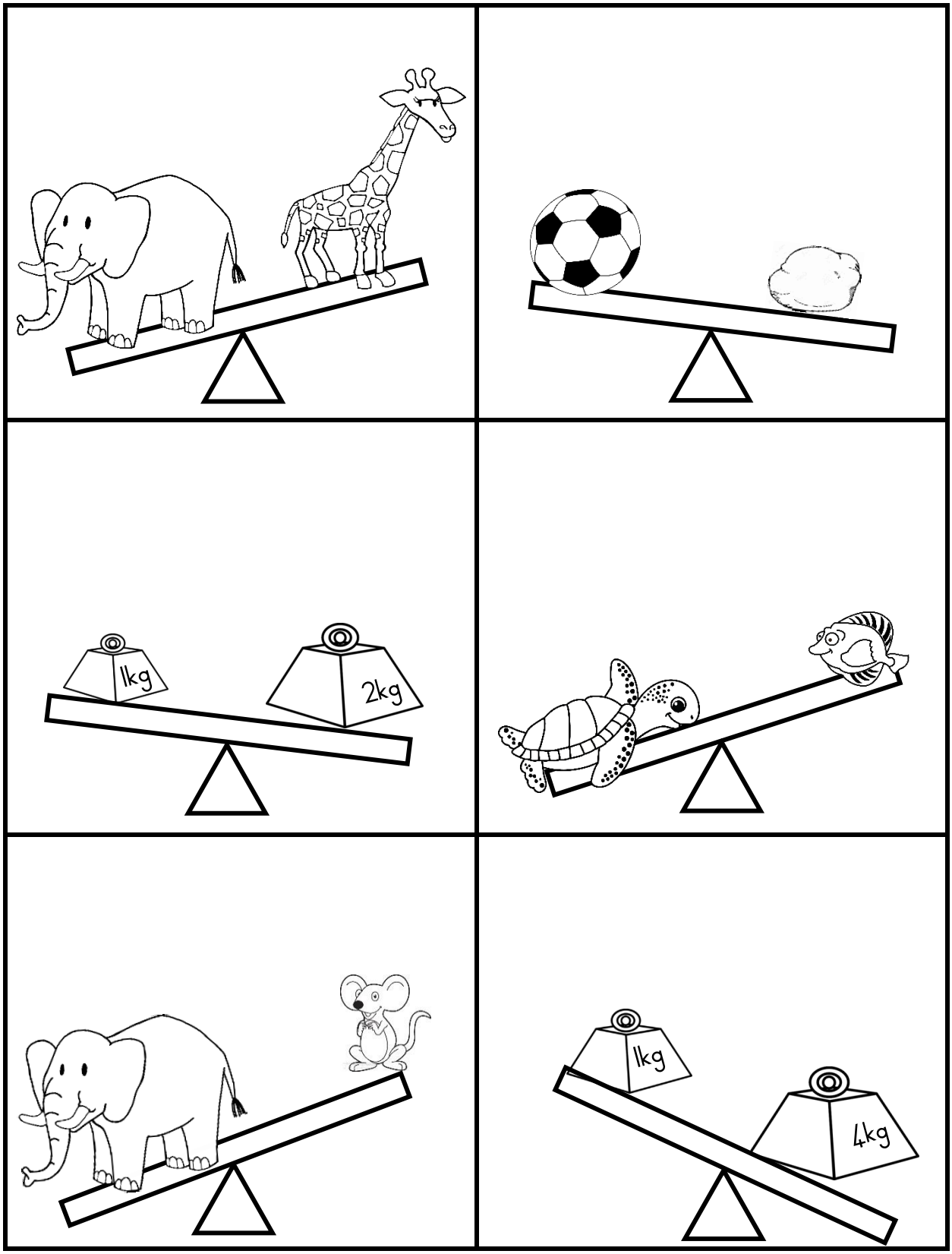

The animals and objects are on a scale. Colour in the animal of object that is heaviest.

MASS

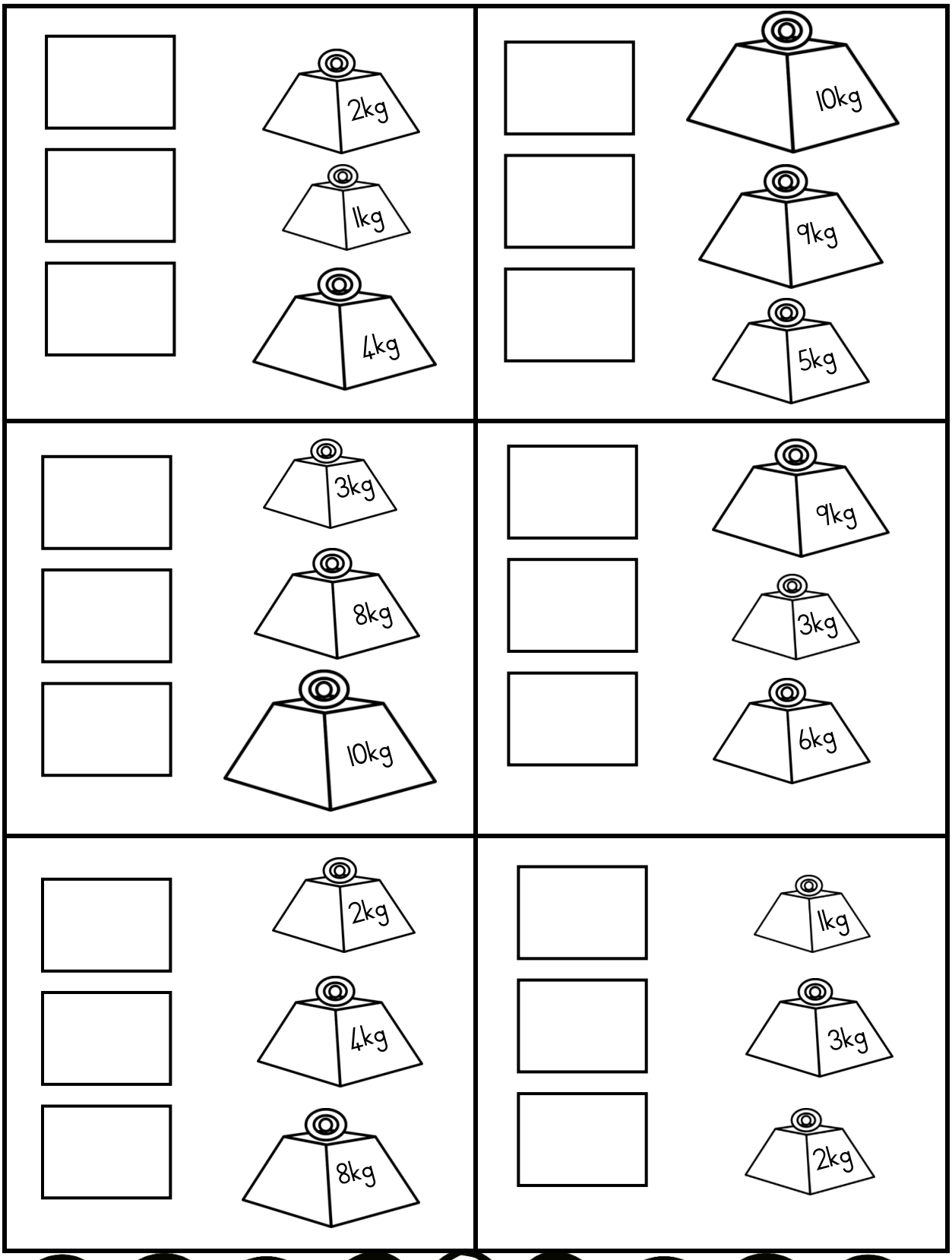

Arrange the weights from lightest to heaviest by writing 1 2 or 3.

PICTURE GRAPH

Answer the following questions about the picture graph.

Favorite sports of our class	
Rugby	
Cricket	
Tennis	
Hockey	

1. How many kids like each sport?

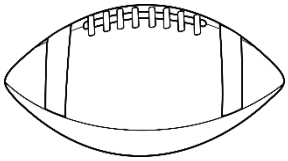

_____

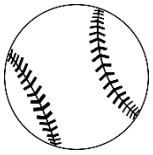

_____

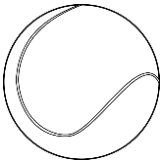

_____

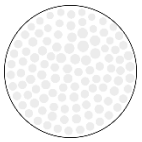

_____

2. Which sport is the most favorite? _____
3. Which sport is the least favorite? _____
4. How many kids like tennis more than hockey? _____

DATAHANDLING with sea animals

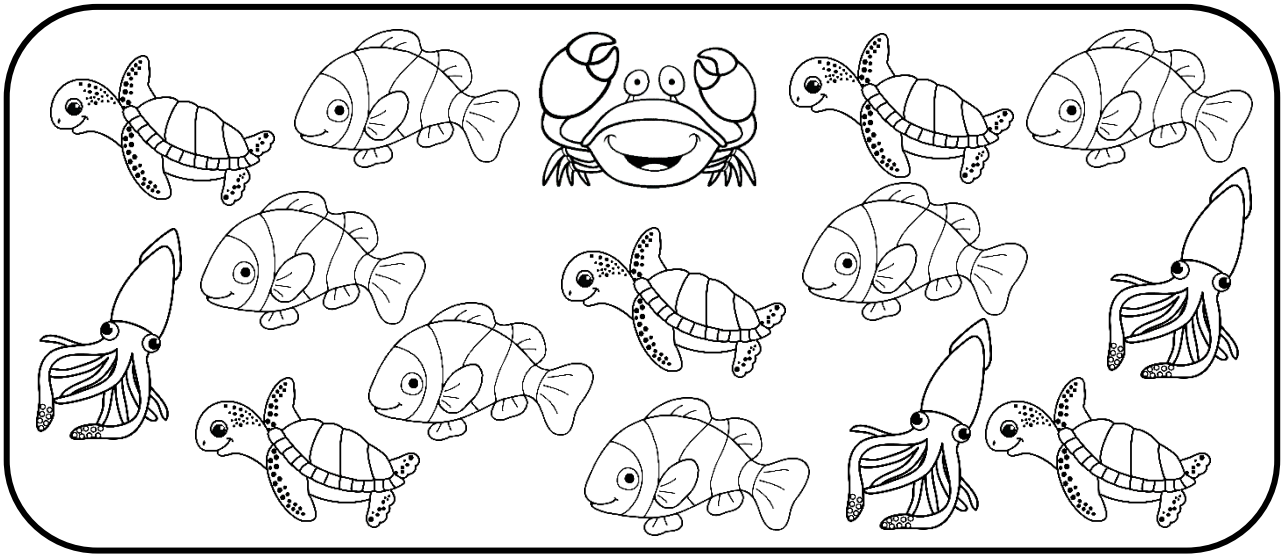

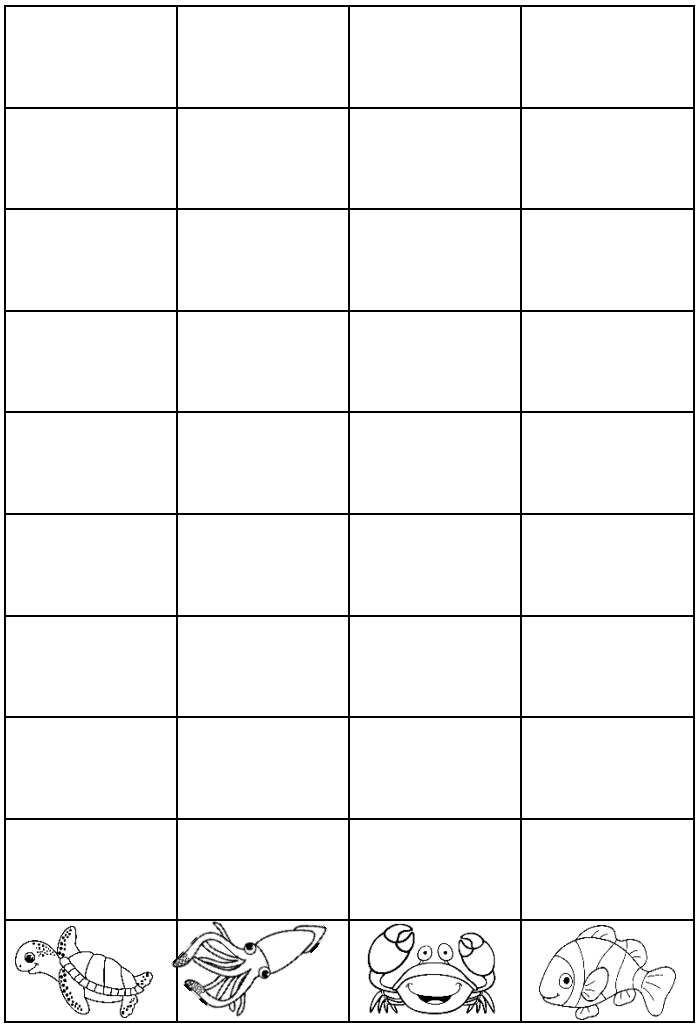

Count the number of sea animals then colour in the number of blocks on the graph. Then answer the following questions.

1.

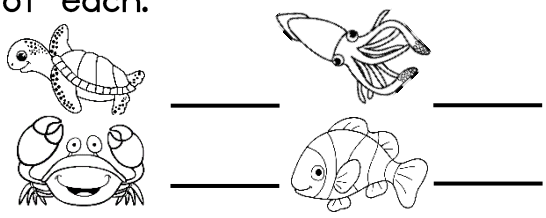

How many animals are there of each.

2.

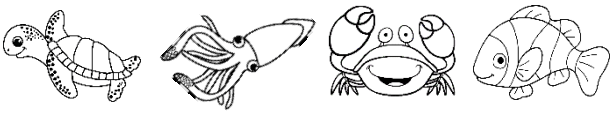

Which animal appears most? Colour in the right one.

3.

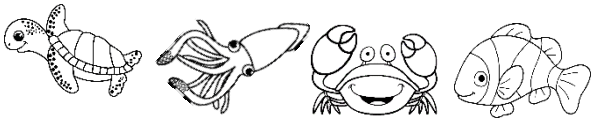

Which animal appears least? Colour in the right one.