PLEKWAARDE

Plekwaarde is die plek waar 'n getal staan. Die syfer staan op die plek van ene, tiene, honderde of duisende. Byvoorbeeld die 3 in 9832 se plekwaarde is tiene of T.

1. Voltooi die tabel. Die eerste een is klaar vir jou gedoen.

Getal	Duisende	Honderde	Tiene	Ene
4563	4	5	6	3
1965				
487				
99				
7432				

2. Skryf die plekwaarde van die geonderstreepte syfer neer.
   a. 532<u>4</u> - _____
   b. 5<u>3</u>24 - _____
   c. <u>5</u>324 - _____
   d. 53<u>2</u>4 - _____

3. Onderstreep al die honderde met GROEN en die tiene met BLOU in elke getal.

5391 78 974
453 3910

EWE en ONEWE getalle

EWE

Met 'n ewe getal kan 'n mens in 2's tel. Hulle eindig met 'n 0, 2, 4, 6 en 8.

ONEWE

Onewe getalle kan nie deur 2 gedeel word nie. Hulle eindig met 1, 3, 5, 7 en 9.

1. Skryf al die ewe getalle tussen 20 en 40 neer.

_____

2. Skryf al die onewe getalle tussen 30 en 50 neer.

_____

3. Skryf al die ewe getalle tussen 100 en 120 neer.

_____

Kleur die getalle op die volgende maniere in:

EWE rooi

ONEWE blou

47 101 228

22 13 90 3786

Vloeidiagramme

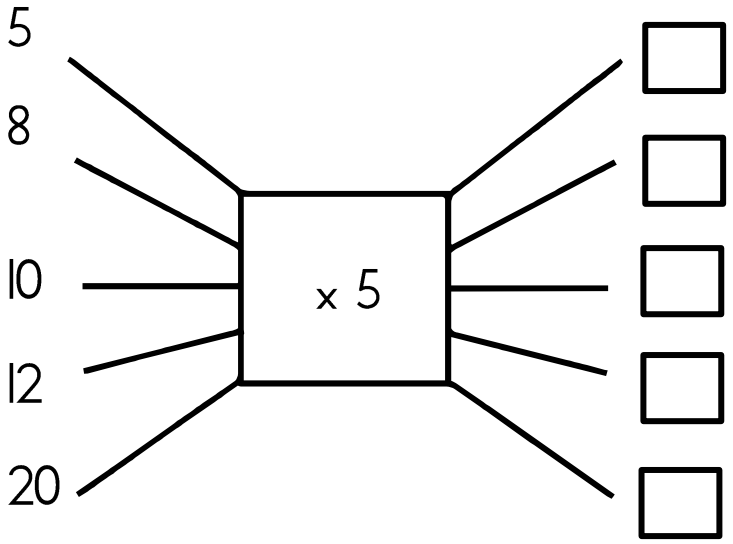

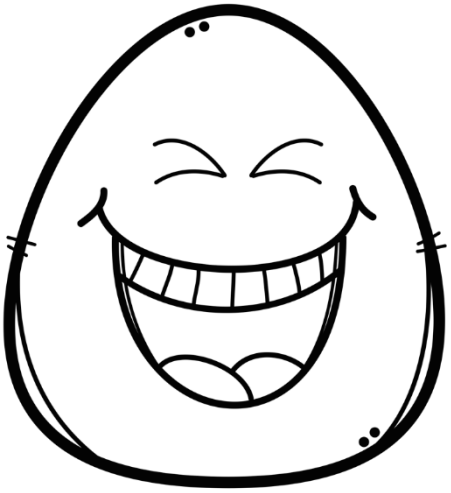

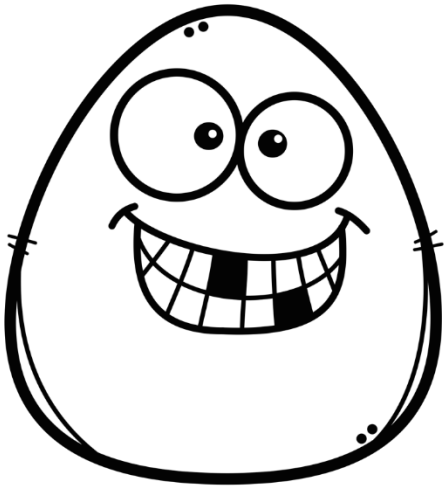

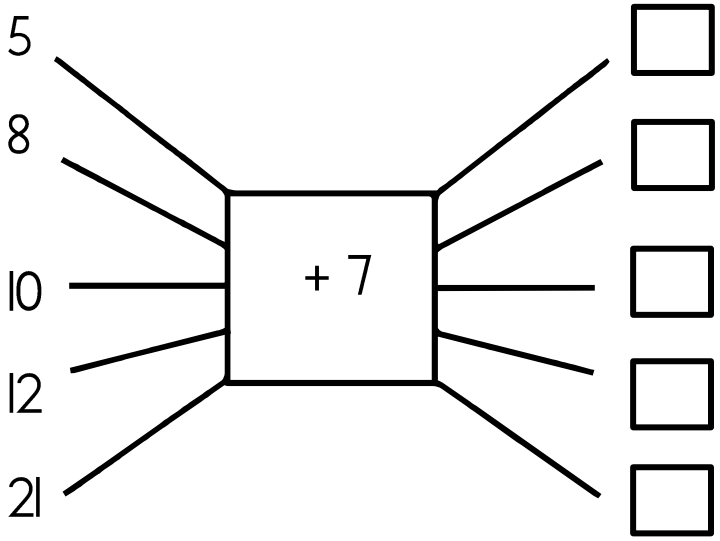

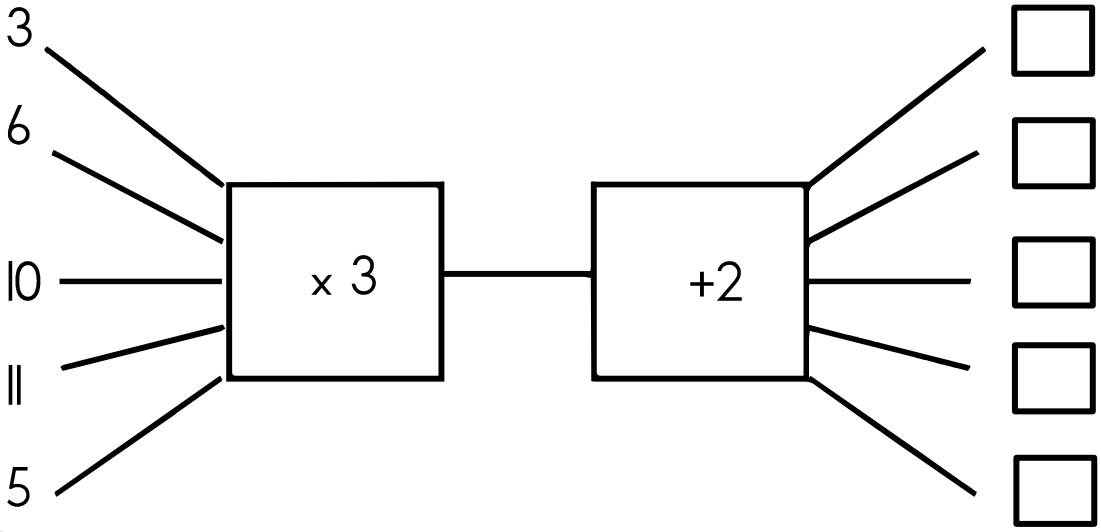

Vloeidiagramme

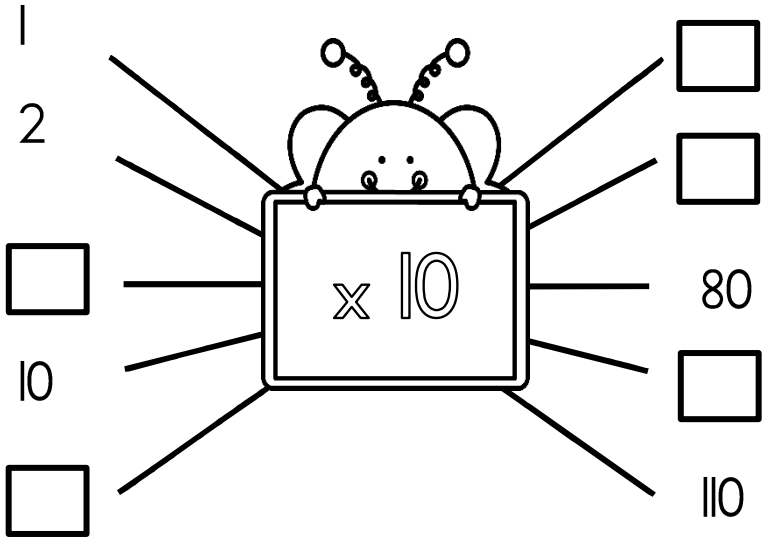

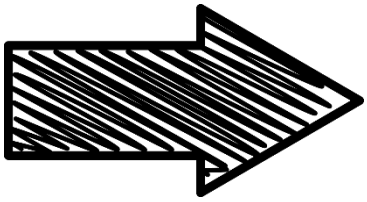

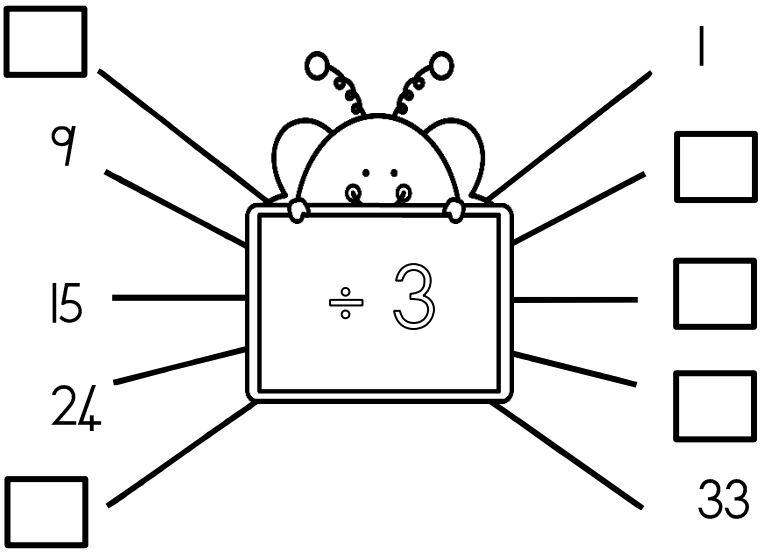

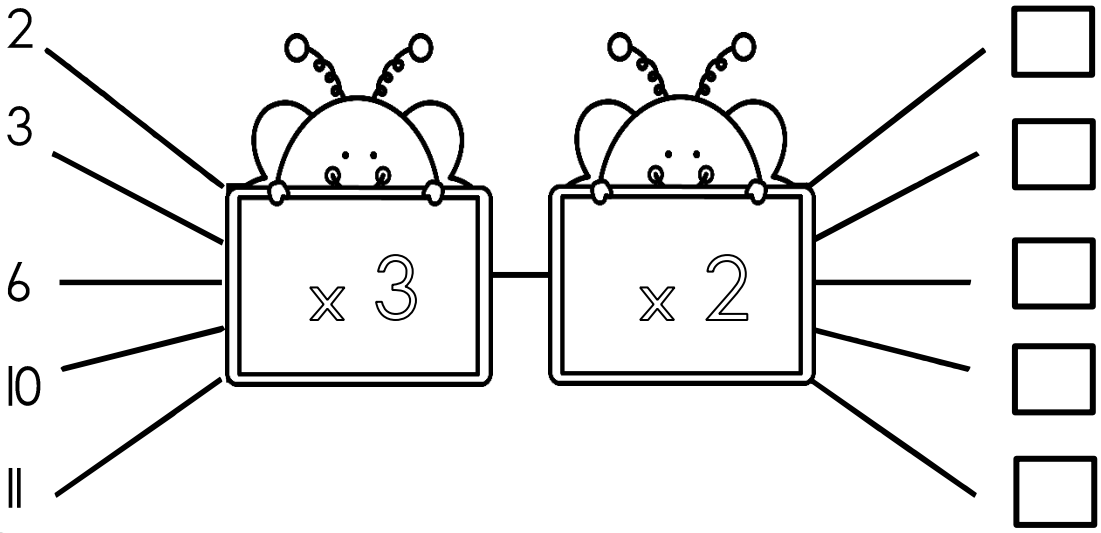

! TEL !

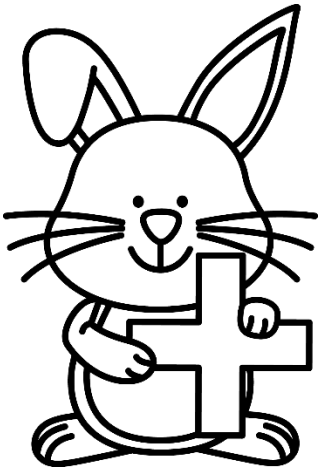

Voltooi die diagramme deur aan of terug te tel.

350 → ☐ (+25) → ☐ (+25) → ☐ (+25) → ☐ (+25) → ☐ (+25) → ☐ (+25) → ☐ (+25) → ☐

1000 → ☐ (-10) → ☐ (-10) → ☐ (-10) → ☐ (-10) → ☐ (-10) → ☐ (-10) → ☐

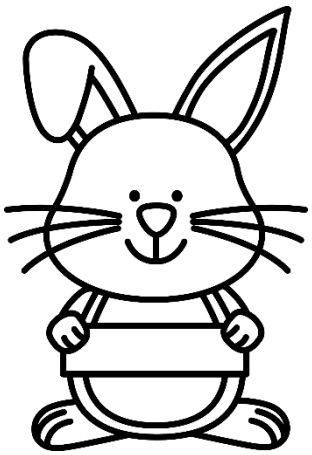

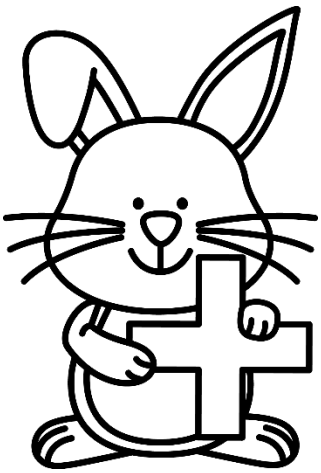

228 → ☐ (+2) → ☐ (+2) → ☐ (+2) → ☐ (+2) → ☐ (+2) → ☐ (+2) → ☐

2D VORMS

Kleur die vorms op die volgende maniere in:

Vierhoeke 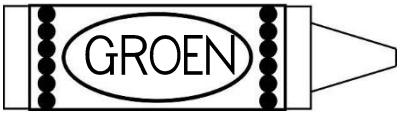

Vyfhoeke 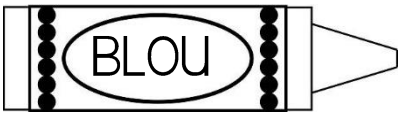

Seshoeke 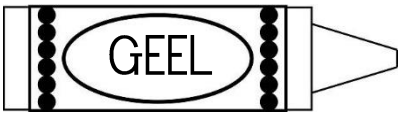

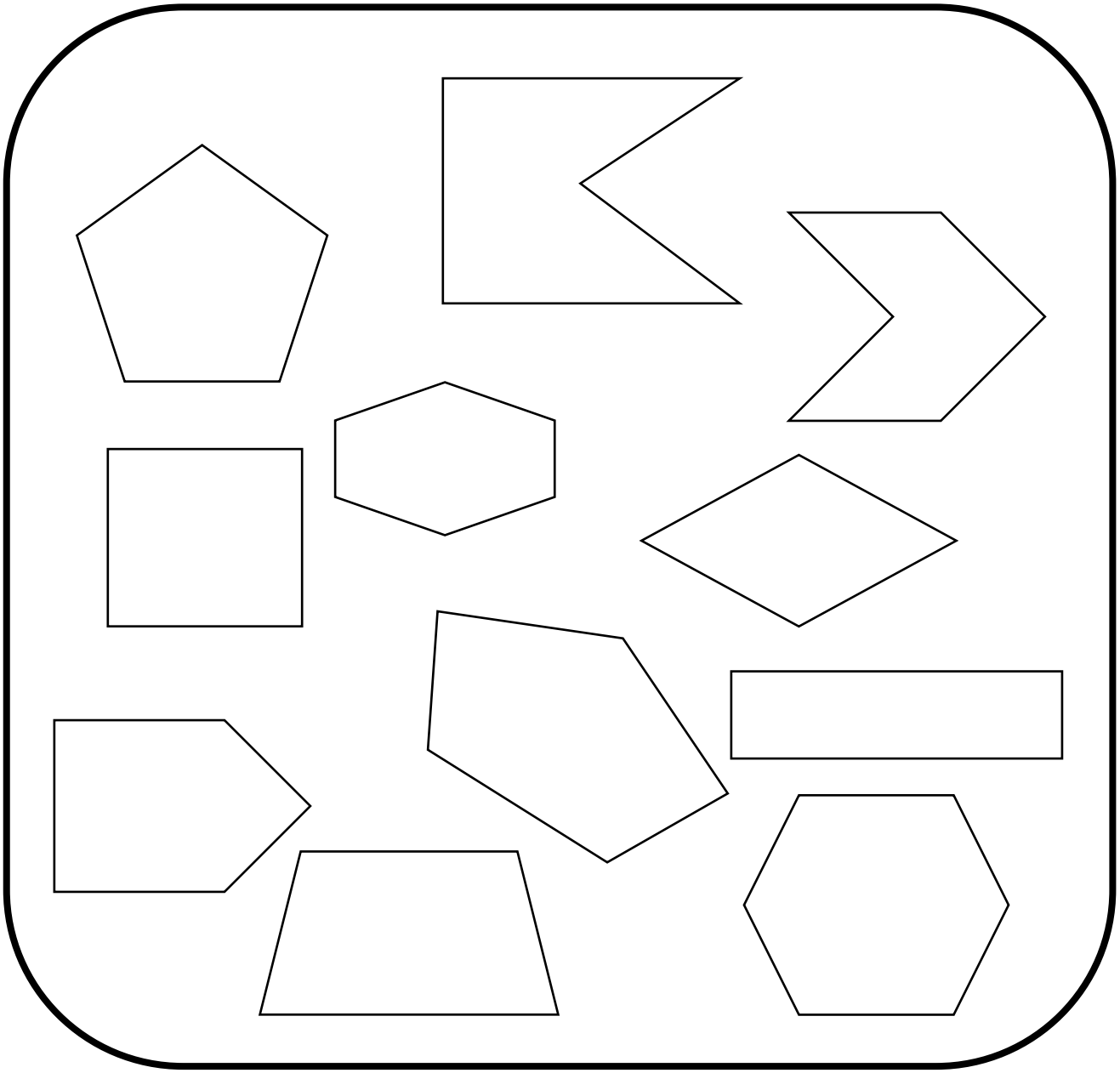

2D VORMS

Kleur die vorms op die volgende maniere in:

Reguit sye 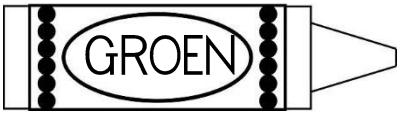

Geboë sye 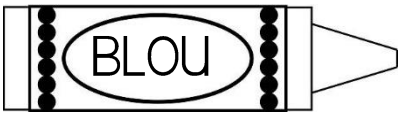

Reguit en geboë sye 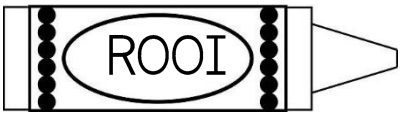

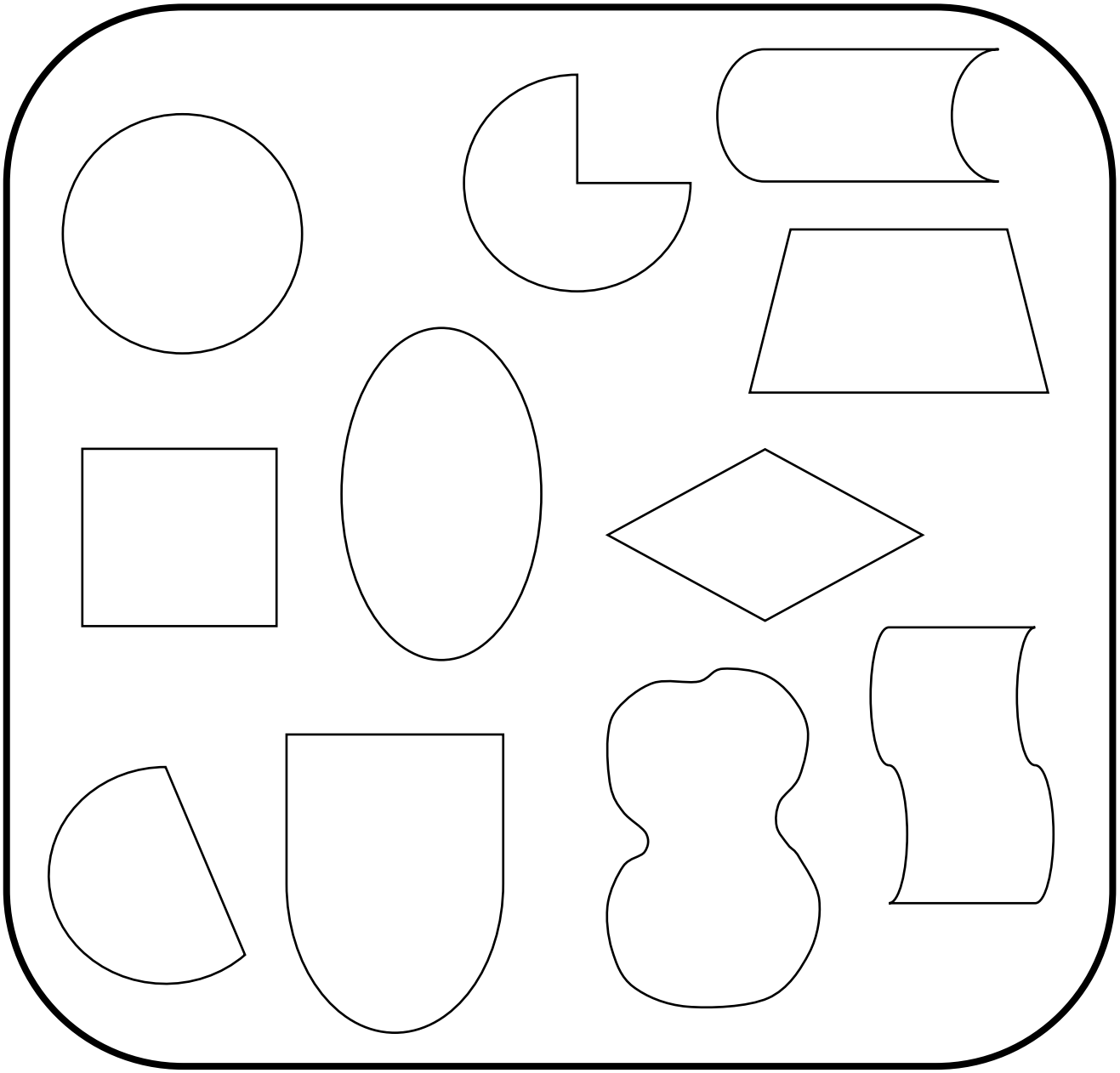

Eienskappe van
2D VORMS

Vorm	Naam	Aantal hoeke	Aantal sye
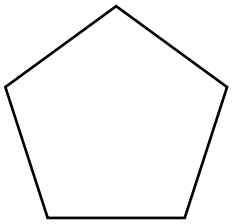			
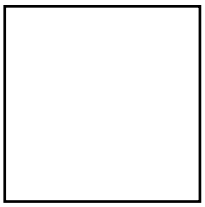			
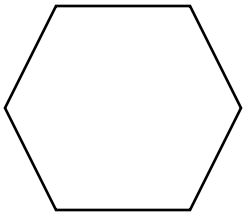			
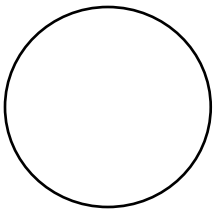			
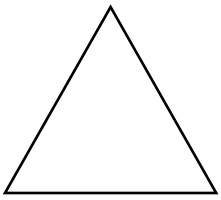			

>, < en =

Benoem die volgende tekens:

1. < _____
2. > _____
3. = _____

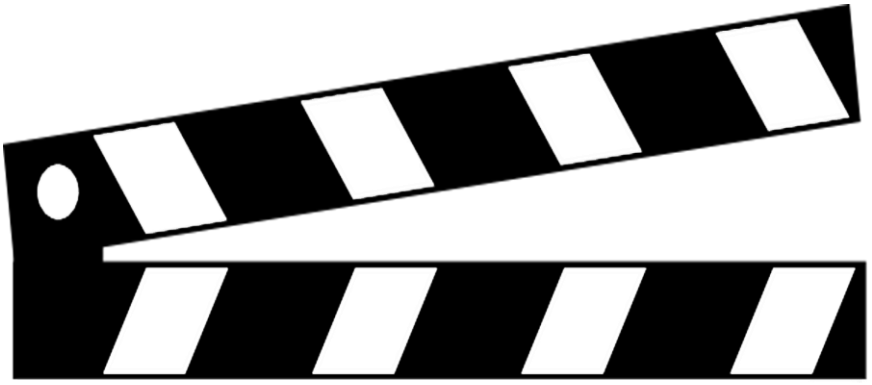

Vul in >, < of =

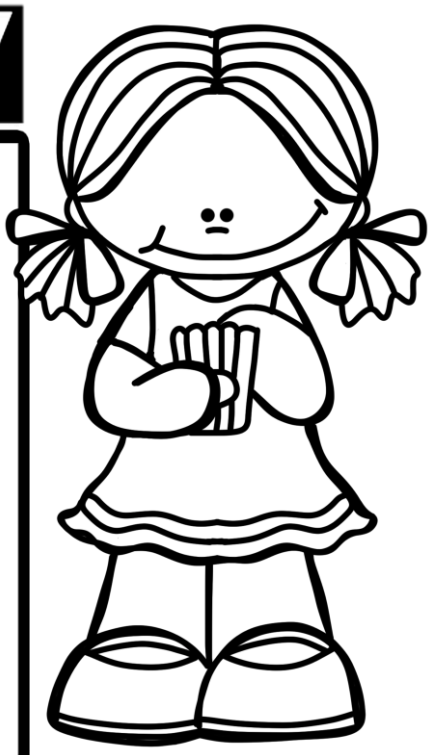

1. 89 ___ 98
2. 316 ___ 316
3. 109 ___ 190
4. 6 x 4 ___ 20 + 4
5. 1532 ___ 1523
6. 100 - 60 ___ 40
7. 5431 ___ 5413
8. 100 + 90 + 9 ___ 199
9. 5 x 3 ___ 5 + 5 + 5

Tellingstabel

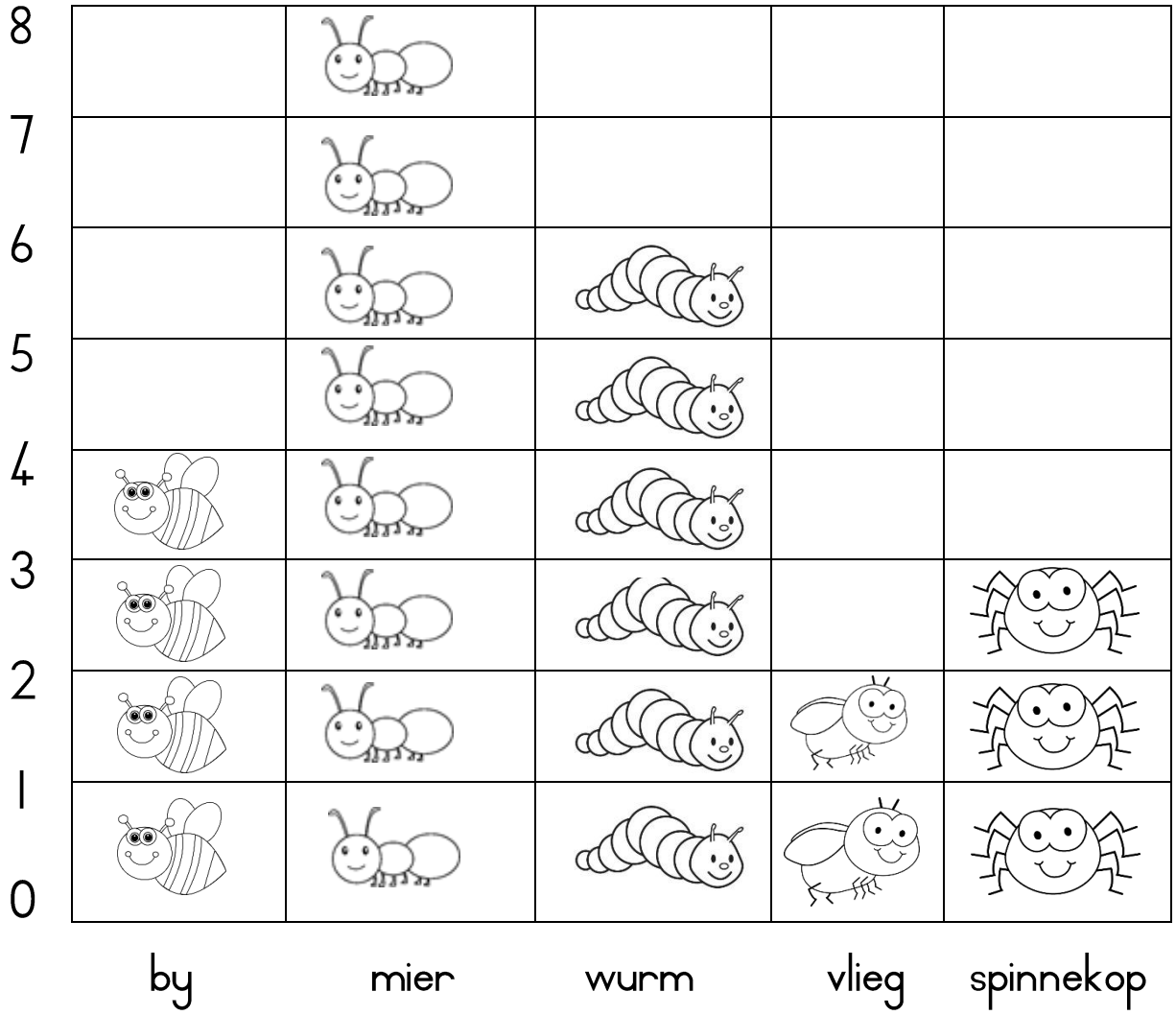

Susan het insekte gevang vir haar wetenskap projek. Help haar om 'n tellingstabel te maak oor die piktogram hieronder.

Tellingstabel

Staaf grafiek

Ben gaan 18 van sy maats nooi na sy partyt jie. Hy wil weet van watter koeldrank elkeen hou om te drink. Kyk na sy maats se antwoorde in die tabel.

Tipe koeldrank	Hoeveelheid
1. Coke	6
2. Cream soda	8
3. Fanta grape	1
4. Sparberry	3

Opdrag: Teken 'n staaf grafiek in die blok oor die inligting hierbo.