PLEKWAARDE

Die PLEKWAARDE van 'n syfer in 'n getal is die WAARDE van die PLEK waar die syfer in die getal staan, bv Ene, Tiene, Honderde of Duisende.

Die PLEKWAARDE van die syfers in die getal 9 832 is:

Duisend	Honderd	Tien	Een
9	8	3	2

1. Voltooi die tabel. Die eerste een is klaar vir jou gedoen.

Getal	Duisende	Honderde	Tiene	Ene
4563	4	5	6	3
1965				
487				
99				
7432				

2. Skryf die plekwaarde van die geonderstreepte syfer neer.
   a. 532<u>4</u> - _____
   b. 5<u>3</u>24 - _____
   c. <u>5</u>324 - _____
   d. 53<u>2</u>4 - _____

3. a. Onderstreep die syfer in die volgende getalle met 'n plekwaarde van Honderd met GROEN.
   b. Onderstreep die syfer in die volgende getalle met 'n plekwaarde van Tien met BLOU.

5391 453 78 3910 974

EWE en ONEWE getalle

EWE

Ewe getalle is getalle wat deur 2 gedeel kan word sonder 'n res. Ewe getalle eindig altyd op 'n 0; 2; 4; 6 en 8.

ONEWE

Onewe getalle het 'n res indien dit deur 2 gedeel word. Onewe getalle eindig op 1; 3; 5; 7 en 9

1. Skryf al die ewe getalle tussen 20 en 40 neer.

_____

2. Skryf al die onewe getalle tussen 30 en 50 neer.

_____

3. Skryf al die ewe getalle tussen 100 en 120 neer.

_____

Kleur die ewe getalle rooi in en die onewe getalle blou.

EWE rooi

ONEWE blou

47 101 228

22 13 90 3786

Vloeidiagramme

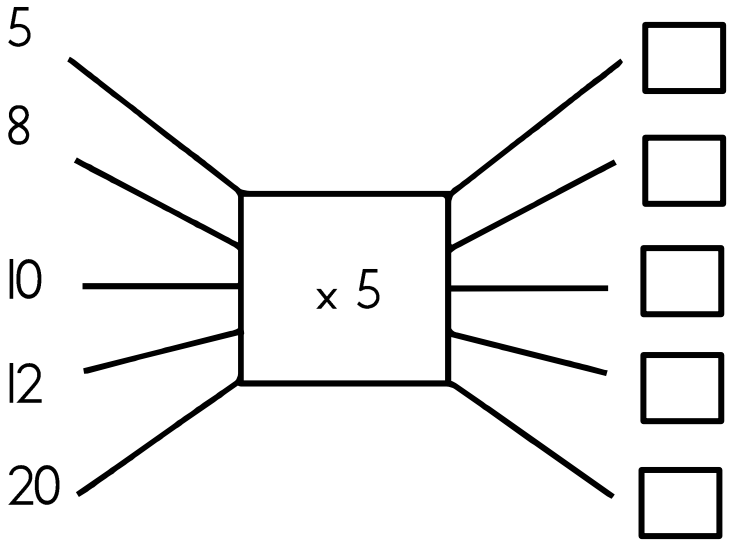

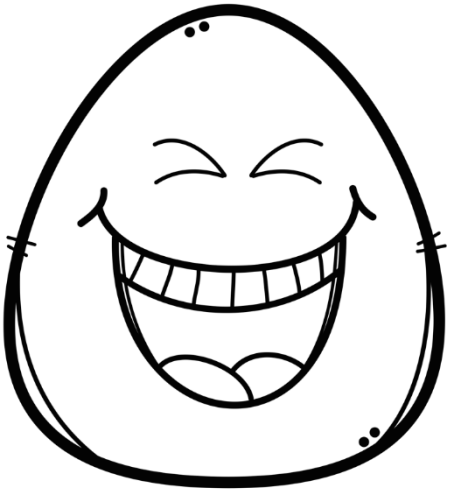

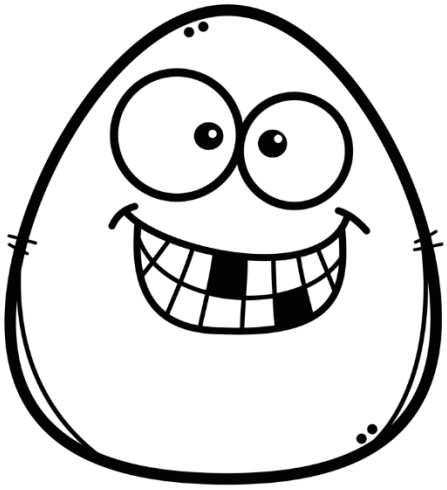

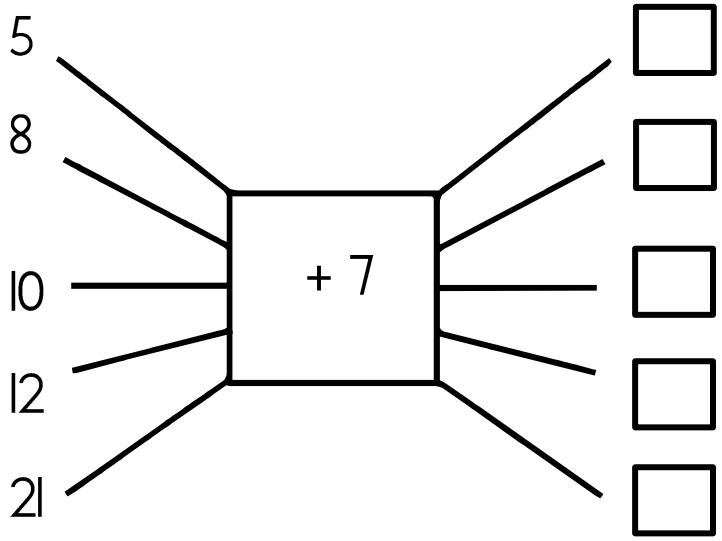

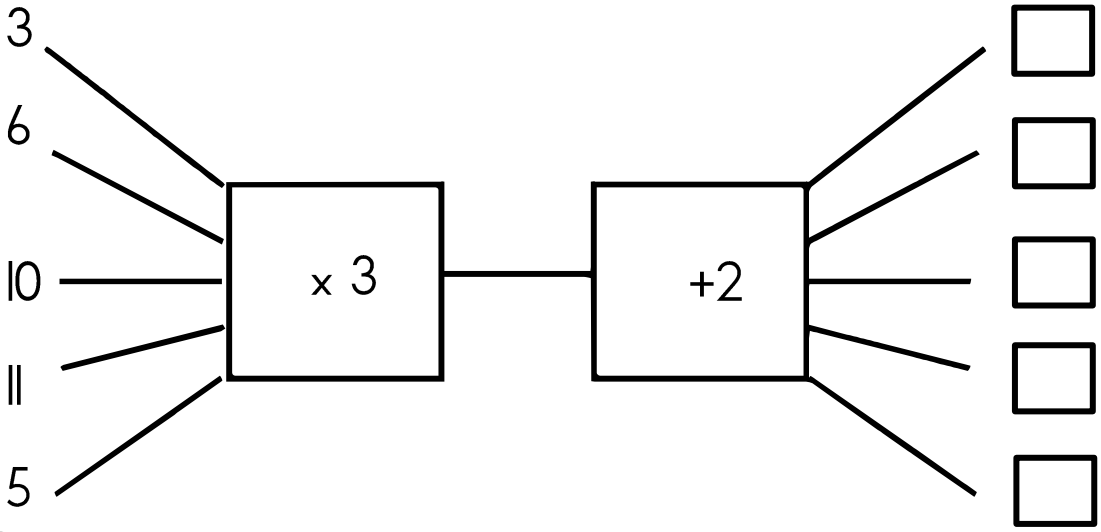

Vloeidiagramme

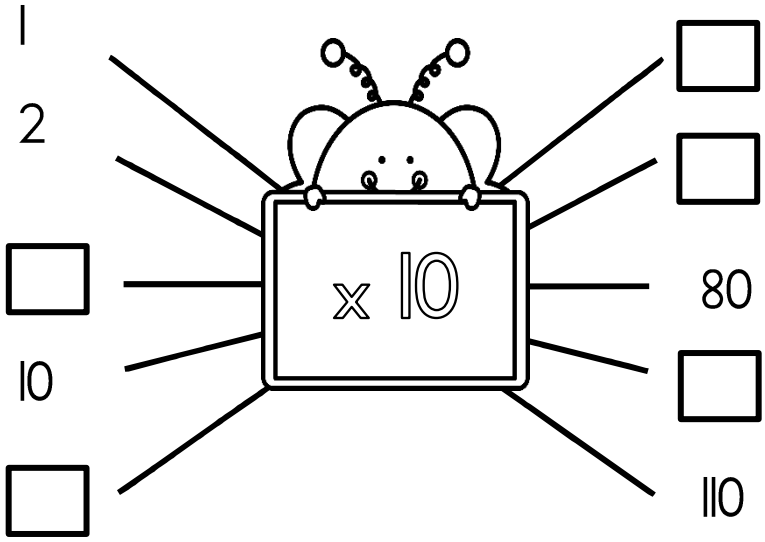

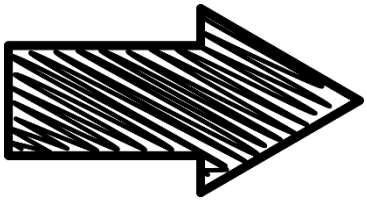

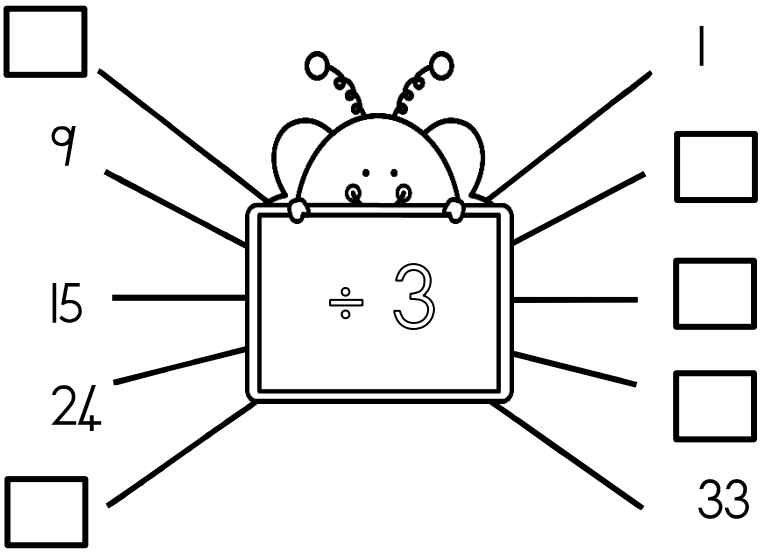

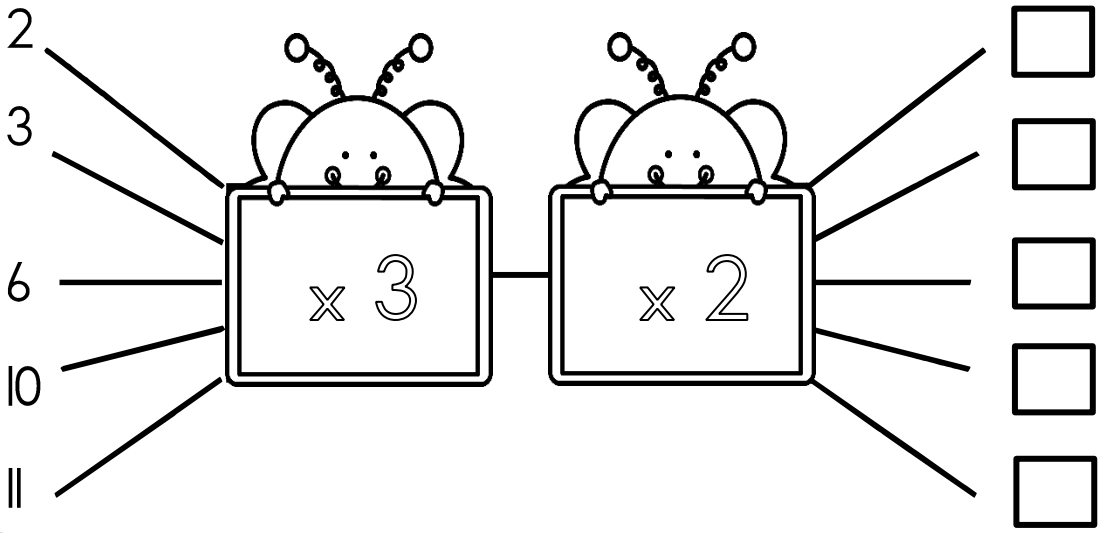

! TEL !

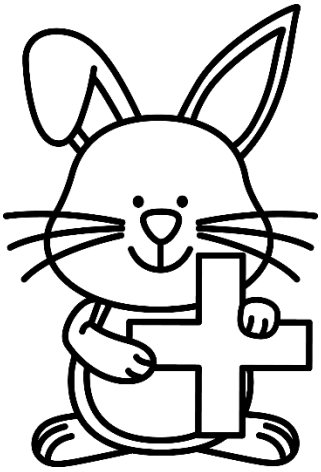

Voltooi die diagramme deur aan of terug te tel.

350 → ☐ (+25) → ☐ (+25) → ☐ (+25) → ☐ (+25) → ☐ (+25) → ☐ (+25) → ☐ (+25) → ☐

1000 → ☐ (-10) → ☐ (-10) → ☐ (-10) → ☐ (-10) → ☐ (-10) → ☐ (-10) → ☐

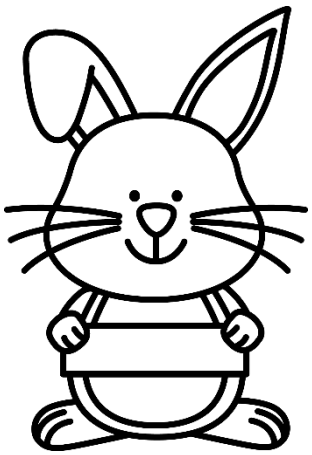

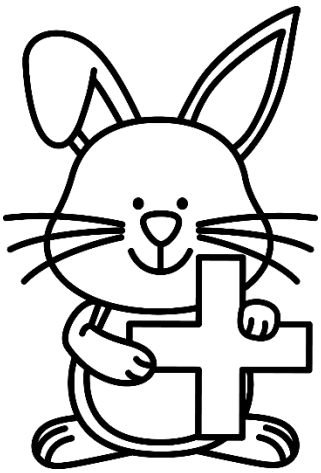

228 → ☐ (+2) → ☐ (+2) → ☐ (+2) → ☐ (+2) → ☐ (+2) → ☐ (+2) → ☐

2D VORMS

Kleur die vorms op die volgende maniere in:

Vierhoeke 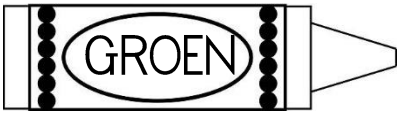

Vyfhoeke 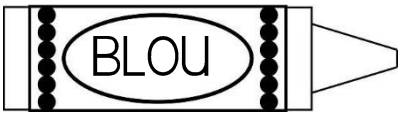

Seshoeke 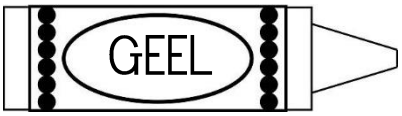

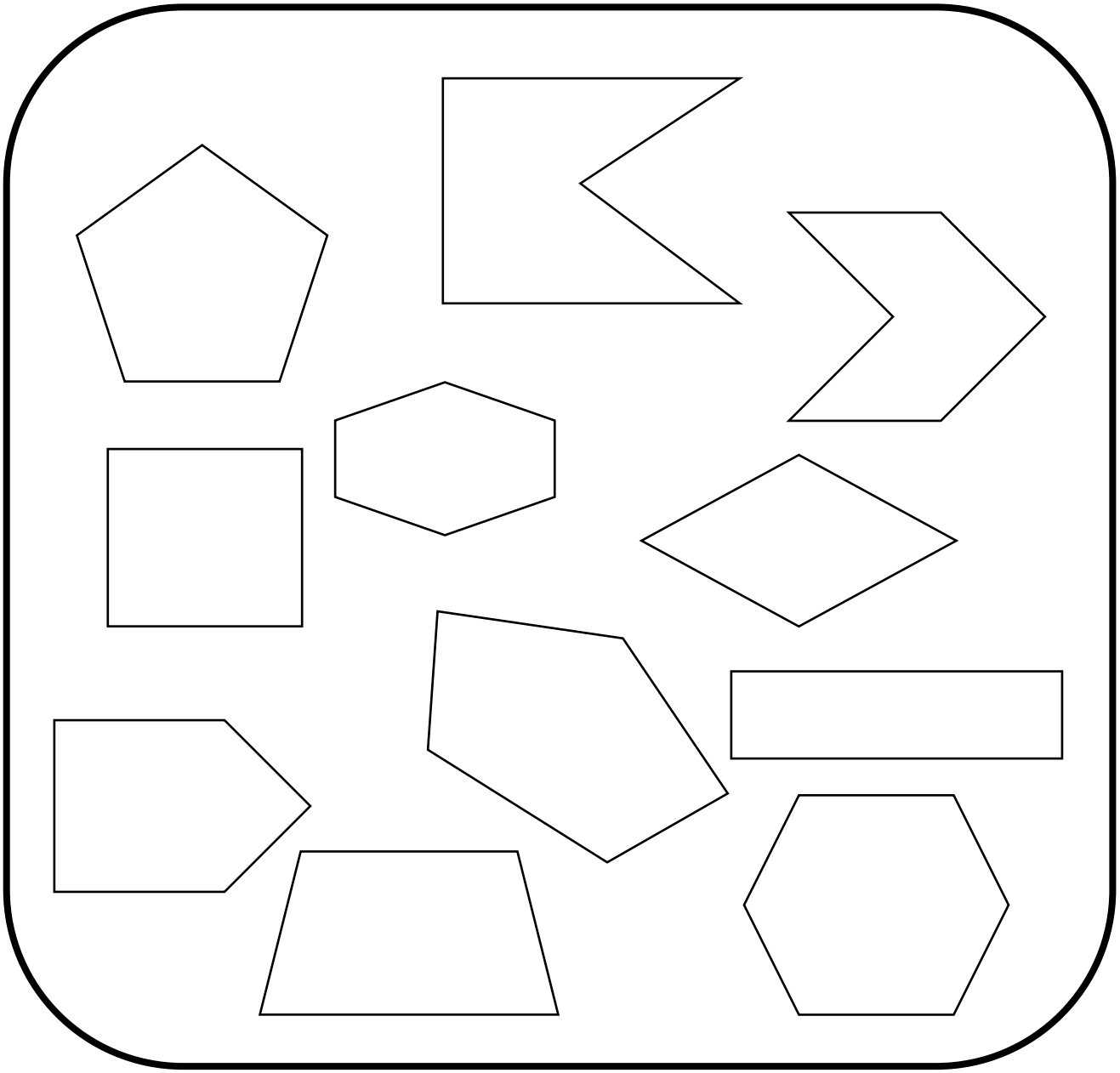

2D VORMS

Kleur die vorms op die volgende maniere in:

Reguit sye 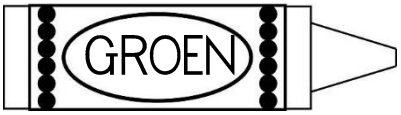

Geboë sye 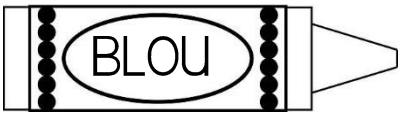

Reguit en geboë sye 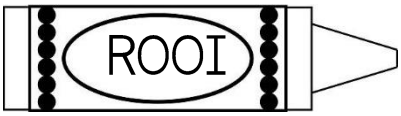

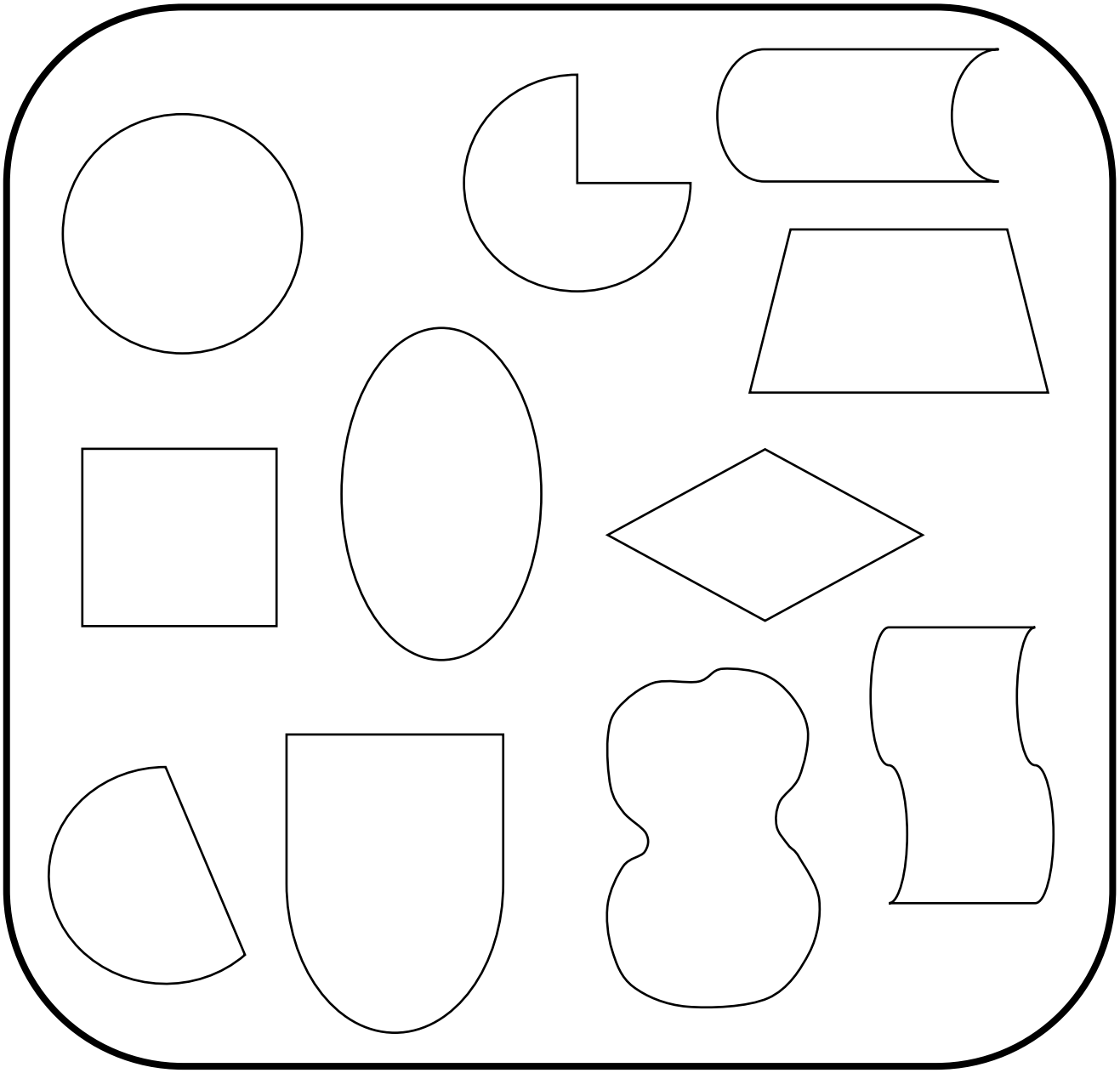

Eienskappe van
2D VORMS

Vorm	Naam	Aantal hoeke	Aantal sye
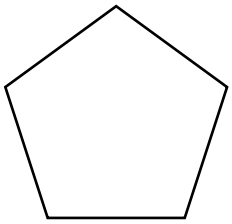			
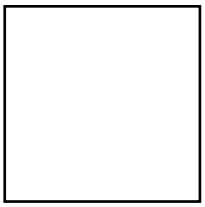			
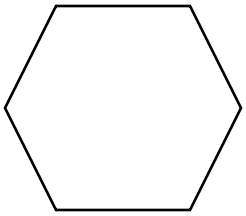			
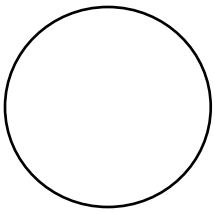			
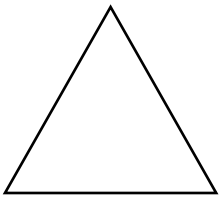			

>, < en =

Benoem die volgende tekens:

1. < _____
2. > _____
3. = _____

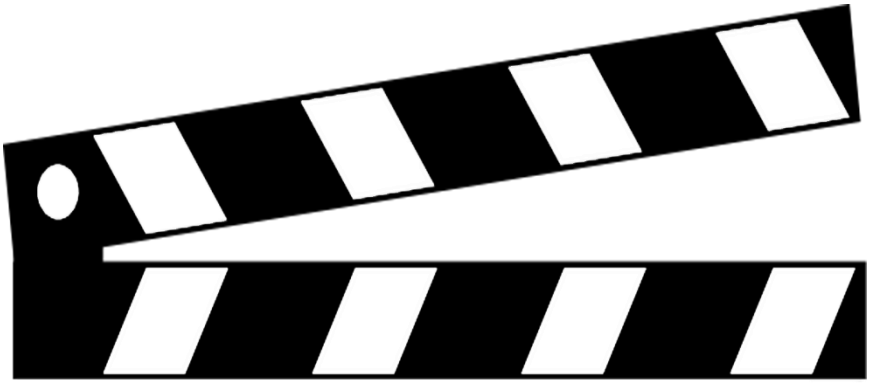

Vul in >, < of =

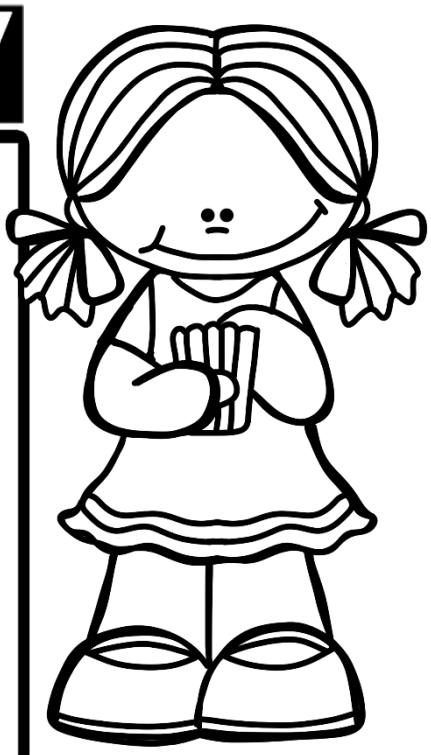

1. 89 ___ 98
2. 316 ___ 316
3. 109 ___ 190
4. 6 x 4 ___ 20 + 4
5. 1532 ___ 1523
6. 100 - 60 ___ 40
7. 5431 ___ 5413
8. 100 + 90 + 9 ___ 199
9. 5 x 3 ___ 5 + 5 + 5

Tellingstabel

Susan het insekte gevang vir haar wetenskap projek.

Opdrag:

Help Susan om 'n tellingstabel te teken. Voorsien die tabel van die korrekte opskrifte.

8		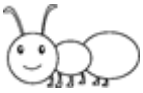			
7		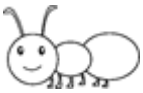			
6		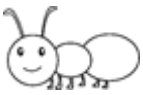	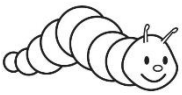		
5		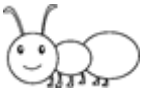	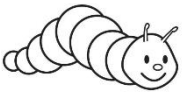		
4	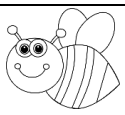	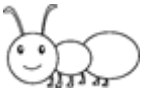	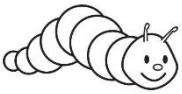		
3	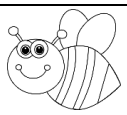	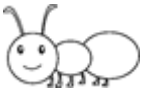	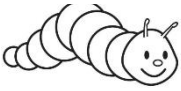		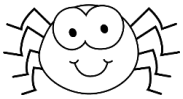
2	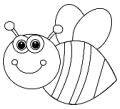	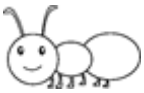	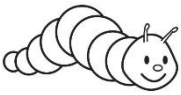	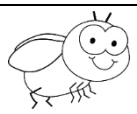	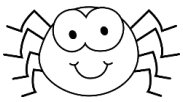
1	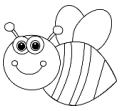	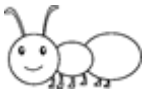	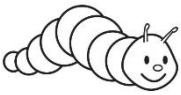	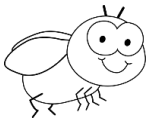	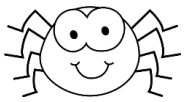
0	by	mier	wurm	vlieg	spinnekop

Tellingstabel		

Staafgrafiek

Ben gaan 18 van sy maats nooi na sy partytjie. Hy wil weet van watter koeldrank elkeen hou om te drink. Kyk na sy maats se antwoorde in die tabel.

Tipe koeldrank	Hoeveelheid
1. Coke	6
2. Cream soda	8
3. Fanta grape	1
4. Sparberry	3

Opdrag:

- Teken 'n staafgrafiek deur gebruik te maak van die inligting hierbo.
- Voorsien jou staafgrafiek van 'n hoofopskrif.
- Voorsien jou y-as en x-as van opskrifte.

Staafgrafiek

_____

y-as

x-as

_____