Wiskunde

GRAAD 2
Kwartaal 4

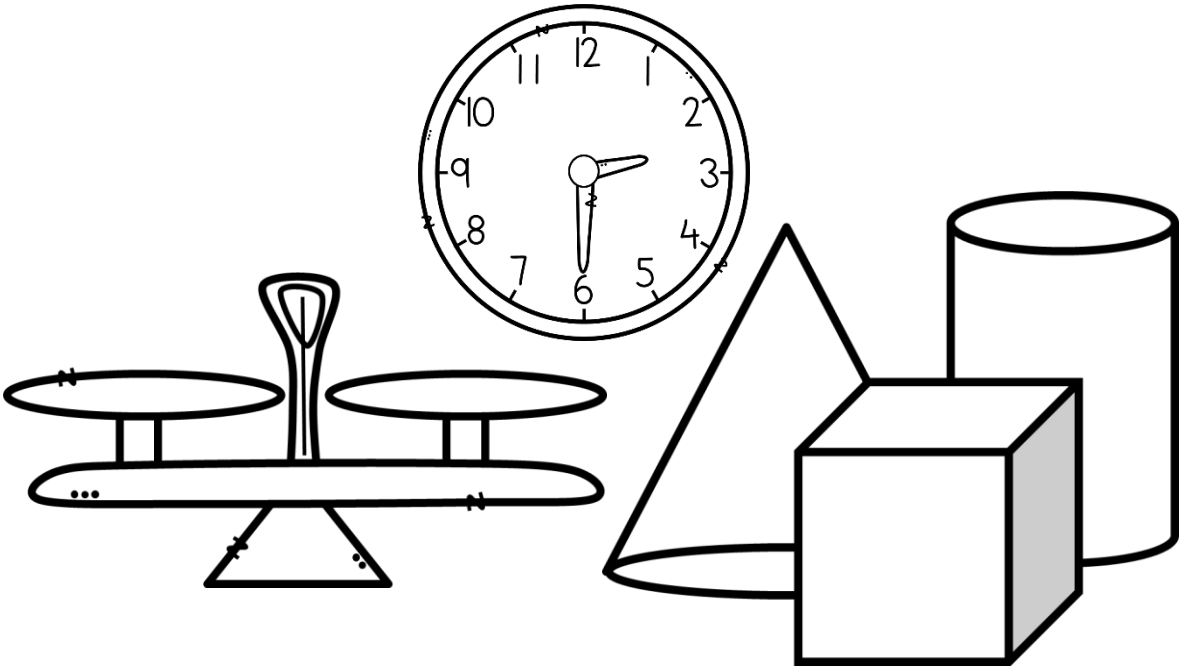

Naam:

Tel voorwerpe

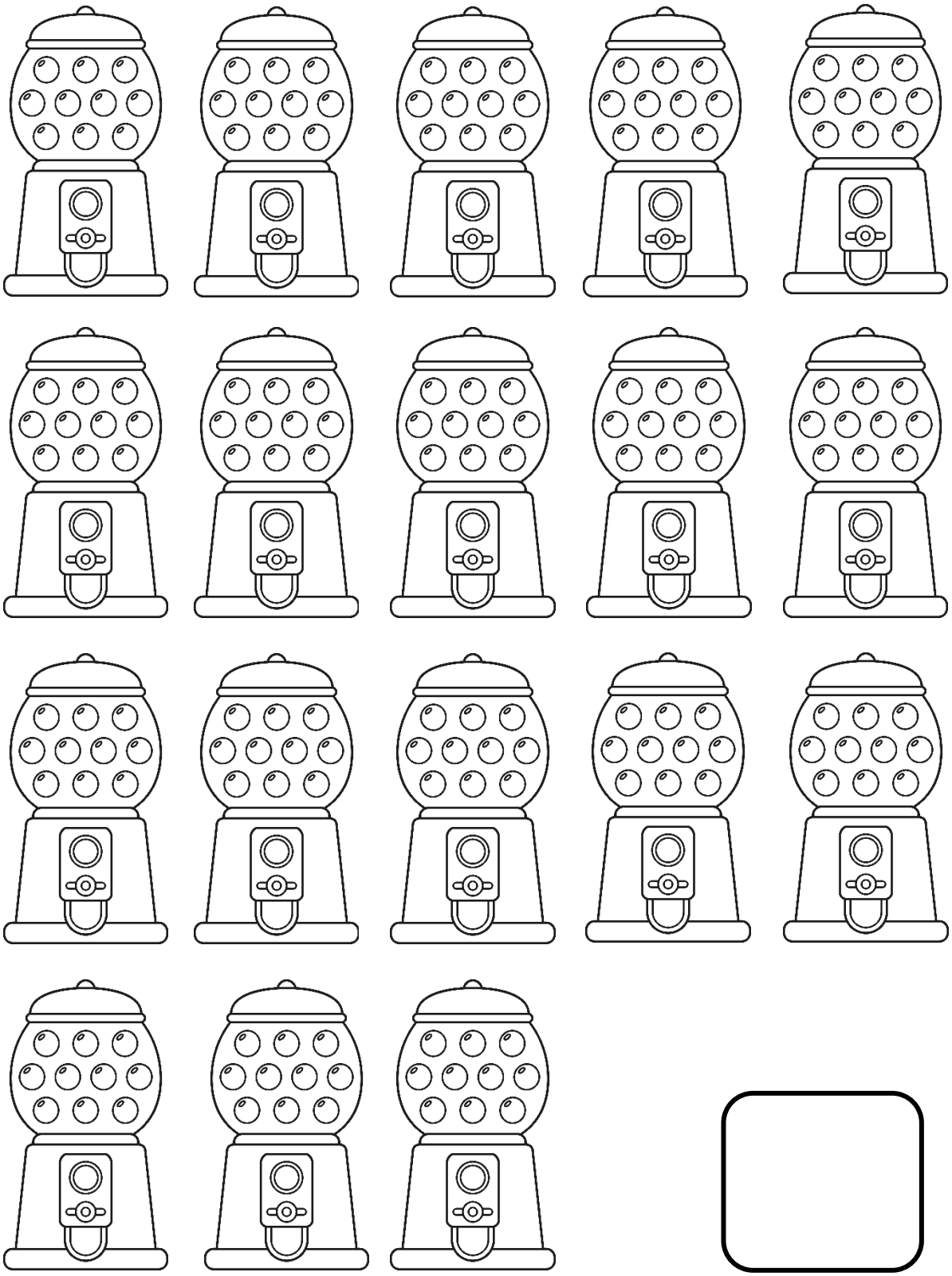

Tel hoeveel kougom daar altesaam in die masjiene is deur in groepe te tel.

Tel in groepe

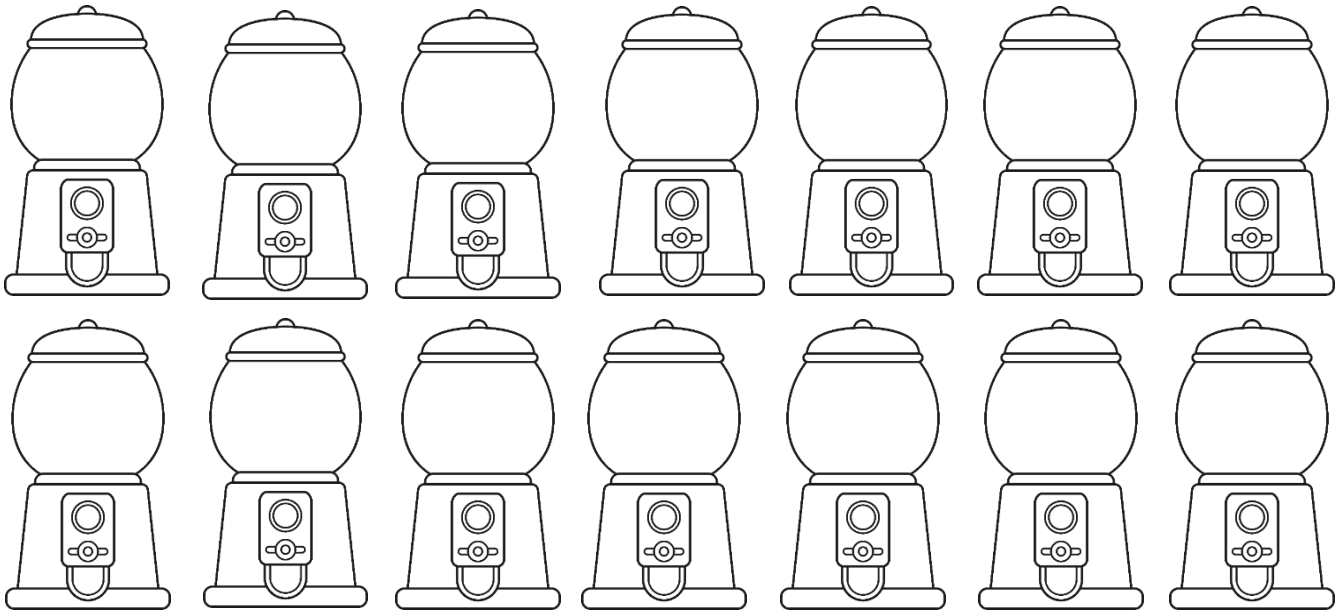

Lisa wil 36 van die kougom hê. Help haar om in groepe van 3 tot by 36 te tel. (Jy moet dus 3 balle kougom in elke masjien teken tot jy by 36 kom.)

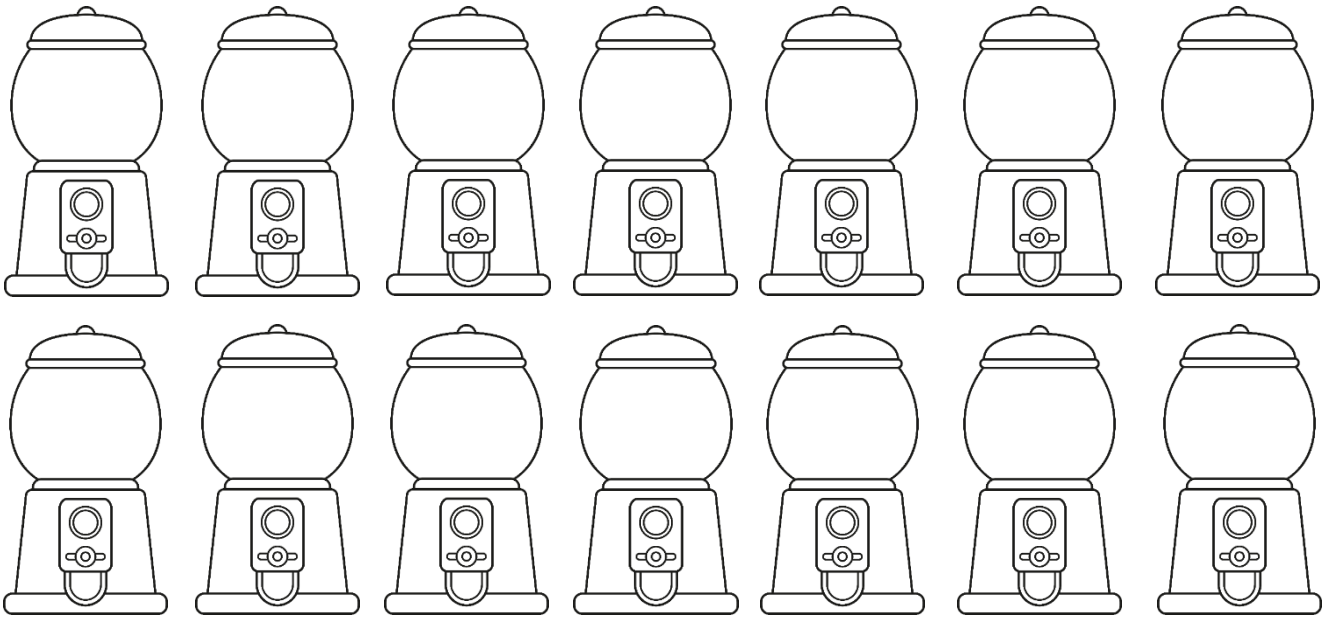

Ben wil 48 van die kougom hê. Help hom om in groepe van 4 tot by 48 te tel. (Jy moet dus 4 balle kougom in elke masjien teken tot jy by 48 kom.)

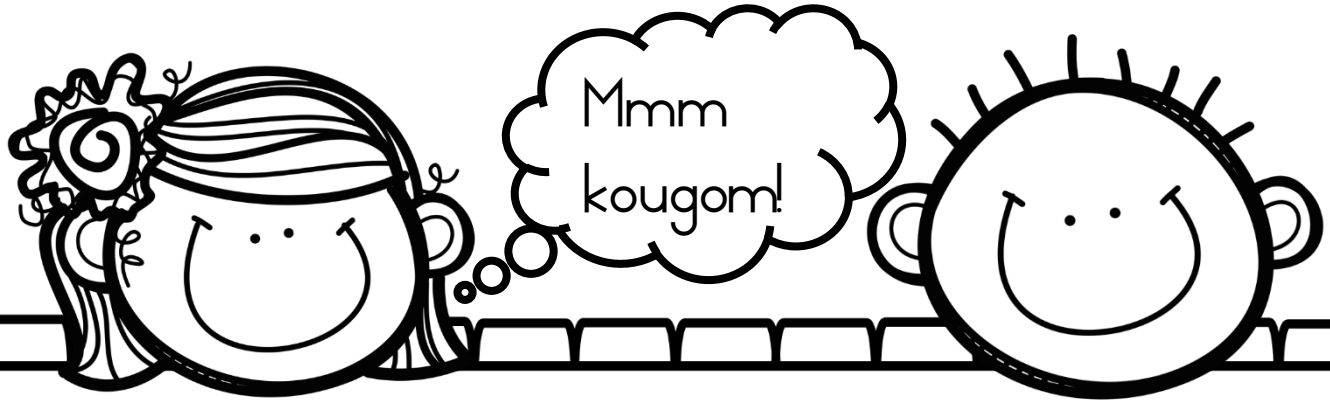

Tel aan en terug

Tel in tiene vanaf 130 tot 200.

130 → ☐ → ☐ → ☐ → ☐ → ☐ → ☐ → ☐ → 200

Tel in vywe vanaf 115 tot 150.

115 → ☐ → ☐ → ☐ → ☐ → ☐ → ☐ → ☐ → 150

Tel terug in vywe vanaf 135 tot by 100.

135 → ☐ → ☐ → ☐ → ☐ → ☐ → ☐ → ☐ → 100

Tel terug in tiene vanaf 190 tot by 120.

190 → ☐ → ☐ → ☐ → ☐ → ☐ → ☐ → ☐ → 120

Tel in drie's vanaf 66 tot 87.

66 → ☐ → ☐ → ☐ → ☐ → ☐ → ☐ → ☐ → 87

Tel terug in drie's vanaf 190 tot 169.

190 → ☐ → ☐ → ☐ → ☐ → ☐ → ☐ → ☐ → 169

Getalsimbole en getalname

Skryf die getalsimbool van elke getalnaam in die appels.

Een honderd twee en twintig

_____

Twee honderd

_____

Vyf en negentig

_____

Een honderd vyf en twintig

_____

Een honderd en vyftig

_____

Een honderd en vyftien

_____

Ses en vyftig

_____

Een honderd

_____

Agt en sestig

_____

Getalsimbole en getalname

Skryf die getalsimbool vir elke getalnaam.

1. Drie en twintig - _____
2. Sewe en vyftig - _____
3. Twee en negentig - _____
4. Een honderd en nege - _____
5. Een honderd en elf - _____
6. Een honderd sewe en twintig - _____

Pas die simbool by die getalname deur 'n lyn te trek met jou liniaal.

66		een honderd twee en veertig
8		veertig
172		agt en dertig
109		drie en vyftig
91		agt
40		een honderd en nege
53		een honderd twee en sewentig
38		een en negentig
142		ses en sestig

Groter as, kleiner as en is gelyk aan

Kyk na die getalle in die appels. Skryf in die **middelste** sirkel of is die twee getalle groter as, kleiner as of gelyk aan mekaar.

89 ◯ 98

58 ◯ 63

41 ◯ 41

33 ◯ 18

47 ◯ 17

13 ◯ 18

86 ◯ 95

23 ◯ 23

62 ◯ 26

48 ◯ 84

Rangskik

Rangskik die syfers van die kleinste tot die grootste.

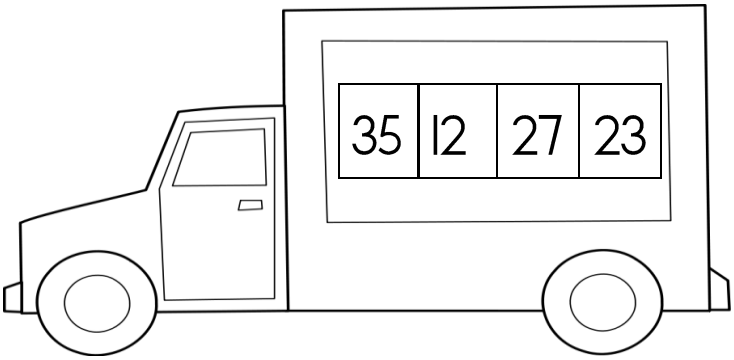

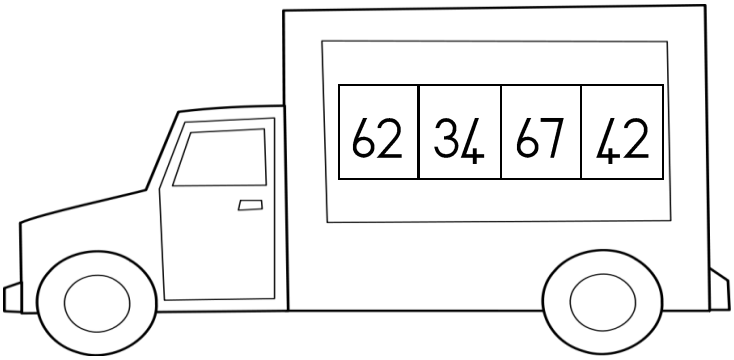

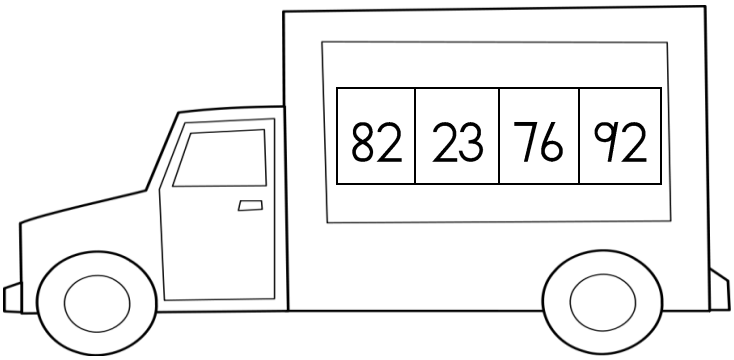

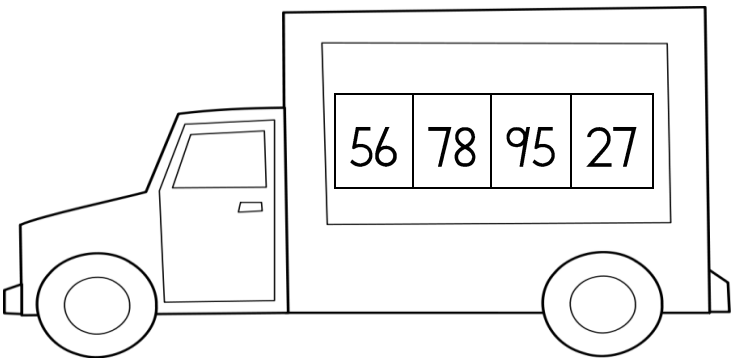

Rangskik

Rangskik die syfers van die grootste tot die kleinste.

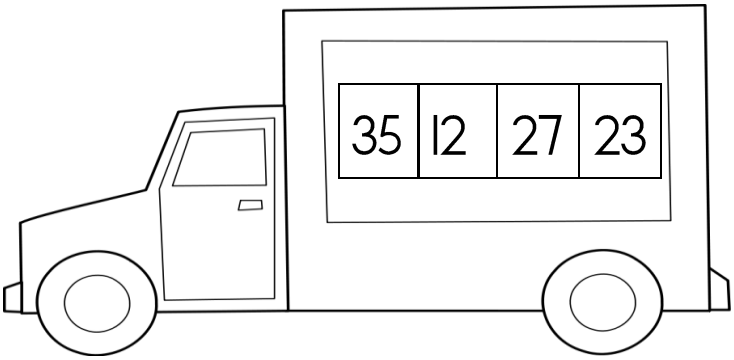

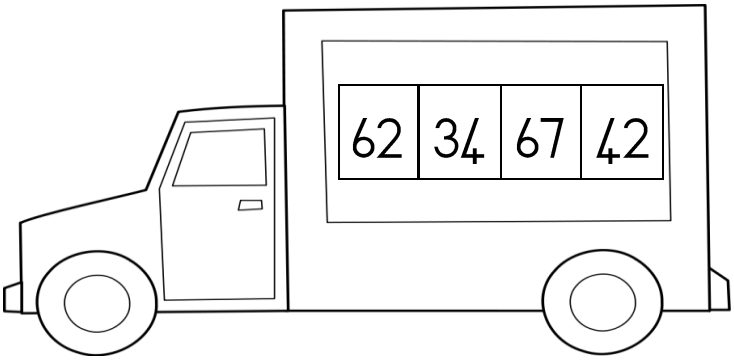

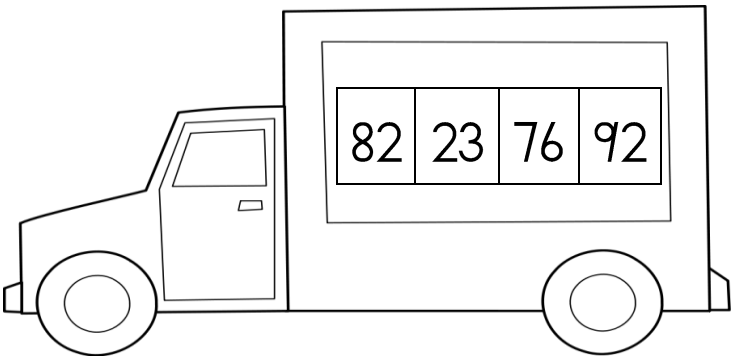

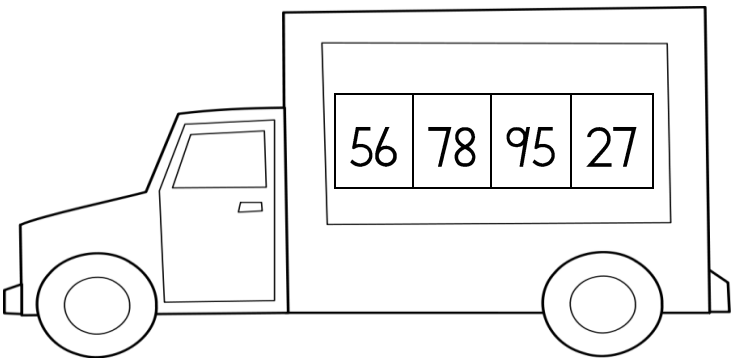

Rangskik die getalle

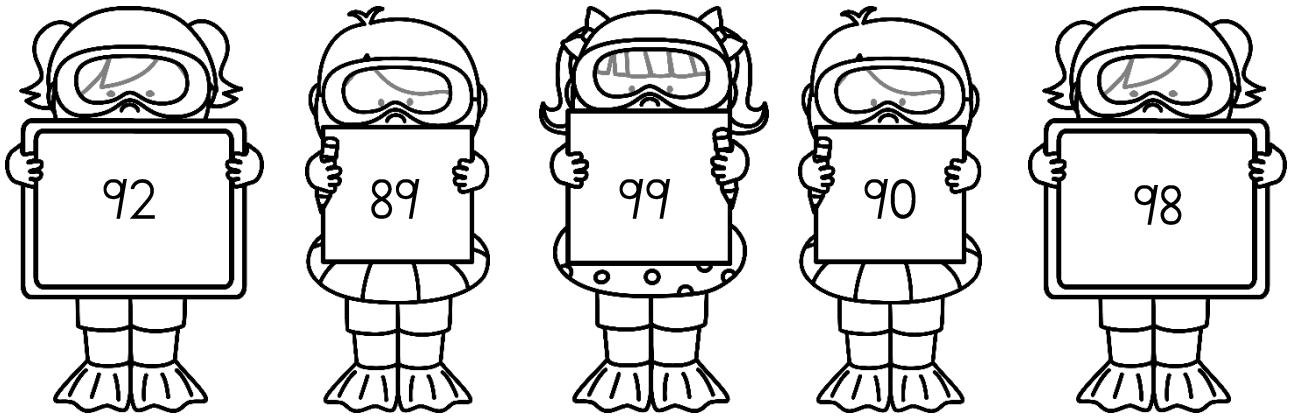

Rangskik die getalle hierbo van die grootste tot die kleinste.

_____

Rangskik die getalle hierbo van die kleinste tot die grootste.

_____

Groter as, kleiner as en is gelyk aan

Kleur die masjien in wat die meeste kougom in het.

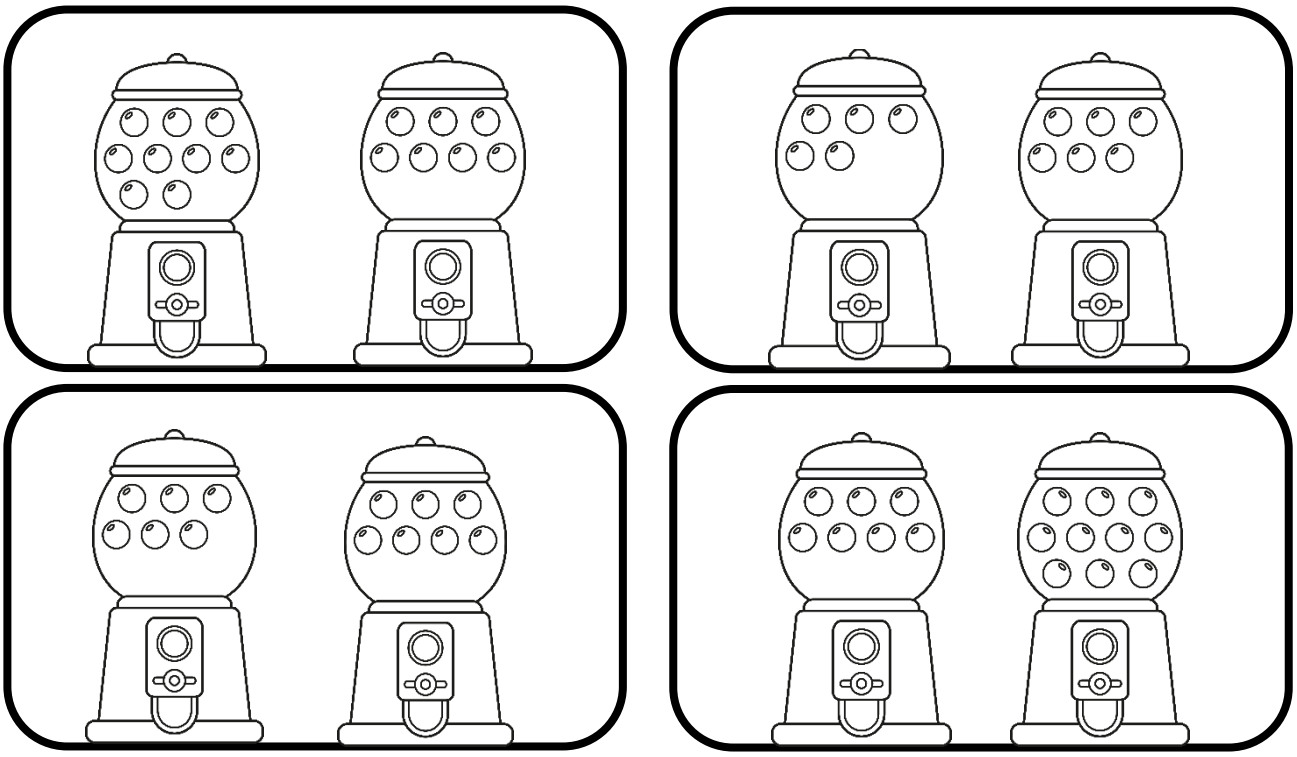

Skryf die getalle neer wat tussen die volgende getalle kom.

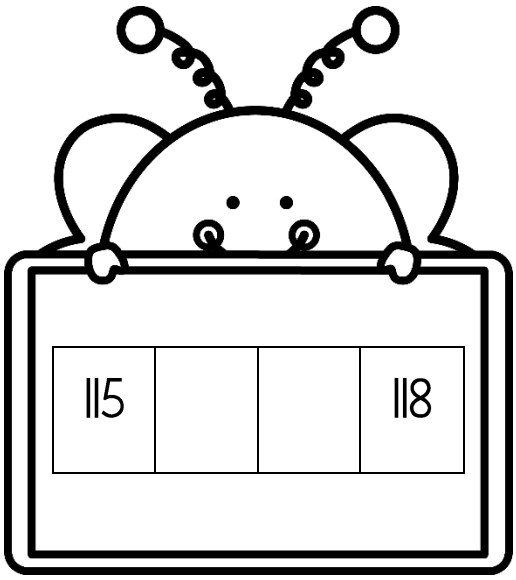

115			118

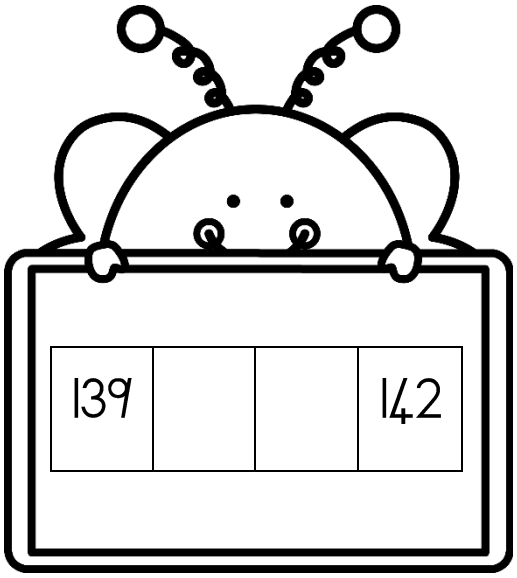

139			142

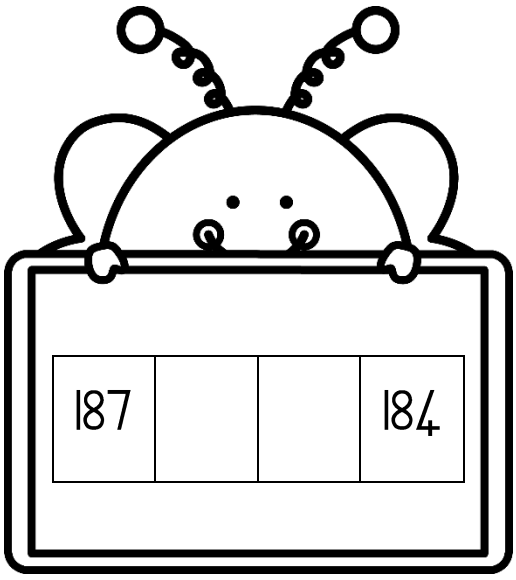

187			184

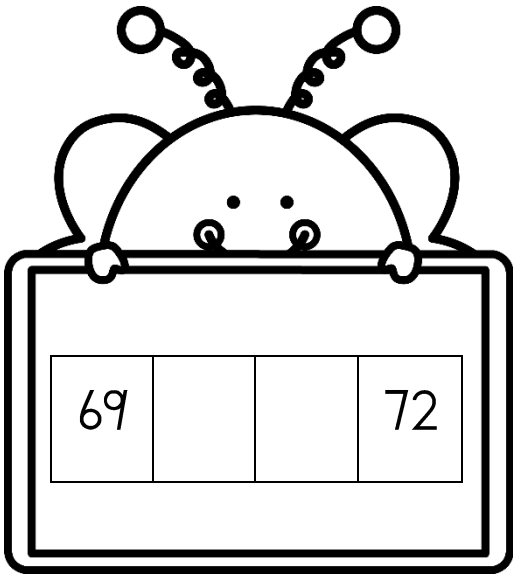

69			72

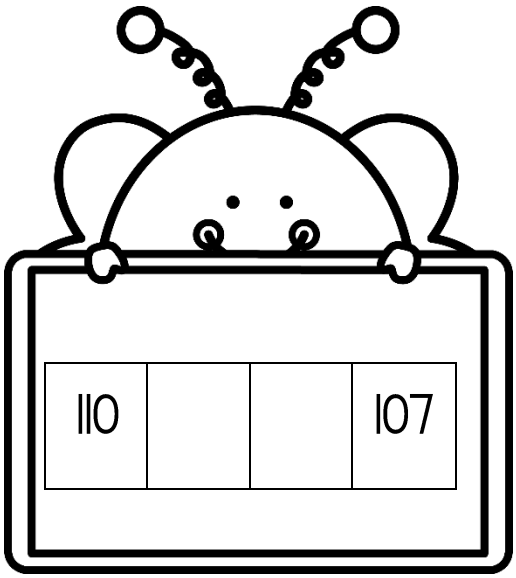

110			107

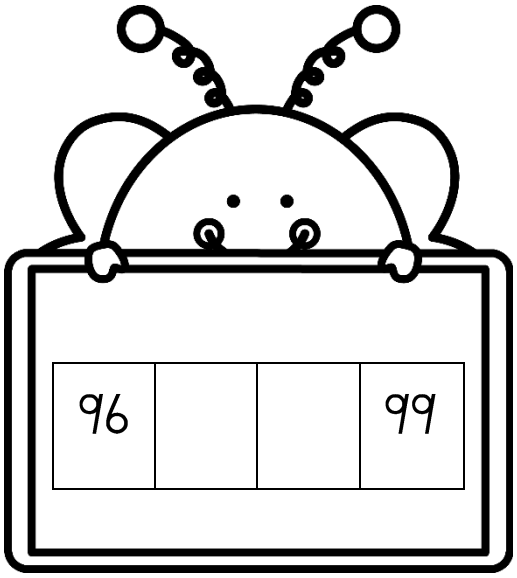

96			99

Plekwaarde

Plekwaarde is wanneer jy 'n getal opbreek in tiene en in ene.

Byvoorbeeld:

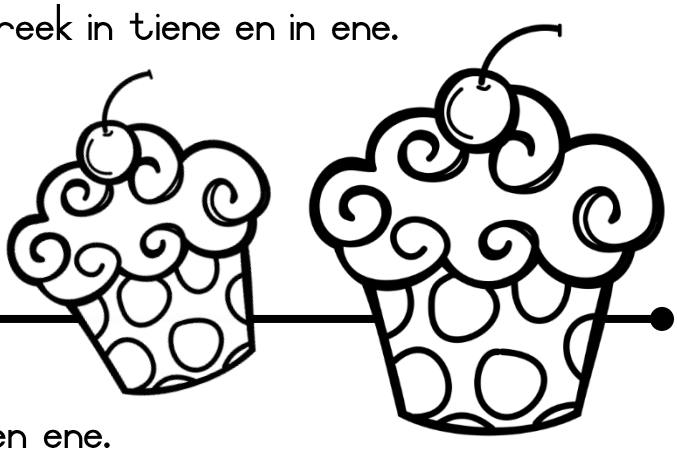

62 = 6 tiene en 2 ene

Breek die volgende getalle op in tiene en ene.

62	89	36	53
45	61	74	37
26	16	37	92

GELD

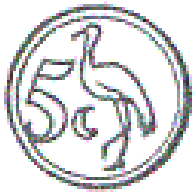

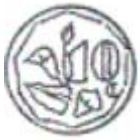

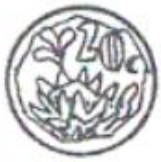

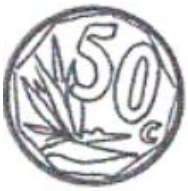

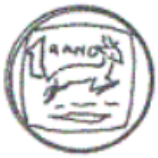

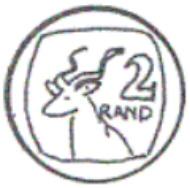

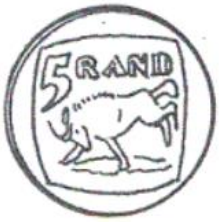

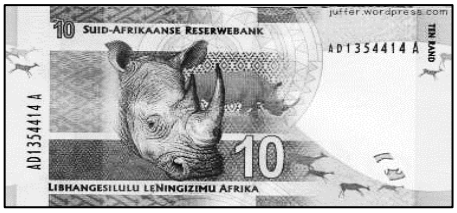

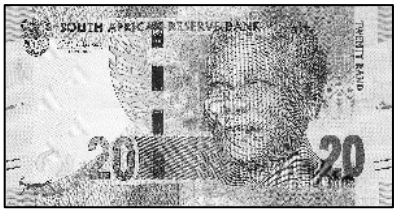

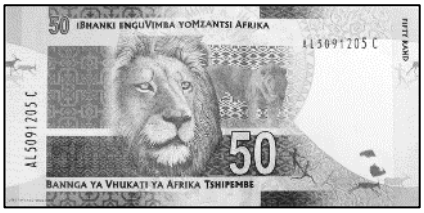

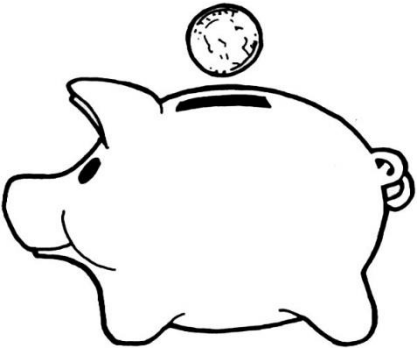

Skryf die name van die munte en note neer.

Geld

Kleur die regte hoeveelheid in:

1.

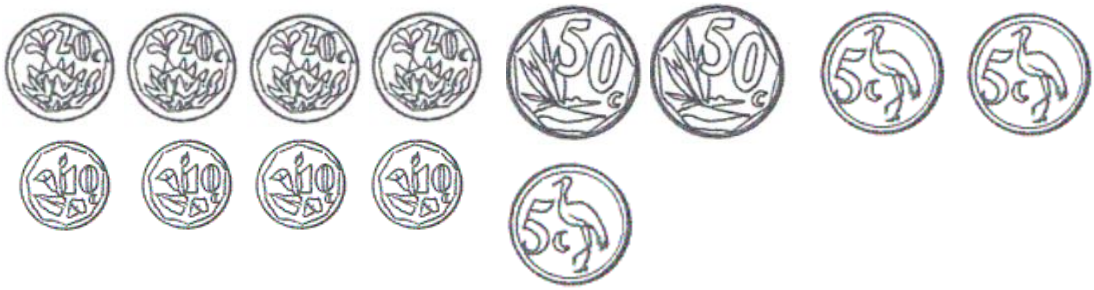

Kleur die munte in wat 95c maak.

2.

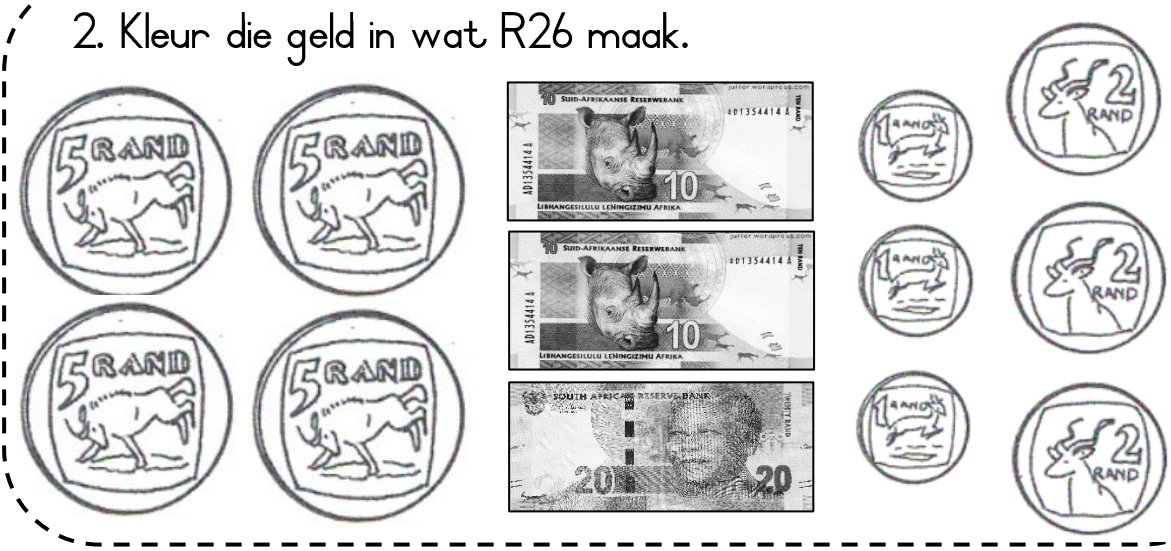

Kleur die geld in wat R26 maak.

3. Kleur die geld in wat R99 maak.

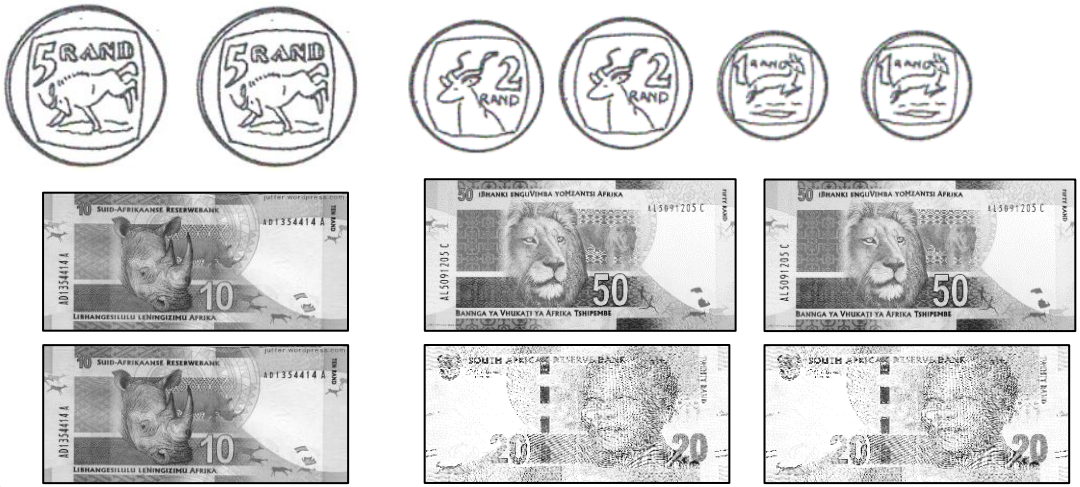

Tel die geld in elke ry en skryf die totaal in die blokkie neer.

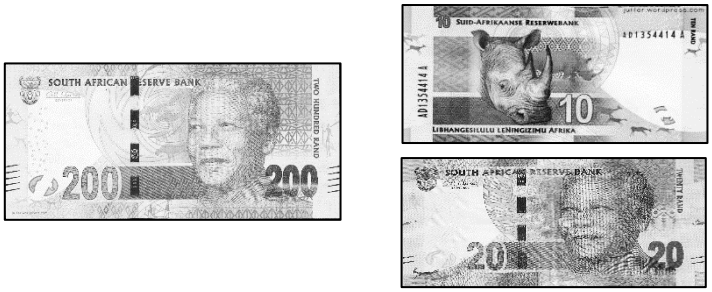

=

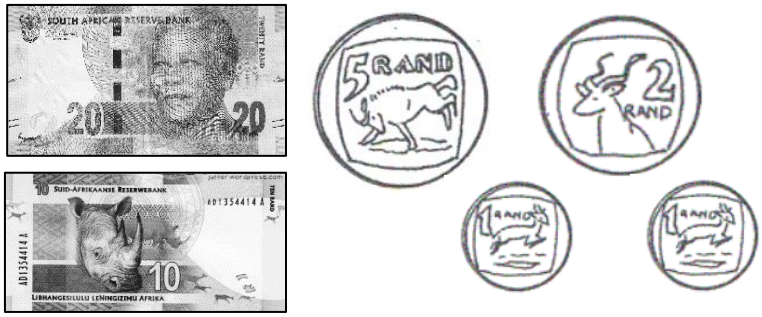

=

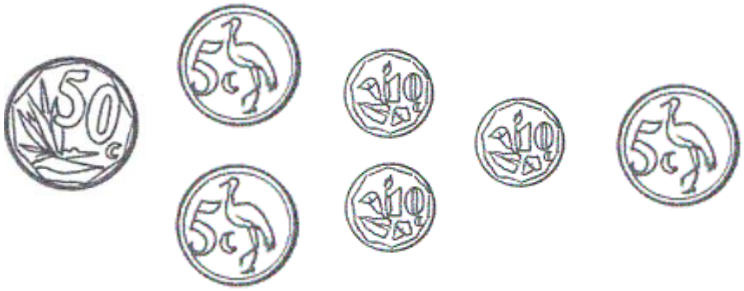

=

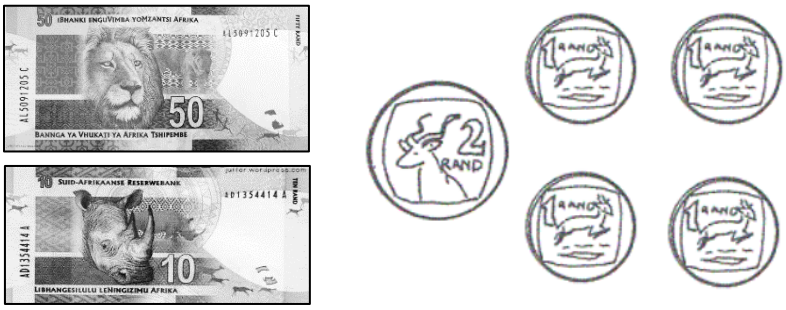

=

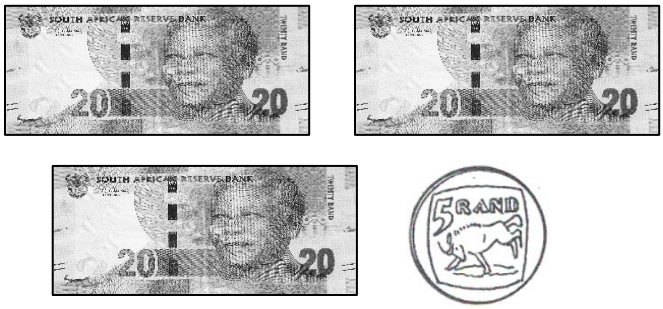

=

Geldprobleme

1. Ben verkoop worsbrood jies teen R4 elk. Help vir Ben om 'n tabel te maak om maklik die bedrag vir groot bestellings te kry.

Aantal worsbrood jies	1	2	3	4	5	6	7	8	9	10
Koste in R	4	8								

2. Voltooi die tabel as Ben R5 vir 'n worsbrood jie vra.

Aantal worsbrood jies	1	2	3	4	5	6	7	8	9	10
Koste in R	5	10								

3. Riaan pas kinders op. Hy vra R5 per uur. Voltooi hierdie tabel.

Aantal ure	1	2	3	4	5	6	7	8	9	10
Koste in R	5	10								

4. Riaan besluit om sy tarief per uur te verdubbel. Dui dit in die tabel aan.

Aantal ure	1	2	3	4	5	6	7	8	9	10
Koste in R	10	20								

SUPER optelling

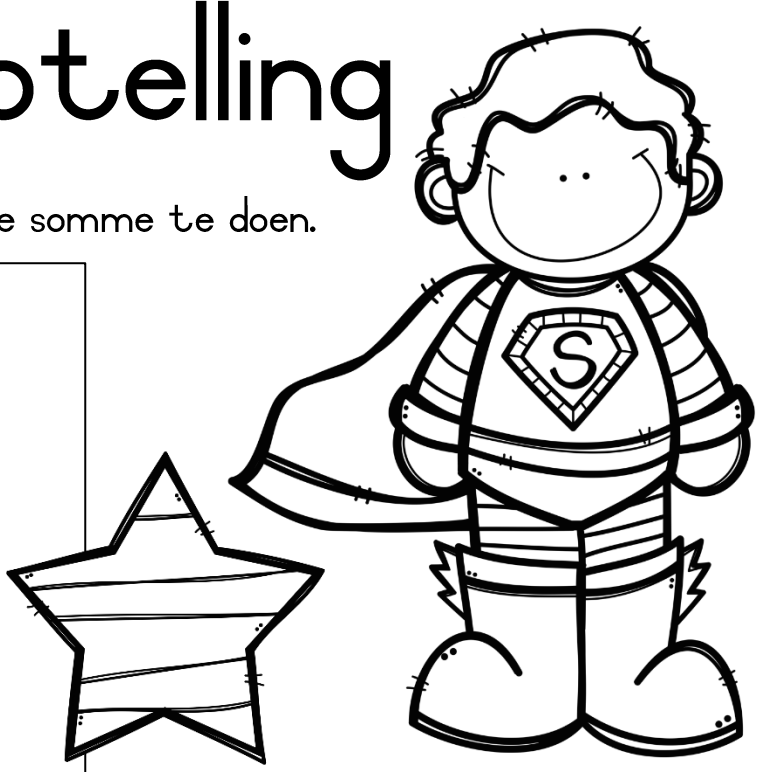

Help die SUPERHELD om die somme te doen.

58 + 35

63 + 14

43 + 36

73 + 17

51 + 35

SUPER aftrekking

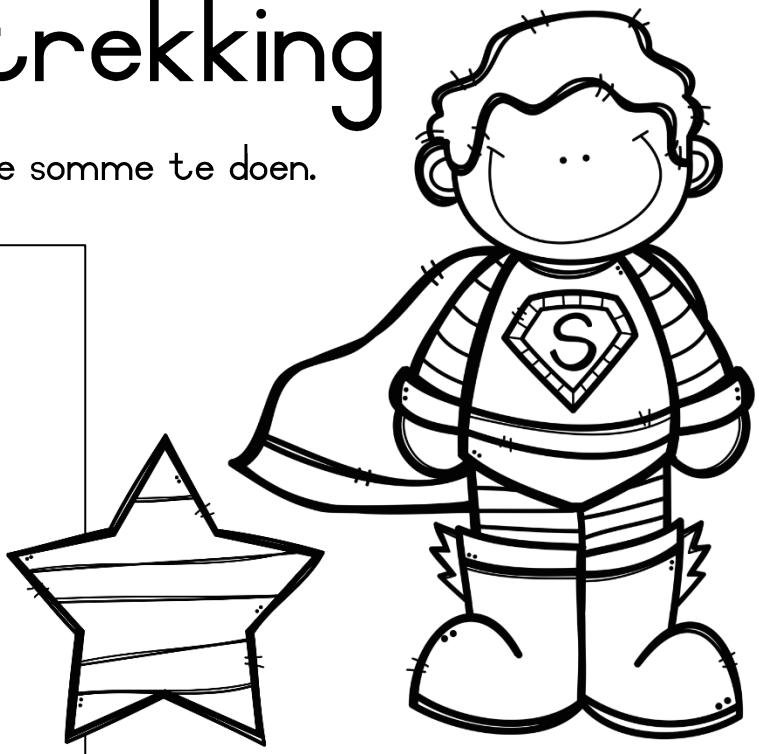

Help die SUPERHELD om die somme te doen.

87 - 56

92 - 48

58 - 35

34 - 26

81 - 36

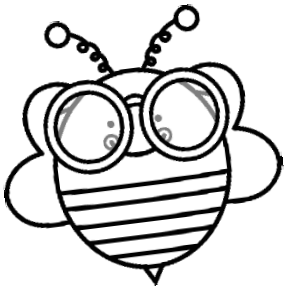

Optelling

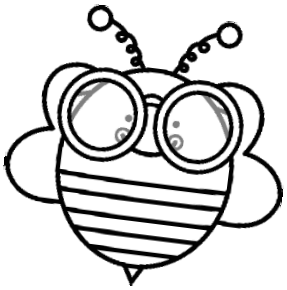

Tel die volgende op:

60 + 4 = ☐

30 + 2 = ☐

60 + 6 = ☐

70 + 5 = ☐

40 + 4 = ☐

100 + 20 + 3 = ☐

100 + 40 + 9 = ☐

100 + 70 + 8 = ☐

100 + 60 + 1 = ☐

100 + 50 + 5 = ☐

Vul die ontbrekende getalle in.

60 + ☐ = 67

30 + ☐ = 34

50 + ☐ = 51

90 + ☐ = 98

40 + ☐ = 45

100 + ☐ + 3 = 133

100 + ☐ + 9 = 169

☐ + 10 + 9 = 119

☐ + 20 + 6 = 126

100 + 50 + ☐ = 155

PIZZA BREUKE

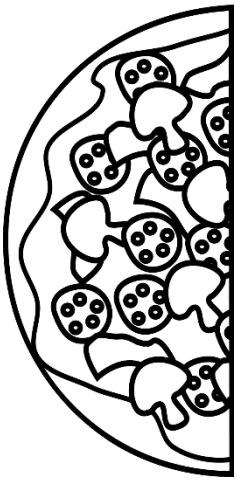

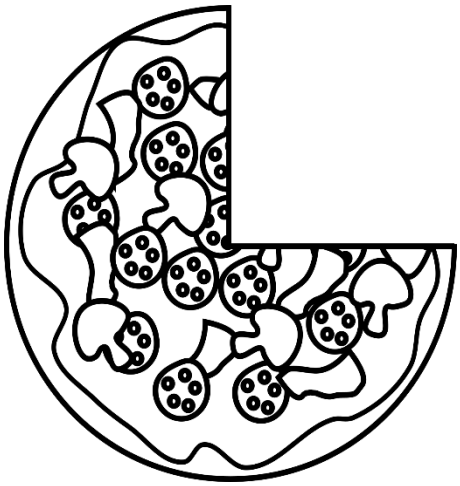

Hoeveel dele van elke pizza is geëet? Skryf jou antwoord in die blok.

Voltooi die sinne.

1. Twee halwes is dieselfde as ____ hele.
2. Drie derdes is dieselfde as ____ hele.
3. Vier kwarte is dieselfde as ____ hele

Deel die pizza's op die volgende maniere:

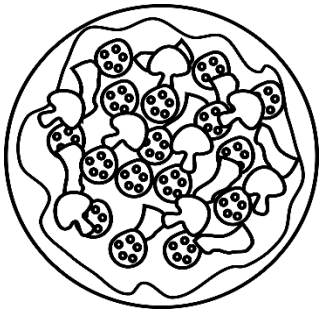

helfte

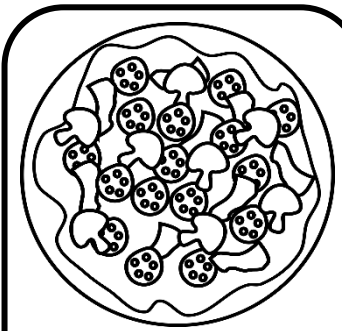

kwarte

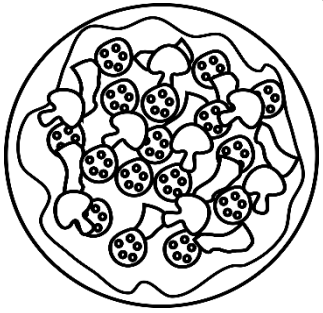

derdes

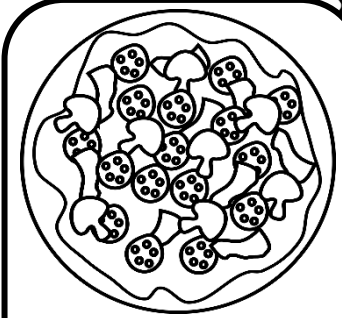

vyfdes

Meetkundige patrone

1. Brei die volgende patrone slegs een keer uit.

a. ○●□▲△ ○●□▲△ _____

b. ♡▲○ ♡▲○ _____

2. Voltooi die patrone in die tabel.

△△	○○	△△			
▲•	▼•	▲•			
▨	▩	▨			
rooi	geel	blou			
⇧	⇩	⇨			

Getalpatrone

1.

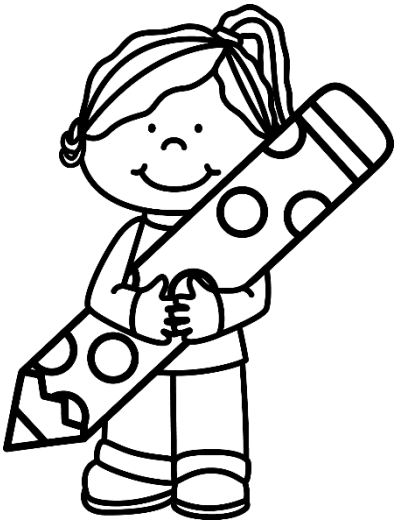

Voltooi die volgende getalpatrone.

a. 215, 220, ____, ____, ____, 240.

b. 190, 180, 170, ____, ____, ____, 130.

c. 50, 52, 54, ____, ____, 60, ____.

d. 2, 12, 22, ____, ____, ____, 62.

2. Beskryf in woorde wat jy in die volgende patrone sien.

a. 188, 177, 166, 155, 144.

Reël: _____

b. 55, 60, 65, 70, 75.

Reël: _____

3D-voorwerpe

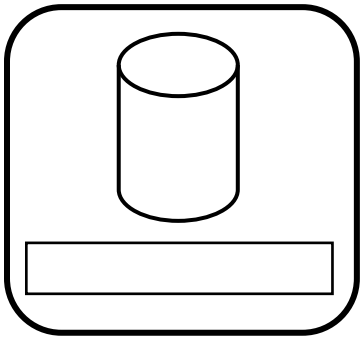

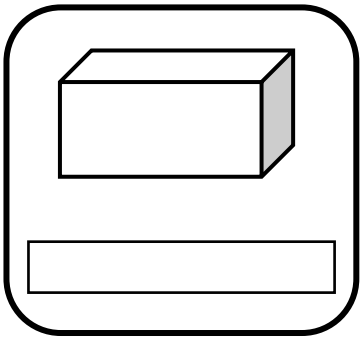

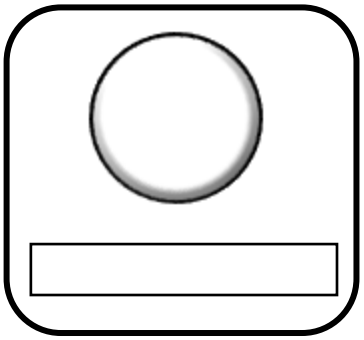

Benoem die volgende 3D-voorwerpe deur te sê of dit 'n sfeer, prisma of silinder is.

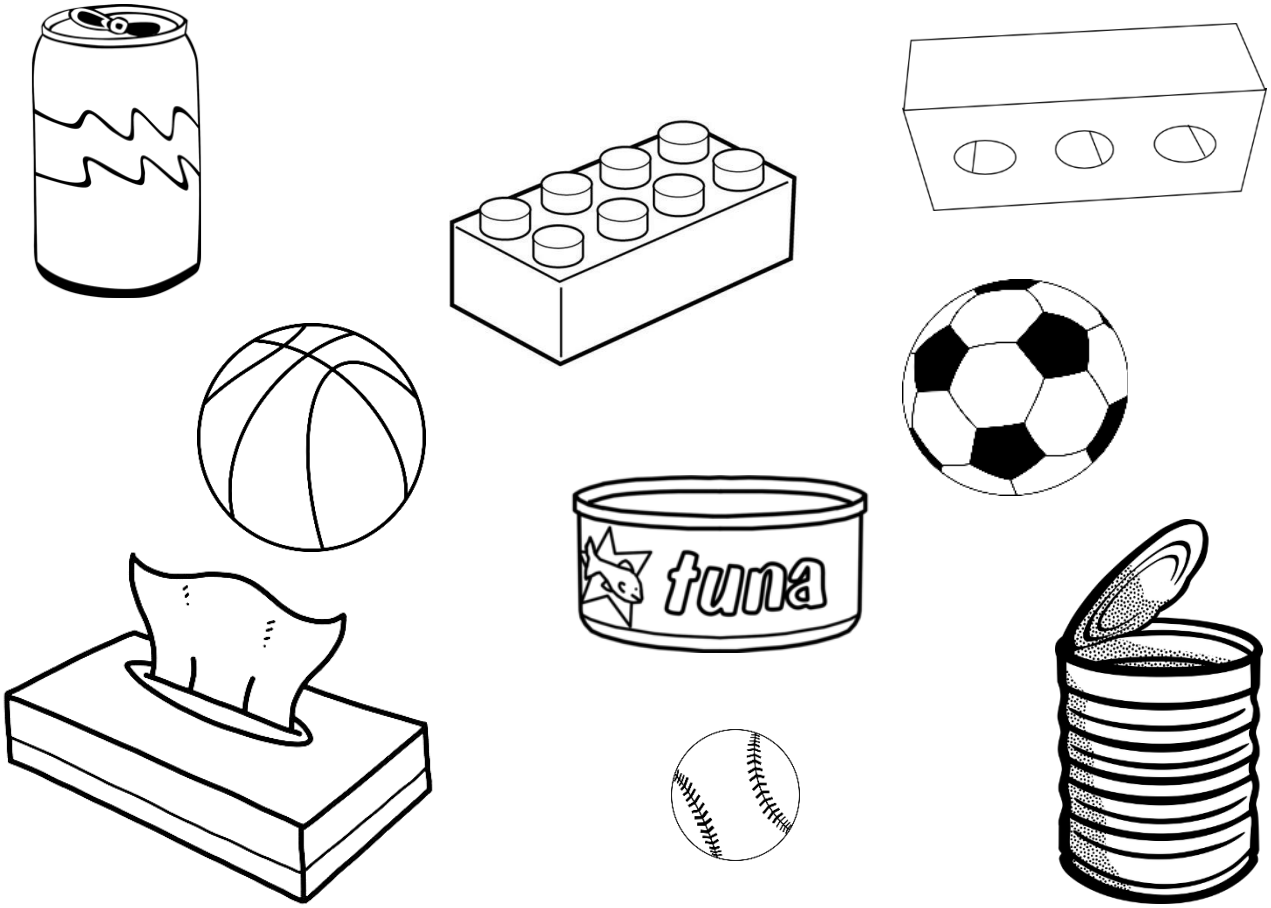

Kleur die prente op die volgende maniere in:

1. Kleur al die voorwerpe wat 'n sfeer is GEEL in.
2. Kleur al die voorwerpe wat 'n prisma is BLOU in.
3. Kleur al die voorwerpe wat 'n silinder is ROOI in.

3D-voorwerpe

Sal die volgende 3D-voorwerpe gly of rol? Kleur die regte antwoord in.

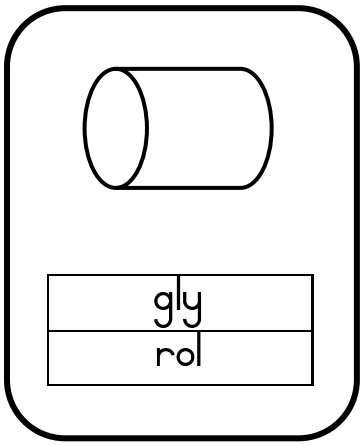

gly
rol

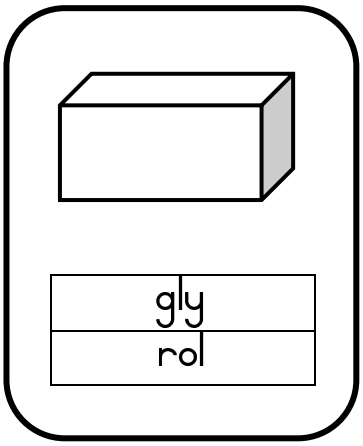

gly
rol

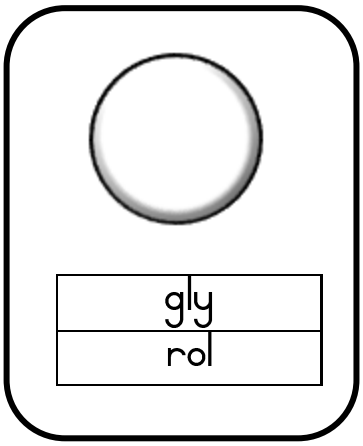

gly
rol

Kleur die prente in volgens die kryte hieronder.

silinder 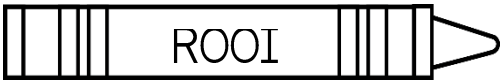

sfeer 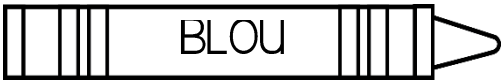

prisma 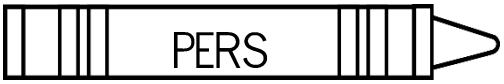

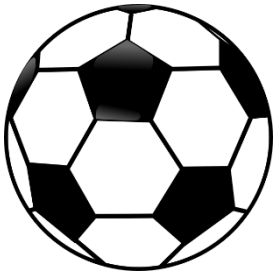

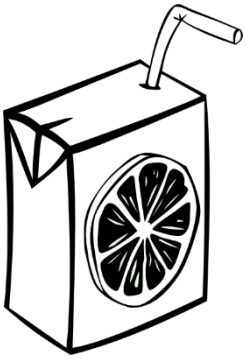

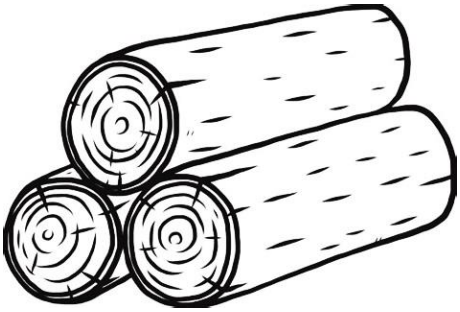

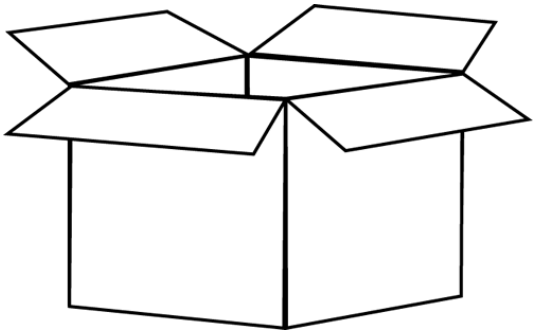

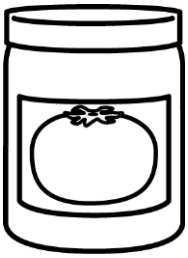

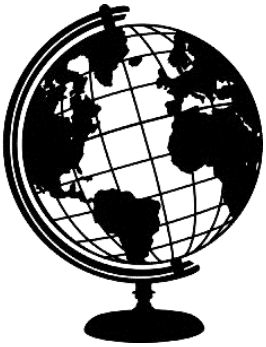

ROOMYS 2D VORMS

Skryf die naam van elke vorm wat op die roomyshorinkie is op die lyn neer.

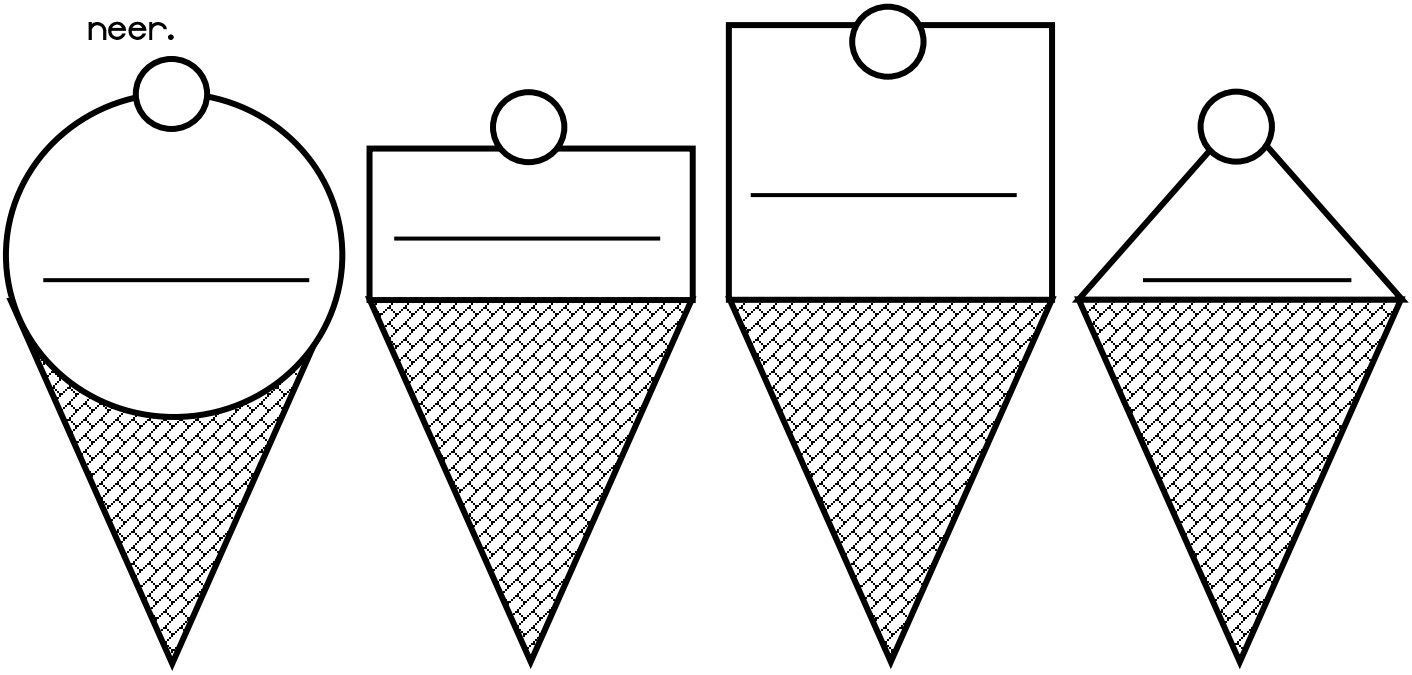

Het die volgende vorms reguit of ronde sye? Kleur die regte antwoord in.

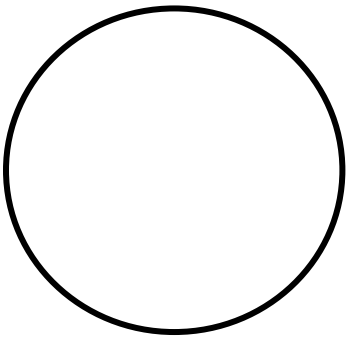

reguit
ronde

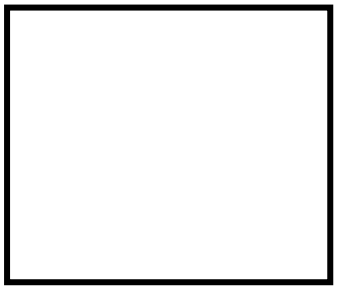

reguit
ronde

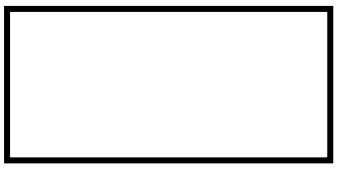

reguit
ronde

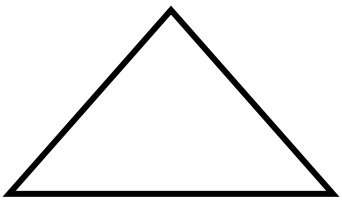

reguit
ronde

Simmetrie

Deel die vorms in die helfte deur 'n lyn te trek.

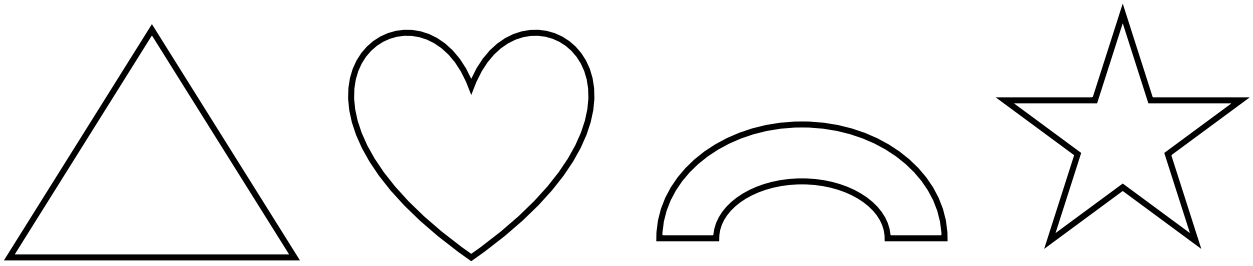

Deel die prente in die helfte deur 'n lyn te trek.

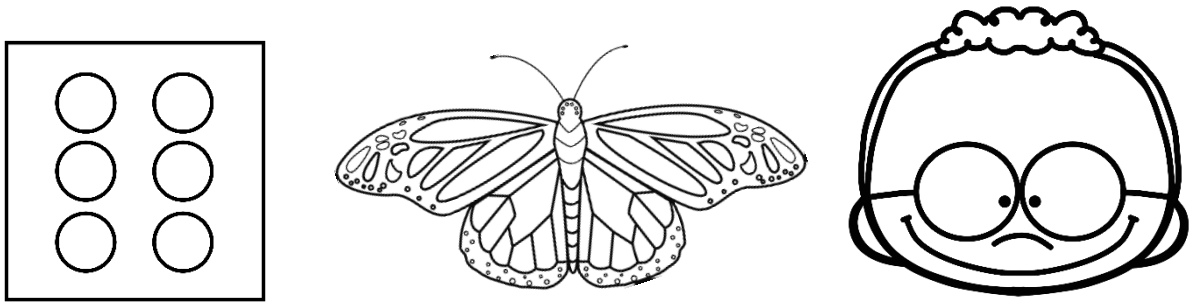

Teken die ander helfte van die prente.

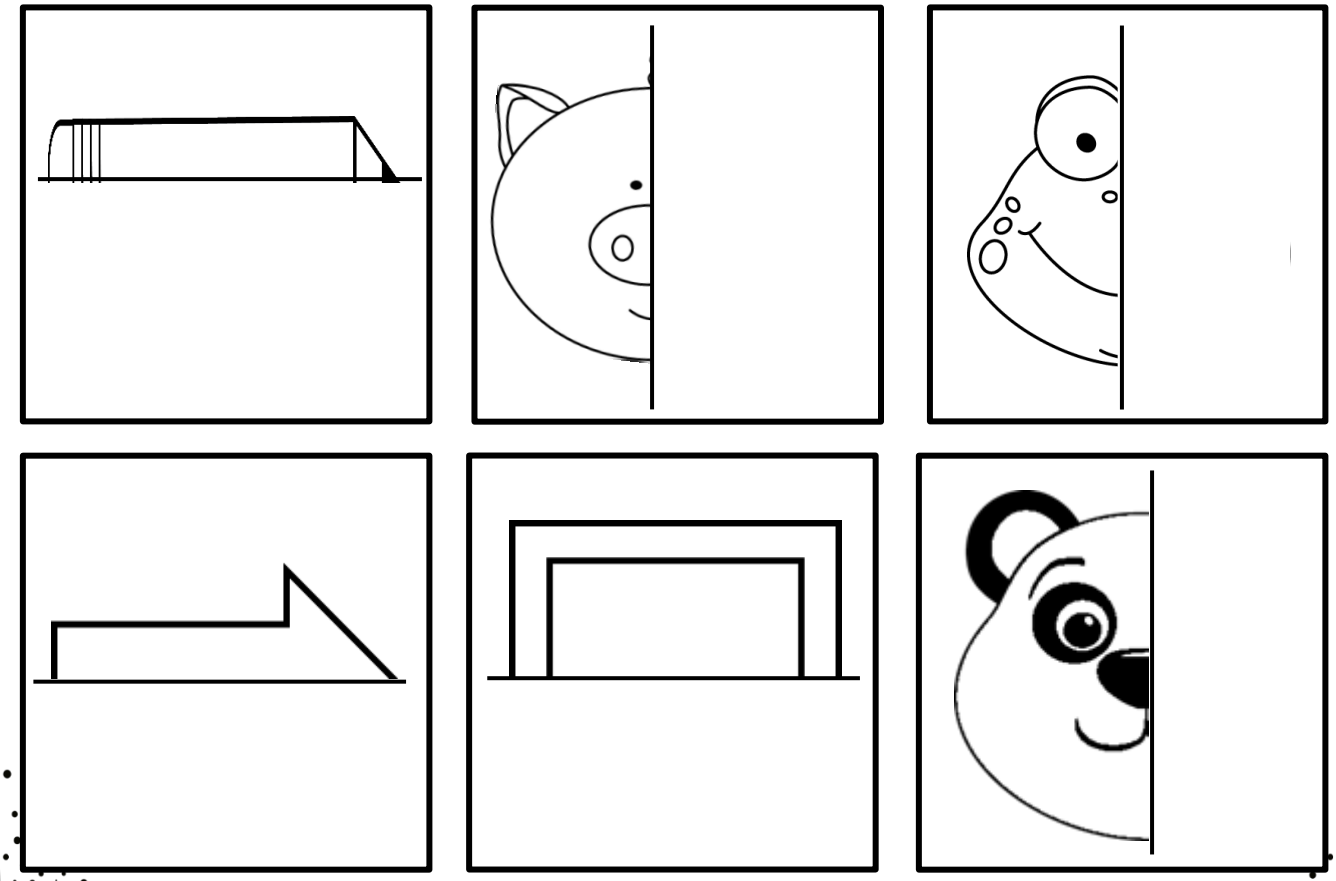

TYD

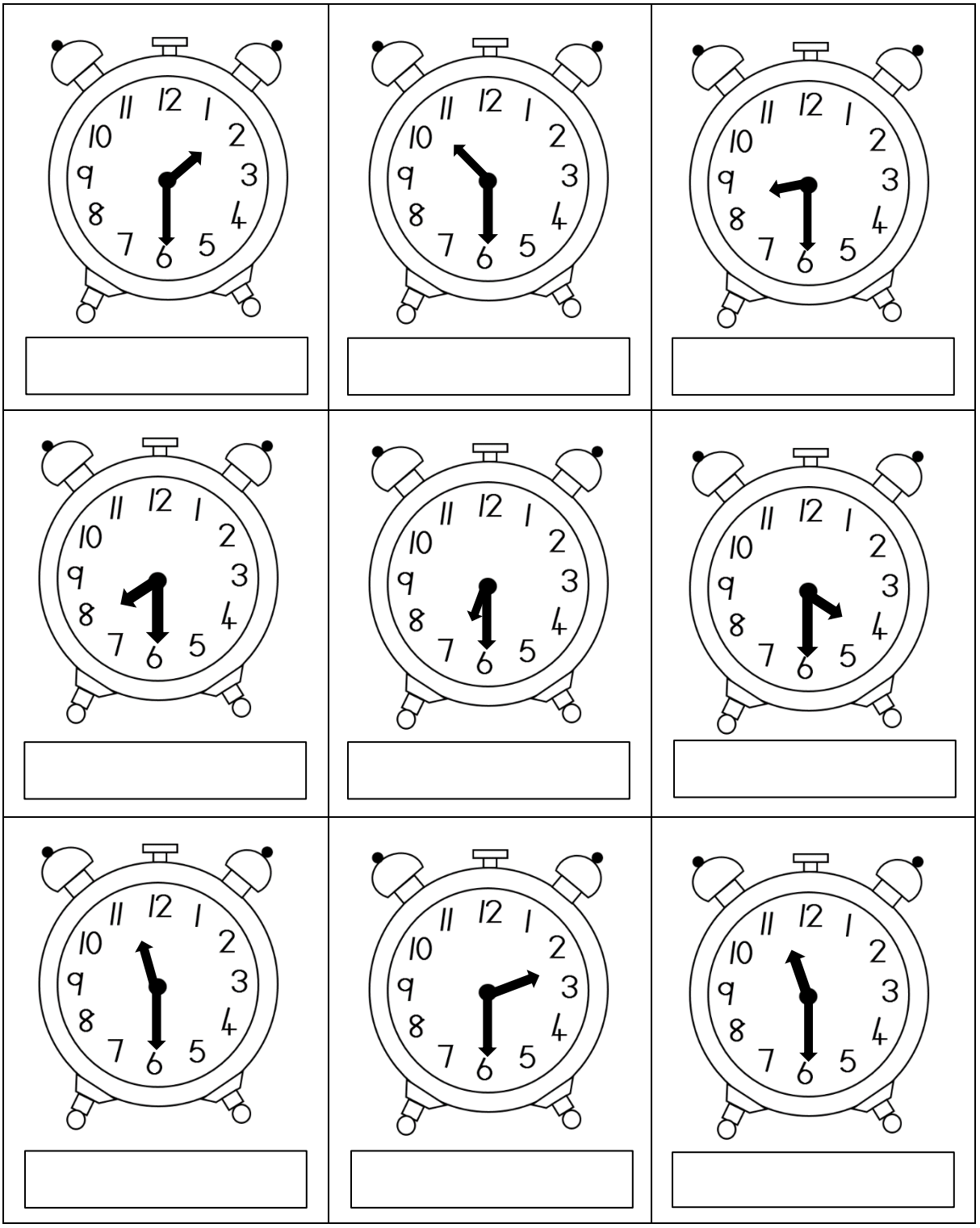

Skryf die tyd van elke horlosie neer.

TYD

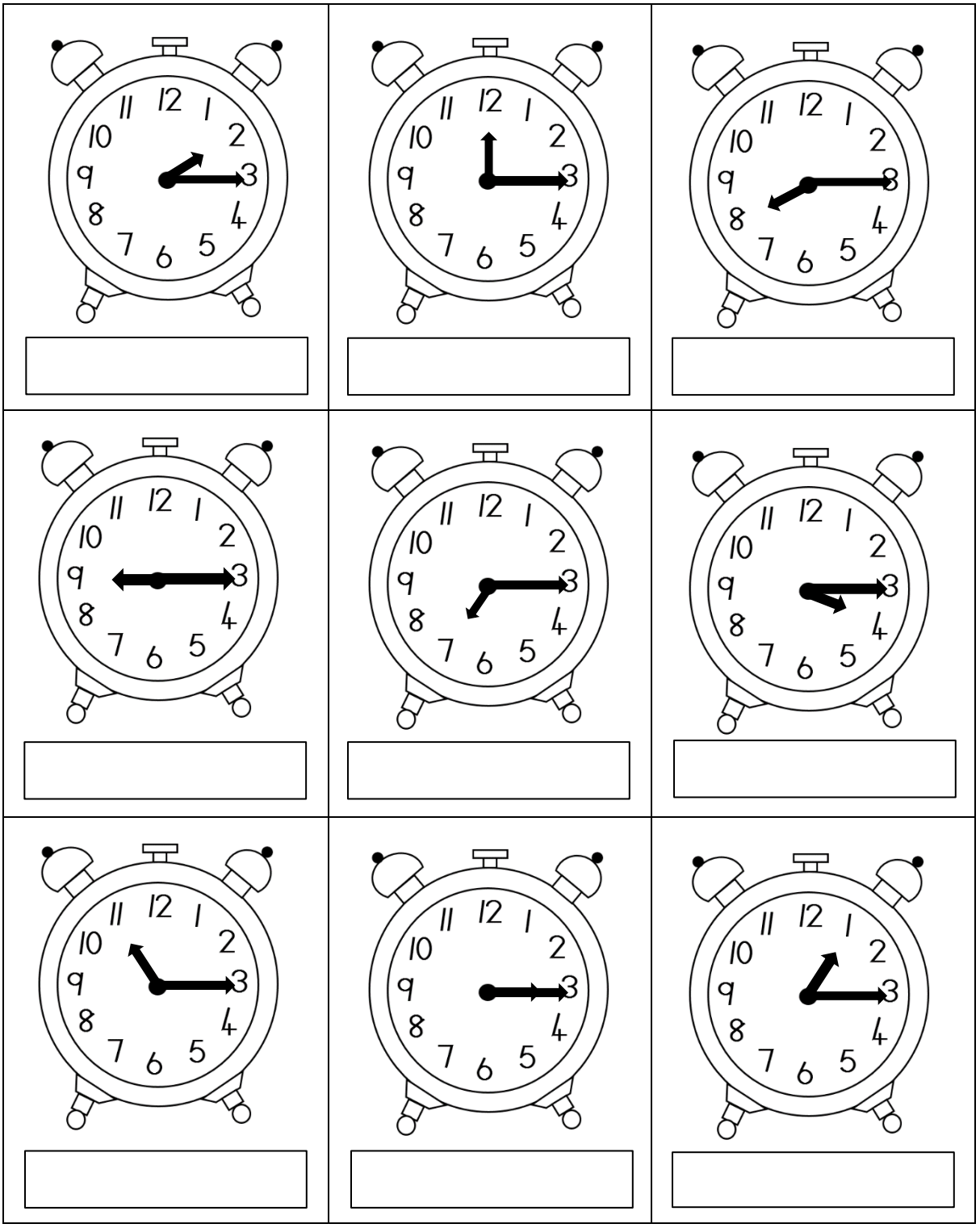

Skryf die tyd van elke horlosie neer.

LENGTE

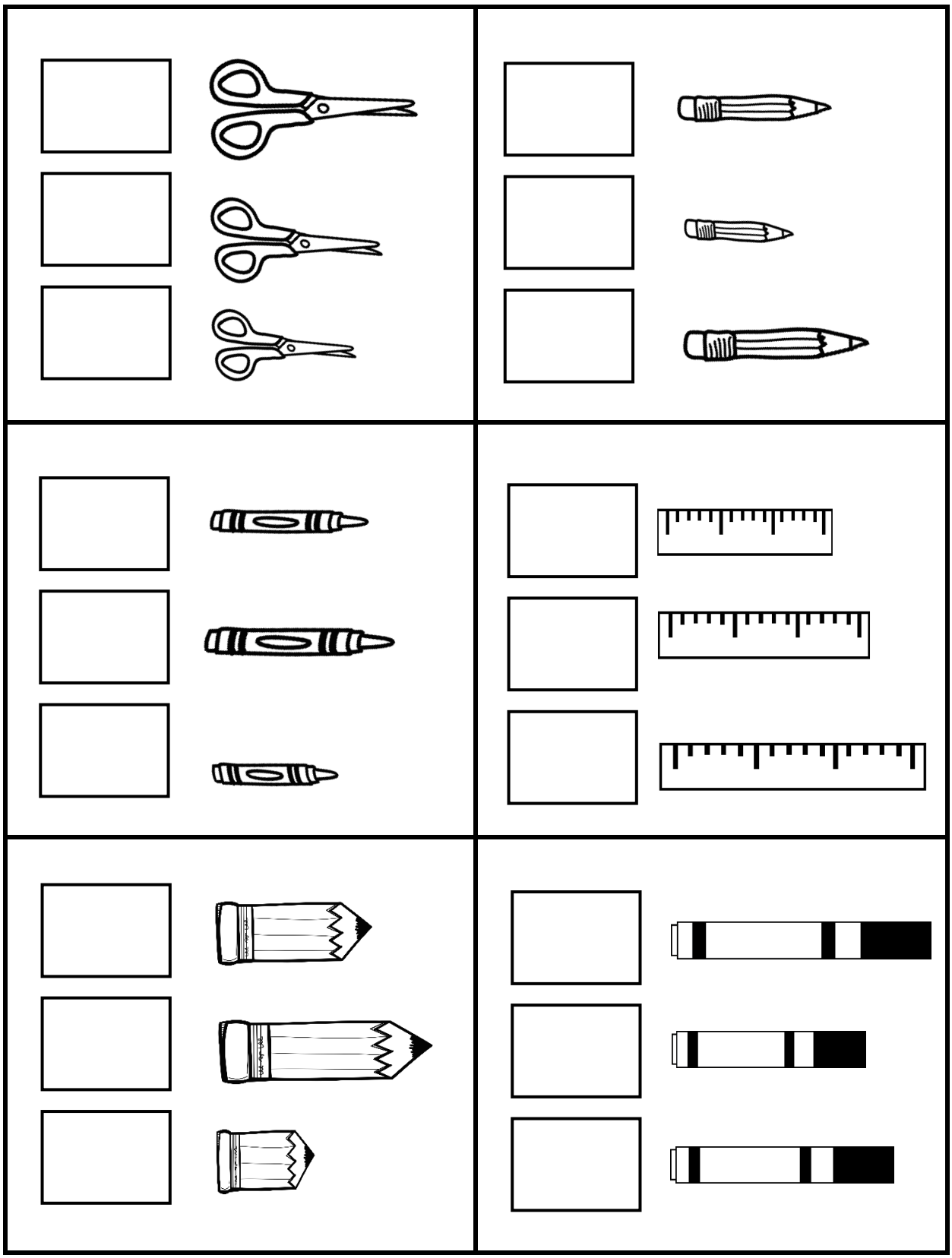

Skryf 1, 2 en 3 in elke blok om die prente te rangskik van die kortste tot die langste.

LENGTE

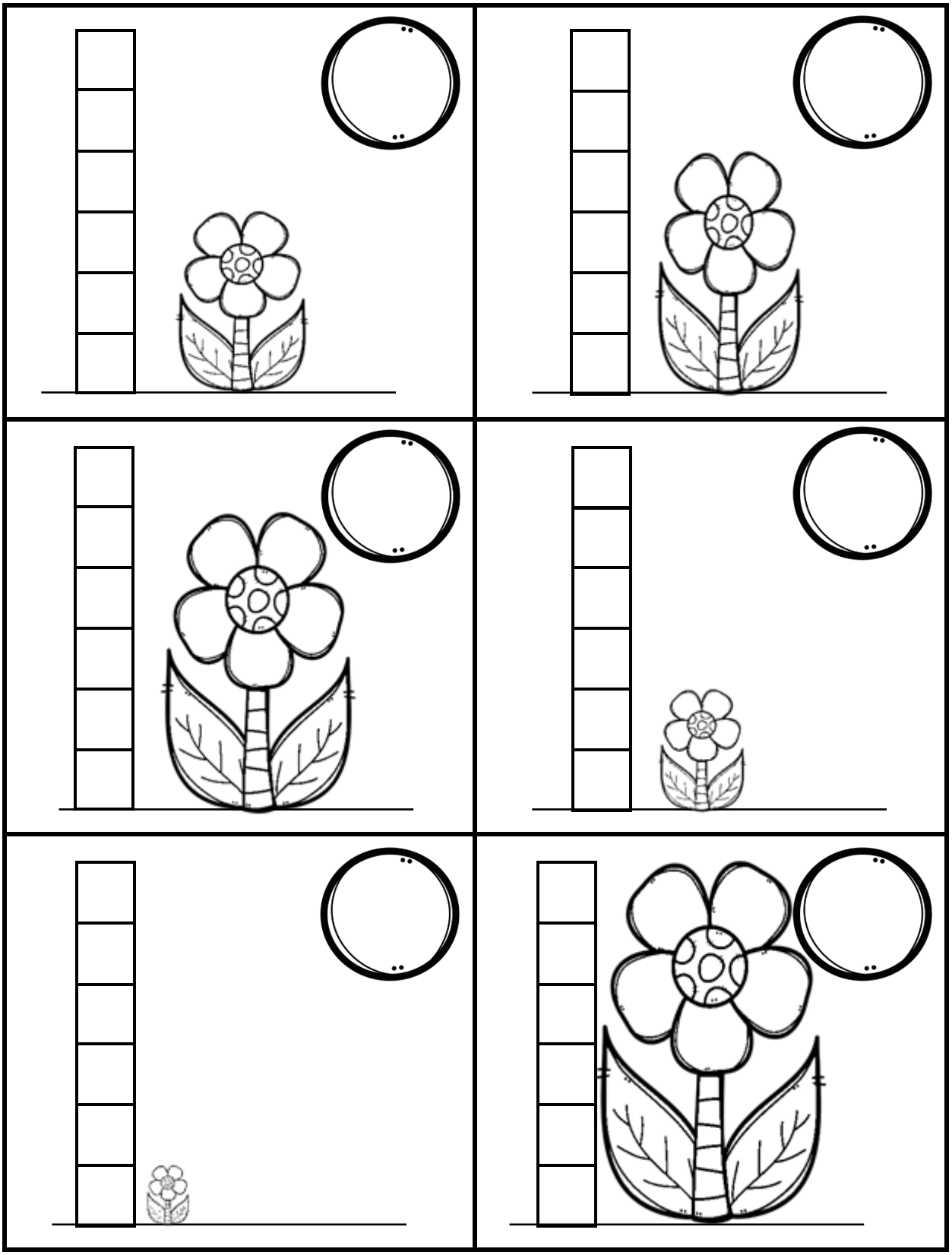

Elke blok is 1 cm lank. Kleur die blokke in om te wys hoe lank die blomme is. Skryf dan hoeveel cm lank die blom is in die sirkel.

Watter een is die SWAARSTE?

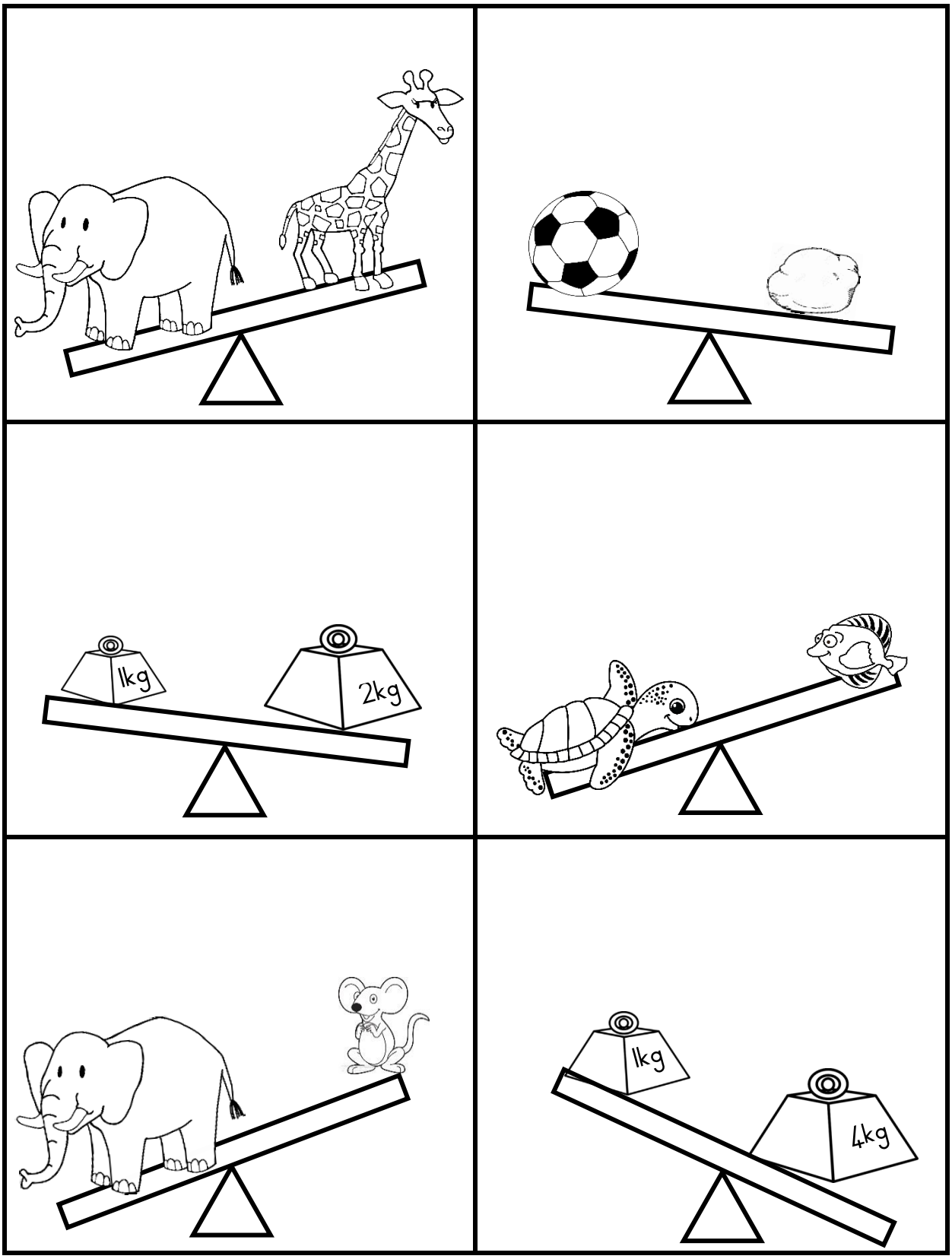

Die diere en voorwerpe is op 'n weegskaal. Kleur die dier of voorwerp in wat die swaarste is.

MASSA

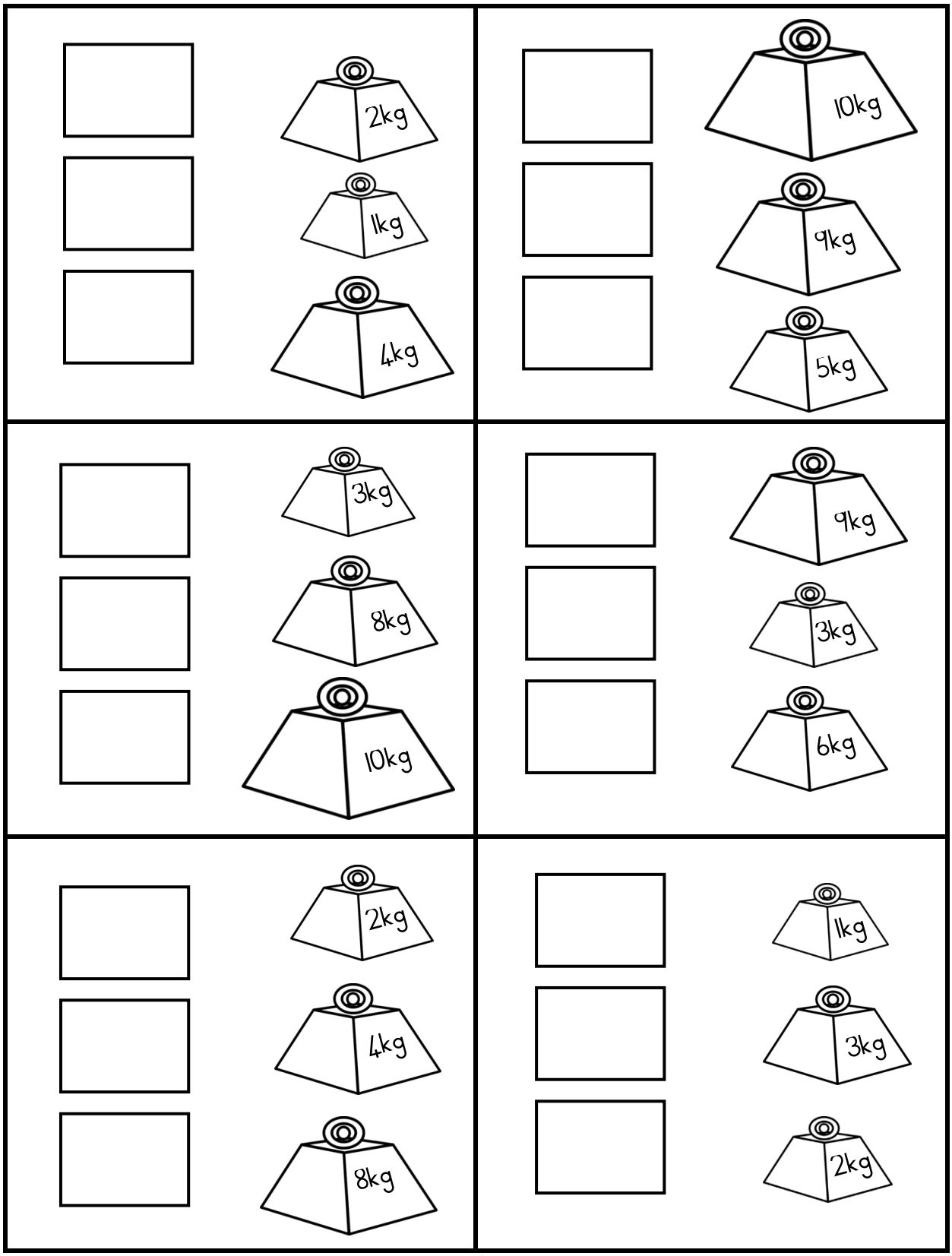

Rangskik die gewigte van die ligste tot die swaarste deur dit 1, 2 of 3 te nommer.

PRENTGRAFIEK

Beantwoord die vrae oor die prentgrafiek.

Ons klas se gunsteling sportsoort	
Rugby	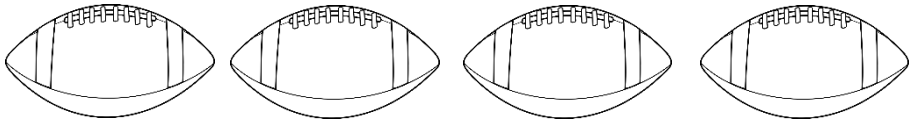
Krieket	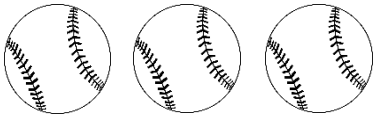
Tennis	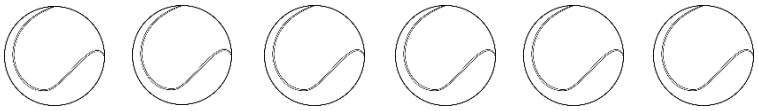
Hokkie	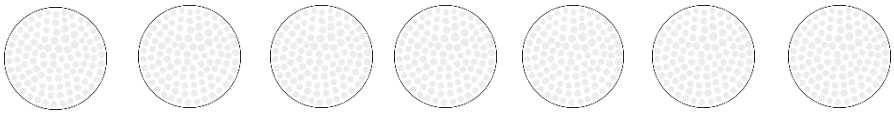

1. Hoe baie kinders hou van elke sport?

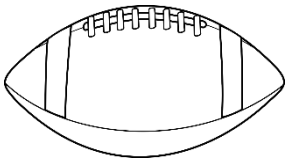 _____ 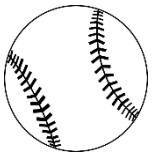 _____

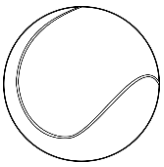 _____ 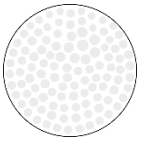 _____

2. Van watter sport hou die klas die meeste? _____

3. Van watter sport hou die klas die minste? _____

4. Hoeveel kinders hou meer van tennis as hokkie?

_____

DATA met seediere

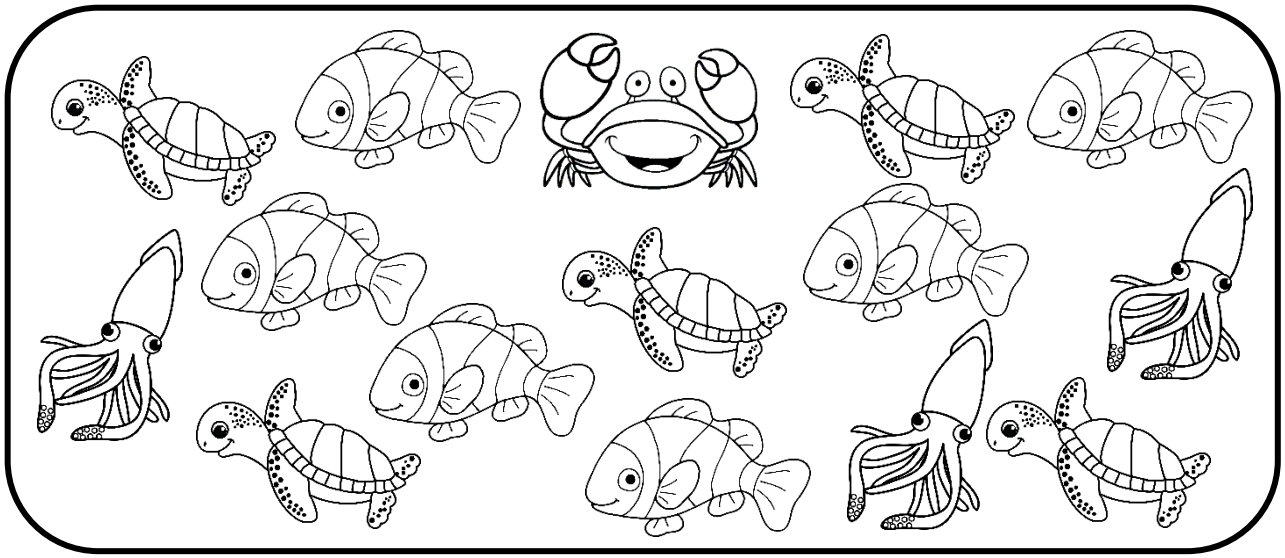

Tel die hoeveelheid van elke seedier en stel dit dan voor op die grafiek.
Beantwoord dan die vrae.

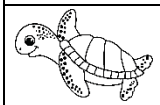	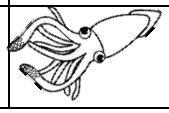	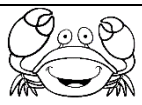	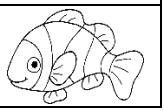

1.

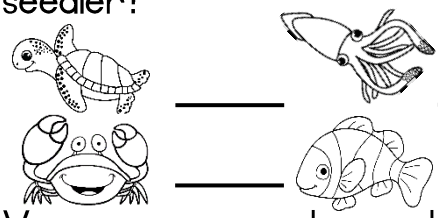

Hoeveel is daar van elke seedier?

2.

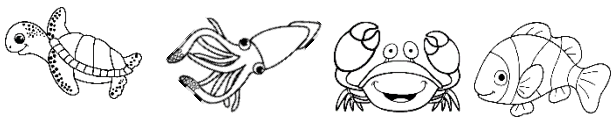

Van watter seedier is daar die meeste? Kleur die regte prent in.

3.

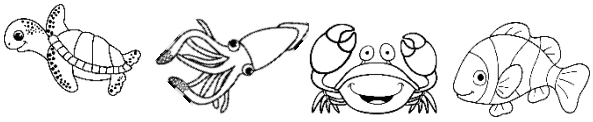

Van watter seedier is daar die minste? Kleur die regte prent in.