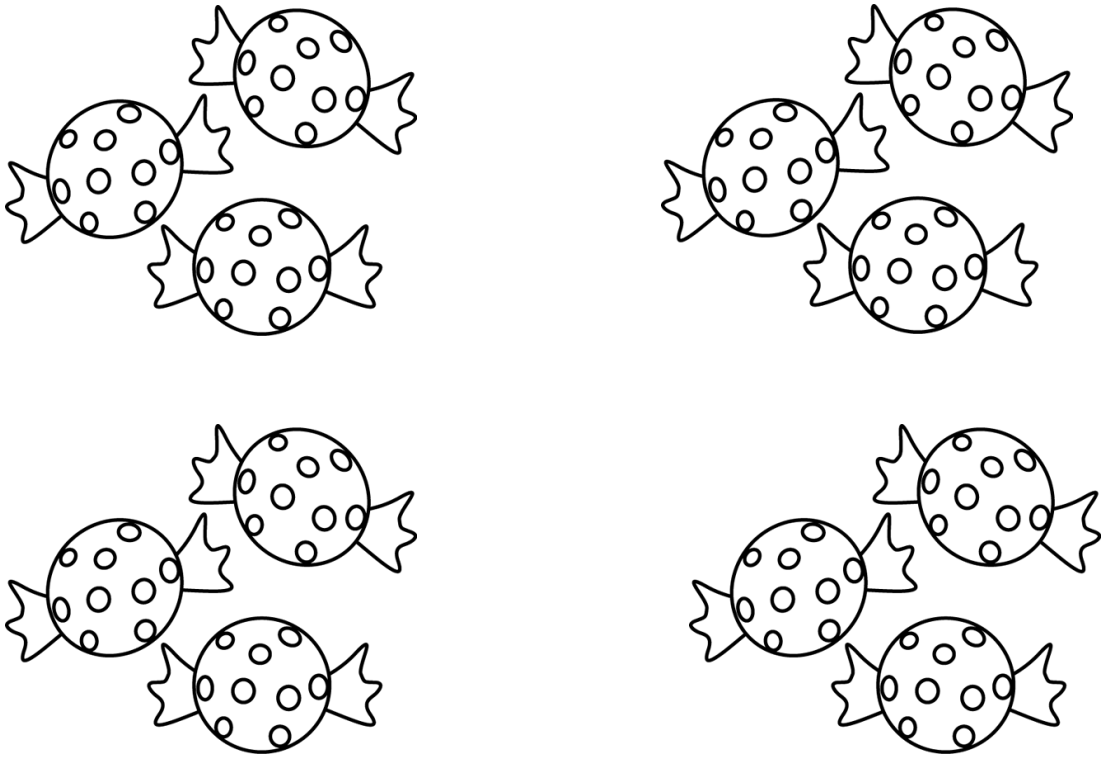

1. Hoeveel groepe lekkers tel jy? _____
2. Het elke groep ewe veel lekkers? _____
3. Hoeveel lekkers is in elke groep? _____
4. Hoeveel lekkers is daar altesaam? _____

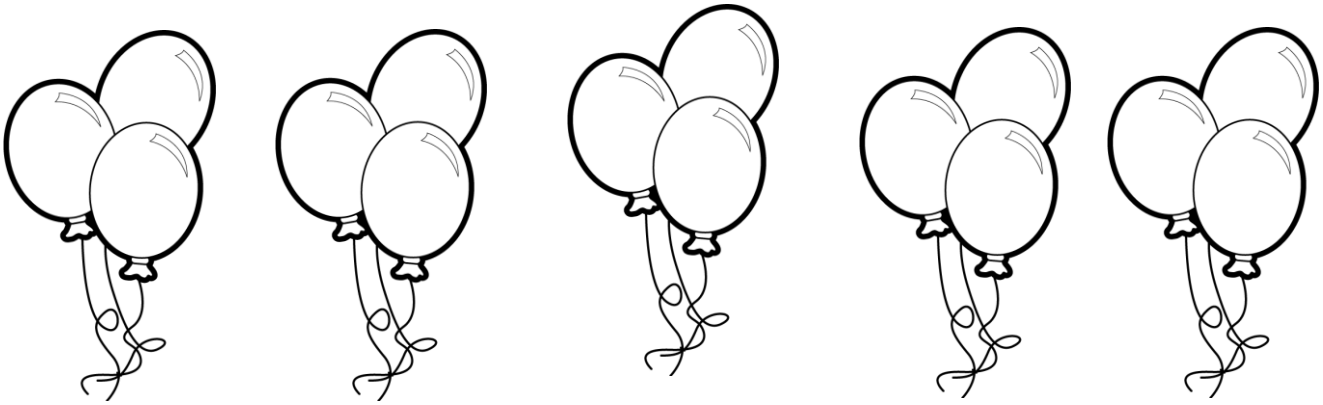

Hoeveel groepe van 3 ballonne tel jy?

Antwoord: _____

Kyk na die prente.

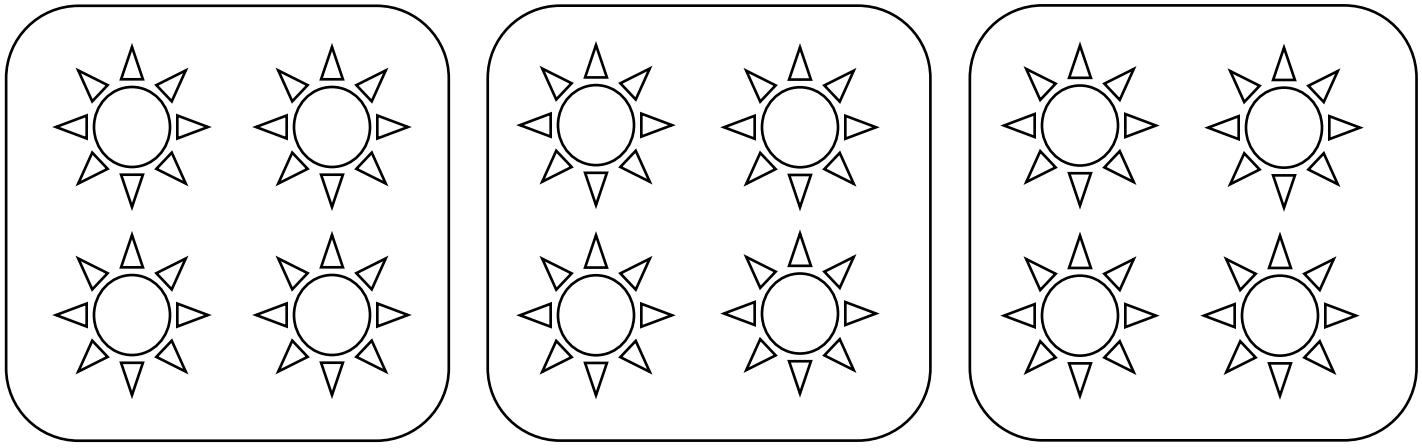

1. Hoeveel groepe tel jy? _____
2. Het elke groep ewe veel prente? _____
3. Hoeveel prente is in elke groep? _____
4. Hoeveel prente is daar altesaam? _____
5. Skryf 'n getalsin: _____ + _____ + _____ = _____

Deel 12 appels in 3 groepe in die sirkels hieronder.

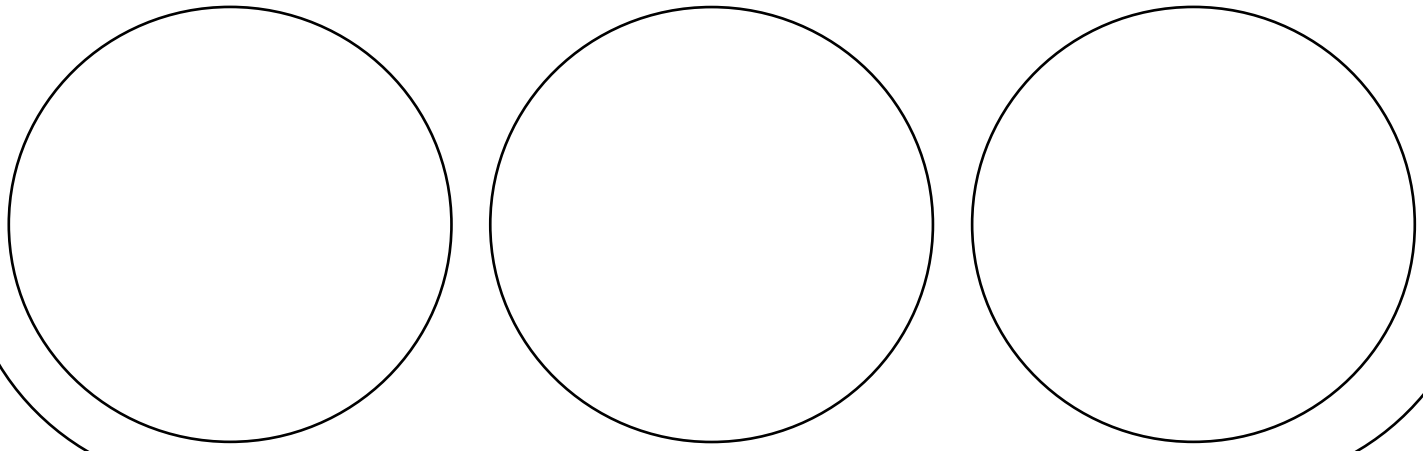

Kyk na die prente.

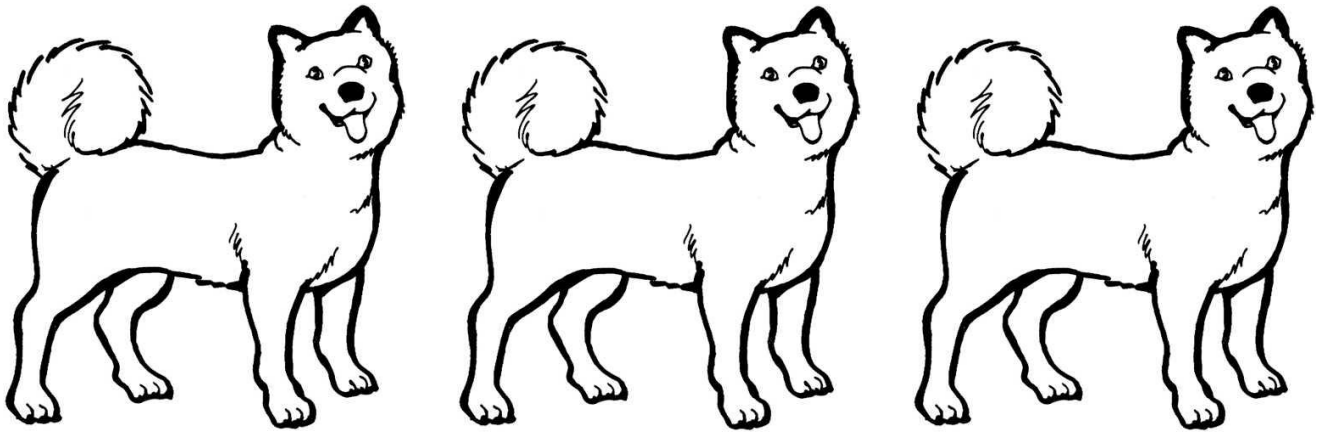

1. Hoeveel bene het elke hond? _____
2. Hoeveel bene het die honde altesaam? _____
3. Skryf 'n getalsin: _____ + _____ + _____ = _____

Verdeel 16 karretjies in vier groepe.

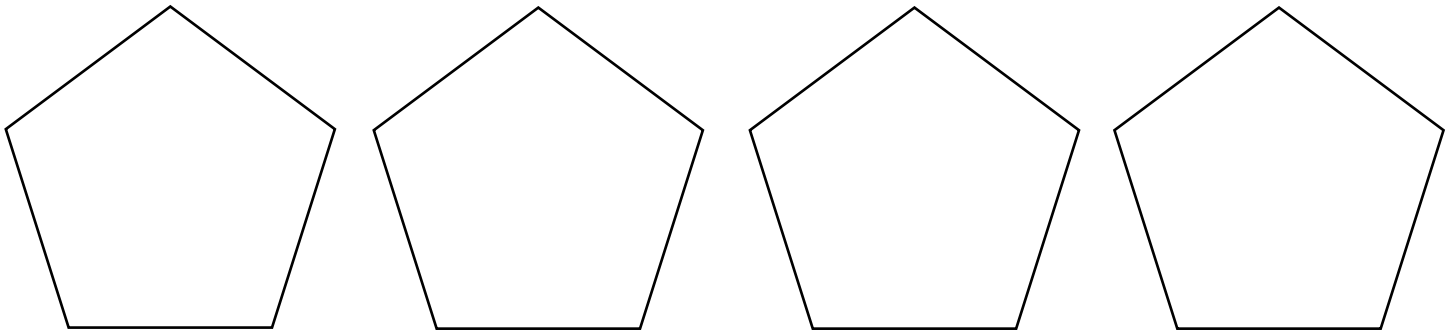

Hoeveel karretjies is in elke groep? _____

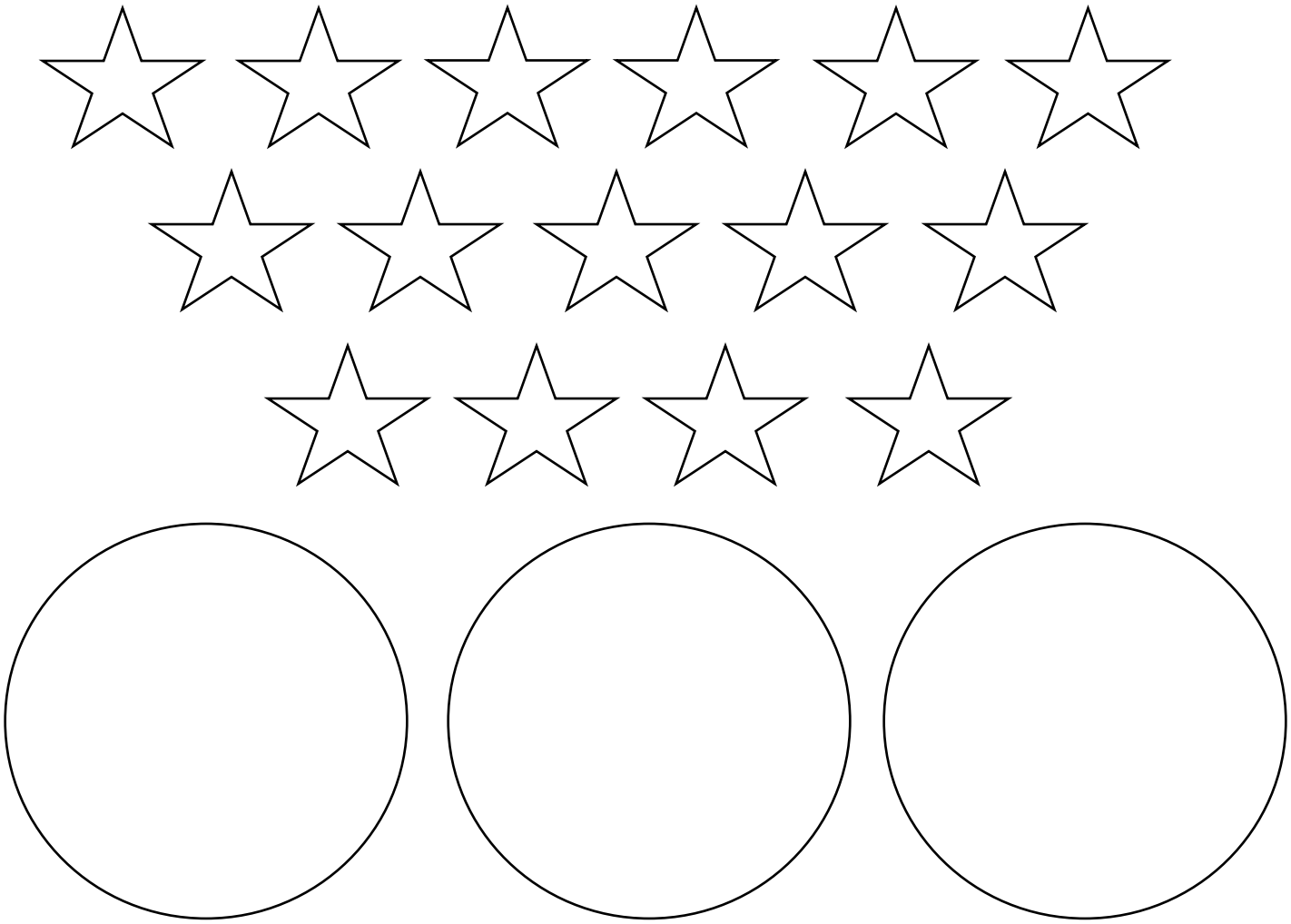

Hier is 15 sterre. Verdeel die sterre in 3 groepe in die sirkels.

1. Hoeveel groepe tel jy? _____
2. Hoeveel sterre is in elke groep? _____
3. Hoeveel sterre is daar altesaam? _____
4. Skryf 'n getalsin: _____ + _____ + _____ = _____

Deel 20 lekkers in vyf groepe.

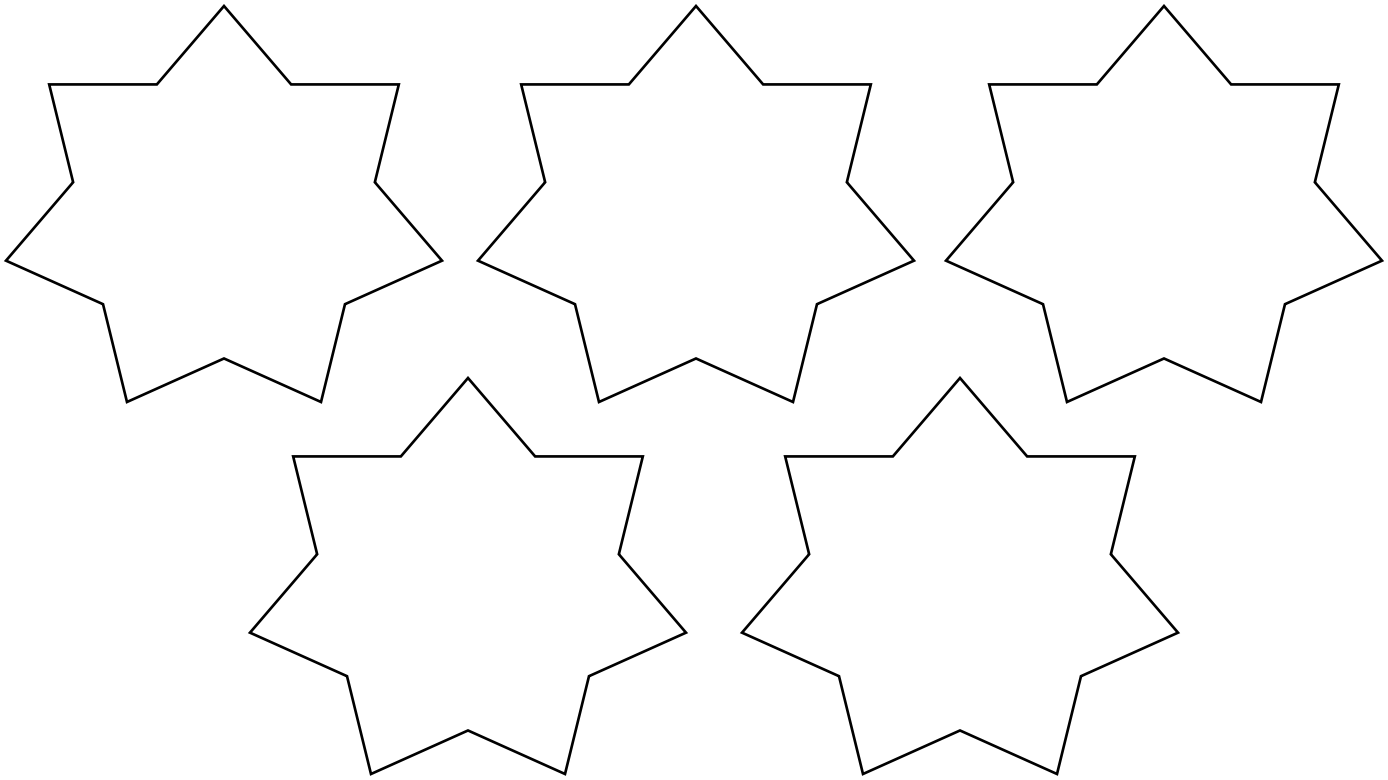

1. Hoeveel groepe tel jy? _____
2. Hoeveel lekkers is in elke groep? _____
3. Hoeveel lekkers is daar altesaam? _____
4. Skryf 'n getalsin: _____ + _____ + _____ = _____

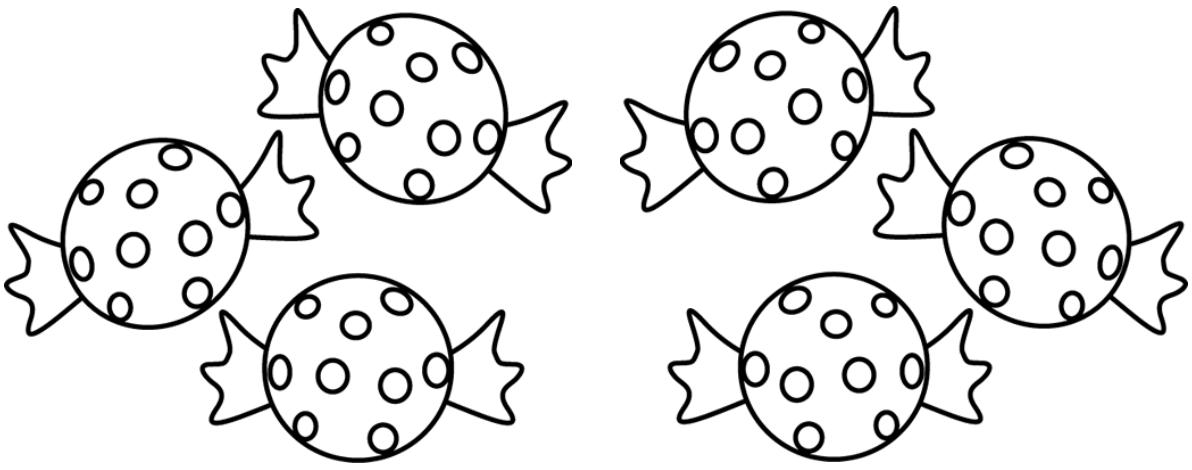

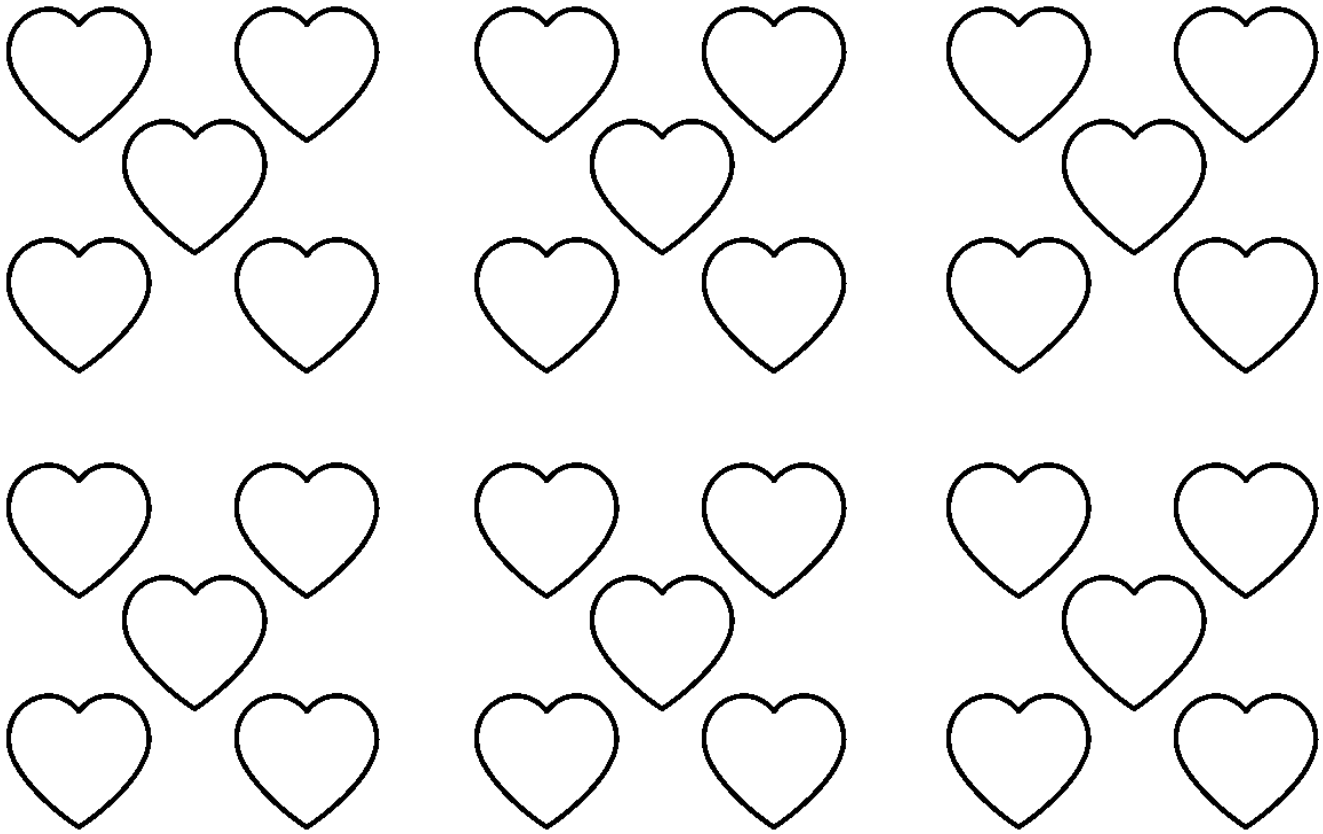

1. Hoeveel groepe van 5 harte is hierbo? _____
2. Skryf 'n getalsin:

_____

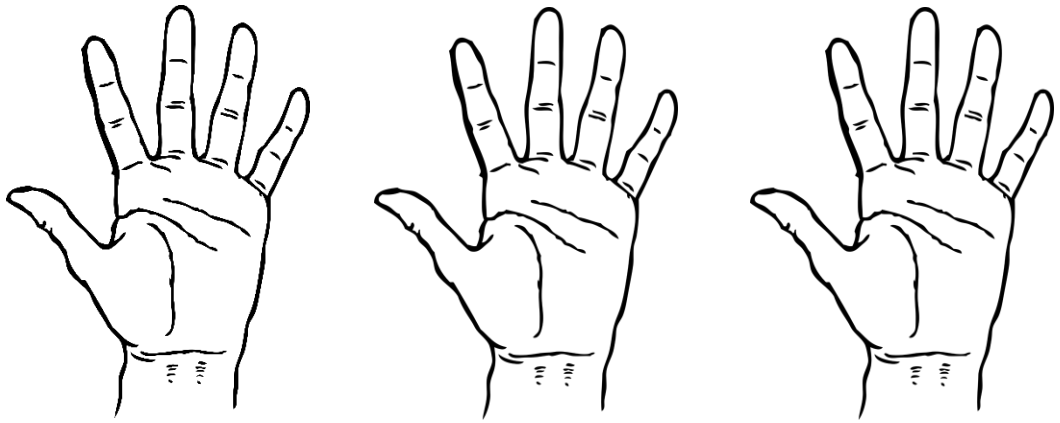

1. Hoeveel vingers is op elke hand? _____
2. Hoeveel groepe van 5 vingers sien jy? _____
3. Skryf 'n getalsin: _____ + _____ + _____ = _____