GRADE 2 MATHEMATICS

Term 3

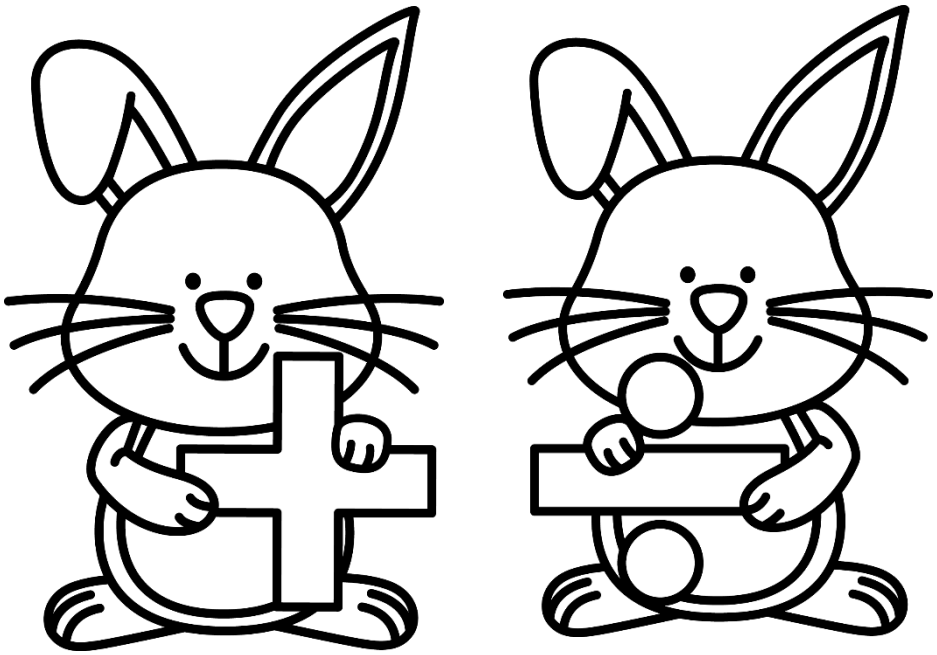

Name:

Counting

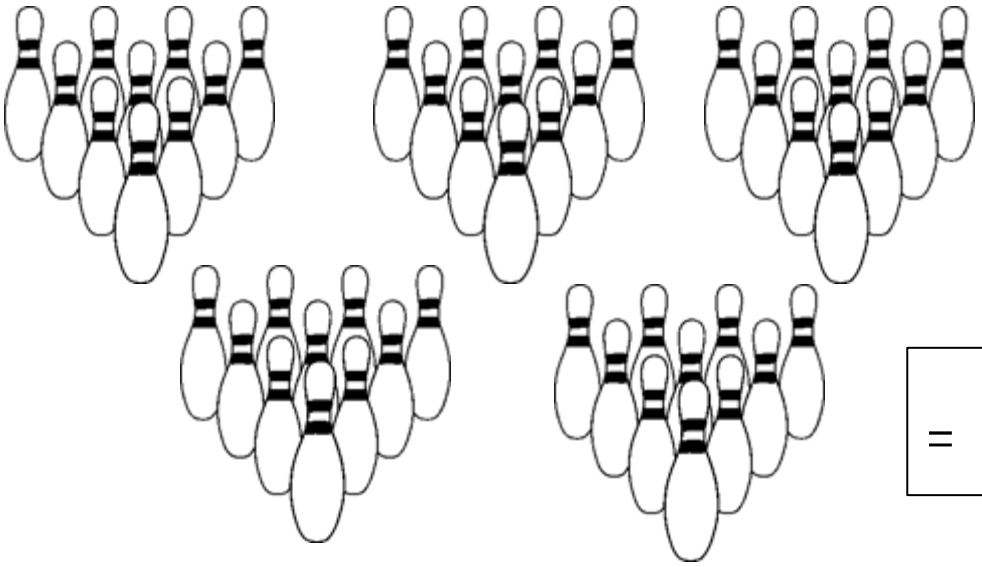

Count the objects and write your answer in the block.

=

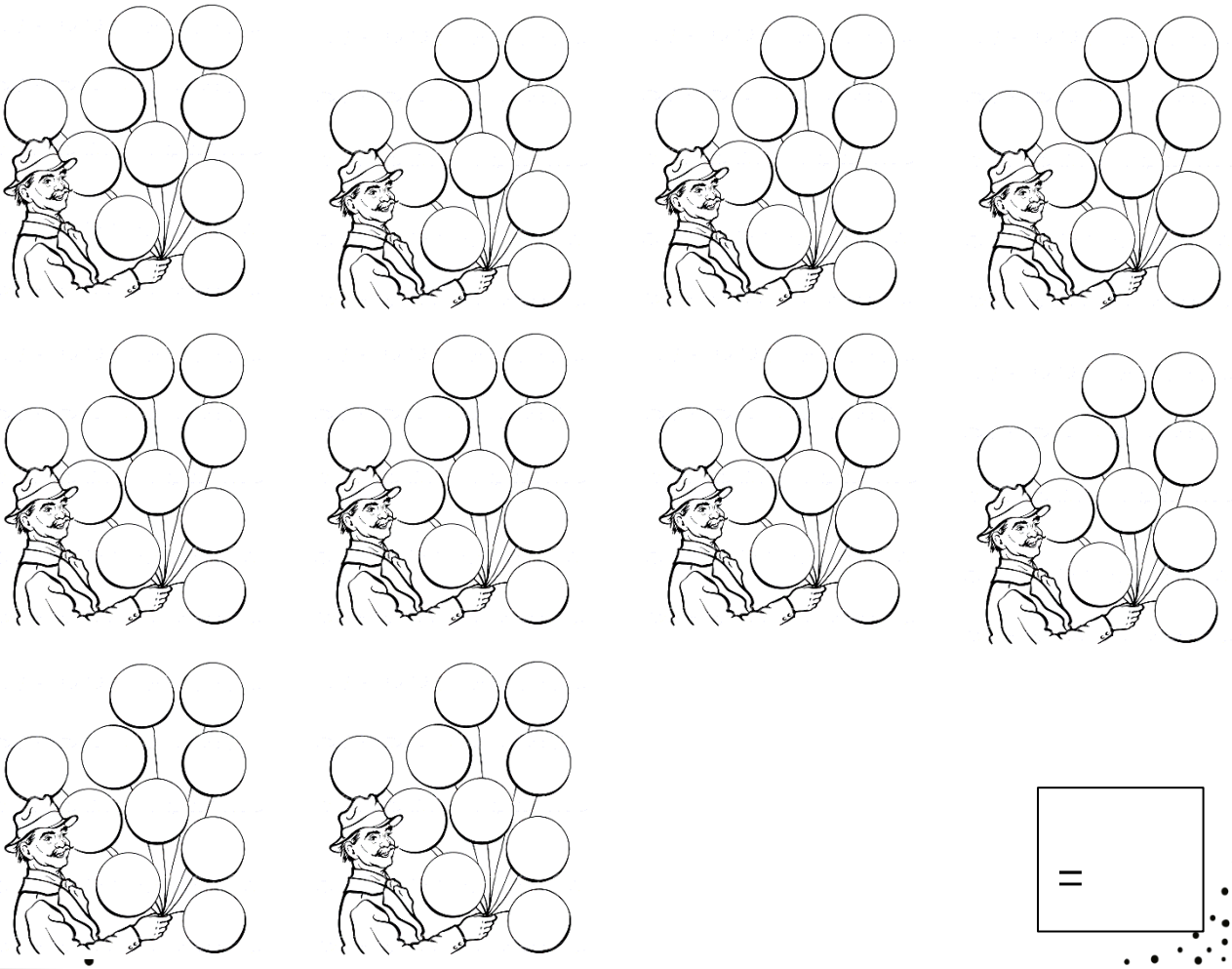

Count how many balloons the man is holding. Count in groups to help you. Write your answer in the block.

=

Counting

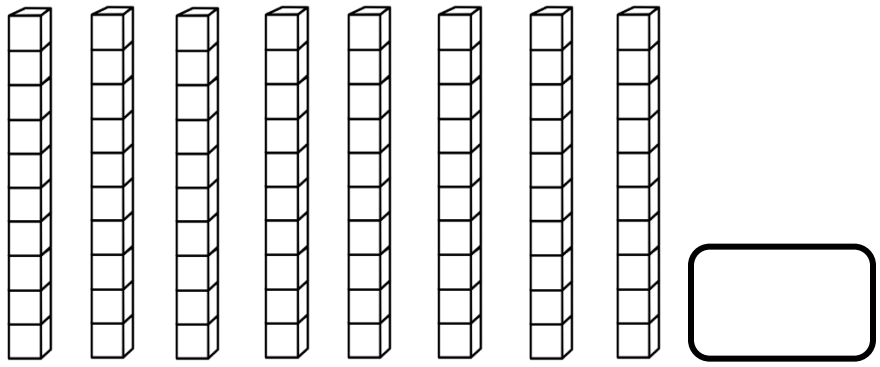

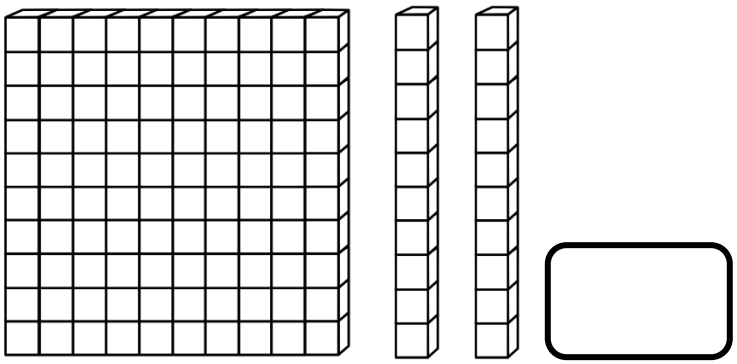

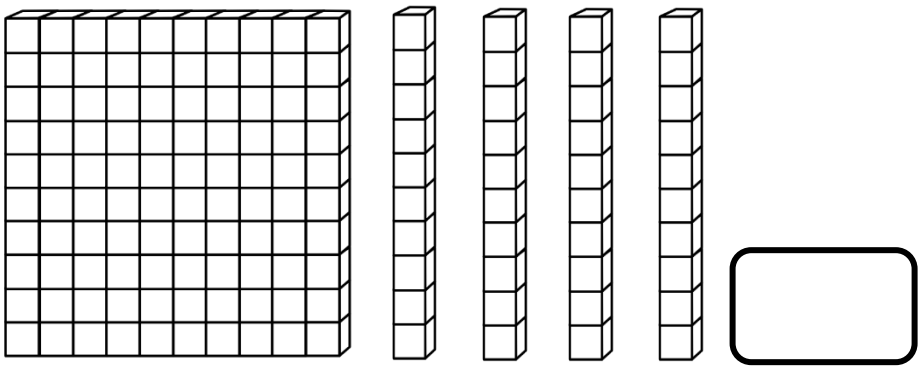

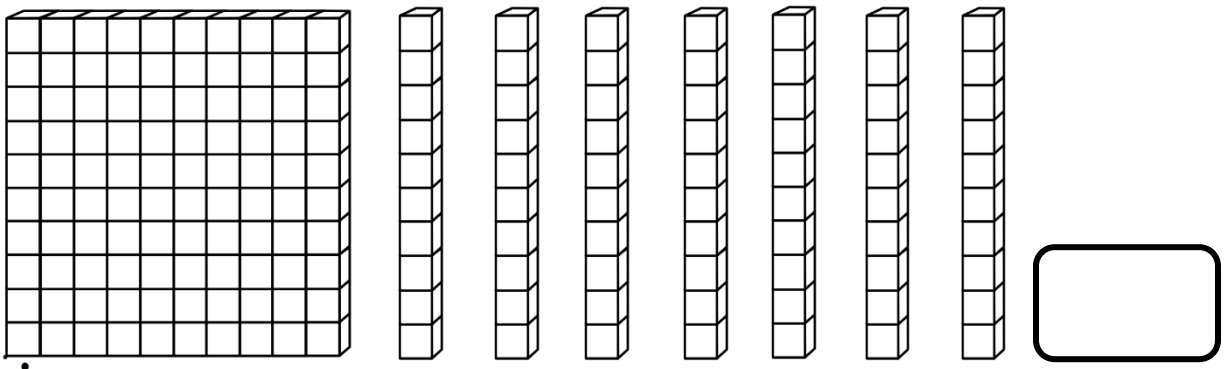

Count how many blocks you see and write your answer in the blocks.

Complete the table

Number name	Number symbol
Seventy two	
	122
Fifty five	
	145
	102
Sixty three	

Complete the table

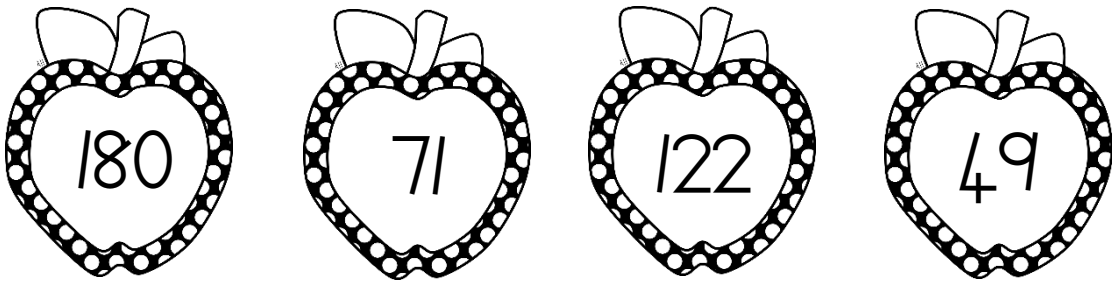

Match the number names with the number symbols. Use a ruler to draw a line.

Seventy one	One hundred and twenty two	Forty nine	One hundred and eighty

Double and half

Double the following numbers.

12

_____

50

_____

15

_____

30

_____

24

_____

Divide the numbers in half.

20	88
22	50
40	100

PREDICT

Predict how many sweets there are in each bag.

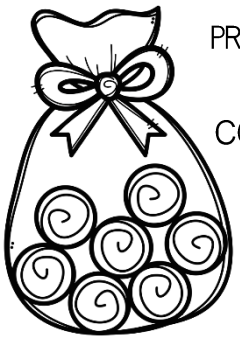

PREDICT ☐

COUNT ☐

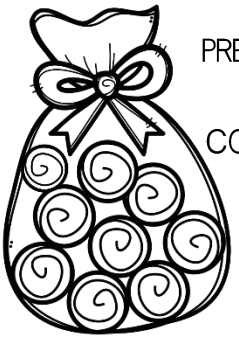

PREDICT ☐

COUNT ☐

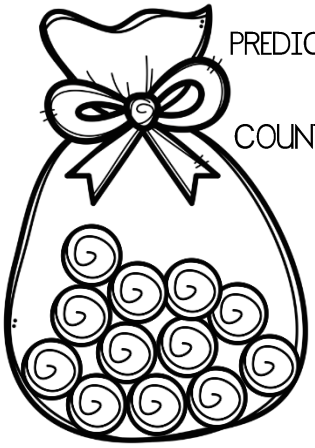

PREDICT ☐

COUNT ☐

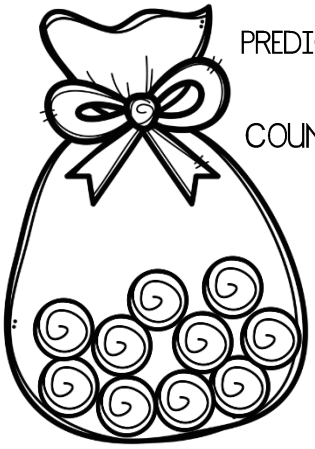

PREDICT ☐

COUNT ☐

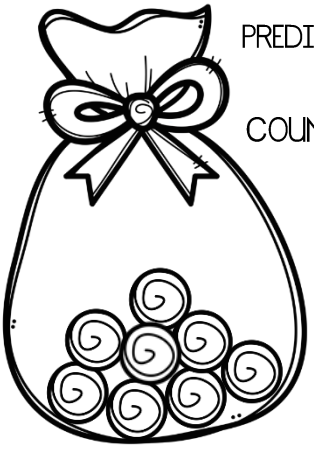

PREDICT ☐

COUNT ☐

Count backward and forward

180	2	52	130
170	12	54	133
	22		136
130		62	

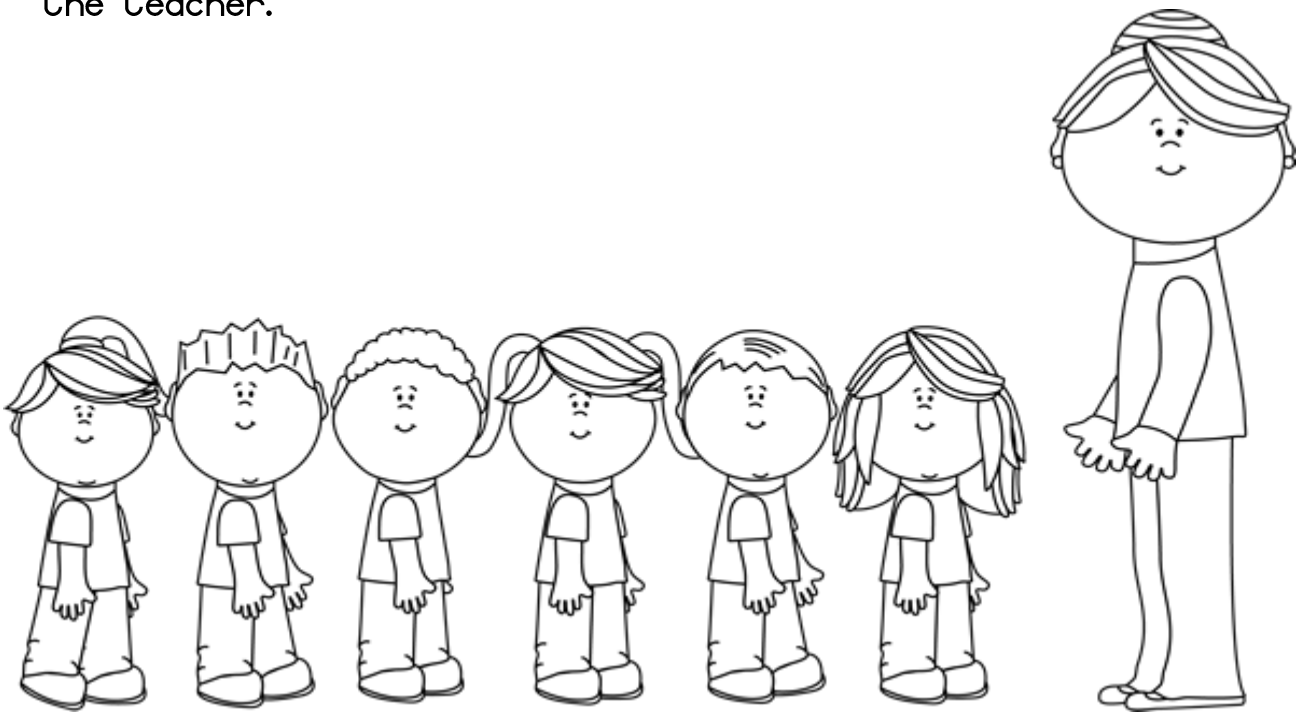

Answer the questions about the children in the row. Start at the teacher.

Lisa Ben Karel Anel Jan Liezl

1.4.1. Wie staan eerste in die ry? _____

1.4.2. Wie staan tweede in die ry? _____

1.4.3. Hoeveelste staan Karel in die ry? _____

1.4.4. Wie staan laaste in die ry? _____

1.4.5. Hoeveel kinders is daar altesaam in die ry? _____

1.4.6. Kleur die vyf de leerder in die ry geel in.

Comparing whole numbers

Fill in your own numbers.

☐ is 1 more than ☐	☐ is 1 less than ☐
☐ is 10 more than ☐	☐ is 10 less than ☐
☐ is 2 more than ☐	☐ is 2 less than ☐
☐ is 3 more than	☐ is 3 less than ☐

Colour in the correct answer.

141 is _____ 114

greater than
less than
equal to

118 is _____ 181

greater than
less than
equal to

89 is _____ 89

greater than
less than
equal to

101 is _____ 110

greater than
less than
equal to

123 is _____ 123

greater than
less than
equal to

75 is _____ 57

greater than
less than
equal to

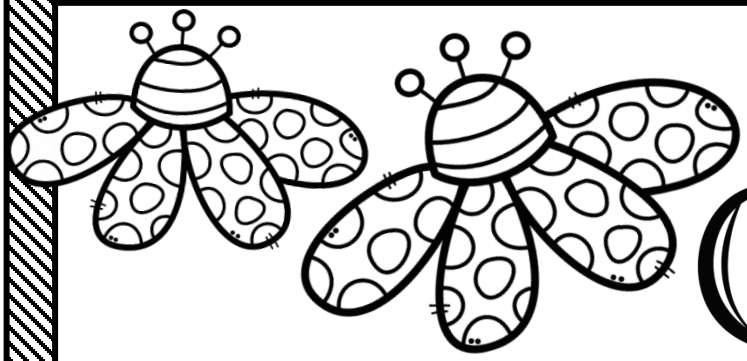

Expanded notation

Write the numbers in expanded notation.

75	=	+
36	=	+
28	=	+
56	=	+
72	=	+
43	=	+
60	=	+
39	=	+
21	=	+

43	=	+
51	=	+
11	=	+
76	=	+
50	=	+
23	=	+
56	=	+
67	=	+
30	=	+

Place value

Write the place value of the underlined numbers.

48 ____

76 ____

32 ____

56 ____

____ 32

61 ____

GROUPS

Groups of 2

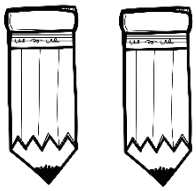

1 group of 2 is ___
2 groups of 2 is ___
3 groups of 2 is ___
4 groups of 2 is ___
5 groups of 2 is ___

Groups of 3

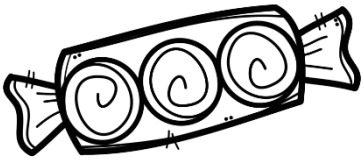

1 group of 3 is ___
2 groups of 3 is ___
3 groups of 3 is ___
4 groups of 3 is ___
5 groups of 2 is ___

Groups of 4

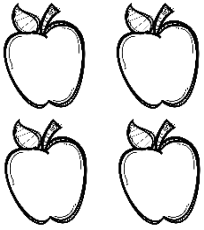

1 group of 4 is ___
2 groups of 4 is ___
3 groups of 4 is ___
4 groups of 4 is ___
5 groups of 4 is ___

Look at the pictures.

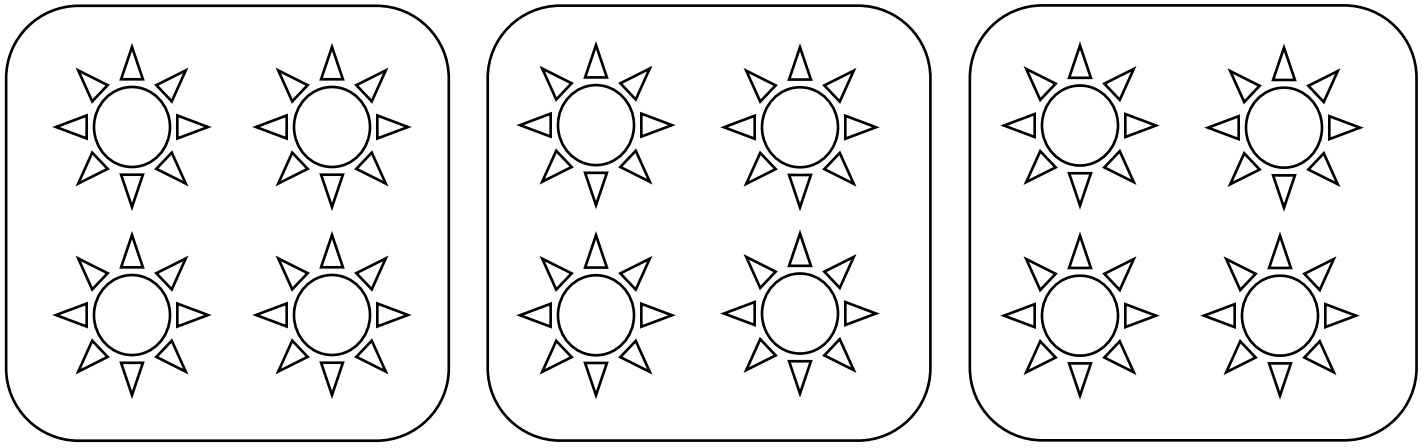

1. How many groups of suns do you count? _____
2. Does each group have the same amount of suns? ____
3. How many suns are in each group? _____
4. How many suns are there altogether? _____
5. Write a number sentence: _____ + _____ + _____ = _____

Divide 12 apples in 3 equal groups in the circles.

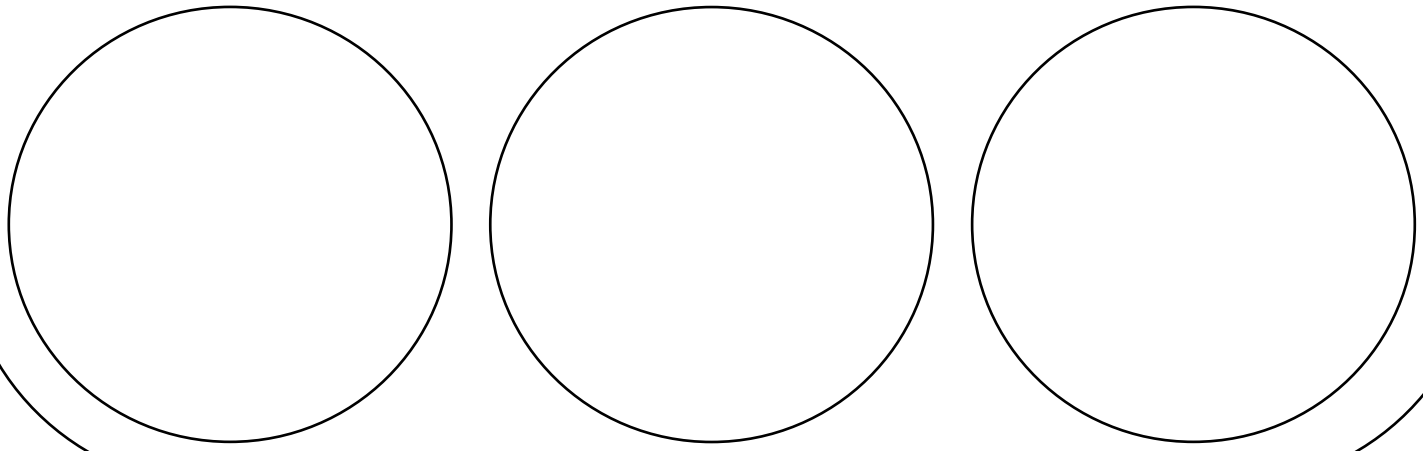

Look at the pictures.

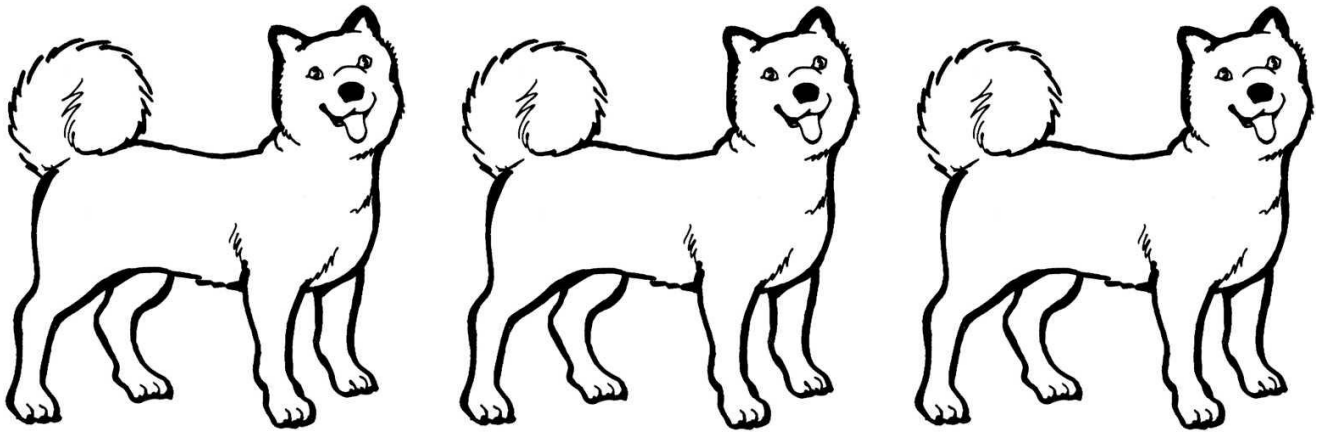

1. How many legs does each dog have? _____
2. How many legs does the dogs have altogether? _____
3. Write a number sentence: _____ + _____ + _____ = _____

Divide 16 cars in 4 groups.

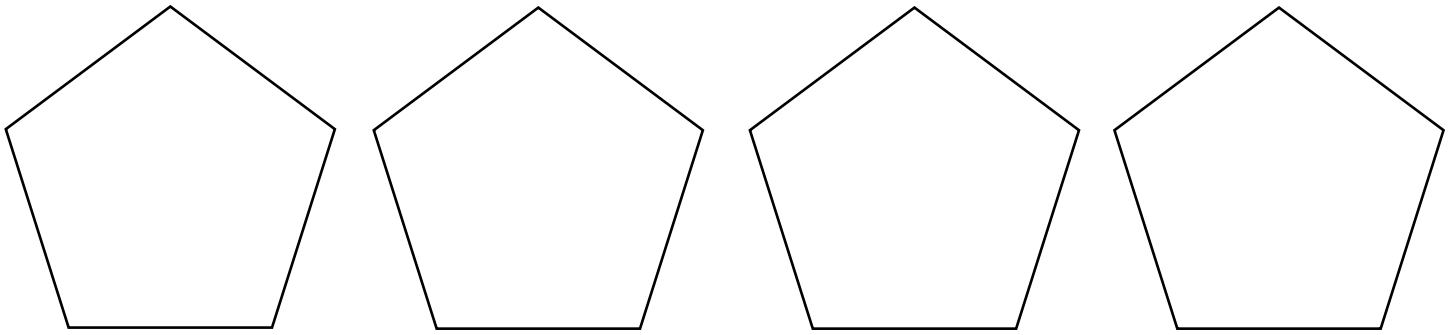

How many cars are in each group? _____

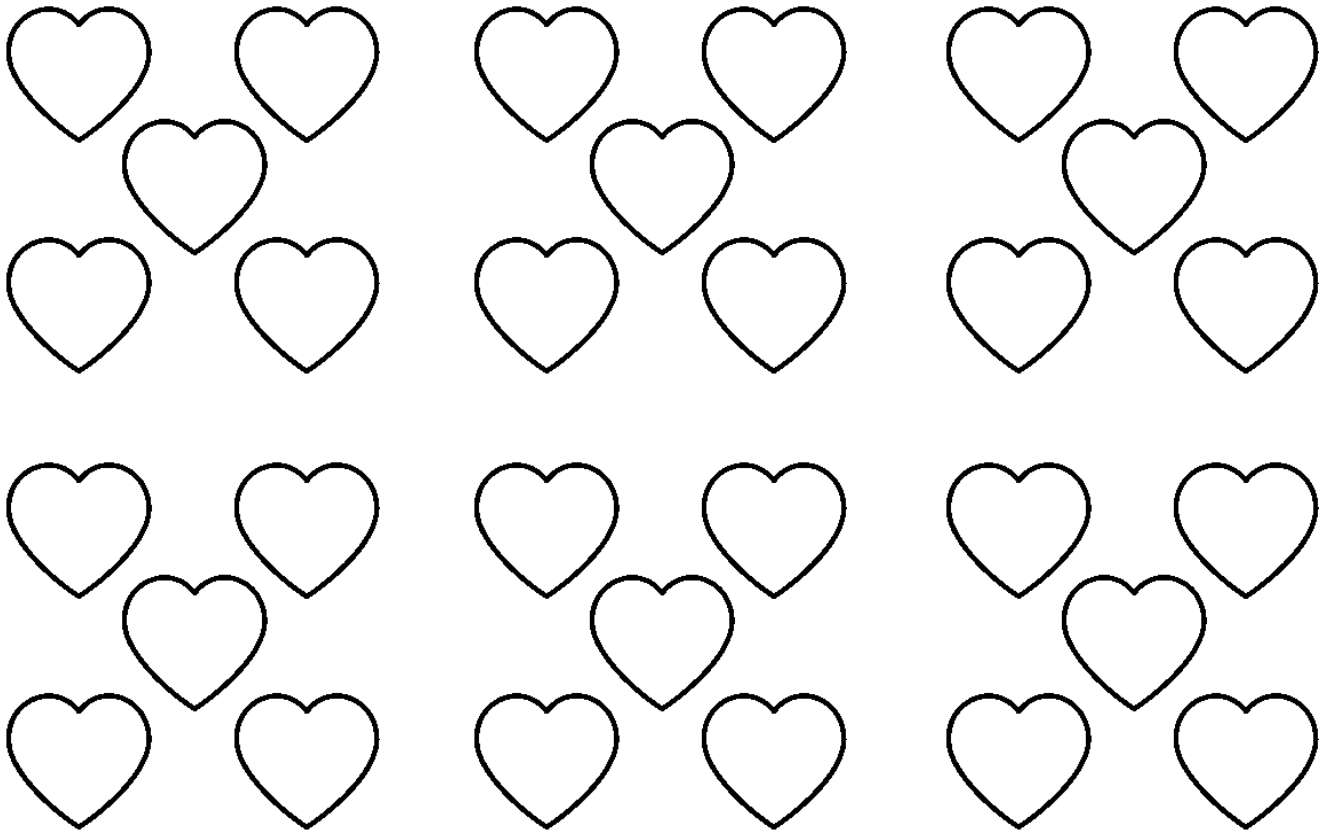

1. How many groups of 5 hearts are there? _____
2. Write a number sentence below:

_____

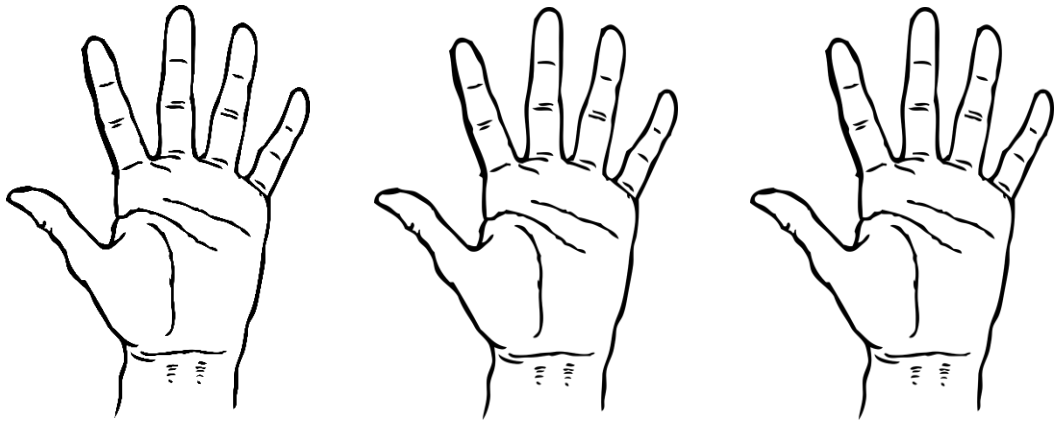

1. How many fingers are on each hand? _____
2. How many groups of 5 do you see? _____
3. Write a number sentence: ____ + ____ + ____ = ____

Fun with sums

Complete the blocks - Addition

13 = 10 + ☐	12 = 9 + ☐
10 + ☐ = 15	5 + ☐ = 11
6 + 6 = ☐	14 = ☐ + 7
18 + 3 = ☐	10 = 5 + ☐

Complete the blocks - Subtraction

15 - 3 = ☐	12 - 9 = ☐
10 - 0 = ☐	15 - ☐ = 10
12 - ☐ = 6	30 - 3 = ☐
60 - 10 = ☐	13 - ☐ = 8

Fun with sums

Adding two-digit numbers by breaking up both numbers

Example:

33 + 36= ☐

33 + 36 = (30 + 3) + (30 + 6)
= (30 + 30) + (3 + 6)
= 60 + 9
= 69

52 + 23

25 + 14

45 + 33

Adding by breaking up one number

Example:

33 + 36= ☐
33 + (30 + 6)
33 + 30 → 63 + 6 = 69

52 + 23

25 + 14

45 + 33

Fun with sums

Subtracting two-digit numbers by breaking up both numbers

Example:

75 - 54 = ☐
75 - 54 = (70 + 7) - (50 + 4)
= (70 - 50) + (7 - 4)
= 20 + 3
= 23

52 - 23

25 - 14

45 - 33

Subtracting by breaking up one number

Example:

75 - 54 = ☐
75 - (50 + 4)
75 - 50 → 27 - 4 = 23

52 - 23

25 - 14

45 - 33

Fun with sums

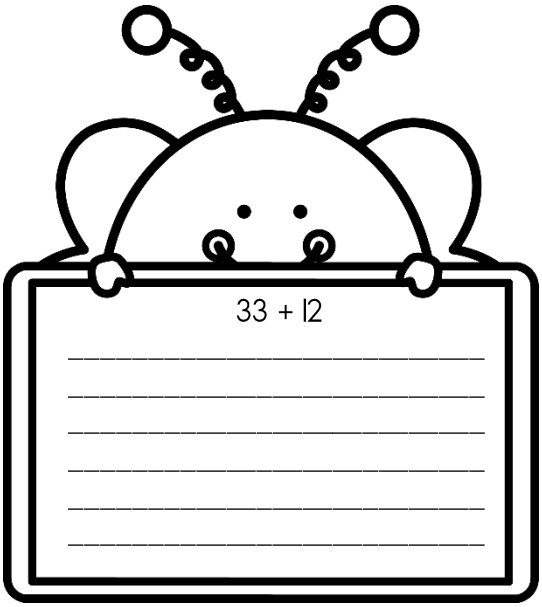

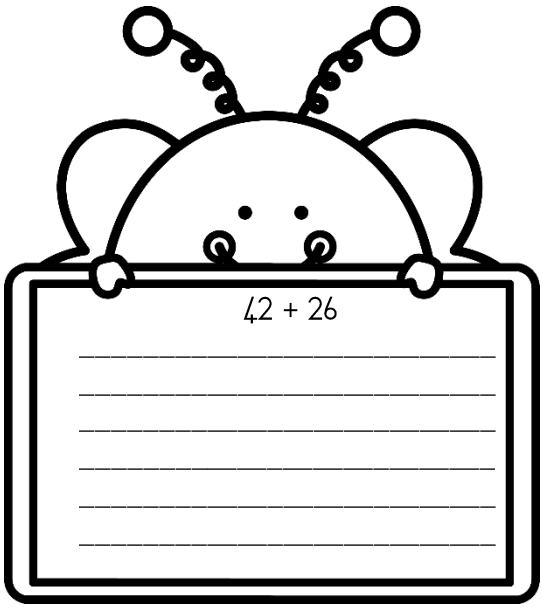

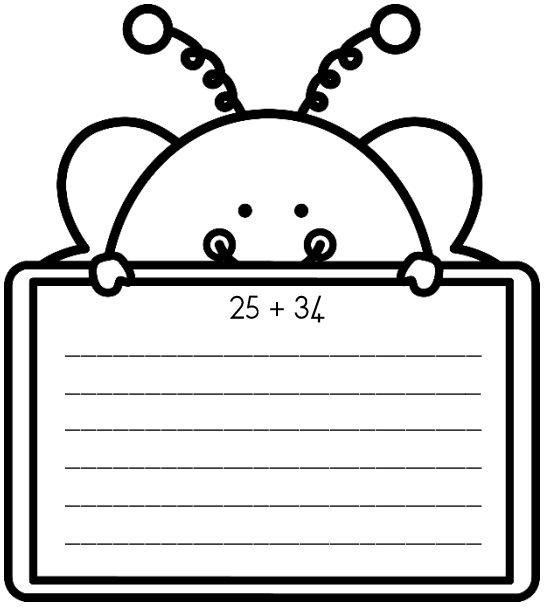

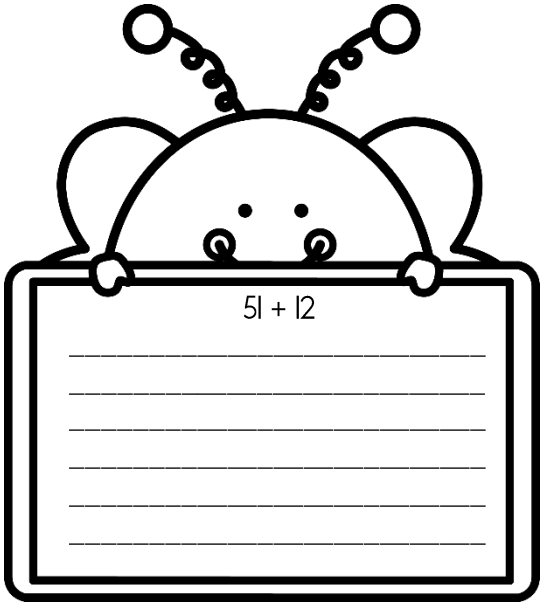

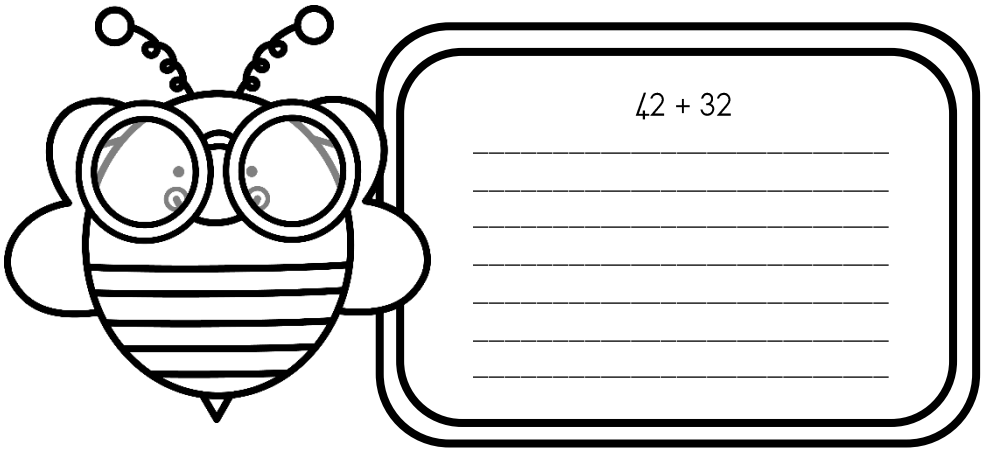

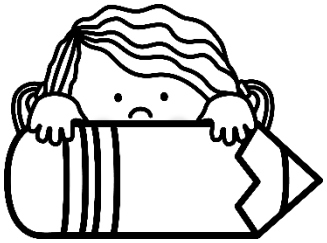

Help the bees to do the sums.

More and less

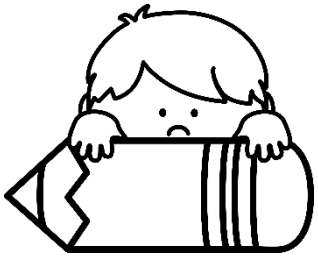

1 less than 45 ____	5 less than 45 ____	3 less than 50 ____
1 more than 69 ____	5 more than 25 ____	3 more than 37 ____
5 less than 36 ____	1 less than 20 ____	5 less than 25 ____
10 more than 30 ____	1 more than 29 ____	10 more than 10 ____
10 less than 70 ____	10 less than 100 ____	3 less than 43 ____
2 more than 28 ____	2 more than 88 ____	2 more than 28 ____
2 less than 40 ____	2 less than 38 ____	2 less than 22 ____

Fractions

Colour in the fractions.

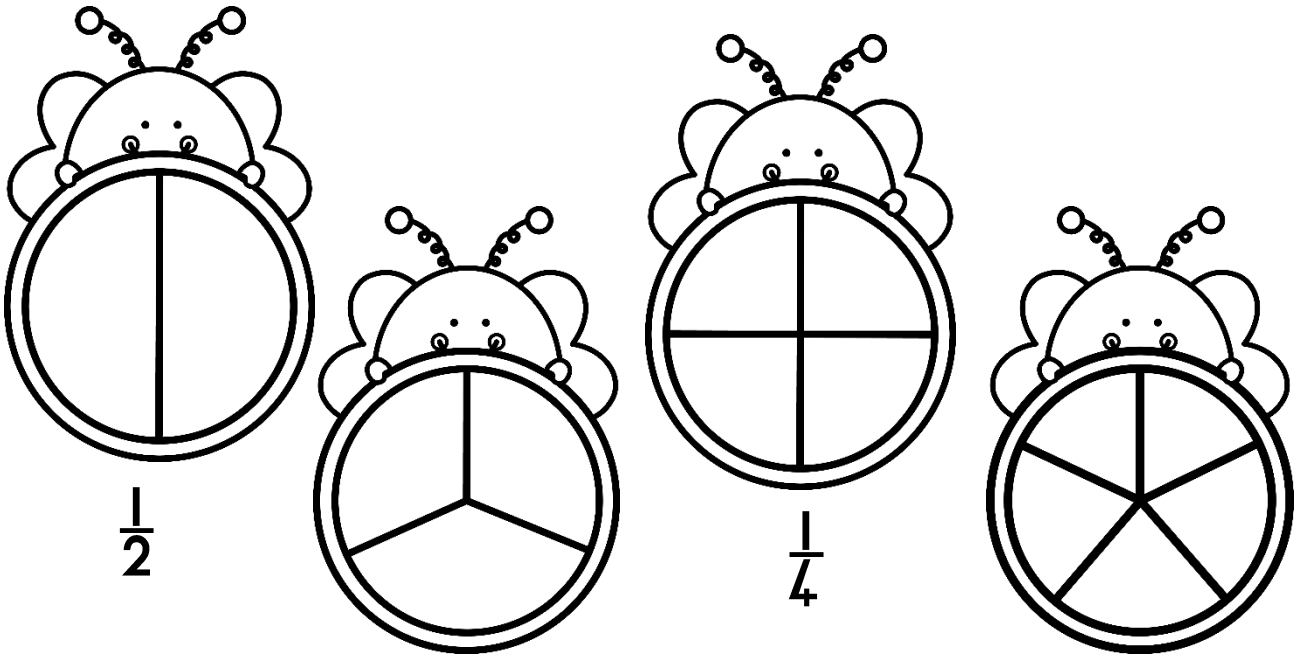

$\frac{1}{2}$ $\frac{2}{3}$ $\frac{1}{4}$ $\frac{3}{5}$

Draw my hands!

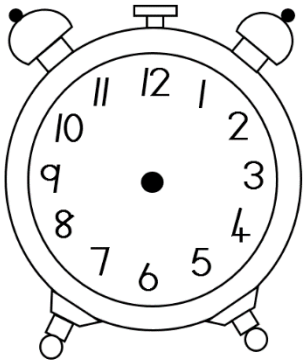

one o'clock

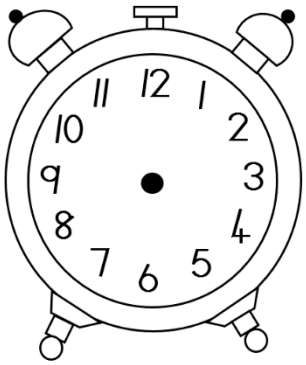

six o'clock

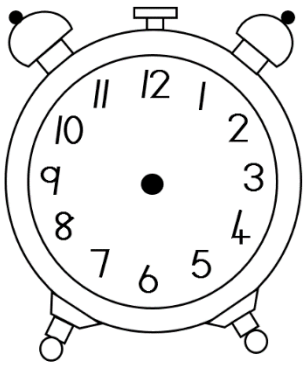

seven o'clock

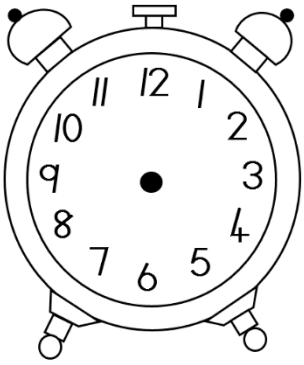

nine o'clock

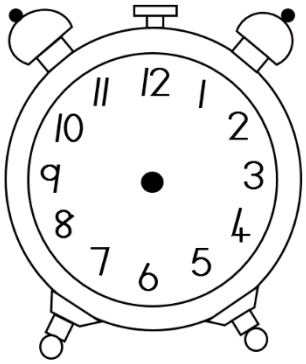

eleven o'clock

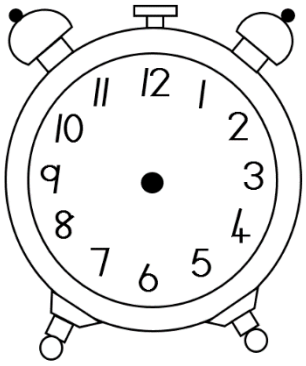

ten o'clock

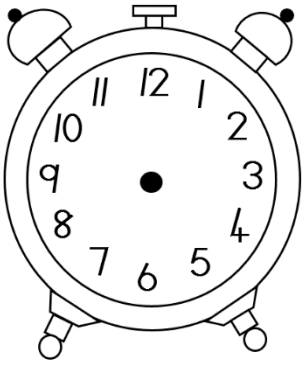

two o'clock

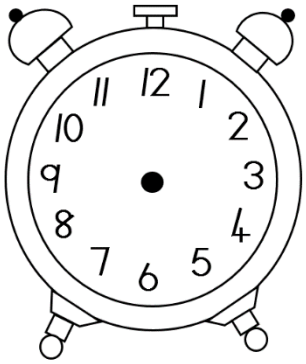

four o'clock

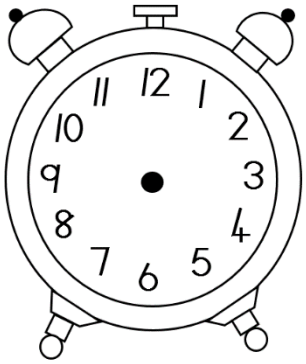

five o'clock

How late is it?

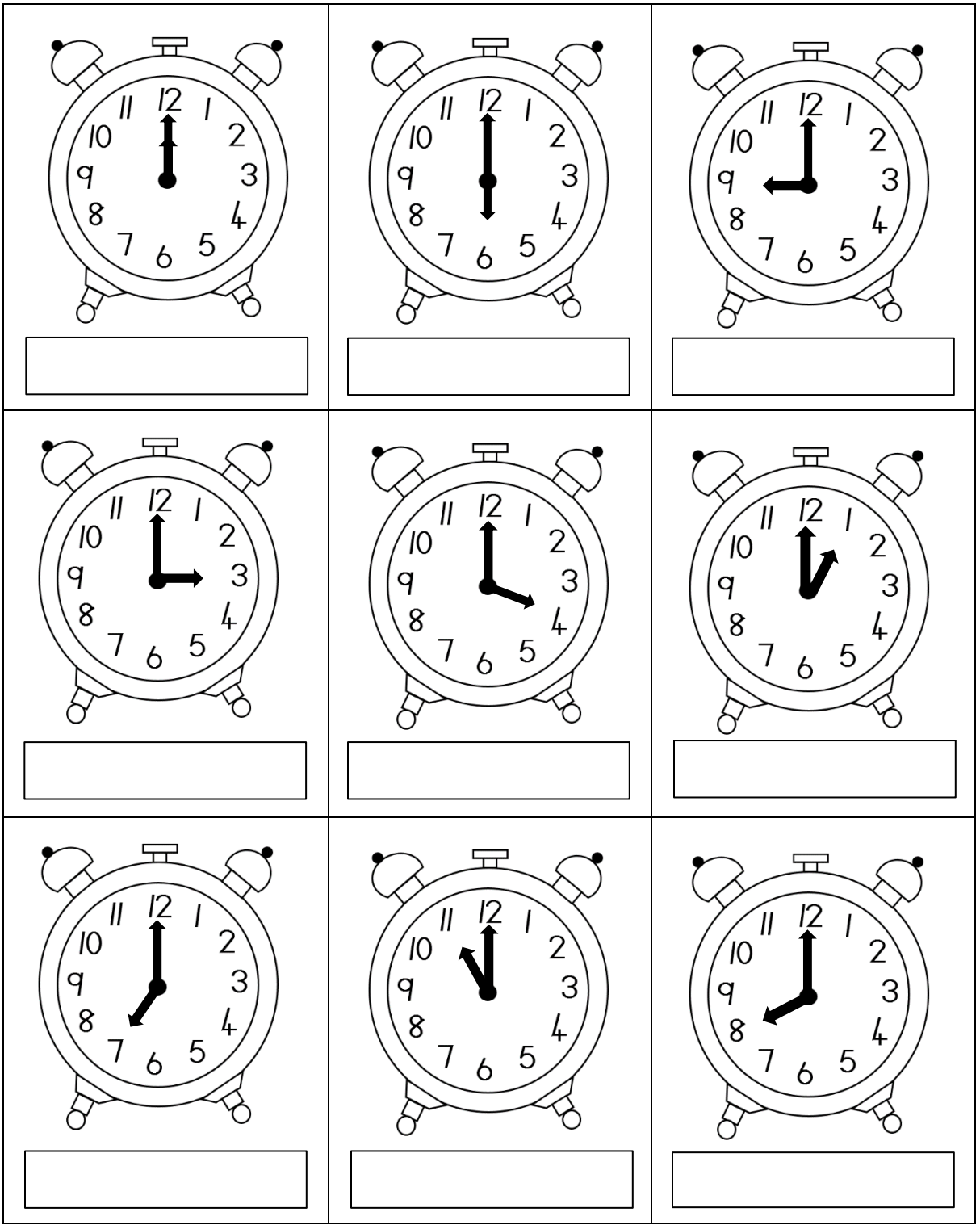

Draw my hands!

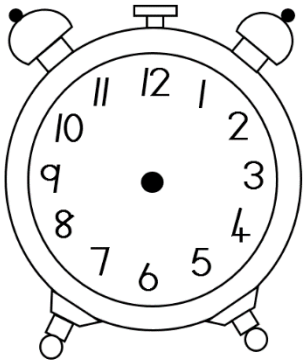

Half past three

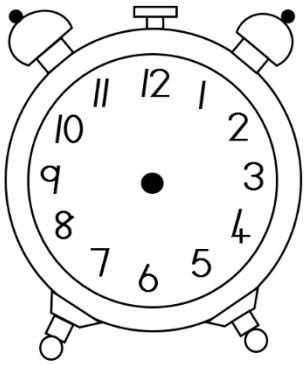

Half past eight

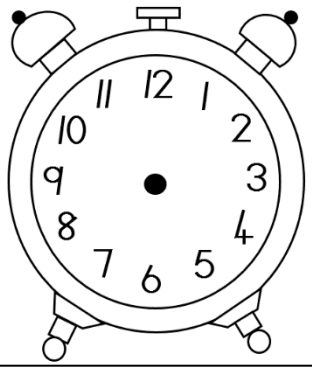

Half past nine

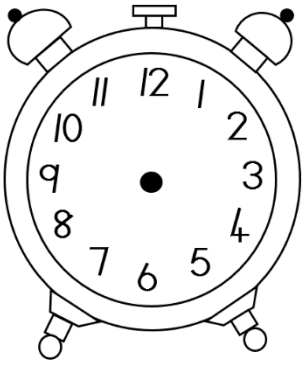

Half past four

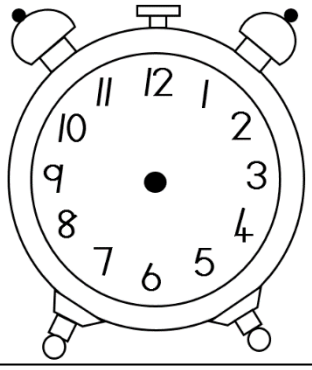

Half past two

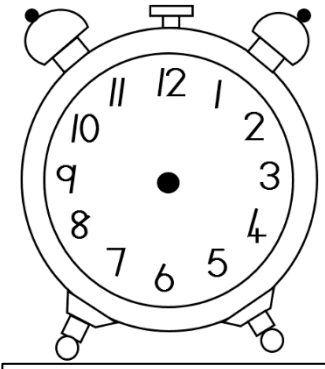

Half past seven

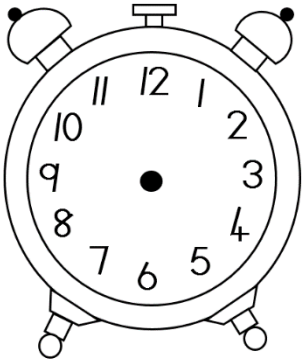

Half past one

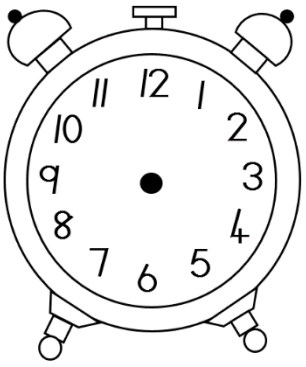

Half past six

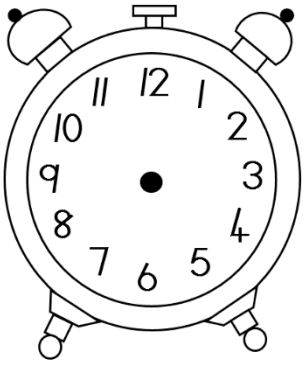

Half past eleven

How late is it?

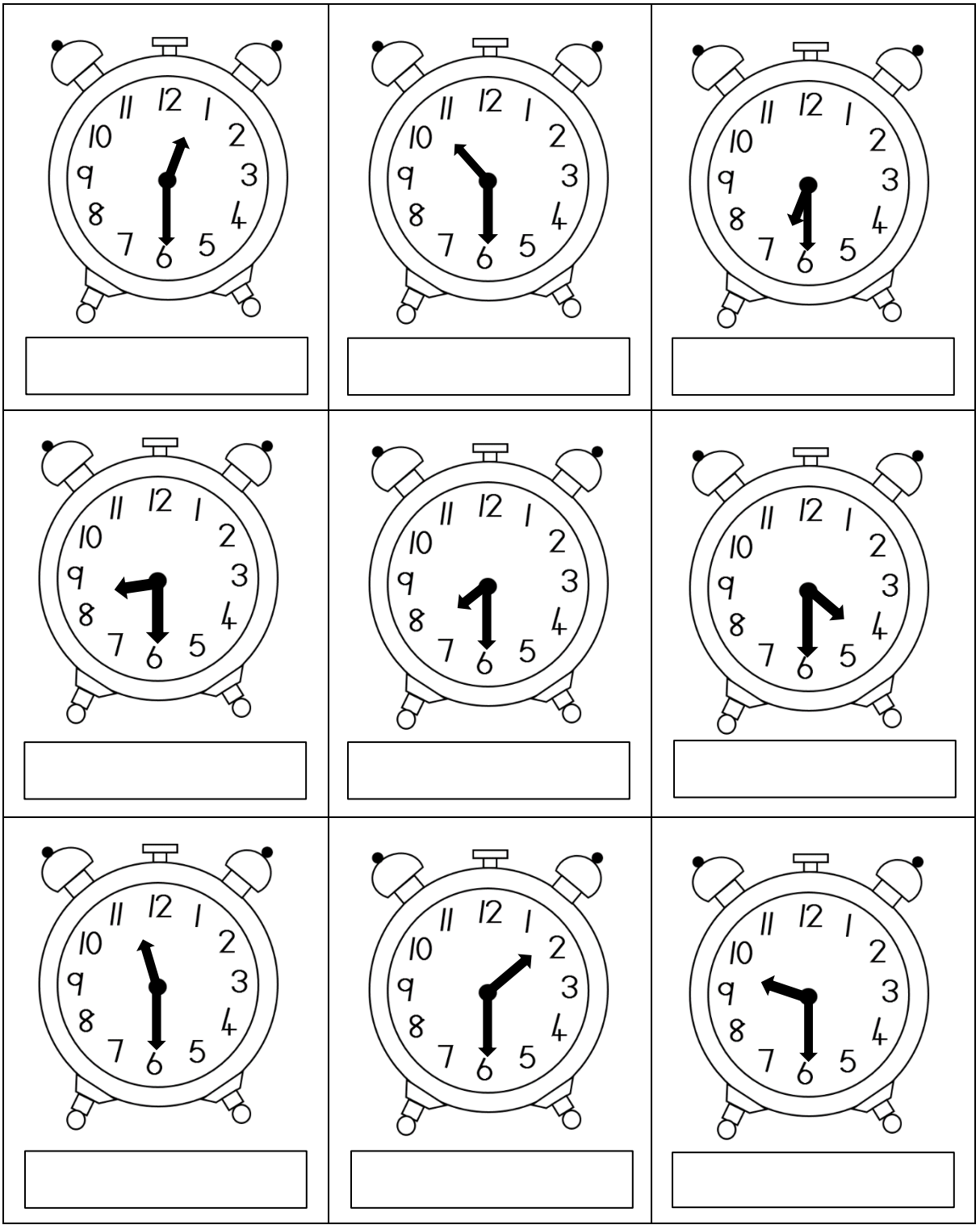

Fun with PATTERNS

1. Expand the patterns by drawing one more set.

a. ○○□△△ ○○□△△ _____

b. 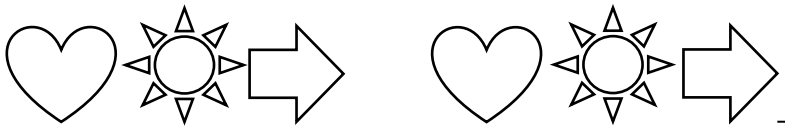 _____

2.

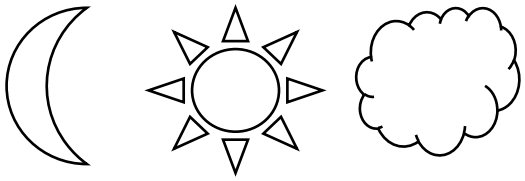

Draw your own pattern by using the 3 objects below. Your pattern must repeat 3 times

3.

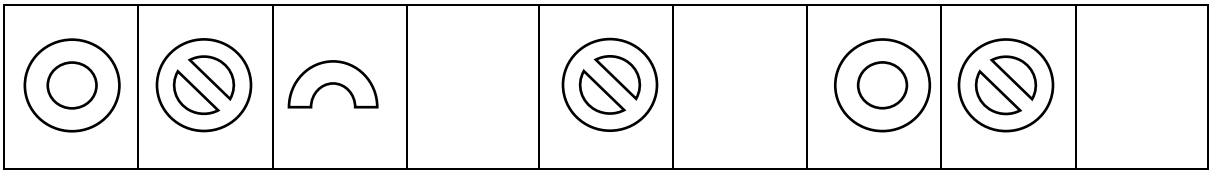

Complete the pattern.

2D SHAPES

Colour in the shapes according to the crayons:

Rectangle 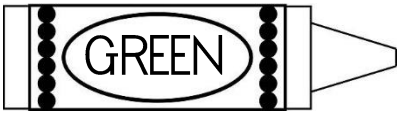

Triangle 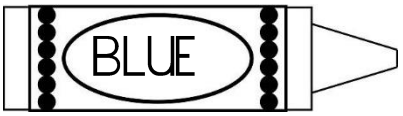

Circle 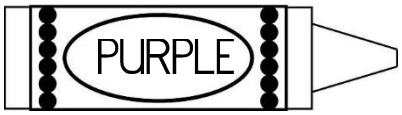

Square 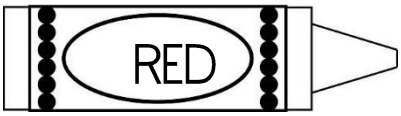

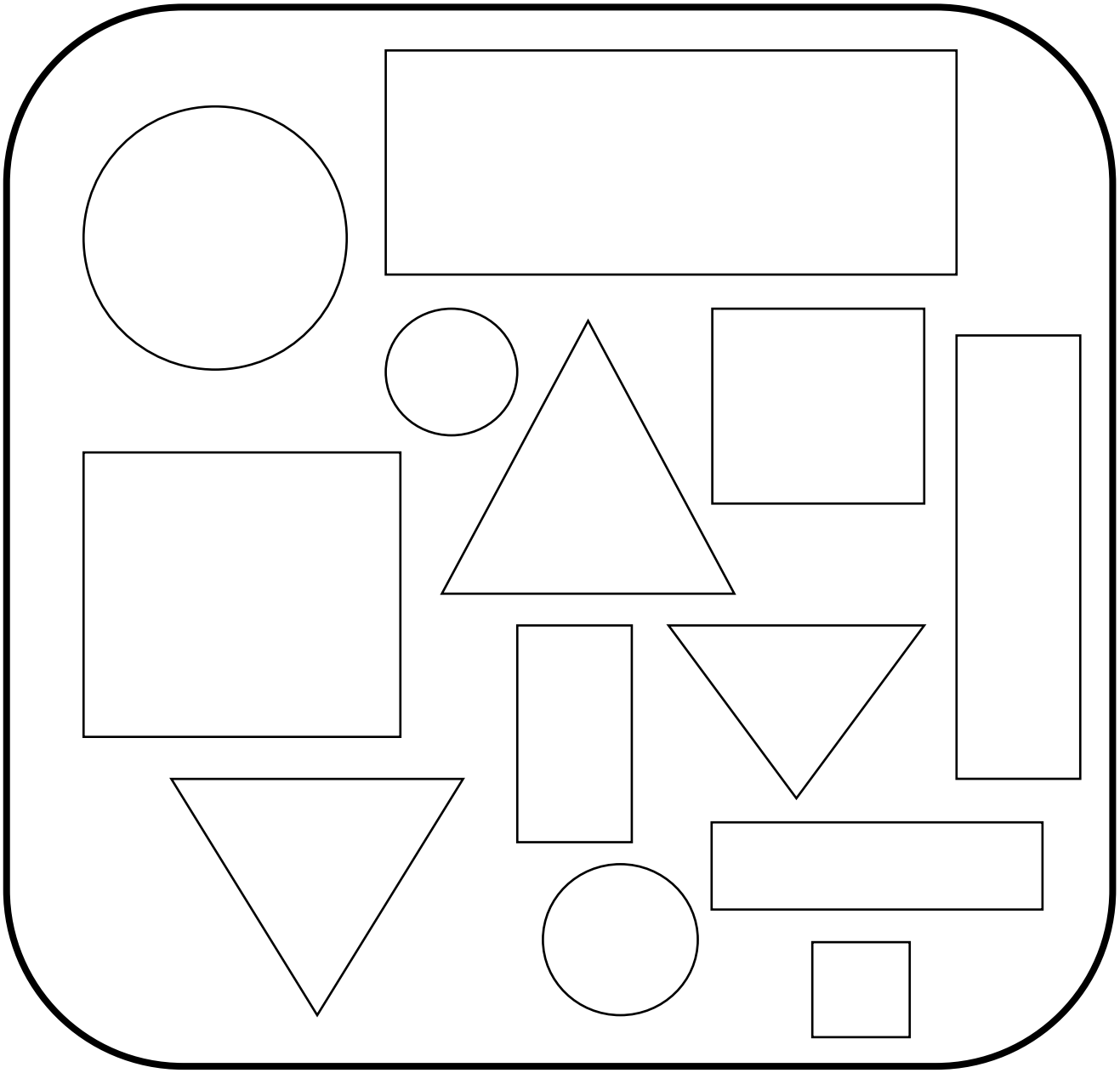

2D SHAPES

Does the following shapes have curved or straight sides. Colour in the answer.

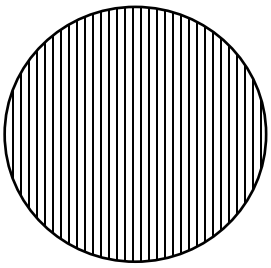

curved
straight

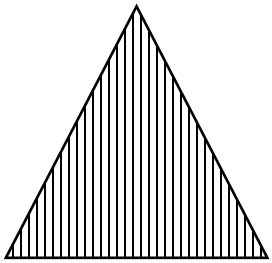

curved
straigh

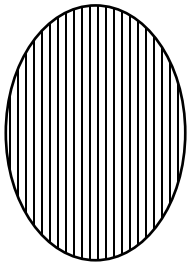

curved
straight

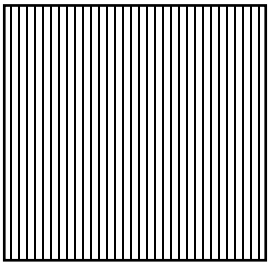

curved
straight

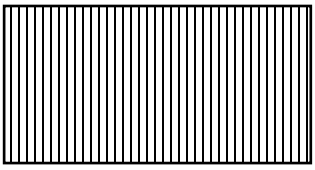

curved
straight

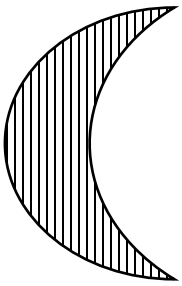

curved
straight

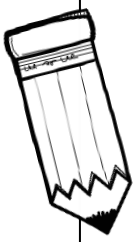

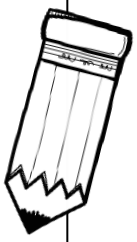

Draw the shapes in the blocks.

square

circle

rectangle

3D Shapes

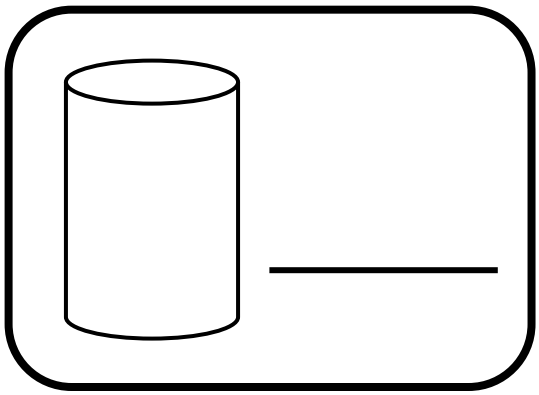

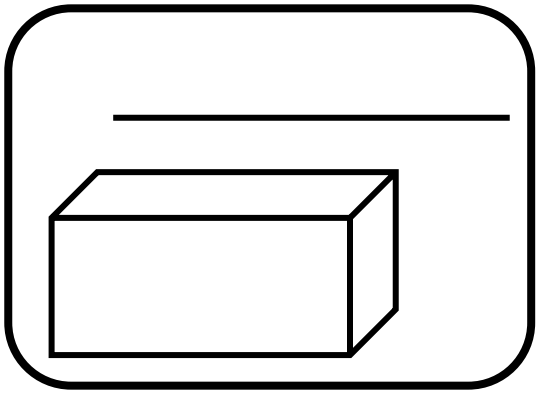

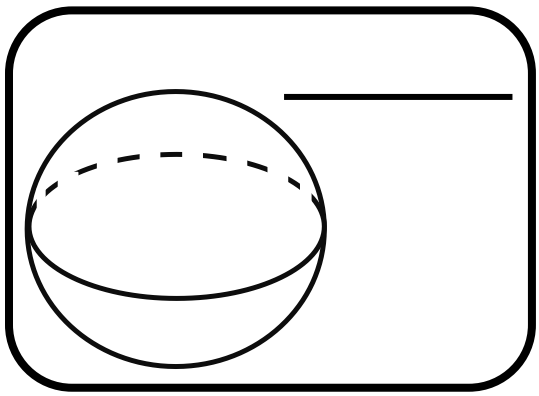

Write the names of the shapes.

- Colour the shapes which can ROLL yellow.
- Colour the shapes which can SLIDE blue.

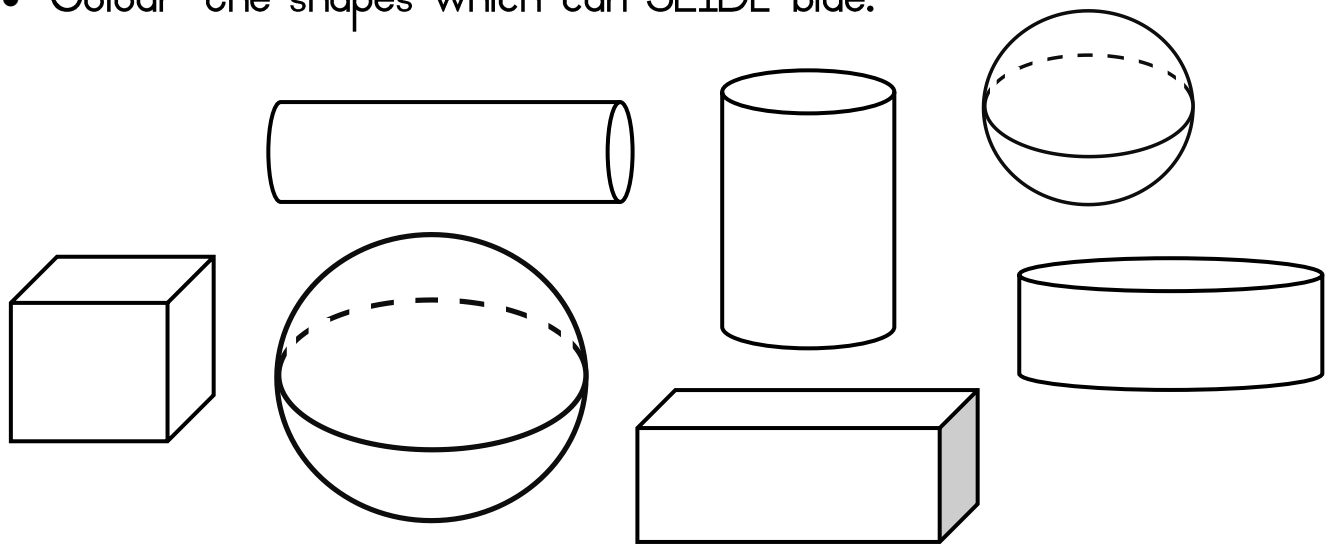

Colour in the pictures which does not look like the shape.

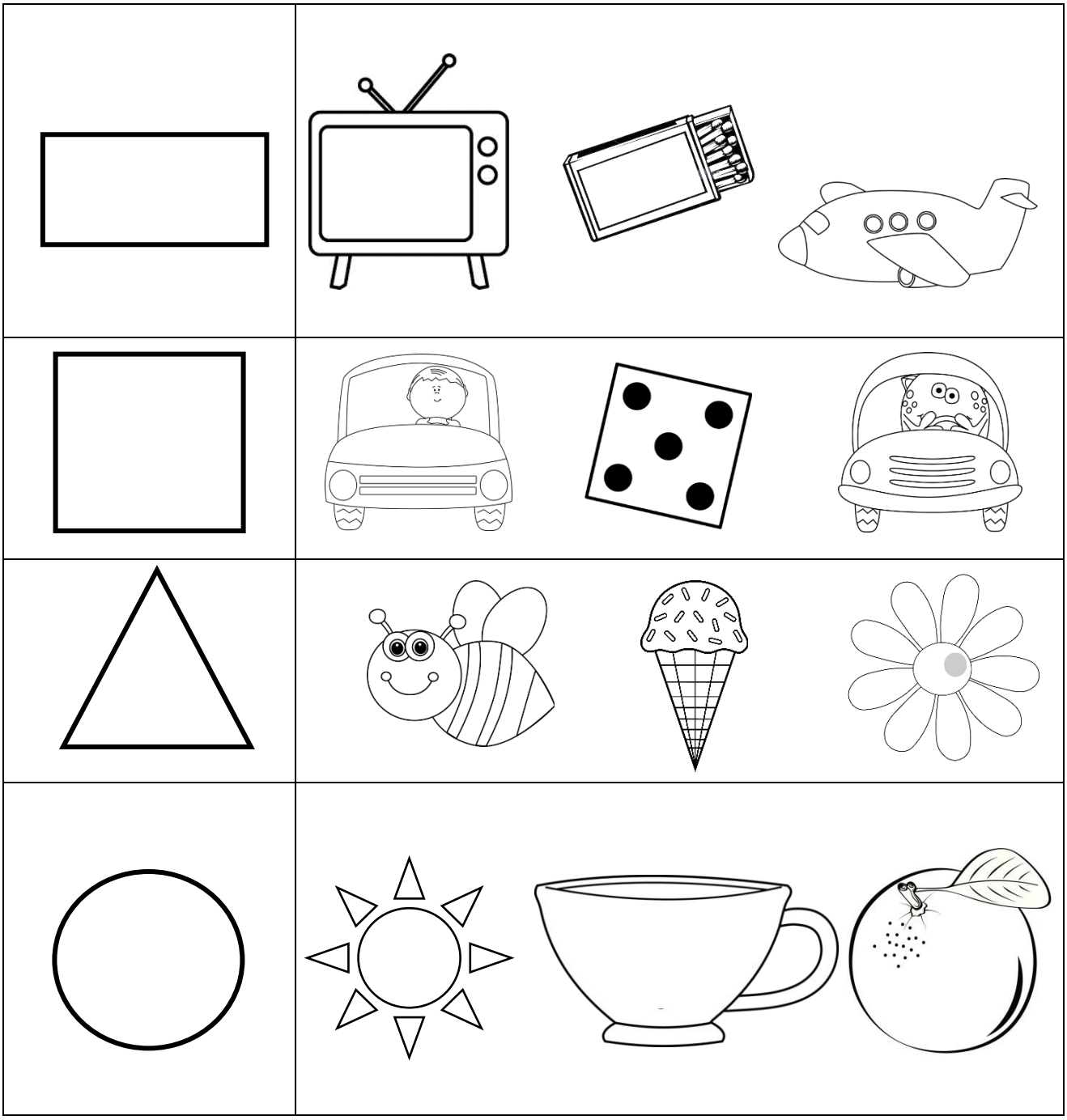

MASS

Look at the pictures and order them from the heaviest to the lightest in the table.

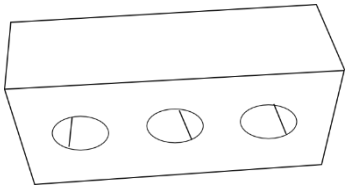

brick

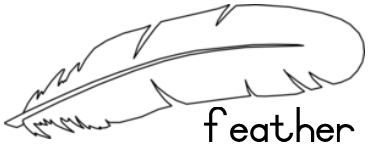

feather

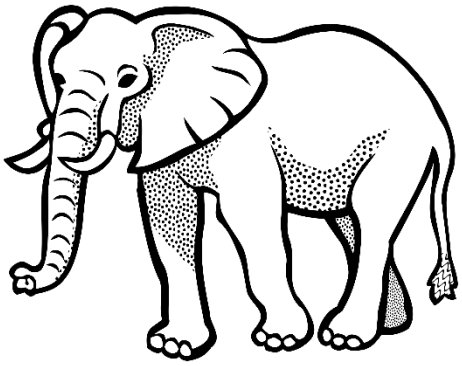

elephant

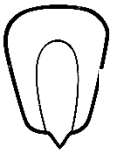

kernel

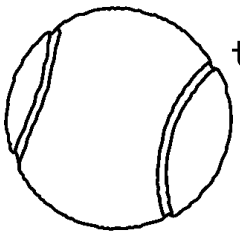

tennis ball

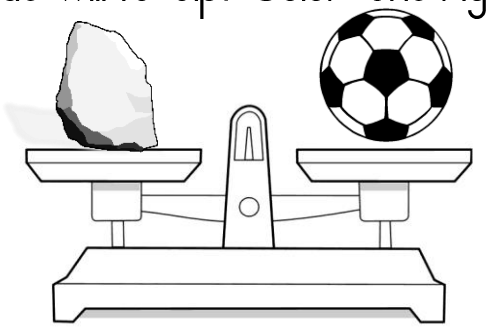

If we have a stone and a ball placed on a balance scale. To which side will it tip? Color the right answer.

right
left

Bzzz !!!!!

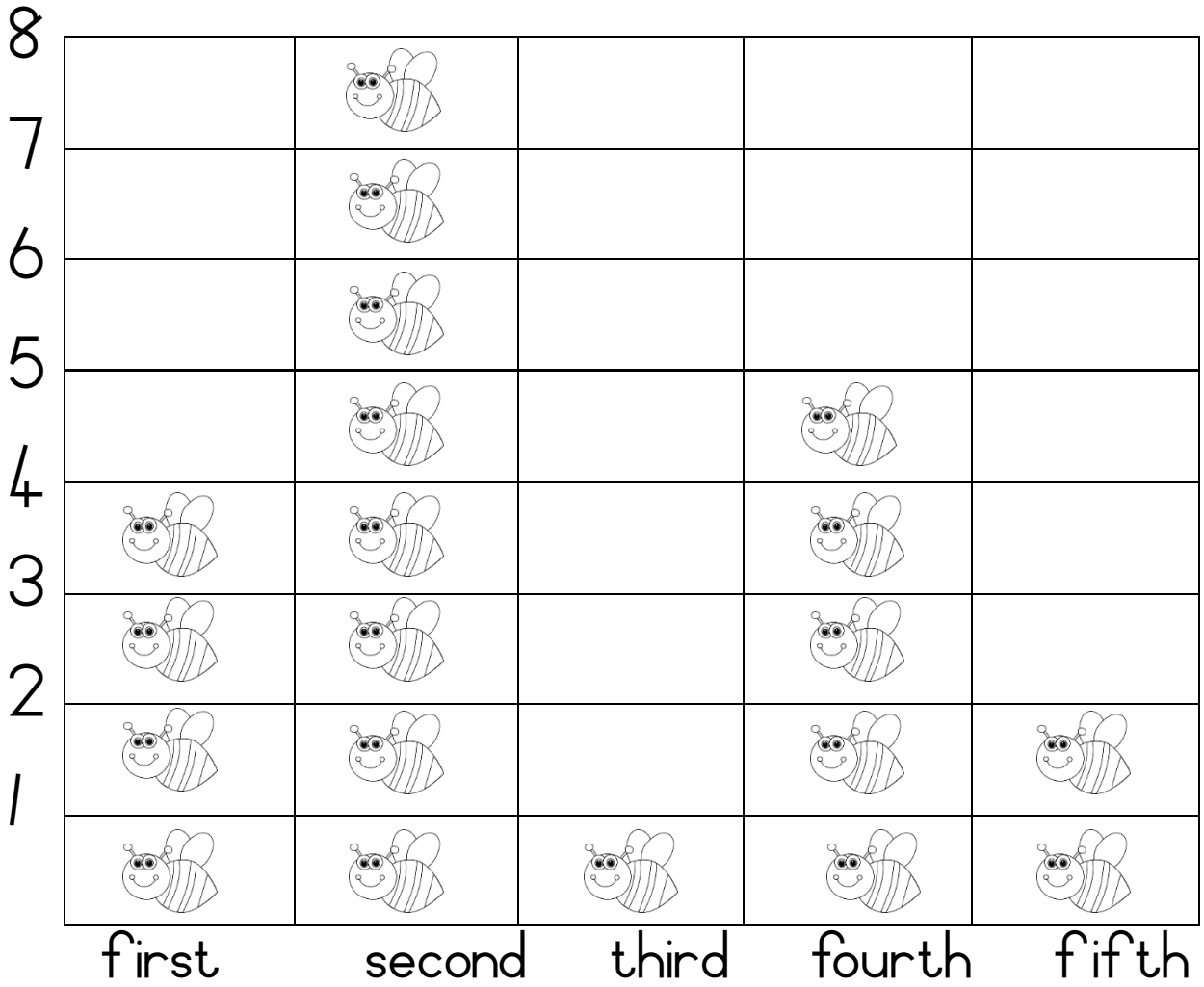

Answer the questions below:

1. The 1st row has _____ bees.
2. The 2nd row has _____ bees.
3. The 3rd row has _____ bees.
4. The 4th row has _____ bees.
5. The 5th row has _____ bees.
6. Which row has the **most** bees? _____
7. Which row has the **least** bees? _____

DATA

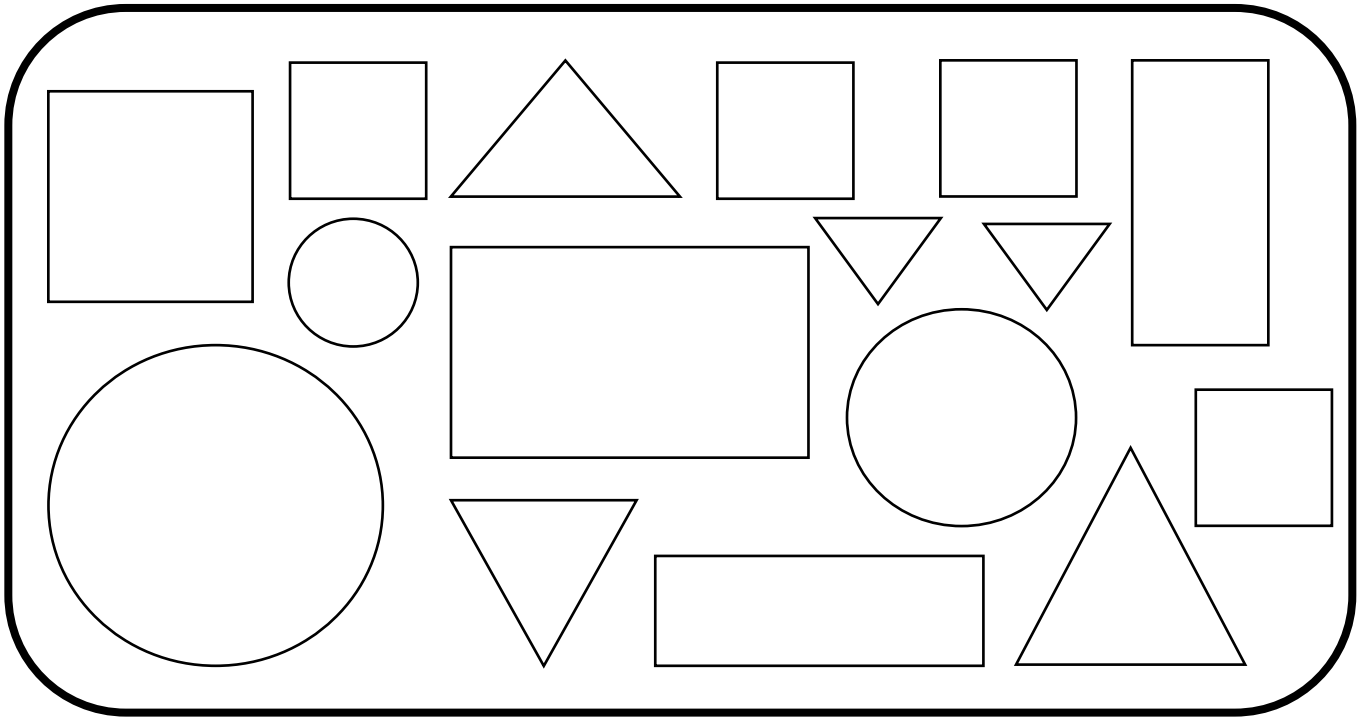

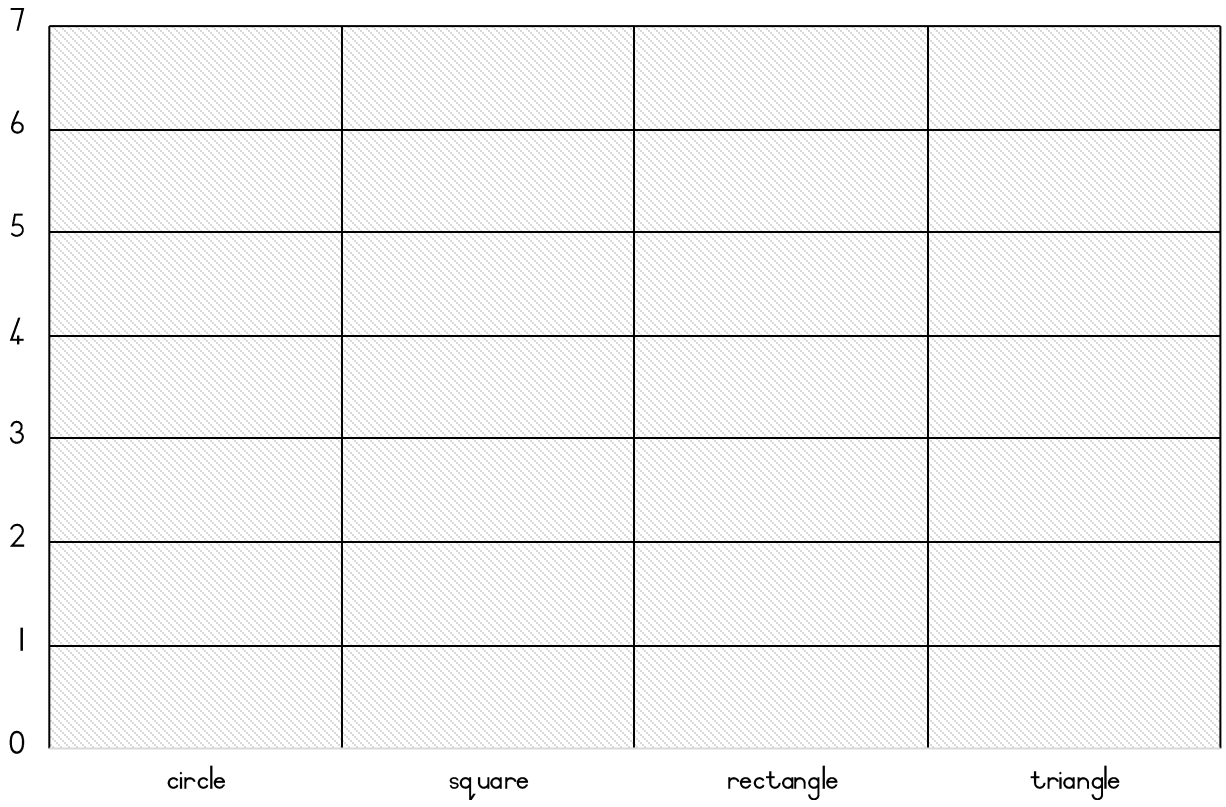

Count the shapes and colour in the blocks of the graph.

Data with insects

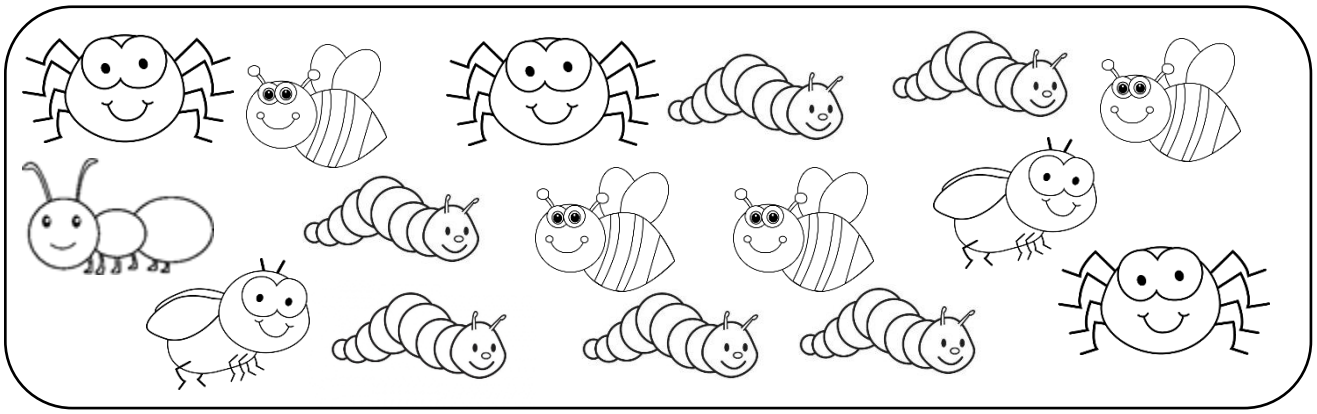

Count all the different types of insects and complete the pictograph.

8					
7					
6					
5					
4					
3					
2					
1					
0					
	bee	ant	worm	fly	spider

Word problems

A family has 6 cats. How many legs do they have altogether?

Write a number sentence:

_____

Fred the famers plants pumpkins. There is 7 rows and 5 pumpkins in each row. How may pumpkins are there altogether?

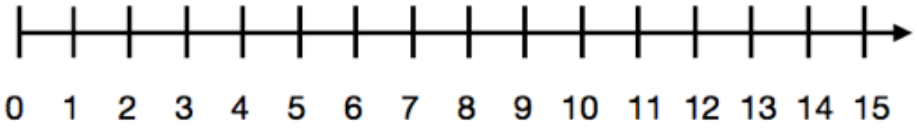

Mia eats 2apples a day. How many apples does she eat in a week?

Use the number line to show your answer.

Dave is 12 years old. His mother is 34 years older than him. How old is his mother? (You may use a sum to get your answer.)