Digital time - PM

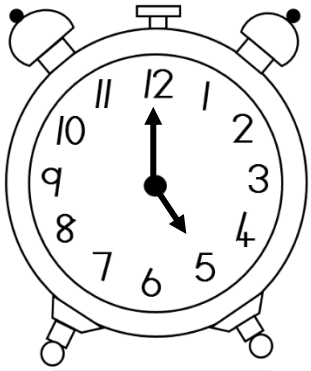

Complete the worksheet by writing the correct digital time for each clock.

:

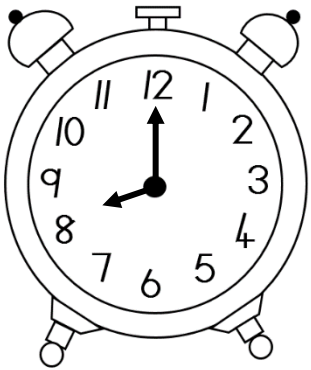

:

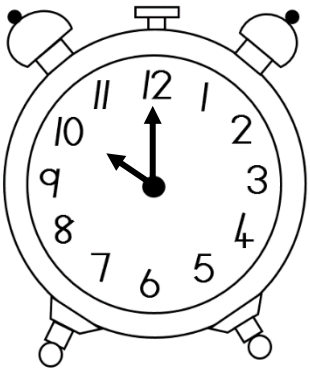

:

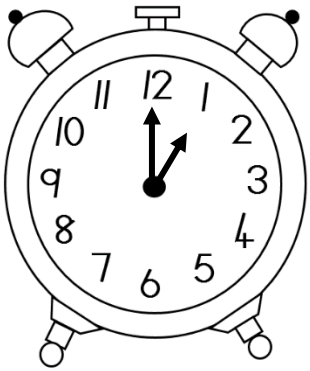

:

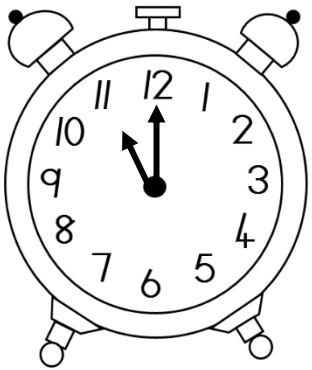

:

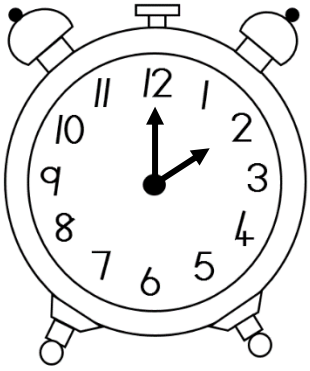

:

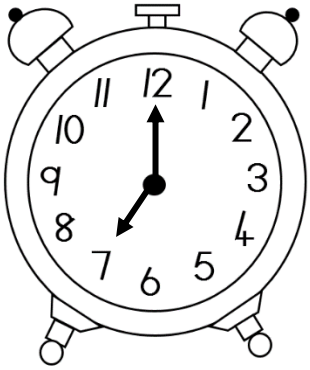

:

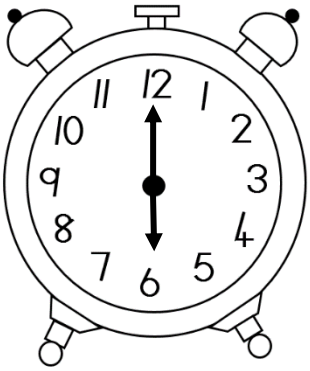

:

Digital time - PM

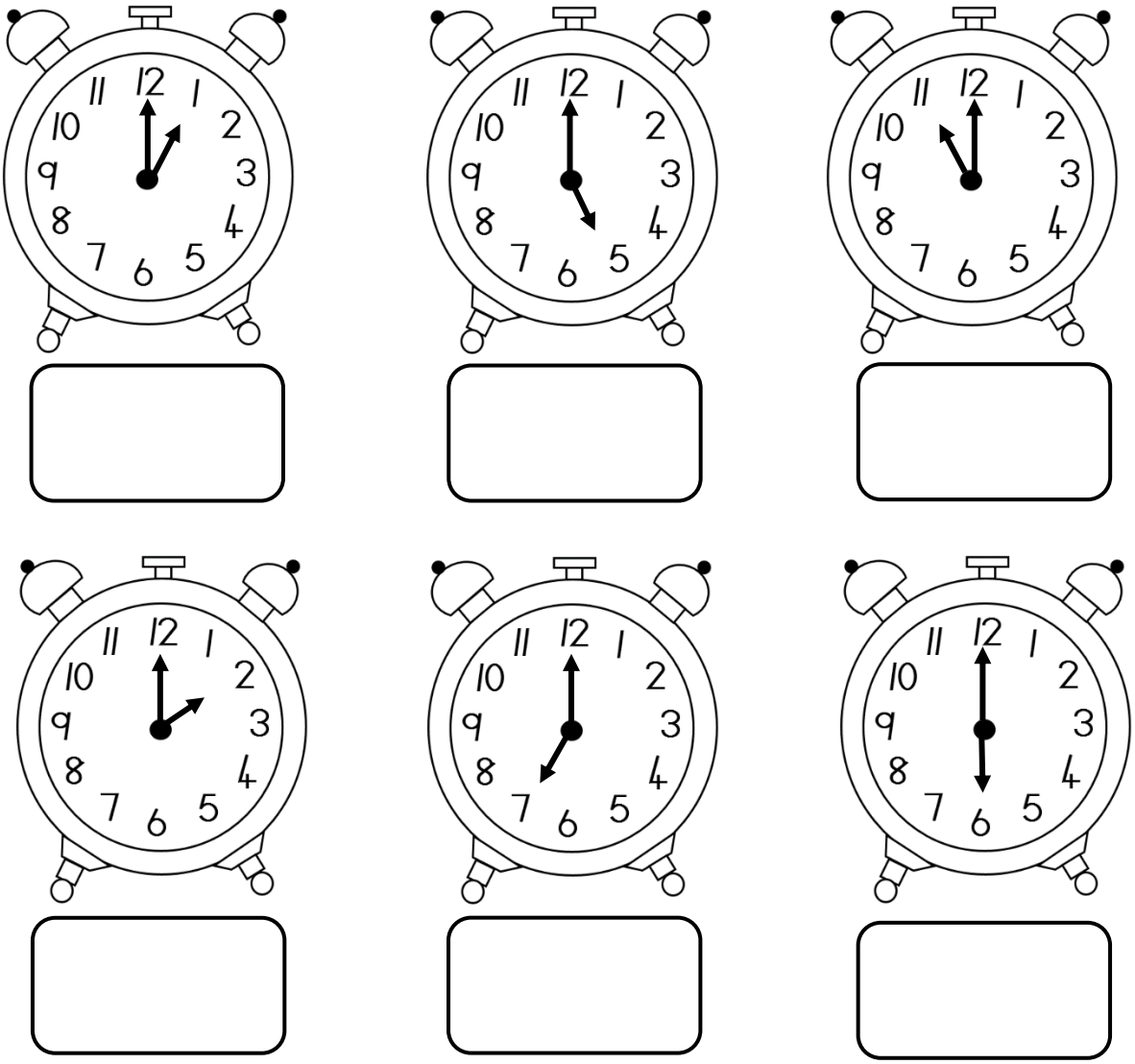

Complete by cutting out the supplied digital times at the bottom of this sheet and matching it with the correct clock.

22:00

13:00

17:00

18:00

19:00

14:00

Digital time - AM

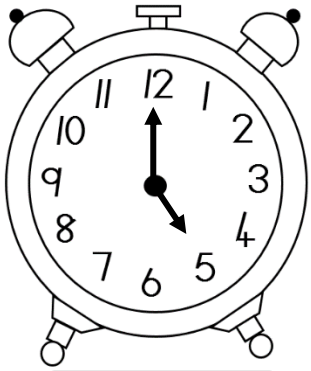

Complete the worksheet by writing the correct digital time for each clock.

:

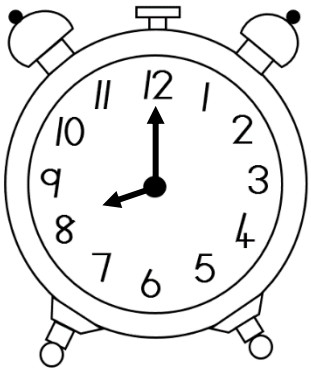

:

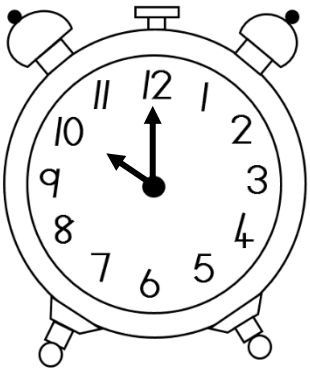

:

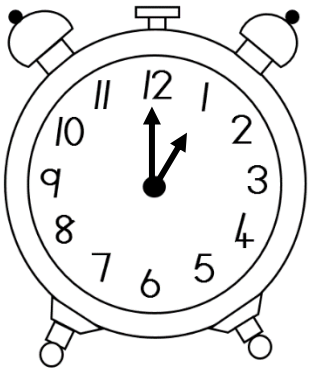

:

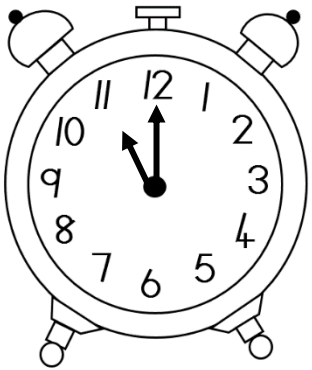

:

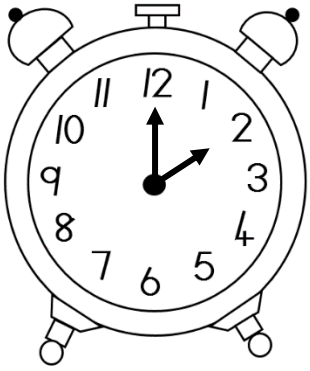

:

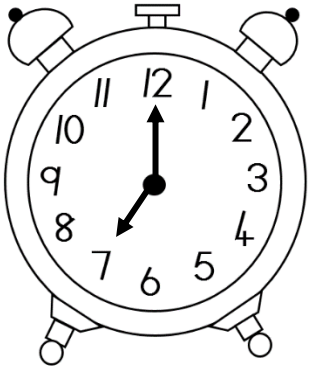

:

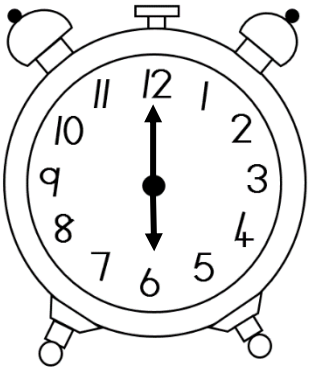

:

Digital time - AM

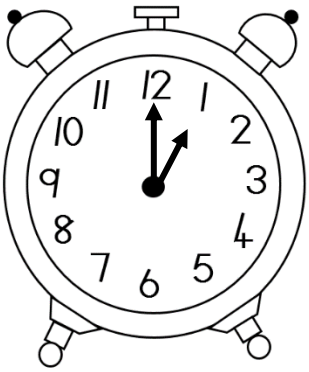

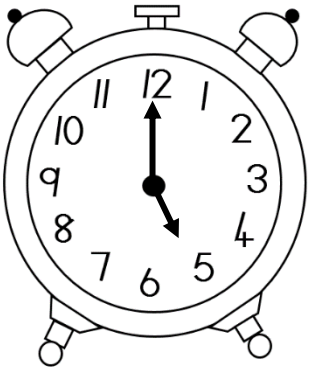

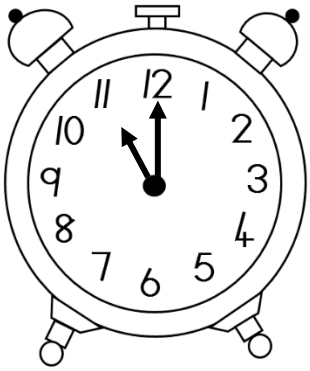

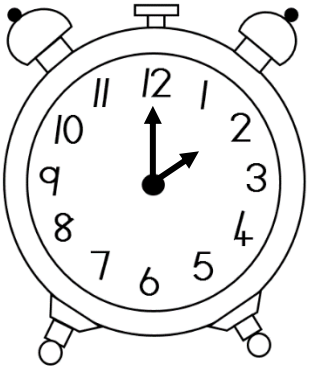

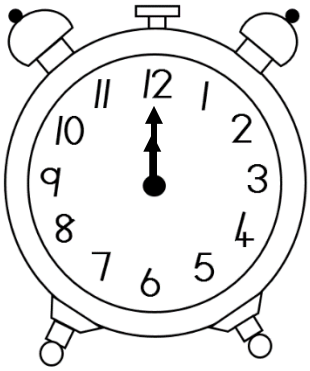

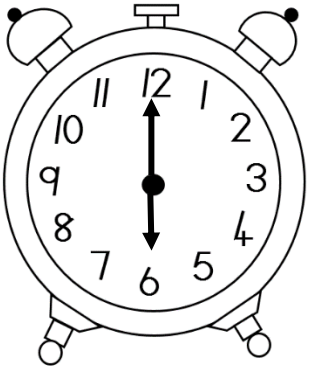

Complete by cutting out the supplied digital times at the bottom of this sheet and matching it with the correct clock

11:00

12:00

6:00

5:00

2:00

1:00

Digital time - AM

Study the clocks and circle the correct answers.

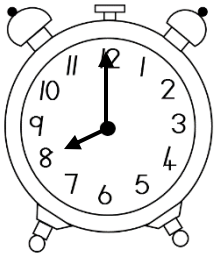	7:00 8:00 9:00	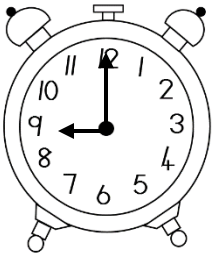	10:00 9:00 7:00
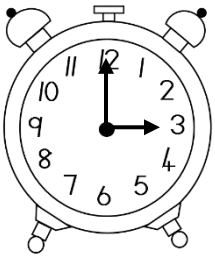	4:00 2:00 3:00	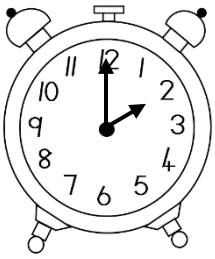	2:00 1:00 3:00
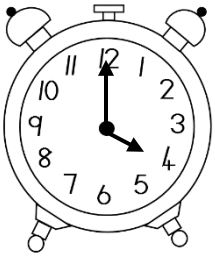	4:00 5:00 3:00	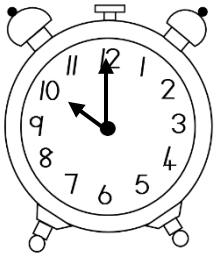	1:00 11:00 10:00
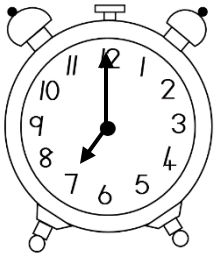	7:00 8:00 6:00	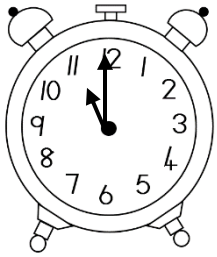	1:00 11:00 10:00
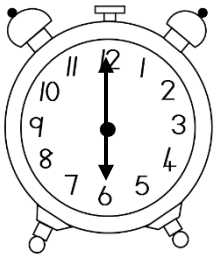	7:00 5:00 6:00	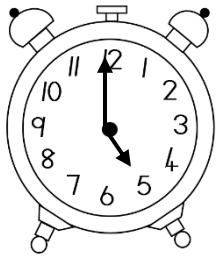	4:00 5:00 6:00

Digital time - PM

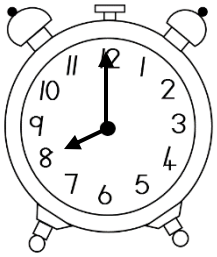

Study the clocks and circle the correct answers.

21:00
20:00
22:00

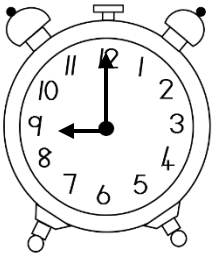

21:00
20:00
22:00

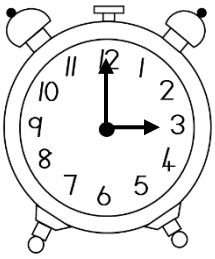

14:00
15:00
13:00

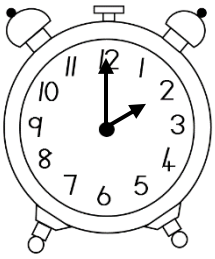

15:00
14:00
13:00

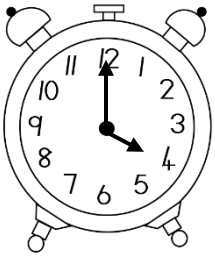

14:00
15:00
16:00

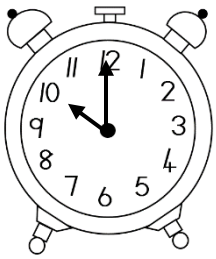

21:00
22:00
23:00

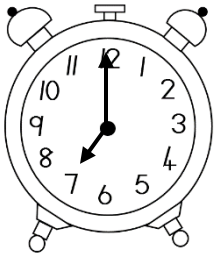

17:00
18:00
19:00

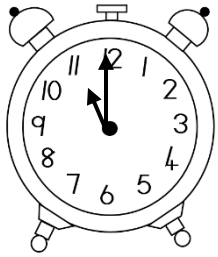

21:00
22:00
23:00

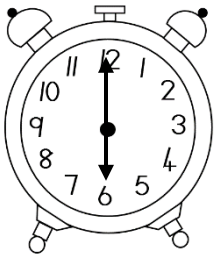

17:00
18:00
16:00

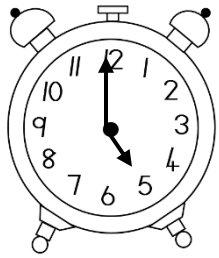

18:00
17:00
16:00

Digital time - AM and PM

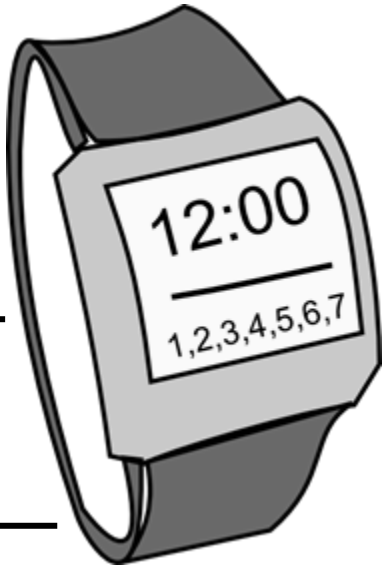

Study the times in the blocks on the left, then write the time out in words. The first one is done as an example.

6:00	six o'clock
17:00	_____
16:00	_____
1:00	_____
23:00	_____
12:00	_____
18:00	_____

Digital time - AM

These clocks need some hands! Look at the time in the blocks and draw each clock's hands.

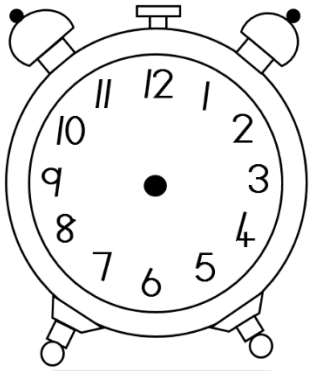

7:00

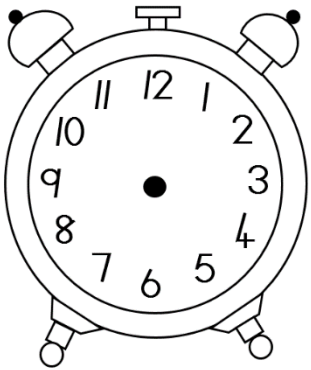

1:00

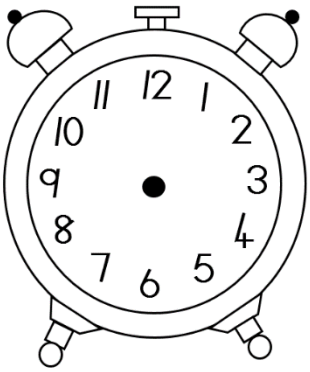

11:00

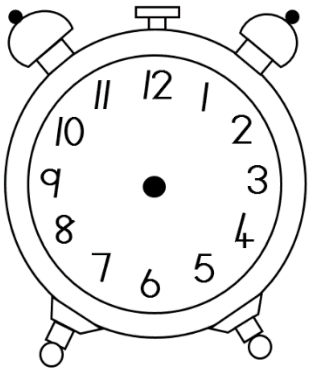

5:00

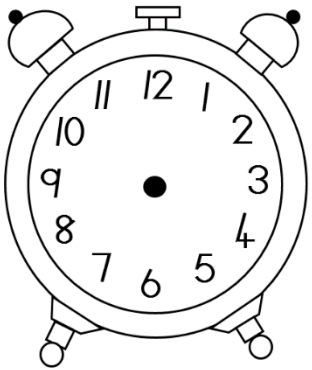

12:00

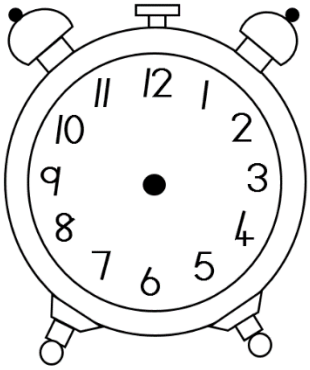

10:00

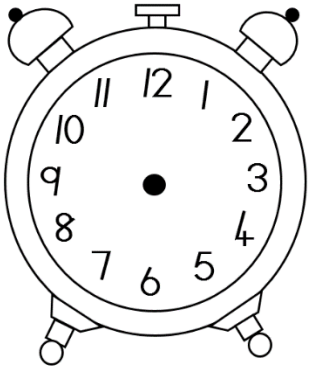

3:00

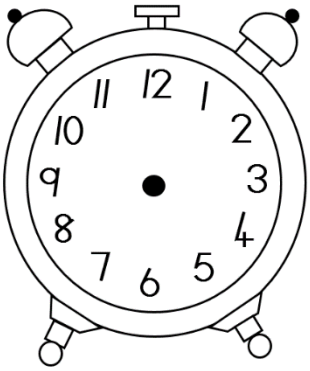

9:00

Digital time - AM and PM

These clocks need some hands! Look at the time in the blocks and draw each clock's hands.

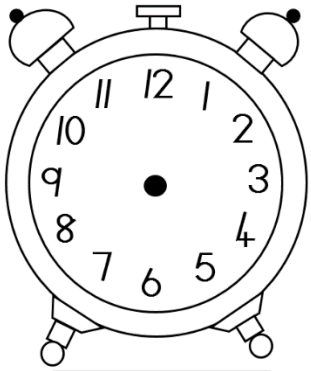

24:00

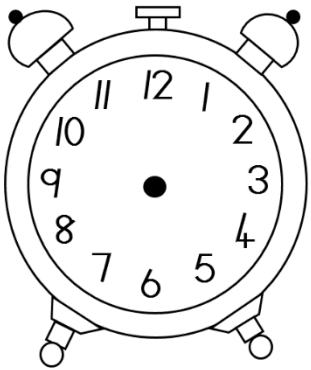

13:00

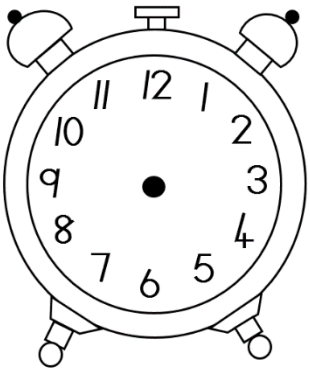

11:00

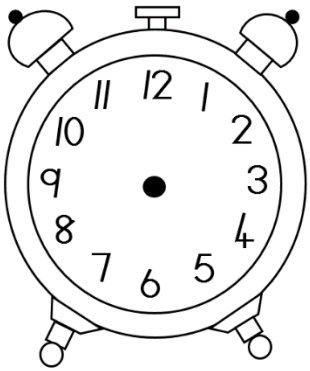

6:00

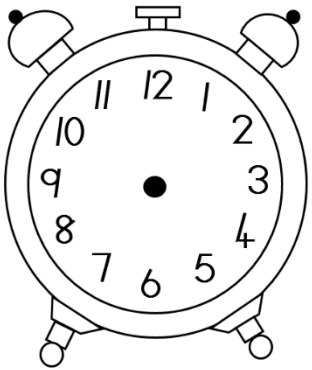

12:00

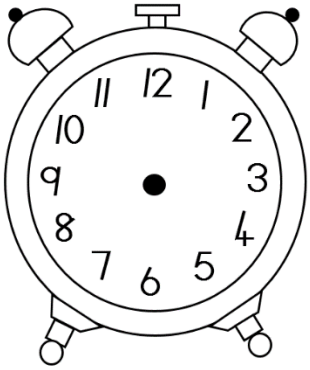

18:00

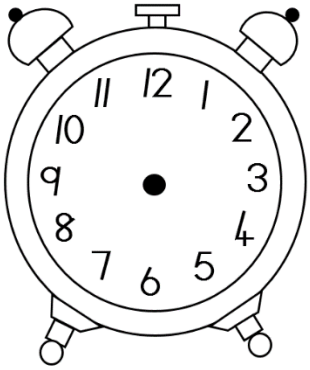

23:00

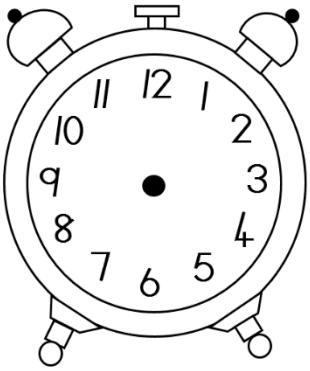

9:00

Digital time - AM and PM

Study the clocks and decide if the time is AM or PM. Colour the correct block.

4:00 AM PM	23:00 AM PM
9:00 AM PM	16:00 AM PM
21:00 AM PM	12:00 AM PM