Digital time - PM

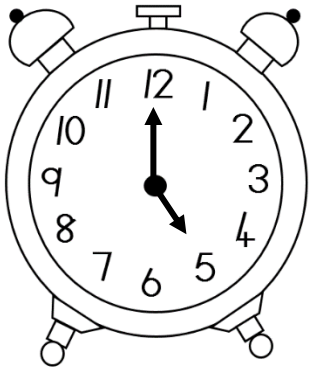

Complete the worksheet by writing the correct digital time for each clock.

:

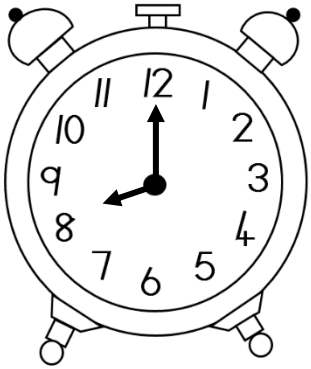

:

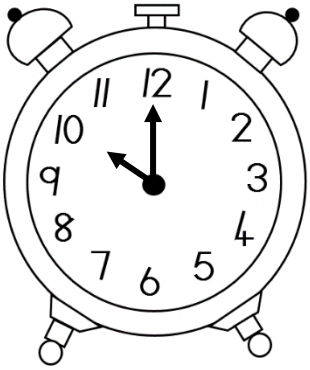

:

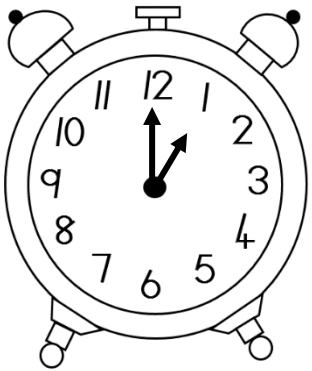

:

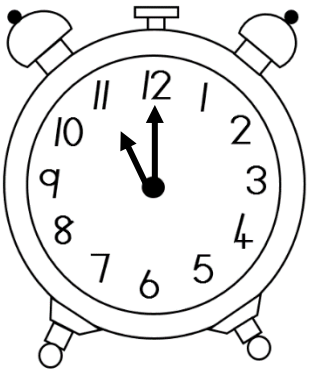

:

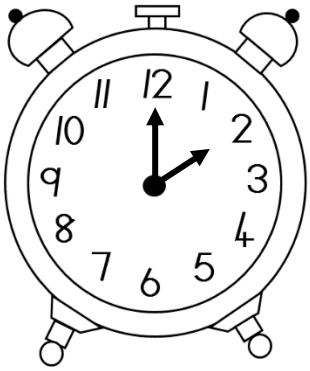

:

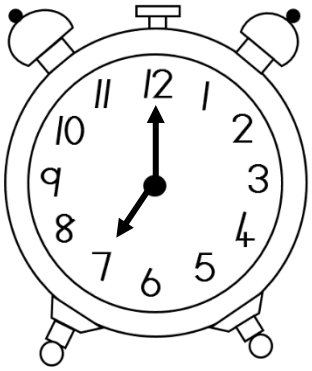

:

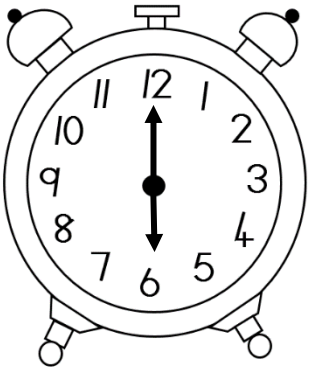

:

Digital time - PM

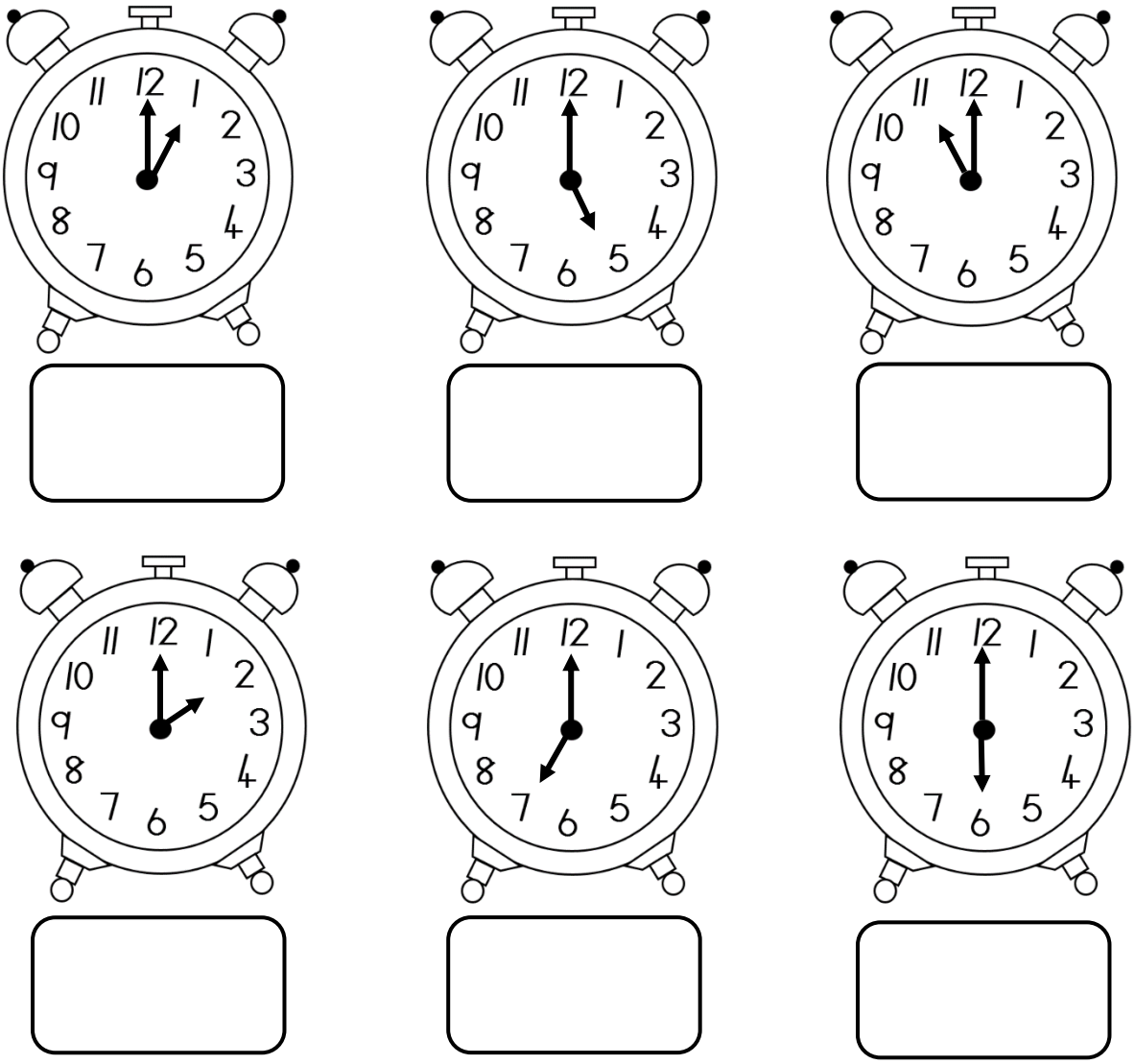

Complete by cutting out the supplied digital times at the bottom of this sheet and matching it with the correct clock.

22:00

13:00

17:00

18:00

19:00

14:00

Digital time - AM

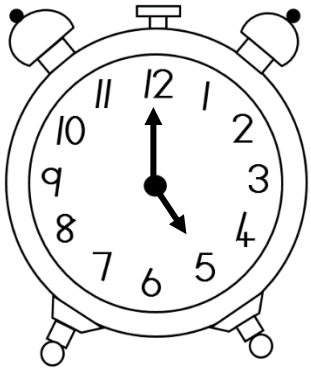

Complete the worksheet by writing the correct digital time for each clock.

:

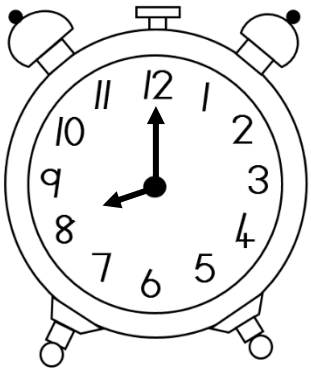

:

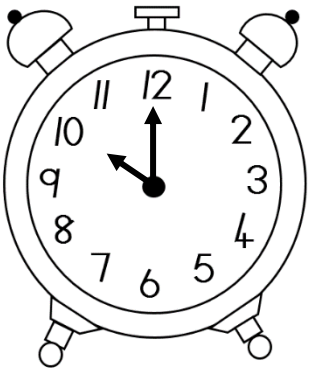

:

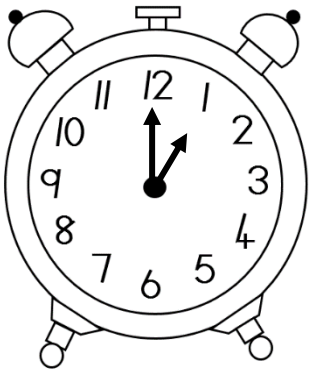

:

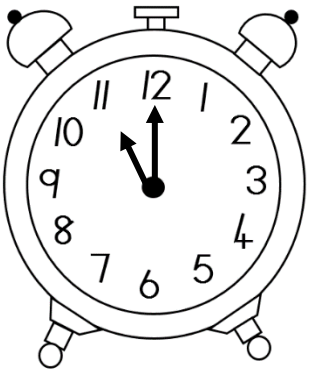

:

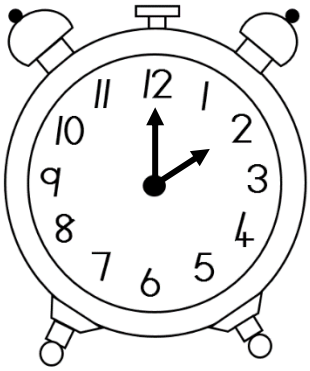

:

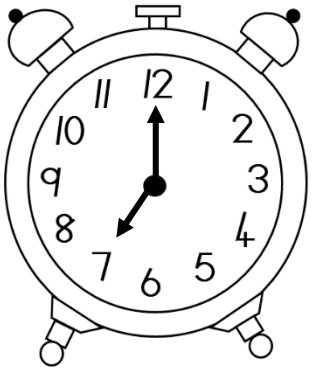

:

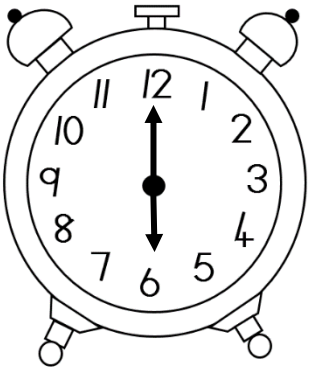

:

Digital time - AM

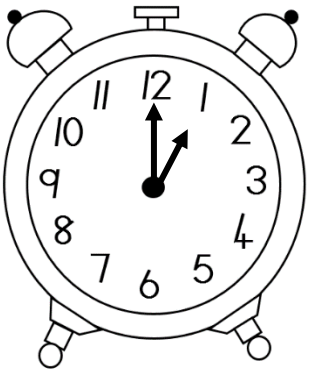

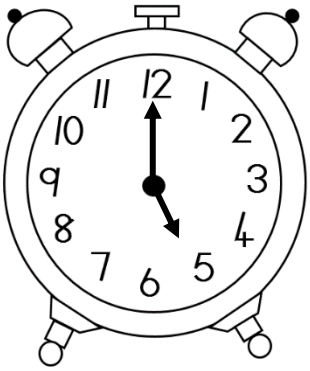

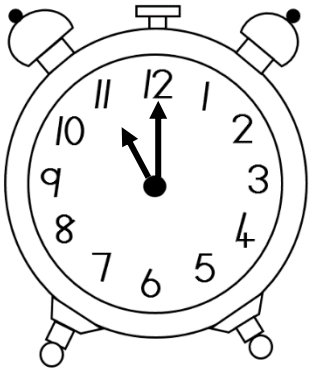

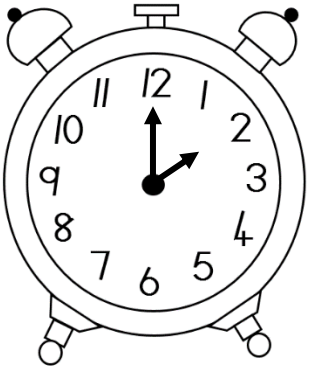

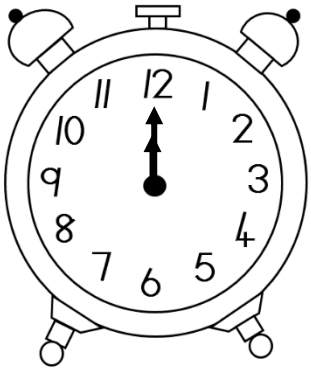

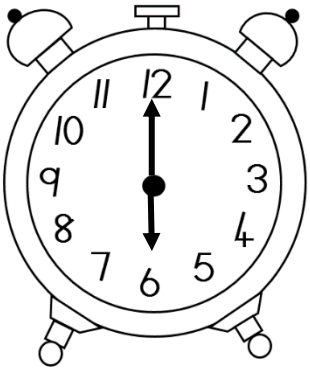

Complete by cutting out the supplied digital times at the bottom of this sheet and matching it with the correct clock

11:00

12:00

06:00

05:00

02:0

01:00

Digital time - AM

Study the clocks and circle the correct answers.

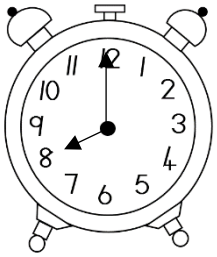

07:00
08:00
09:00

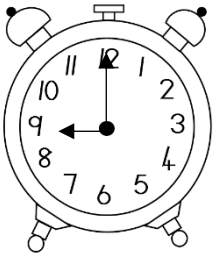

10:00
09:00
07:00

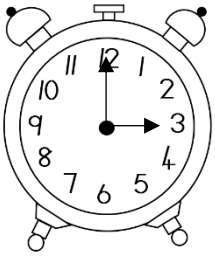

04:00
02:00
03:00

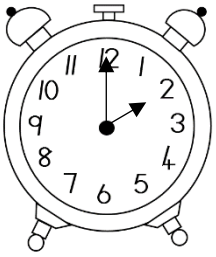

02:00
01:00
03:00

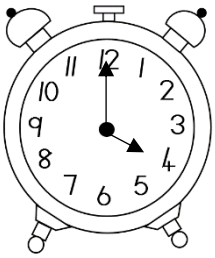

04:00
05:00
03:00

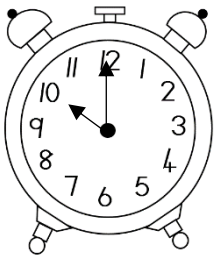

01:00
11:00
10:00

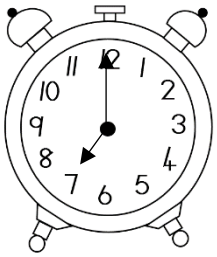

07:00
08:00
06:00

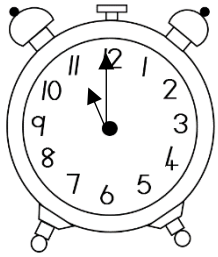

01:00
11:00
10:00

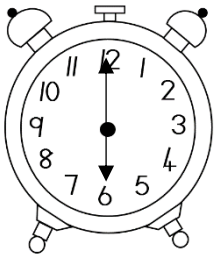

07:00
05:00
06:00

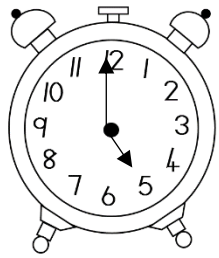

04:00
05:00
06:00

Digital time - PM

Study the clocks and circle the correct answers.

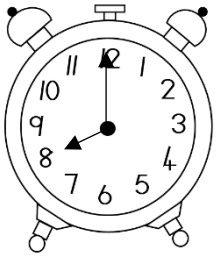	21:00 20:00 22:00	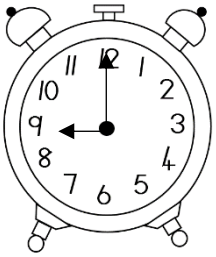	21:00 20:00 22:00
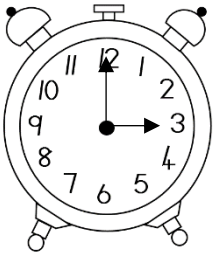	14:00 15:00 13:00	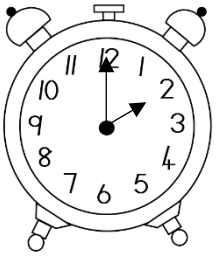	15:00 14:00 13:00
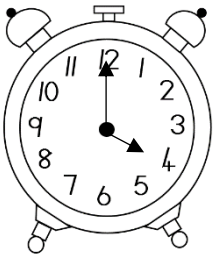	14:00 15:00 16:00	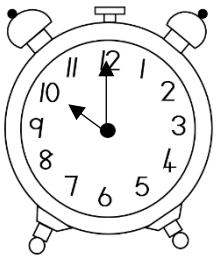	21:00 22:00 23:00
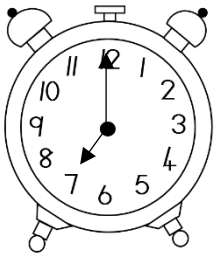	17:00 18:00 19:00	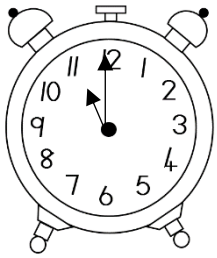	21:00 22:00 23:00
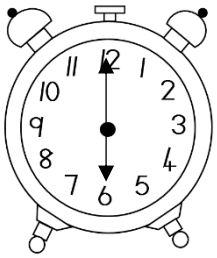	17:00 18:00 16:00	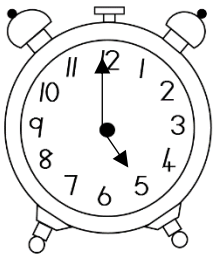	18:00 17:00 16:00

Digital time - AM and PM

Study the times in the blocks on the left, then write the time out in words. The first one is done as an example.

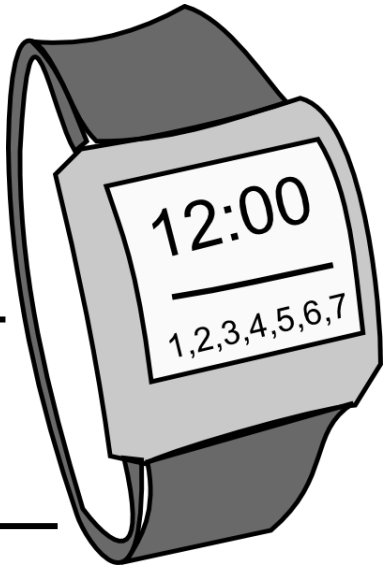

06:00	six o'clock
17:00	_____
16:00	_____
01:00	_____
23:00	_____
12:00	_____
18:00	_____

Digital time - AM

These clocks need some hands! Look at the time in the blocks and draw each clock's hands.

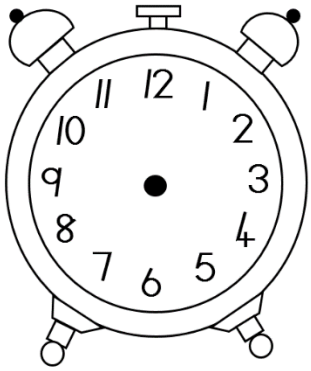

07:00

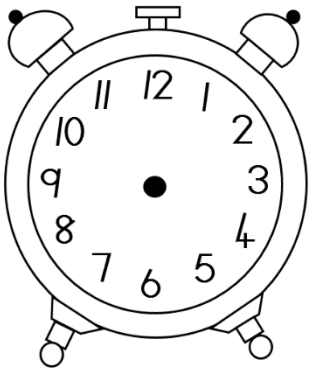

01:00

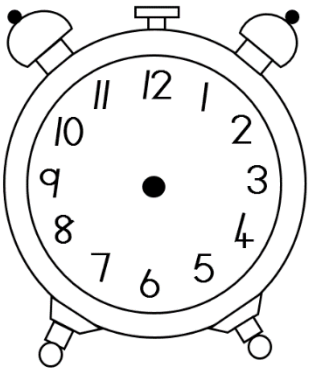

11:00

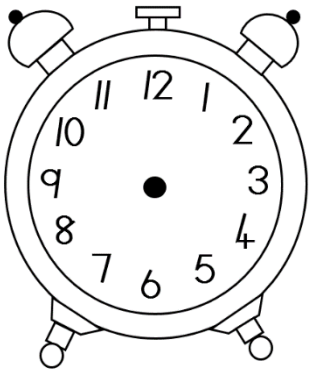

05:00

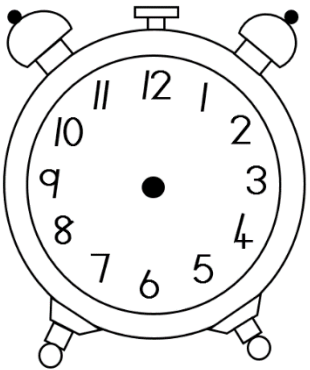

12:00

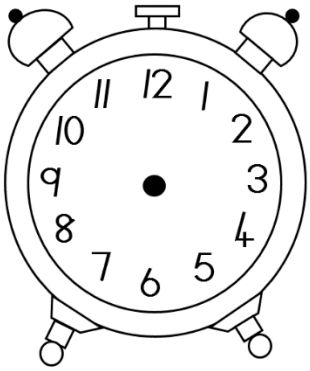

10:00

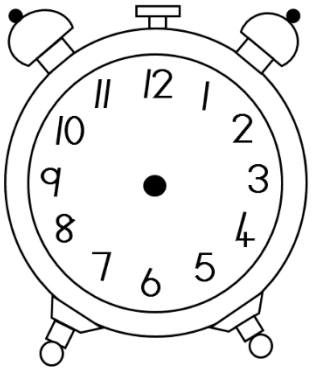

03:00

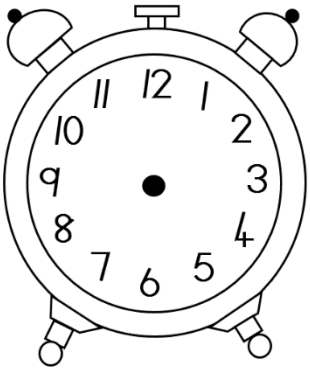

09:00

Digital time - AM and PM

These clocks need some hands! Look at the time in the blocks and draw each clock's hands.

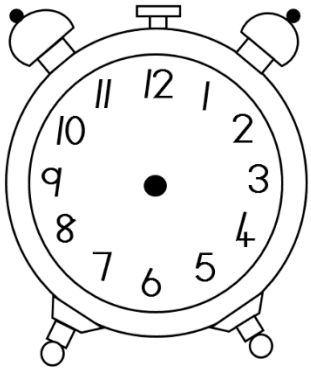

24:00

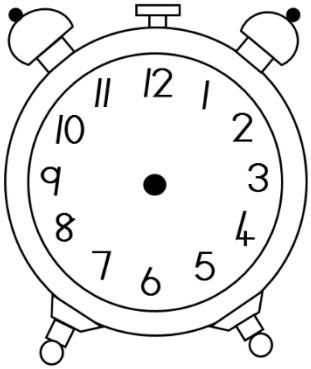

13:00

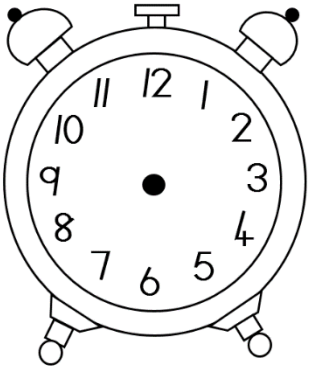

11:00

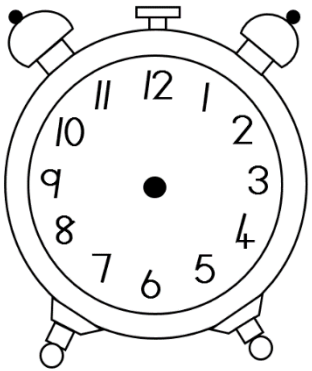

06:00

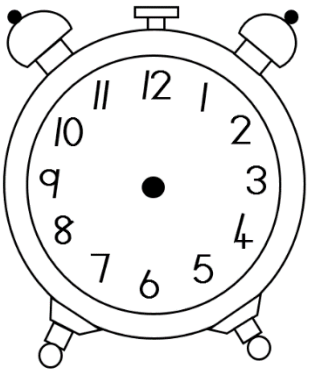

12:00

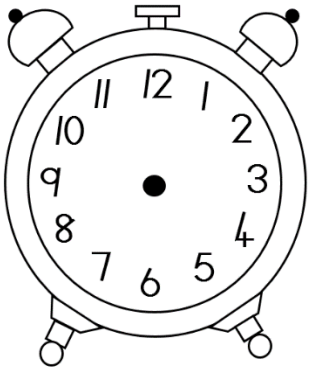

18:00

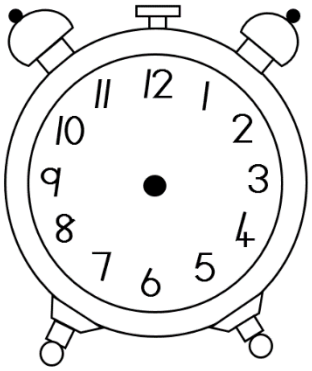

23:00

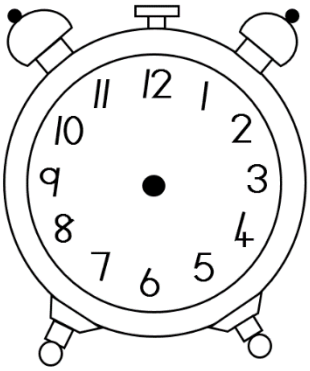

09:00

Digital time - AM and PM

Study the clocks and decide if the time is AM or PM. Colour the correct block.

04:00 AM PM	23:00 AM PM
09:00 AM PM	16:00 AM PM
21:00 AM PM	12:00 AM PM