Breuke

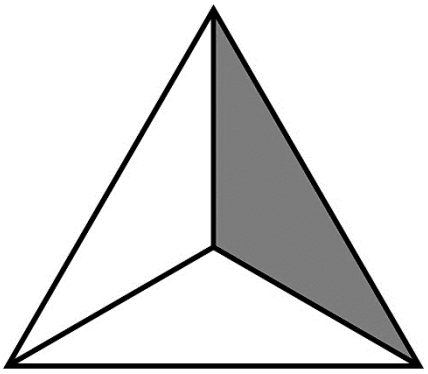

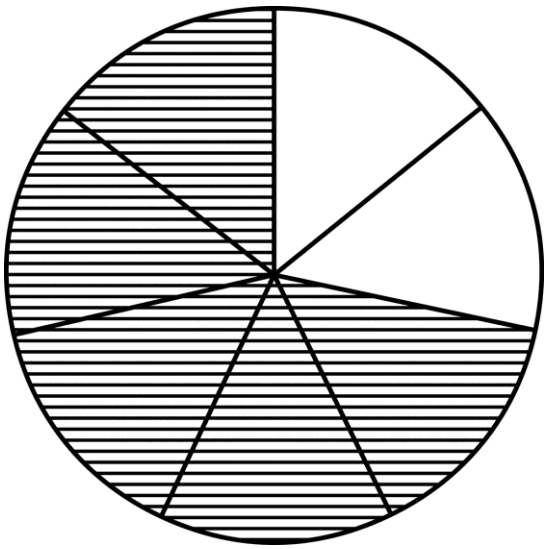

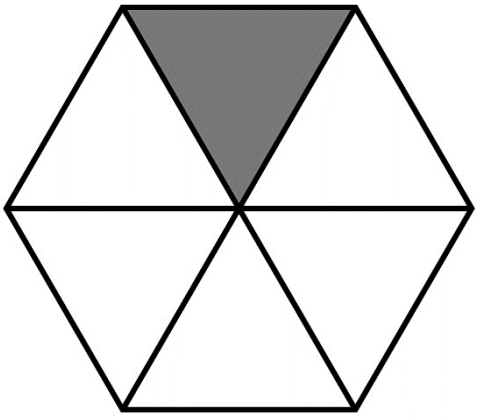

Breuke

$$\frac{1}{2}$$

1 ⇦ Teller

2 ⇦ Noemer

Naam: _____ Datum: _____

Kleur die regte breukdeel in.

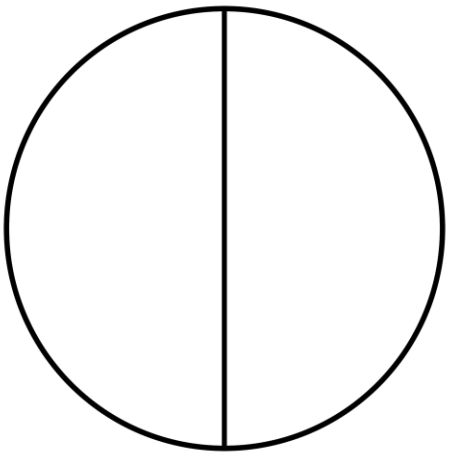

$\frac{1}{2}$

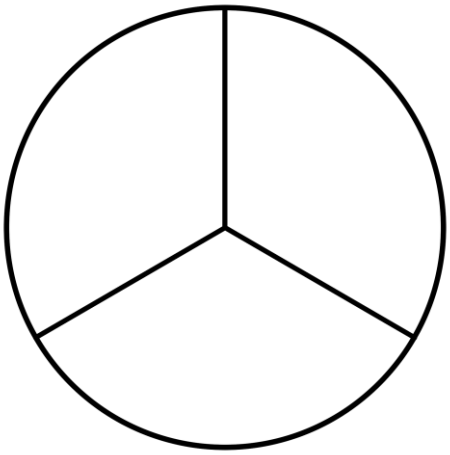

$\frac{2}{3}$

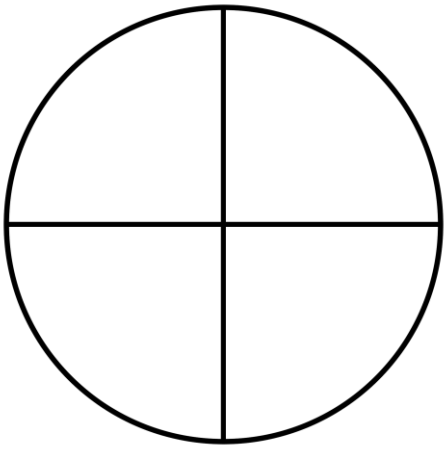

$\frac{3}{4}$

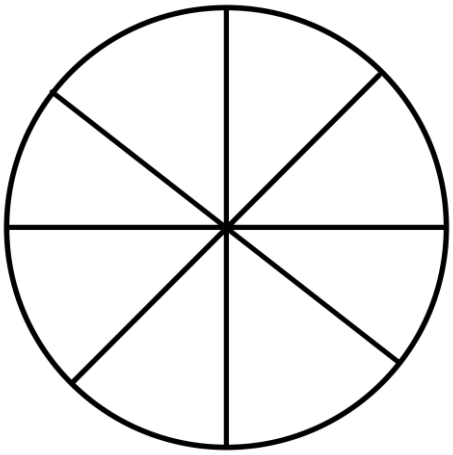

$\frac{5}{8}$

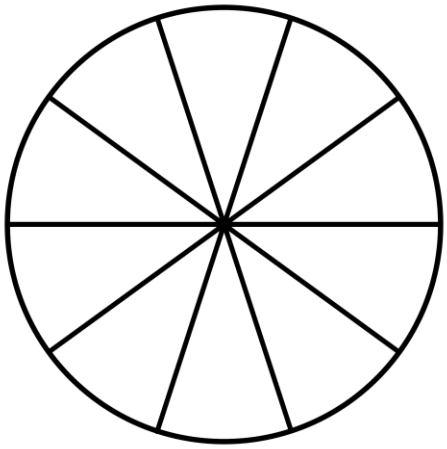

$\frac{7}{10}$

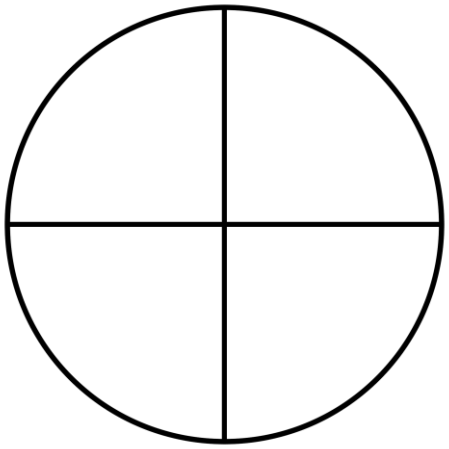

$\frac{2}{4}$

Naam: _____ Datum: _____

Watter breudeel is ingekleur?

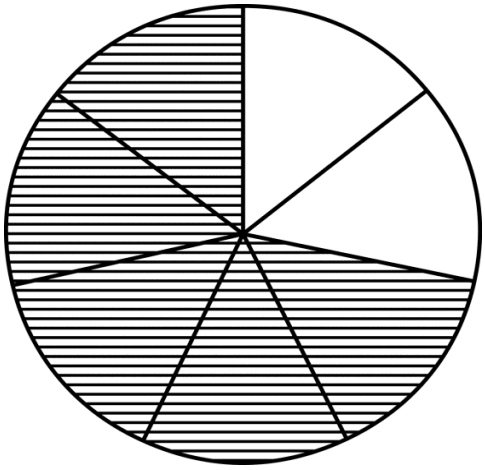

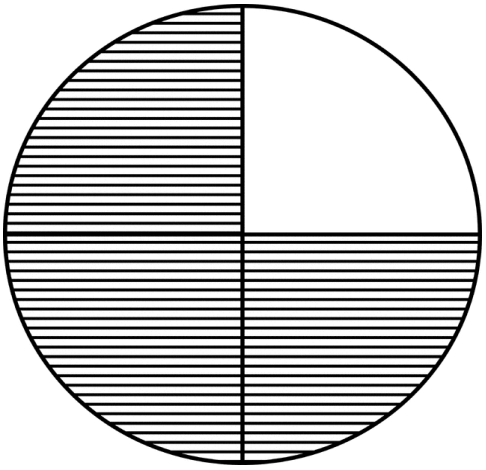

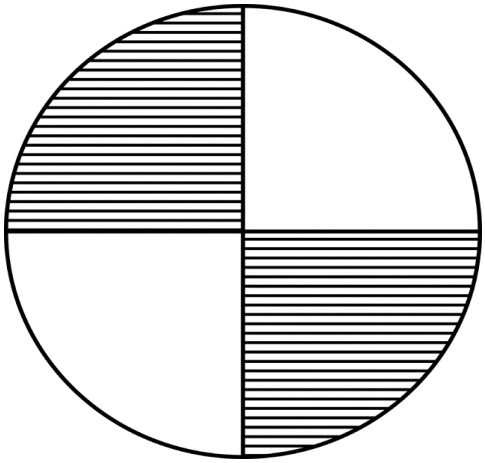

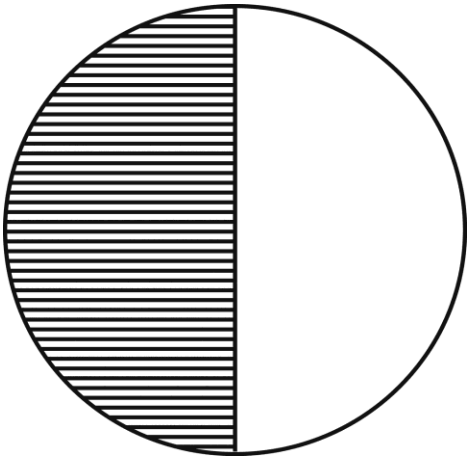

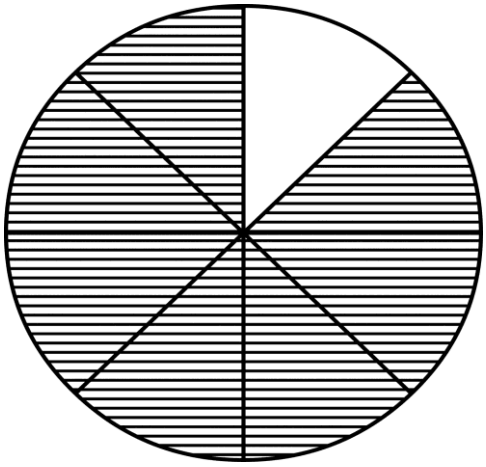

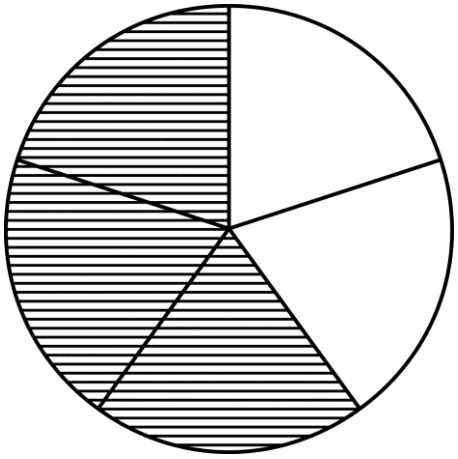

Naam: _____ Datum: _____

Kleur die paaseiers in volgens die breuke.

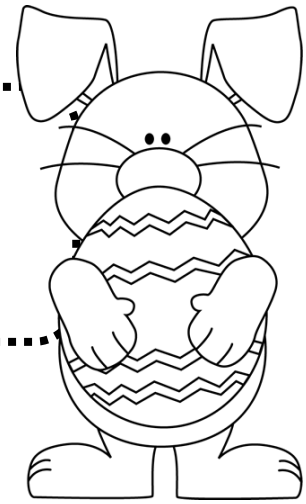

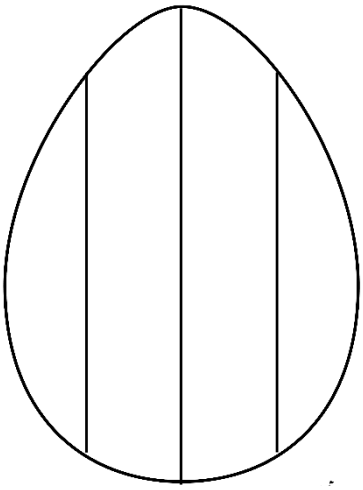

$\frac{3}{4}$

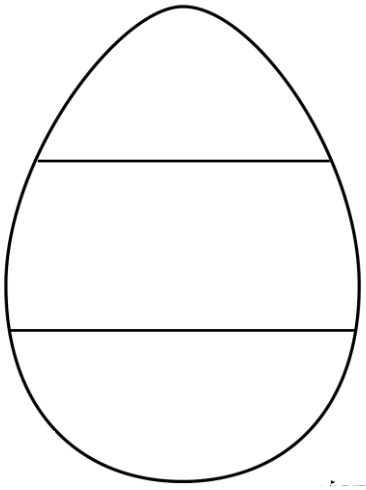

$\frac{2}{3}$

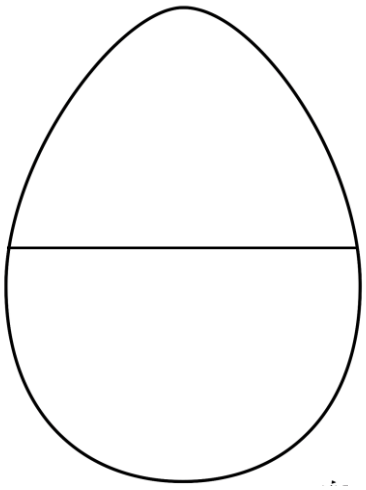

$\frac{1}{2}$

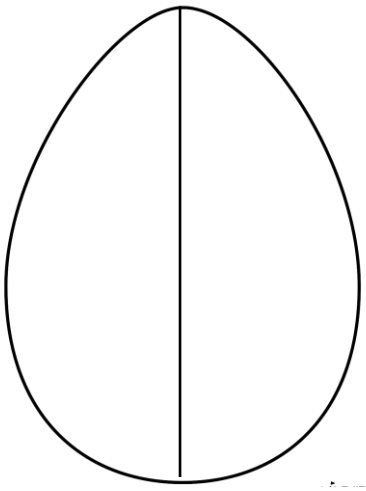

$\frac{1}{2}$

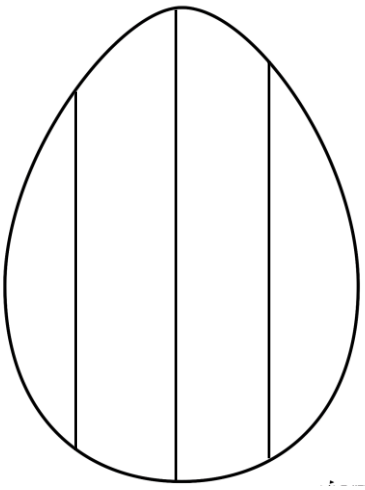

$\frac{2}{4}$

Kleur die prente in volgens die breukdeel.

$\frac{1}{2}$

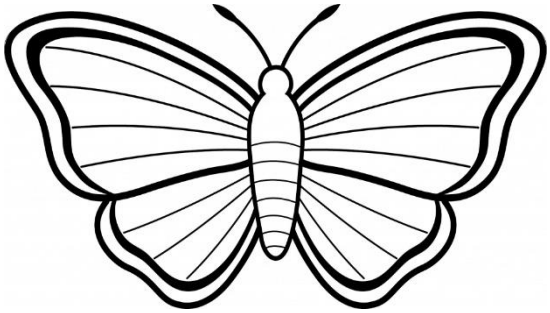

$\frac{2}{3}$

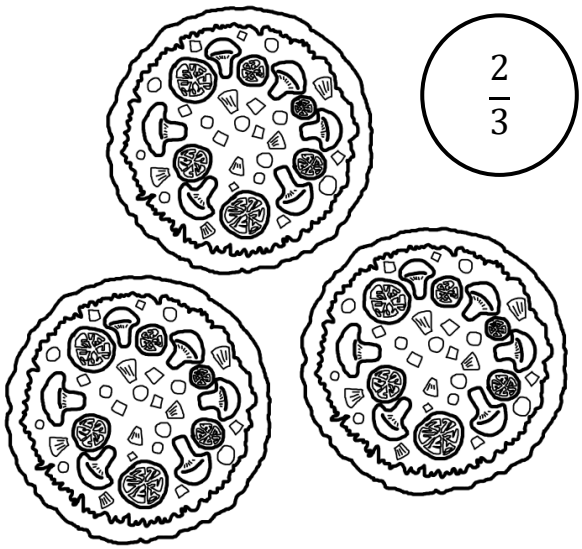

$\frac{6}{10}$

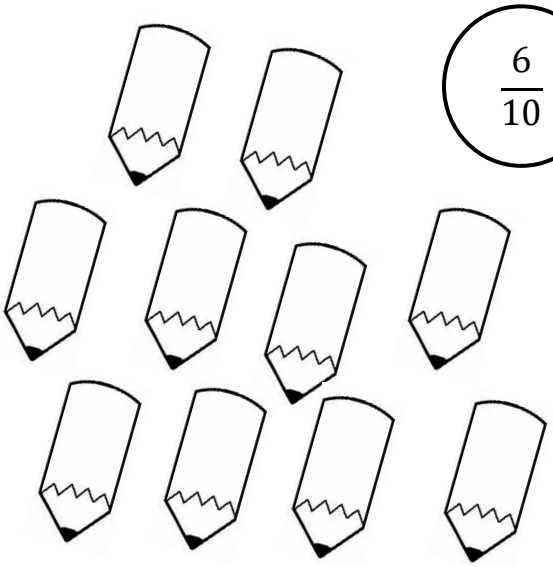

$\frac{3}{5}$

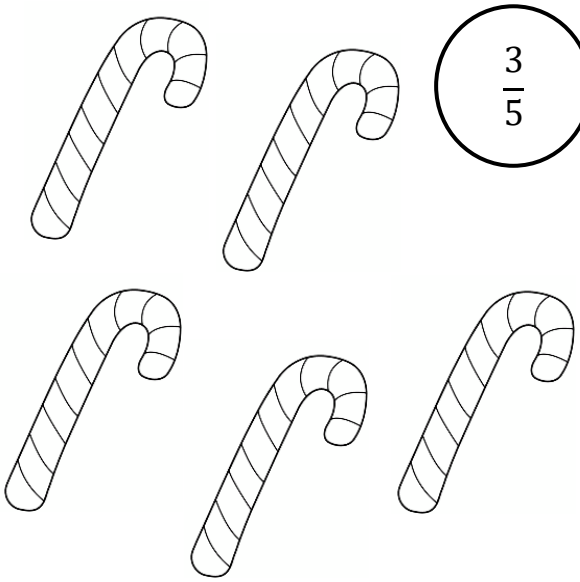

$\frac{4}{7}$

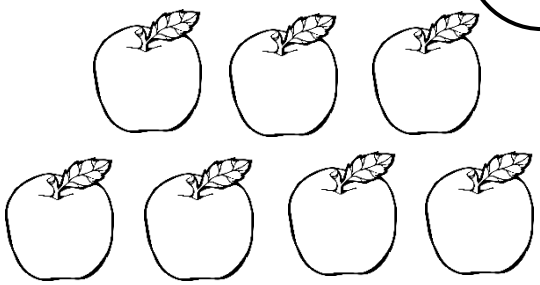

$\frac{8}{9}$

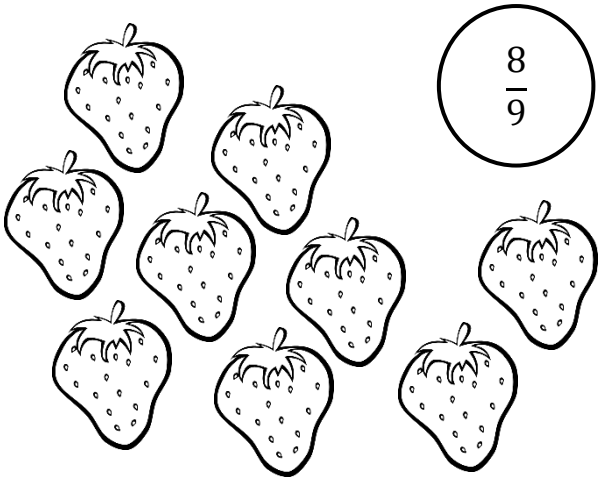

Kleur die kol in wat die breukdeel voorstel.

$\frac{3}{4}$	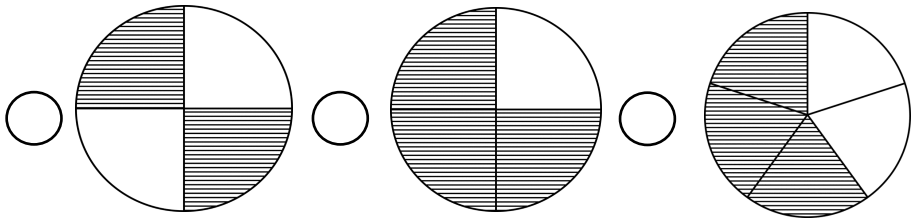
$\frac{1}{2}$	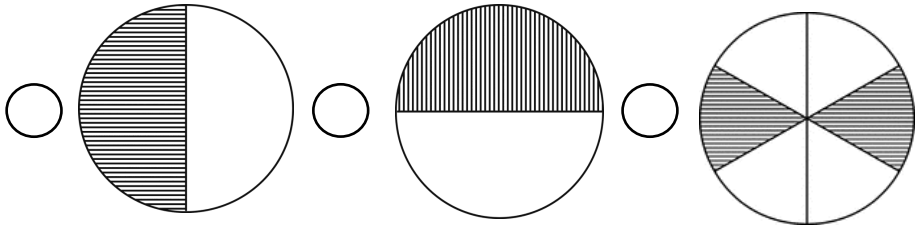
$\frac{3}{3}$	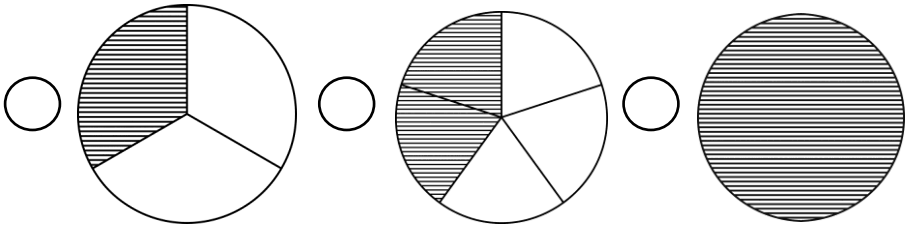
$\frac{7}{8}$	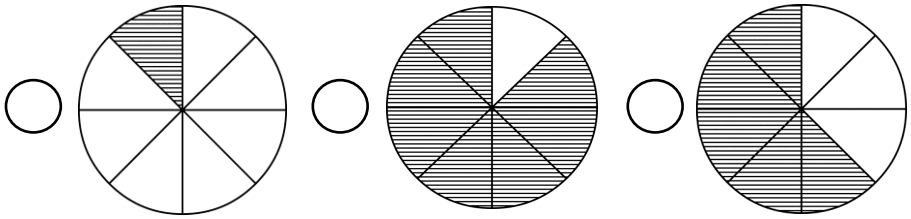

Naam: _____ Datum: _____

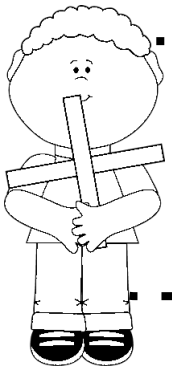

Aftrek van breuke

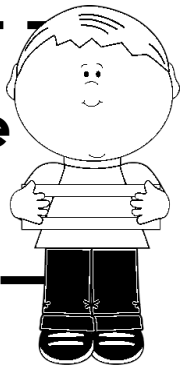

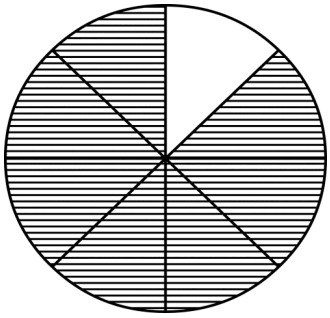

-

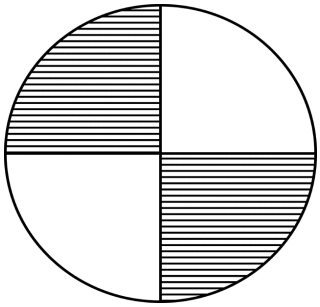

=

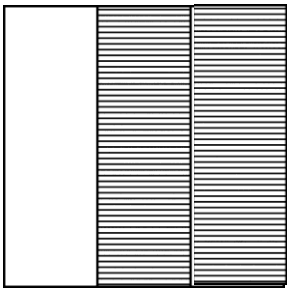

-

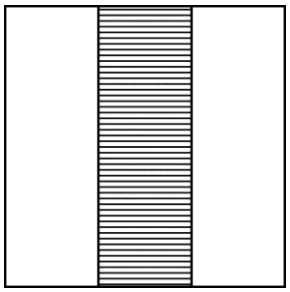

=

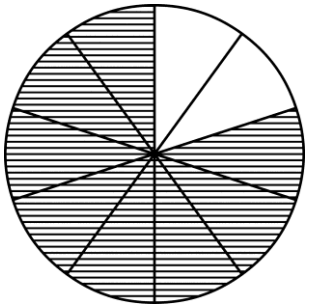

-

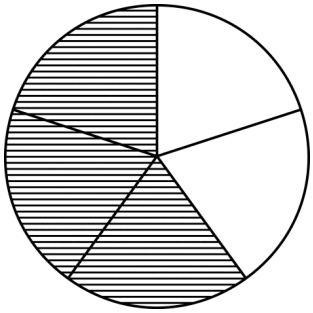

=

Naam: _____ Datum: _____

Aftrek van breuke

Bereken die volgende somme:

1. $\frac{8}{5} - \frac{4}{5} =$

2. $\frac{9}{10} - \frac{2}{5} =$

3. $\frac{5}{6} - \frac{2}{6} =$

4. $\frac{11}{12} - \frac{2}{4} =$

5. Liezl eet die $\frac{1}{2}$ van die pizza en Stephen eet $\frac{3}{8}$ van die pizza. Hoeveel van die pizza bly oor?

_____

_____

_____

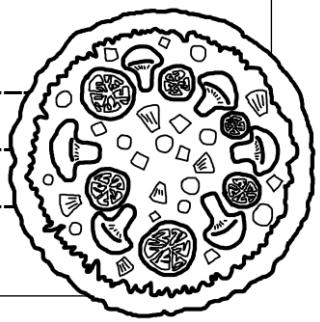

Naam: _____ Datum: _____

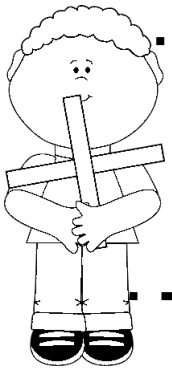

Optel van breuke

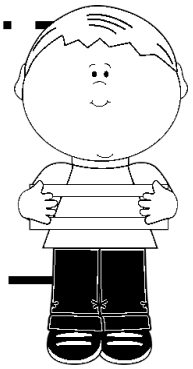

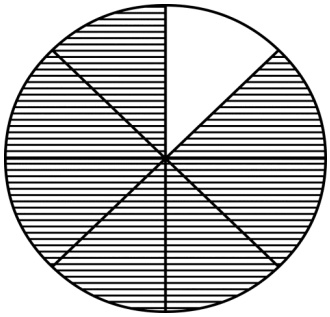

+

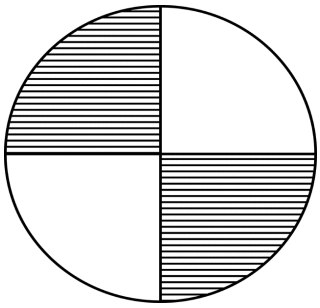

=

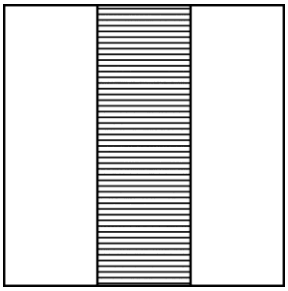

+

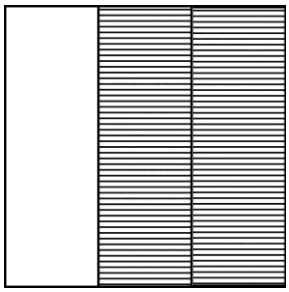

=

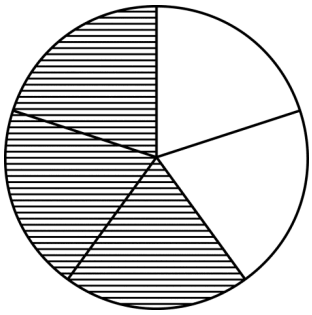

+

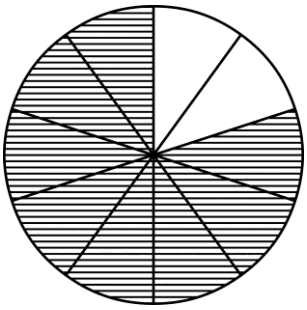

=

Naam: _____ Datum: _____

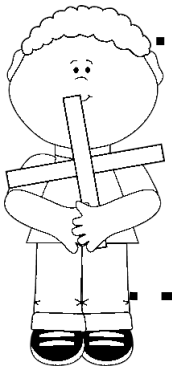

Optel van breuke

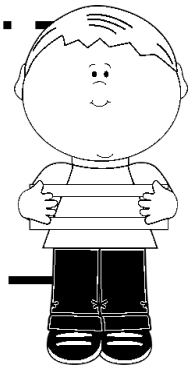

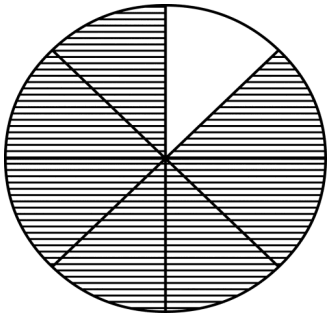

+

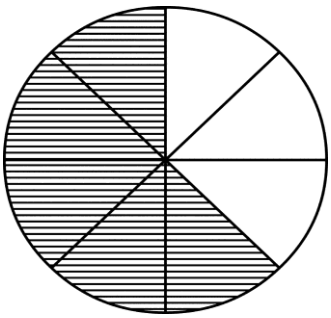

=

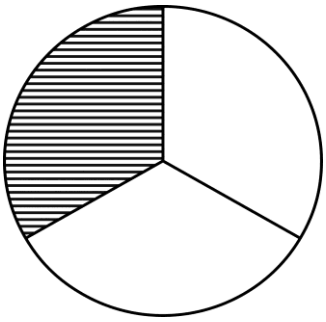

+

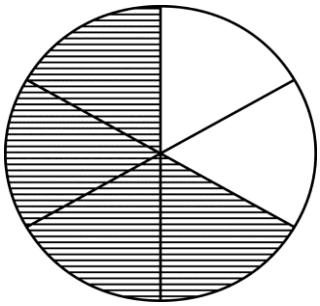

=

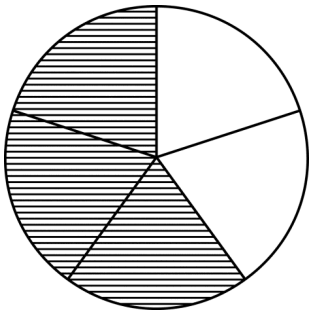

+

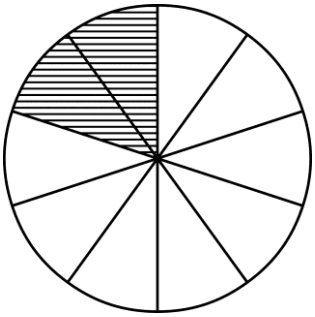

=

Berekeninge met "van"

$\frac{3}{5}$ van 20

Stap 1: Deel die noemer in die getal 20.

$20 \div 5 = 4$

Stap 2: Maal jou antwoord by stap 1 met die teller.

$4 \times 3 = 12$

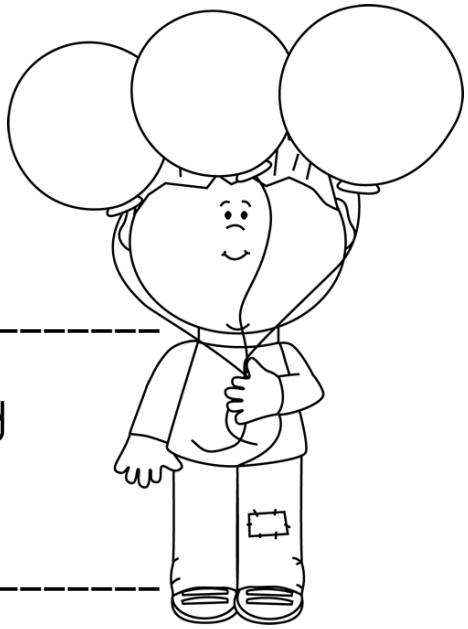

'n Mamma koop ballonne vir haar seun se verjaarsdag. Sy koop 9 rooi ballonne; 7 geel ballonne en 3 oranje ballonne.

a) Hoeveel ballonne het sy altesaam gekoop?

_____

b) Watter breuk rooi ballonne het sy gekoop?

_____

c) Watter breuk van die totaal is geel ballonne?

_____

_____

_____

Bereken die antwoorde vir die volgende:

$\frac{1}{5}$ van 20 = _____

$\frac{1}{2}$ van 20 = _____

Naam: _____ Datum: _____

Vul in:

>, < en =

1. $\frac{1}{2}$ ☐ $\frac{1}{4}$

2. $\frac{1}{8}$ ☐ $\frac{1}{8}$

3. $\frac{1}{8}$ ☐ $\frac{1}{9}$

4. $\frac{3}{8}$ ☐ $\frac{2}{7}$

5. $\frac{2}{3}$ ☐ $\frac{4}{6}$

6. 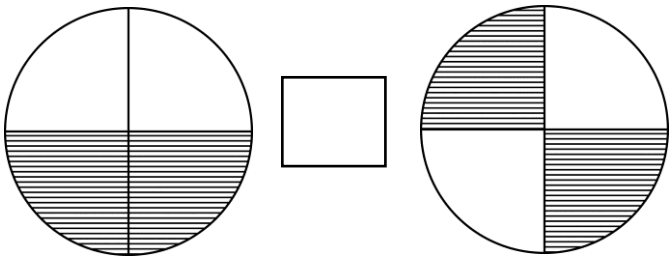

Naam: _____ Datum: _____

Optel van breuke

Bereken die volgende somme:

1. $\frac{1}{2} + \frac{1}{4} =$

2. $\frac{2}{5} + \frac{1}{4} =$

3. $\frac{2}{4} + \frac{1}{4} + \frac{5}{4} =$

4. $\frac{1}{12} + \frac{3}{4} =$

5. Jan eet $\frac{3}{5}$ van die koek en Stephen eet $\frac{1}{10}$ van die koek.
Hoeveel eet hulle altesaam?

_____
_____
_____

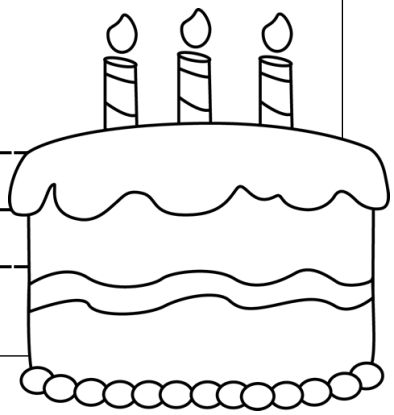

Naam: _____ Datum: _____

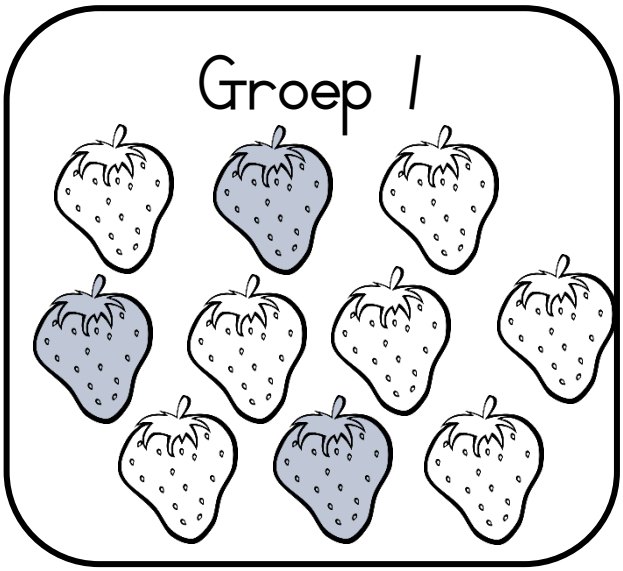

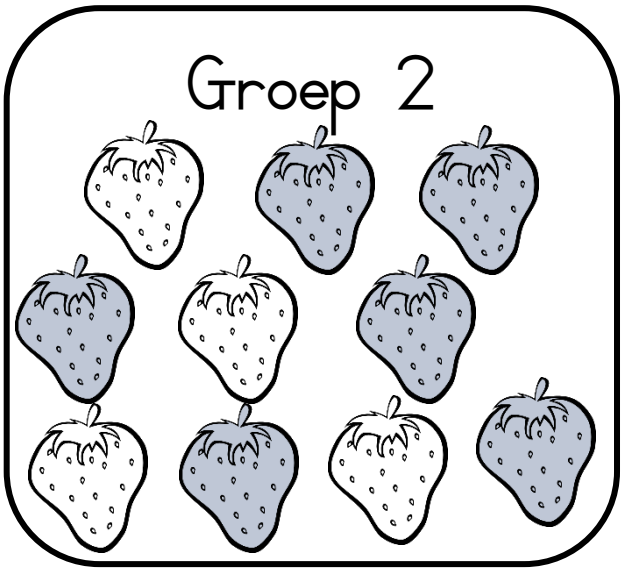

Beantwoord die volgende vrae:

1. Watter breukdeel is in Groep 1 ingekleur? _____
2. Watter breukdeel is in Groep 2 ingekleur? _____
3. Plus die breukdeel van Groep 2 by die breukdeel van Groep 1. Toon jou berekeninge.

   _____

   _____

   _____
4. Hoeveel meer aarbeie moet by Groep 2 ingekleur word om 'n **hele** te maak? _____
5. Wat sal die antwoord wees as jy $\frac{2}{5}$ by die breukdeel van Groep 1 plus? Toon jou berekeninge.

   _____

   _____

   _____

Ekwivalente Breuke

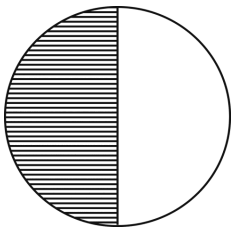	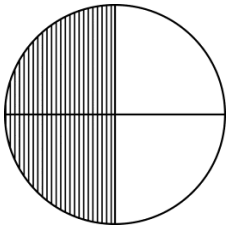	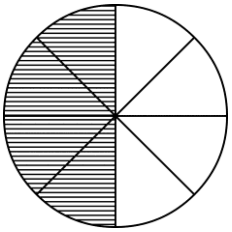
$\frac{1}{2}$ =	$\frac{2}{4}$ =	$\frac{4}{8}$

$\frac{1}{2} = \frac{\quad}{4}$	$\frac{2}{4} = \frac{\quad}{8}$	$\frac{4}{8} = \frac{\quad}{2}$
$\frac{1}{2} = \frac{\quad}{8}$	$\frac{2}{4} = \frac{\quad}{2}$	$\frac{4}{8} = \frac{\quad}{4}$

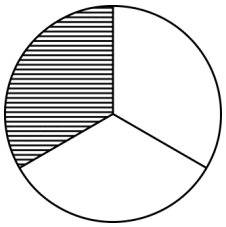	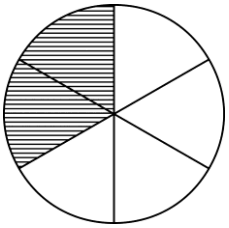	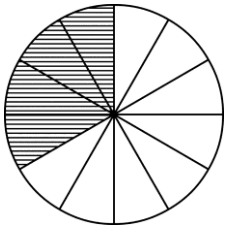
$\frac{1}{3}$ =	$\frac{2}{6}$ =	$\frac{4}{12}$

$\frac{1}{3} = \frac{\quad}{6}$	$\frac{4}{12} = \frac{\quad}{3}$	$\frac{2}{6} = \frac{\quad}{12}$	$\frac{1}{3} = \frac{\quad}{12}$	$\frac{2}{6} = \frac{\quad}{3}$	$\frac{4}{12} = \frac{\quad}{3}$

Ekwivalente Breuke

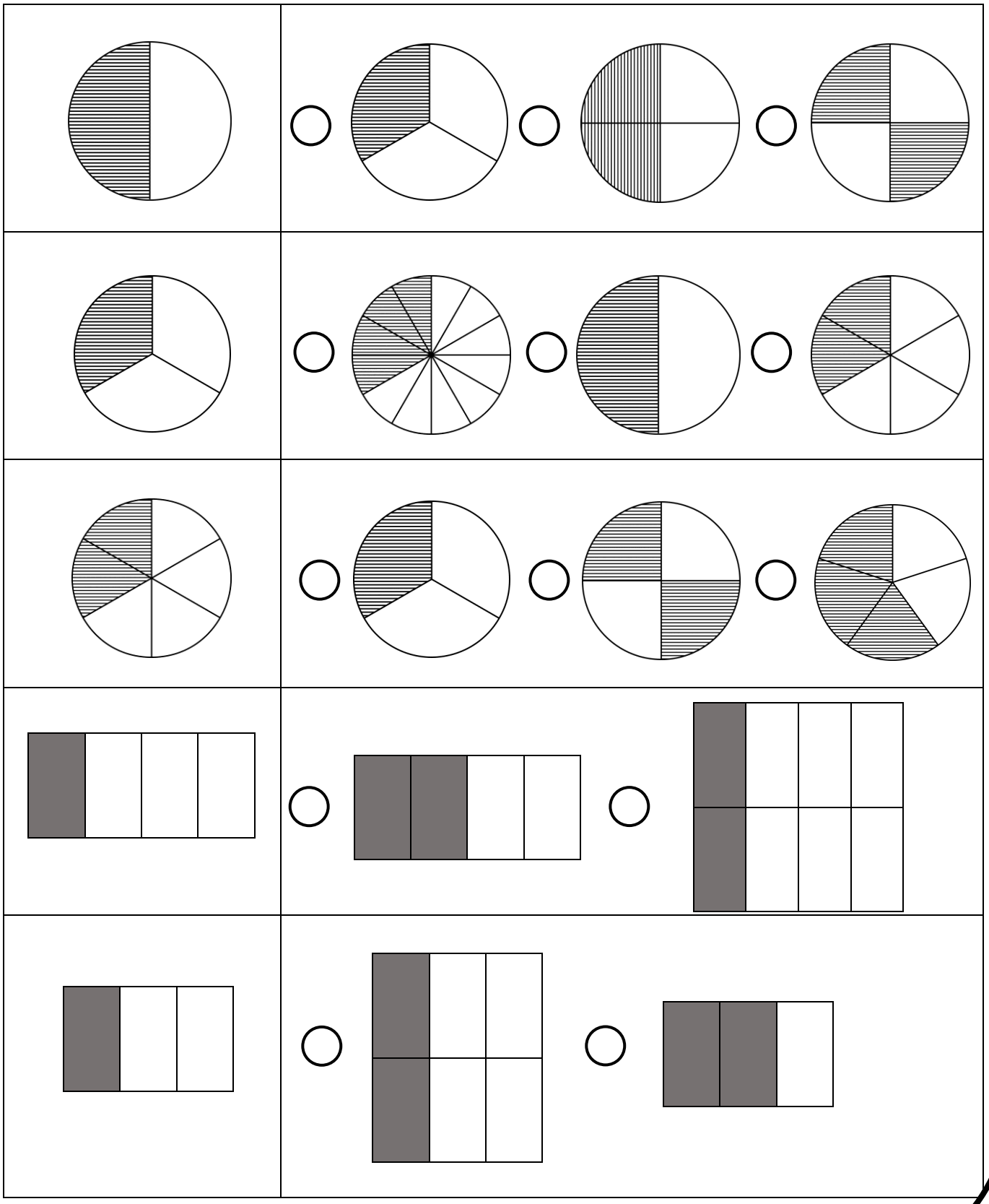

Kleur die kol of kolle in as dit 'n ekwivalente breuk is van die vorm in kolom 1.