3D VORMS

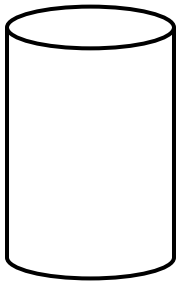 Silinder	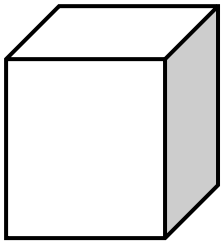 Kubus	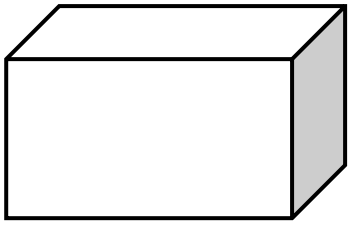 Reghoekige prisma	
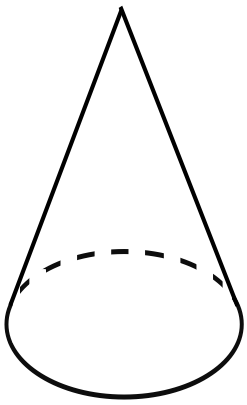 Keel	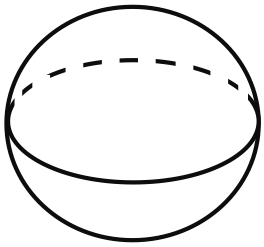 Sfeer	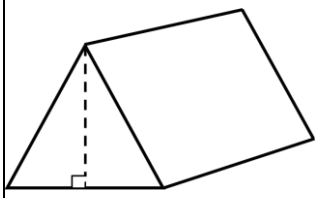 Driehoekige prisma	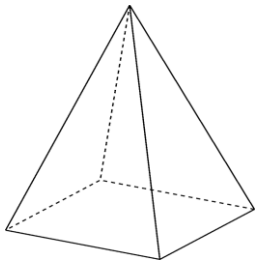 Piramide

3D VORMS

1. Pas die woorde in die blok hieronder by die regte 3D vorm

Kubus	Reghoekige Prisma	Silinder	Kubus	Keel	Driehoekige Prisma

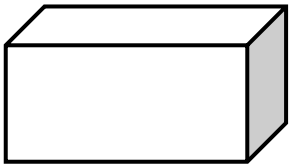

_____

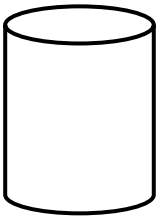

_____

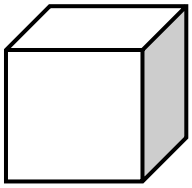

_____

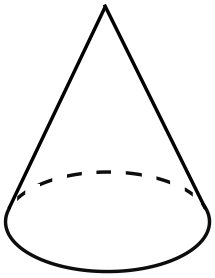

_____

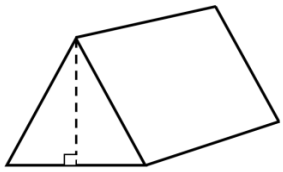

_____

2. Voltooi die tabel deur die eienskappe van die 3D vorms in te vul

Vorm	Naam	Aantal Rande	Aantal Vlakke
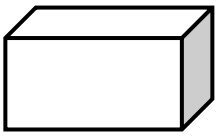			
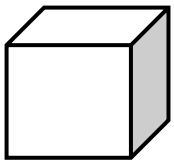			

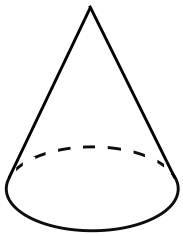			
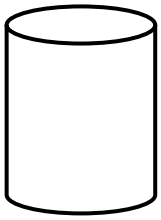			

3. Teken die volgende 3D vorms

Kubus	Silinder	Piramide

4. Hoeveel hoekpunte het die volgende 3D vorms?

Vorm	Aantal hoekpunte
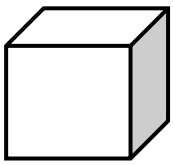	
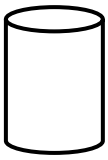	

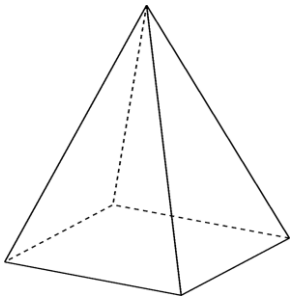	
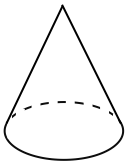	
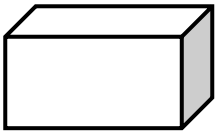	
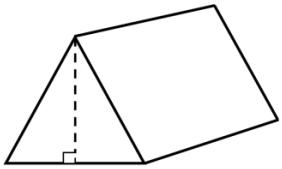	

MEMORANDUM

1. Pas die woorde in die blok hieronder by die regte 3D vorm

Kubus	Reghoekige Prisma	Silinder	Kubus	Keel	Driehoekige Prisma

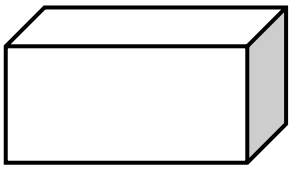

Reghoekige Prisma

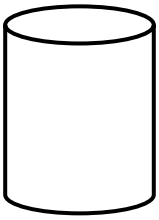

Silinder

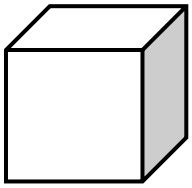

Kubus

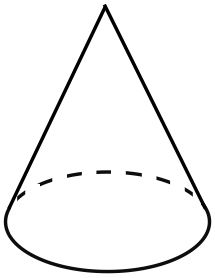

Keel

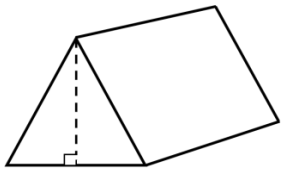

Driehoekige Prisma

2. Voltooi die tabel deur die eienskappe van die 3D vorms in te vul

Vorm	Naam	Aantal Rande	Aantal Vlakke
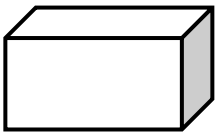	Reghoekige Prisma	12	6
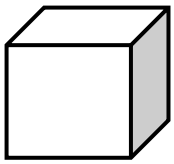	Kubus	12	6

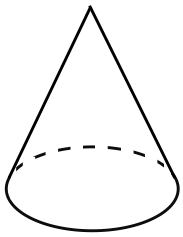	Keel	1	2
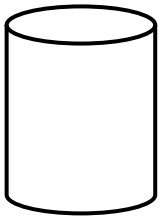	Silinder	2	3

3. Teken die volgende 3D vorms

Kubus	Silinder	Keel
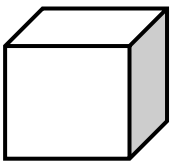	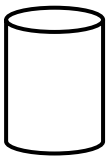	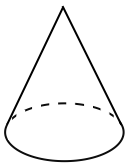

4. Hoeveel hoekpunte het die volgende 3D vorms?

Vorm	Aantal hoekpunte
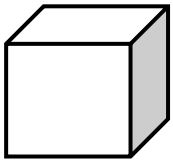	**8**
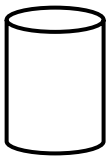	**0**

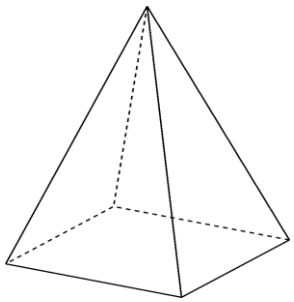	5
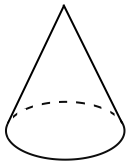	**1**
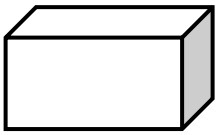	**8**
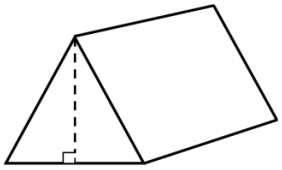	**6**