2D VORMS

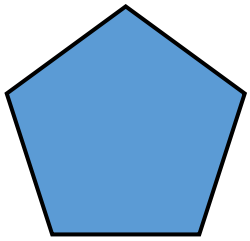 Pentagoon (Vyfhoek)	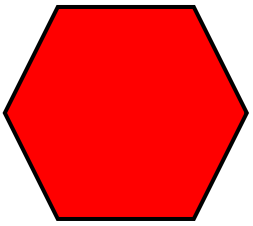 Heksagoon (Seshoek)	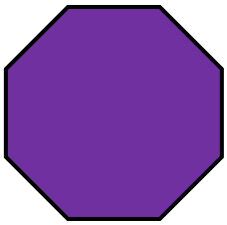 Oktagoon (Agthoek)	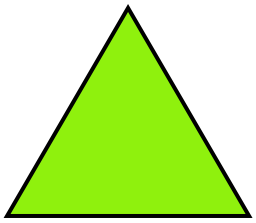 Driehoek
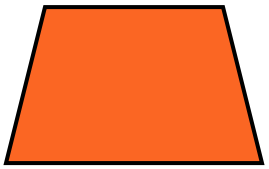 Trapesium	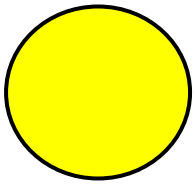 Sirkel	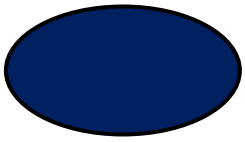 Ovaal	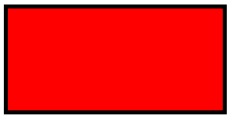 Reghoek
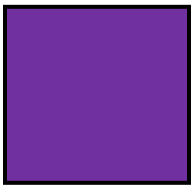 Vierkant	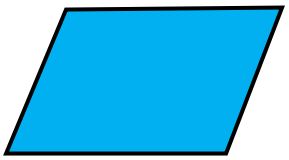 Parallelogram	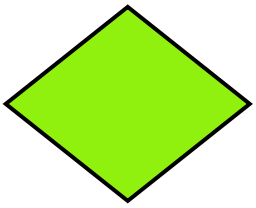 Ruit	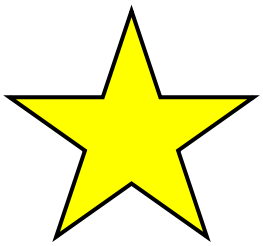 Ster

1. Pas die woorde in die blok hieronder by die regte vorm

Heksagoon	Pentagoon	Oktagoon	Reghoek	Trapesium	Driehoek

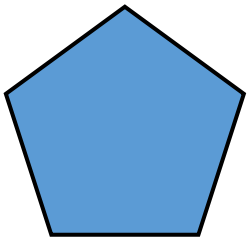

_____

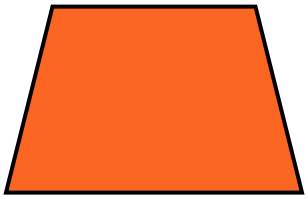

_____

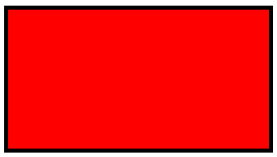

_____

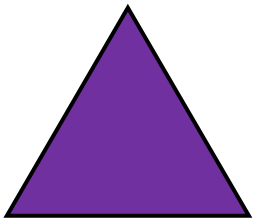

_____

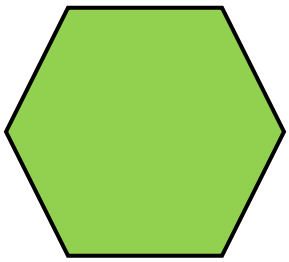

_____

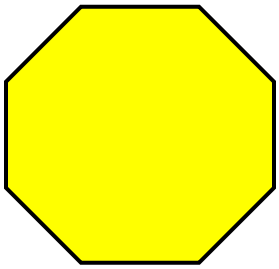

_____

2. Voltooi die tabel deur die eienskappe van die 2D vorms in te vul

Vorm	Aantal hoeke	Aantal sye	Aantal Simmetrielyne
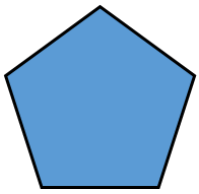			
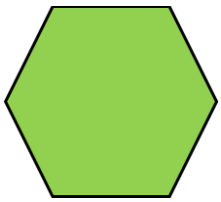			
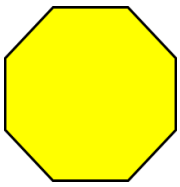			

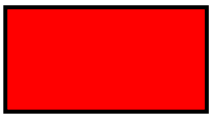			
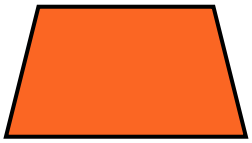			

3. Teken die volgende vorms in die bloke hieronder

Pentagoon	heksagoon	Oktagoon

4.

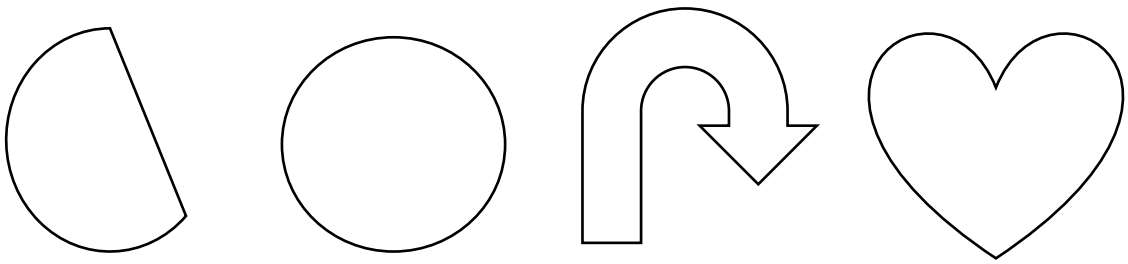

Omkring die vorms wat 'n **geboe** en **reguit** sy het

5.

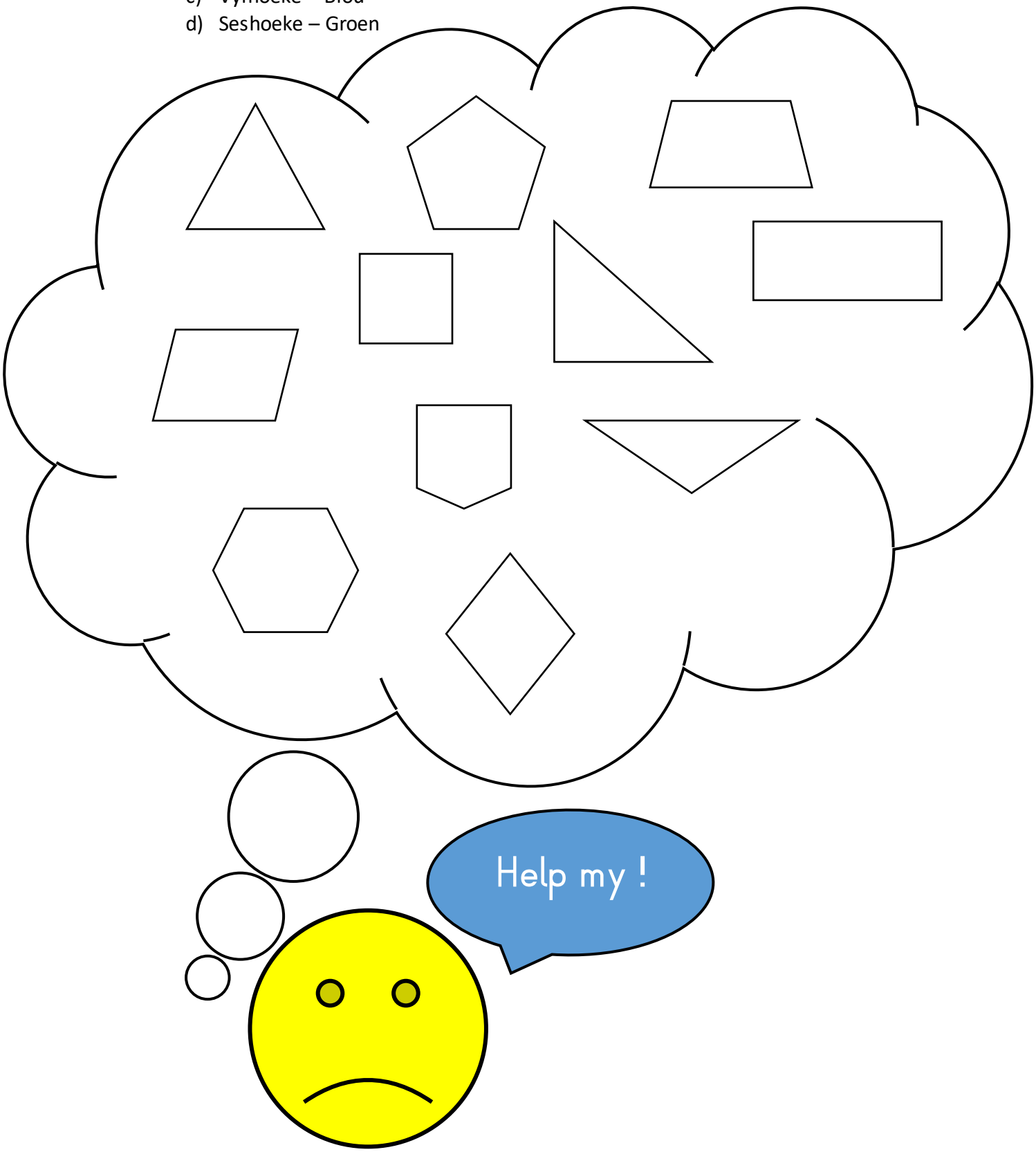

Stephen sukkel baie met sy vorms. Help vir Stephen om die vorms uit te sorteer deur hulle die volgende kleure in te kleur:
   a) Driehoeke – Rooi
   b) Vierhoeke – Geel
   c) Vyfhoeke – Blou
   d) Seshoeke – Groen